Maple Production Worksheet

Name _____

Maple Adjectives

An adjective is a word that describes something. Choose an adjective from the box to fill in the blank and make the sentence more interesting

naughty	**glittering**	**full**
blazing	**plump**	**scary**
stunning	**warm**	**heavy**
operating	**peaceful**	**bright**

1. A _____ squirrel jumped on a branch of the maple tree.
2. We went to an _____ maple farm after school.
3. In the morning, the _____ snow was covering the sugarhouse roof.
4. I went out in the sugarbush and found _____ sap buckets.
5. I saw _____ birds on the _____ sugarbush path.
6. The _____ squirrel was chewing on the maple tubing.
7. My brother and sister sat near the _____ fire and told _____ stories
8. All morning the _____ rain pounded on the sugarhouse roof.
9. The _____ sun came out after the snowy morning.
10. I have a _____ sweater and hat to wear when I empty sap buckets.

Write your own adjective to describe each noun.

1. _____ sugarhouse ***2. _____ tree*** ***3. _____ tank***

4. _____ maple syrup ***5. _____ snow*** ***6. _____ tractor***

New York Agriculture in the Classroom
www.agclassroom.org/ny

Maple Production Worksheet

Name _____

Maple Alphabetical Order

Number these sugarbush animals in alphabetical order

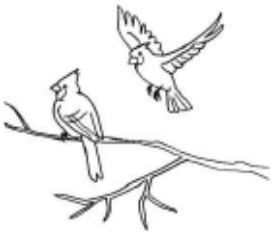

___ bird

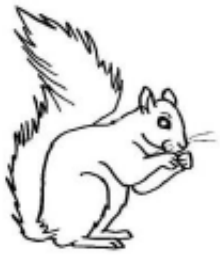

___ squirrel

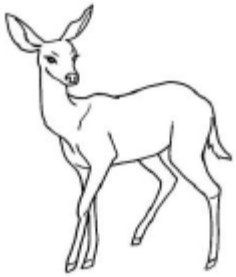

____ deer

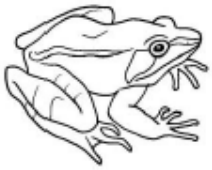

____ frog

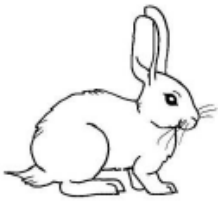

___ rabbit

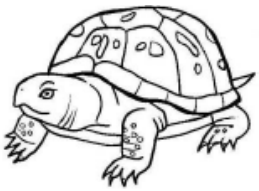

____turtle

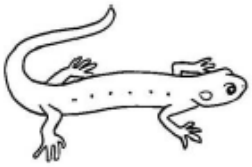

____salamander

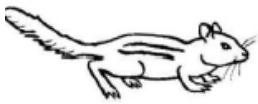

____ chipmunk

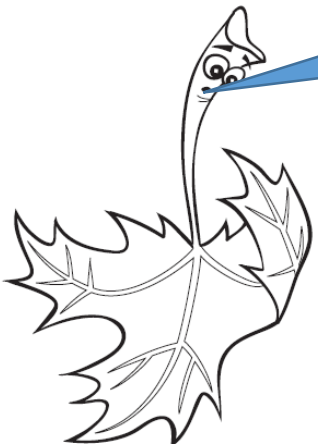

Now number each of these groups of sugarbush animals in alphabetical order

___ skunk
___salamander
___snake
___squirrel

___ frog
___ fly
___fish
___fox

___bear
___beaver
___bird
___bat

New York Agriculture in the Classroom
www.agclassroom.org/ny

Maple Production Worksheet

Name _____

Maple Spelling

Unscramble the spelling words below and find the words in the story

KLAW_____	**RDLLI_____**	**HESSO_____**
GUSRA_____	**TENCCNO_____**	**RMAHME_____**
RDGNOU_____	**EITRWN_____**	**OSEFTR_____**

Helping to tap maple trees at the end of **winter** is great fun. The **ground** is covered with snow in the **forest**. We wear **snow** shoes to keep from sinking when we **walk**. A **drill** is used to make a small tap hole in the trees. We **hammer** a maple spout into the hole. We **connect** the tubing that will bring the sap to the **sugar** house

Write the spelling words above in alphabetical order below.

1. _____	***2.*** _____	***3.*** _____
4. _____	***5.*** _____	***6.*** _____
7. _____	***8.*** _____	***9.*** _____

Maple Production Worksheet

Name _____

Maple Spelling II

Unscramble the spelling words below and find the words in the story

HLWEO_____	**DROTPCU_____**	**TONSRG_____**
RAGUS_____	**LUVAE_____**	**DARGES_____**
REDID_____	**TREDOS_____**	**STEB_____**

Maple syrup can range between a very light or golden color with delicate flavor to very dark color with **strong** flavor. The color differences are divided into four **grades**. Maple syrup can be boiled or **dried** into maple **sugar**. It is a **product** that is easily **stored**. Maple candy is the **best** candy ever. It has great **value**. You just want to eat the **whole** bag.

Write the spelling words above in alphabetical order below.

1. _____	***2.*** _____	***3.*** _____
4. _____	***5.*** _____	***6.*** _____
7. _____	***8.*** _____	***9.*** _____

Maple Production Worksheet

Name _____

Maple Alphabetical Order II

Number these sugarbush items in alphabetical order

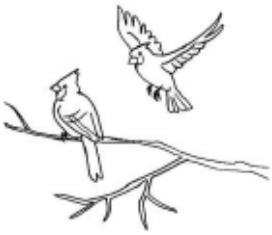

___ branch

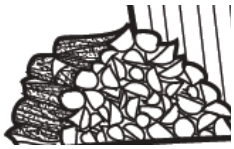

___ wood

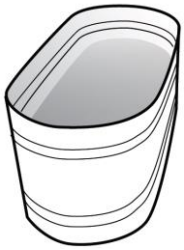

____ tank

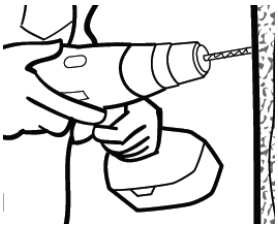

____ drill

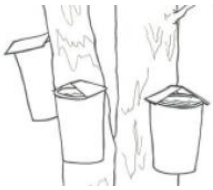

___ bucket

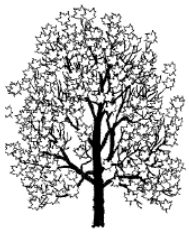

____tree

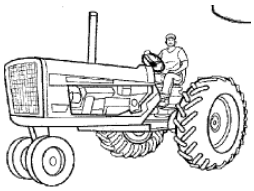

____tractor

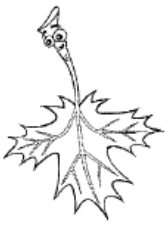

____ leaf

Now number each of these groups of sugarbush items in alphabetical order

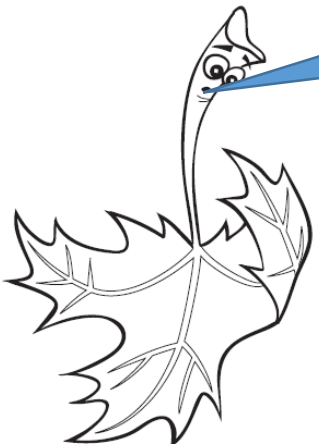

___ tractor
___tank
___tree
___trunk

___ trailer
___ truck
___tubing
___tools

___snowshoe
___stump
___spout
___sap

New York Agriculture in the Classroom
www.agclassroom.org/ny

Maple Production Worksheet

Name _____

Maple Alphabetical Order III

Number these sugarhouse items in alphabetical order

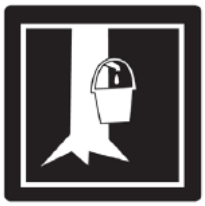

___ sign

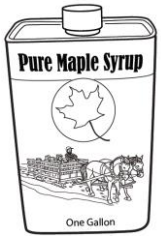

___ jug

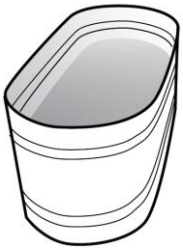

____ tank

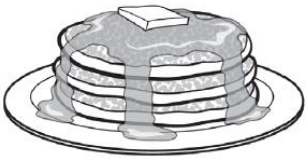

____ pancakes

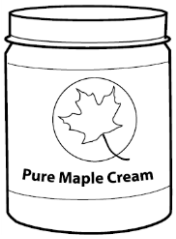

___ cream

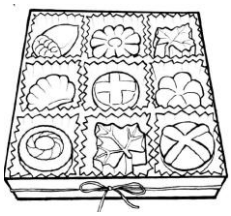

____candy

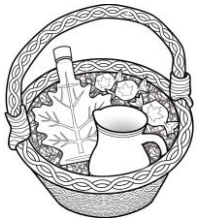

____basket

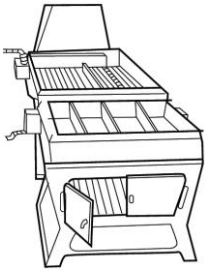

____ evaporator

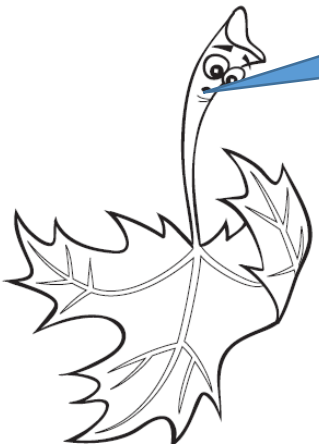

Now number each of these groups of sugarhouse items in alphabetical order

___ pancake
___pump
___popcorn
___pan

___ cream
___ candy
___coloring book
___cotton candy

___bottle
___bill
___basket
___book

New York Agriculture in the Classroom
www.agclassroom.org/ny

Maple Production Worksheet

Name _____

Maple Cross Words

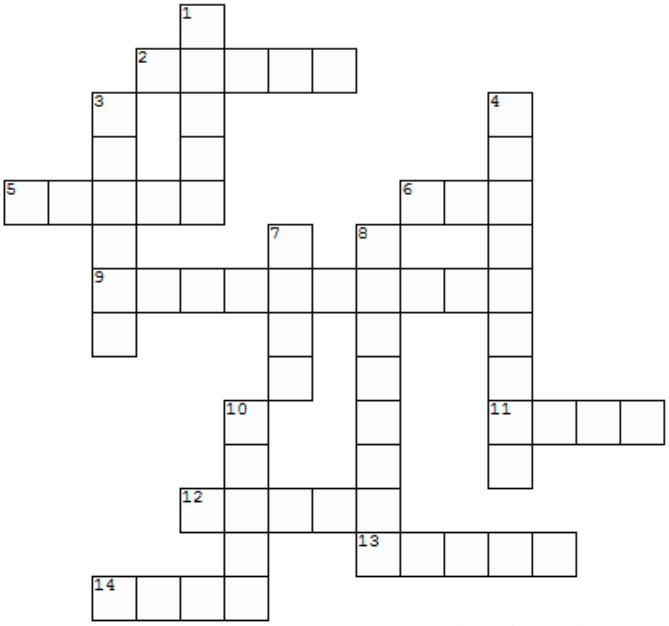

Created on TheTeachersCorner.net Crossword Maker

Across

2. keep my feet warm and dry
5. a treat made from maple syrup
6. a maple syrup container
9. the big pan that boils sap
11. white stuff in the sugarbush when tapping
12. provides maple sap
13. what makes maple syrup sweet
14. grows on maple trees

Down

1. what I must pay for maple syrup
3. the season just before maple season
4. forest of maple trees
7. a common fuel used to make maple syrup
8. a favorite food eaten with maple syrup
10. keeps your neck warm in the sugarbush

Maple Production Worksheet

Name _____

Maple Sugarbush Animals Word Find

Circle names from the list as you find them in the puzzle

Deer	Bear	Coyote
Squirrel	Salamander	Mice
Chipmunk	Frog	Oxen
Porcupine	Toad	Hawk
Birds	Turtle	Crow
Rabbit	Peeper	Owl
Horses	Fox	

R	Q	G	R	T	T	V	L	R	U	L	Y	V	H	G
W	E	E	S	U	U	E	O	W	L	S	T	P	O	U
R	E	D	R	U	R	I	S	B	G	I	R	K	R	X
D	A	T	N	R	C	H	I	P	M	U	N	K	S	K
E	L	B	I	A	M	H	V	N	X	W	O	Y	E	Z
E	T	U	B	S	M	X	H	T	H	M	E	X	S	X
U	Q	O	H	I	X	A	Q	X	I	Y	N	C	O	A
S	G	W	Y	F	T	X	L	C	D	L	I	F	U	R
S	I	S	B	O	R	Z	E	A	D	F	P	X	V	Y
D	B	E	A	R	C	O	K	A	S	V	U	B	L	F
R	N	E	X	O	O	E	G	W	M	D	C	X	E	L
I	W	T	F	U	H	J	Q	O	A	Z	R	O	G	C
B	O	O	G	F	H	Y	S	R	P	H	O	W	H	Q
I	P	A	P	L	U	X	V	C	R	E	P	E	E	P
N	Q	D	M	I	T	Z	H	J	J	D	E	V	X	E

Maple Production - Maple Multiples of *"10"*

Name _____

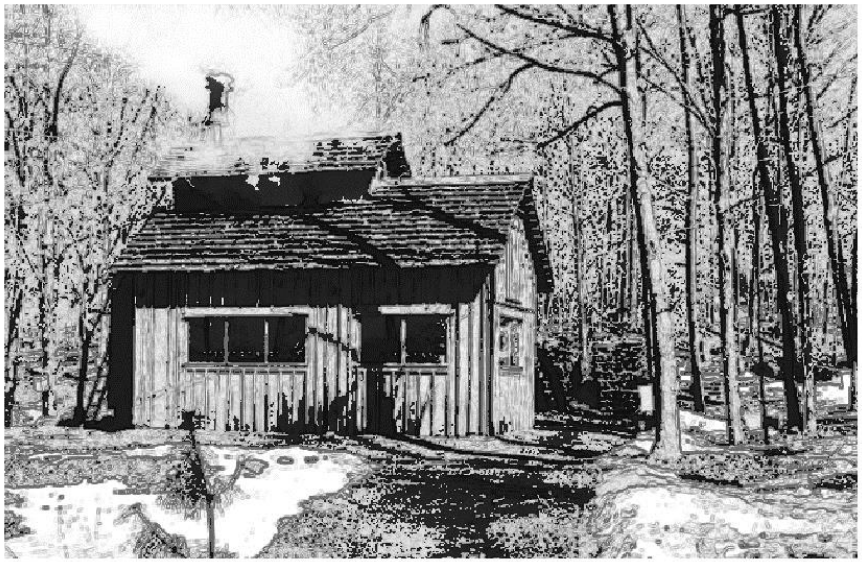

Solve the math problems. Then use your answers to solve the word puzzle below. When the letter next to each answer is written in the puzzle blanks, it will spell out where you can go to get more information about maple.

5 x 30 = _____ **S**

9 x 20 = _____ **P**

4 x 70 = _____ **N**

20 x 8 = _____ **L**

6 x 50 = _____ **M**

4 x 30 = _____ **Y**

60 x 6 = _____ **A**

20 x 5 = _____ **E**

Word Puzzle

Find more information at

_____	_____	_____	_____	_____	_____	_____	_____	**.com**
280	*120*	*150*	*300*	*360*	*180*	*160*	*100*	

Maple Production - Maple Life Cycle

Name _____

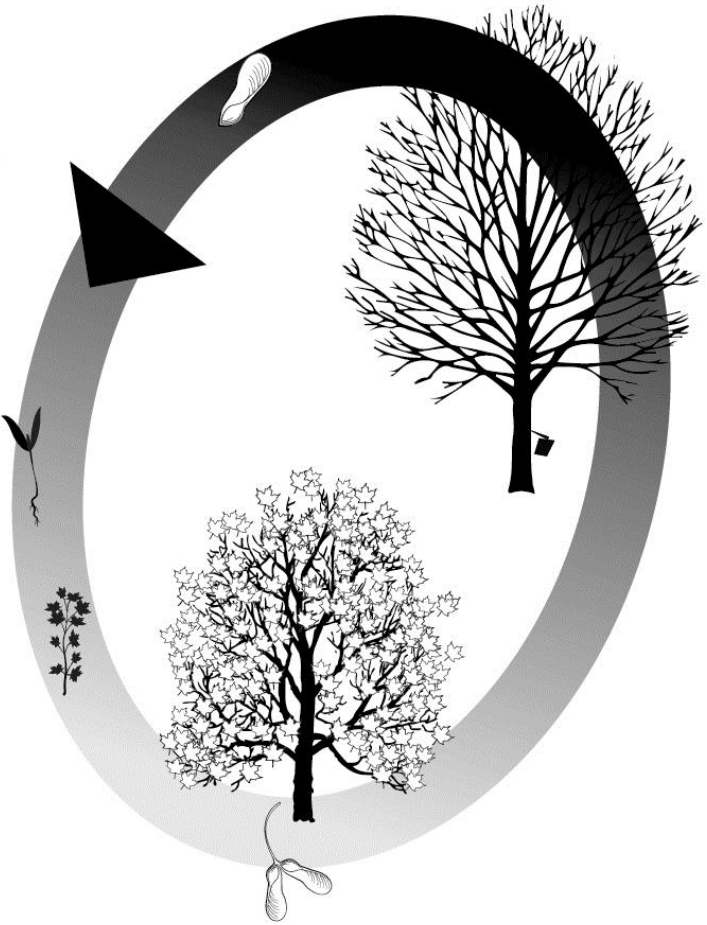

Fill in each blank in the sentences below with the correct answer from the word list box.

A maple tree starts as a _____ .

A maple seed grows to become a _____ .

As the tiny tree grows it is called a _____ .

From a sapling it grows to become a mature _____ , which _____ and produces seeds.

When a tree reaches _____around, it can be tapped to make maple syrup.

seedling	tree
seed	flowers
sapling	10 - 12 inches

Maple Production - Maple States

Name _____

Circle the names of the top ten maple producing states in the word search.
The list names them for you.

MASSACHUSETTS
NEW YORK
PENNSYLVANIA
WISCONSIN
VERMONT
NEW HAMPSHIRE
CONNECTICUT
MAINE
MICHIGAN
OHIO

S	Z	T	M	A	S	S	A	C	H	U	S	E	T	T	S
V	H	C	J	N	T	F	O	N	F	P	D	H	V	U	H
G	K	P	C	F	K	F	N	E	N	E	Z	X	E	C	P
R	G	O	H	I	O	A	K	W	E	N	Q	R	R	I	T
F	F	Q	N	K	G	W	S	H	W	N	M	X	M	T	G
S	N	K	E	I	W	I	L	A	Y	S	G	L	O	C	Q
K	X	Z	H	Q	K	S	G	M	O	Y	D	N	N	E	U
Y	B	C	J	H	R	C	F	P	R	L	U	P	T	N	P
Z	I	O	V	T	D	O	V	S	K	V	M	C	O	N	I
M	A	I	N	E	R	N	E	H	R	A	E	Z	I	O	Y
J	H	M	T	U	X	S	G	I	R	N	U	A	Z	C	Q
K	D	N	Y	C	L	I	J	R	N	I	F	T	V	B	Y
V	W	C	Y	L	T	N	T	E	N	A	E	U	Y	F	C

Maple Production - Maple States

Name _____

Circle the names of the top ten maple producing states in the word search.
The list names them for you.

MASSACHUSETTS
NEW YORK
PENNSYLVANIA
WISCONSIN
VERMONT
NEW HAMPSHIRE
CONNECTICUT
MAINE
MICHIGAN
OHIO

S	Z	T	M	A	S	S	A	C	H	U	S	E	T	T	S
V	H	C	J	N	T	F	O	N	F	P	D	H	V	U	H
G	K	P	C	F	K	F	N	E	N	E	Z	X	E	C	P
R	G	O	H	I	O	A	K	W	E	N	Q	R	R	I	T
F	F	Q	N	K	G	W	S	H	W	N	M	X	M	T	G
S	N	K	E	I	W	I	L	A	Y	S	G	L	O	C	Q
K	X	Z	H	Q	K	S	G	M	O	Y	D	N	N	E	U
Y	B	C	J	H	R	C	F	P	R	L	U	P	T	N	P
Z	I	O	V	T	D	O	V	S	K	V	M	C	O	N	I
M	A	I	N	E	R	N	E	H	R	A	E	Z	I	O	Y
J	H	M	T	U	X	S	G	I	R	N	U	A	Z	C	Q
K	D	N	Y	C	L	I	J	R	N	I	F	T	V	B	Y
V	W	C	Y	L	T	N	T	E	N	A	E	U	Y	F	C

Maple Production - Maple Comes in All Phases

Name _____

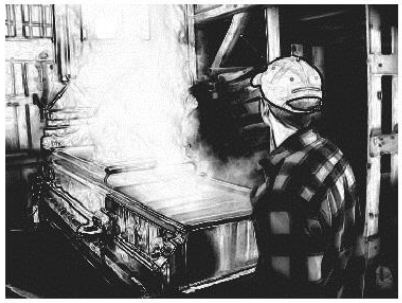

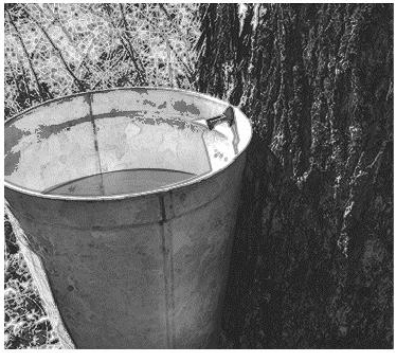

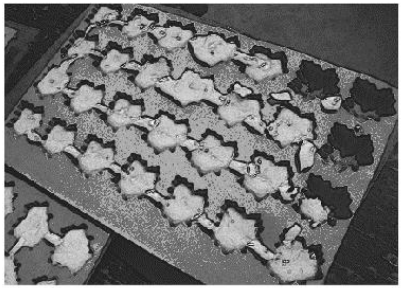

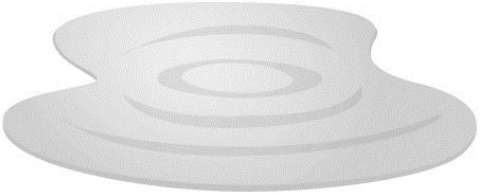

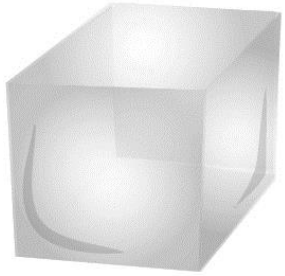

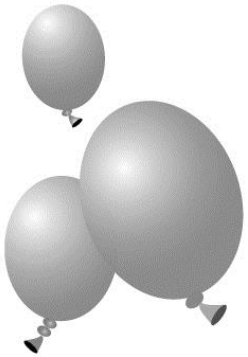

Draw a line connecting each of the maple pictures on the left to the matching phase of matter on the right.

Maple Production - Maple Leaves

Name _____

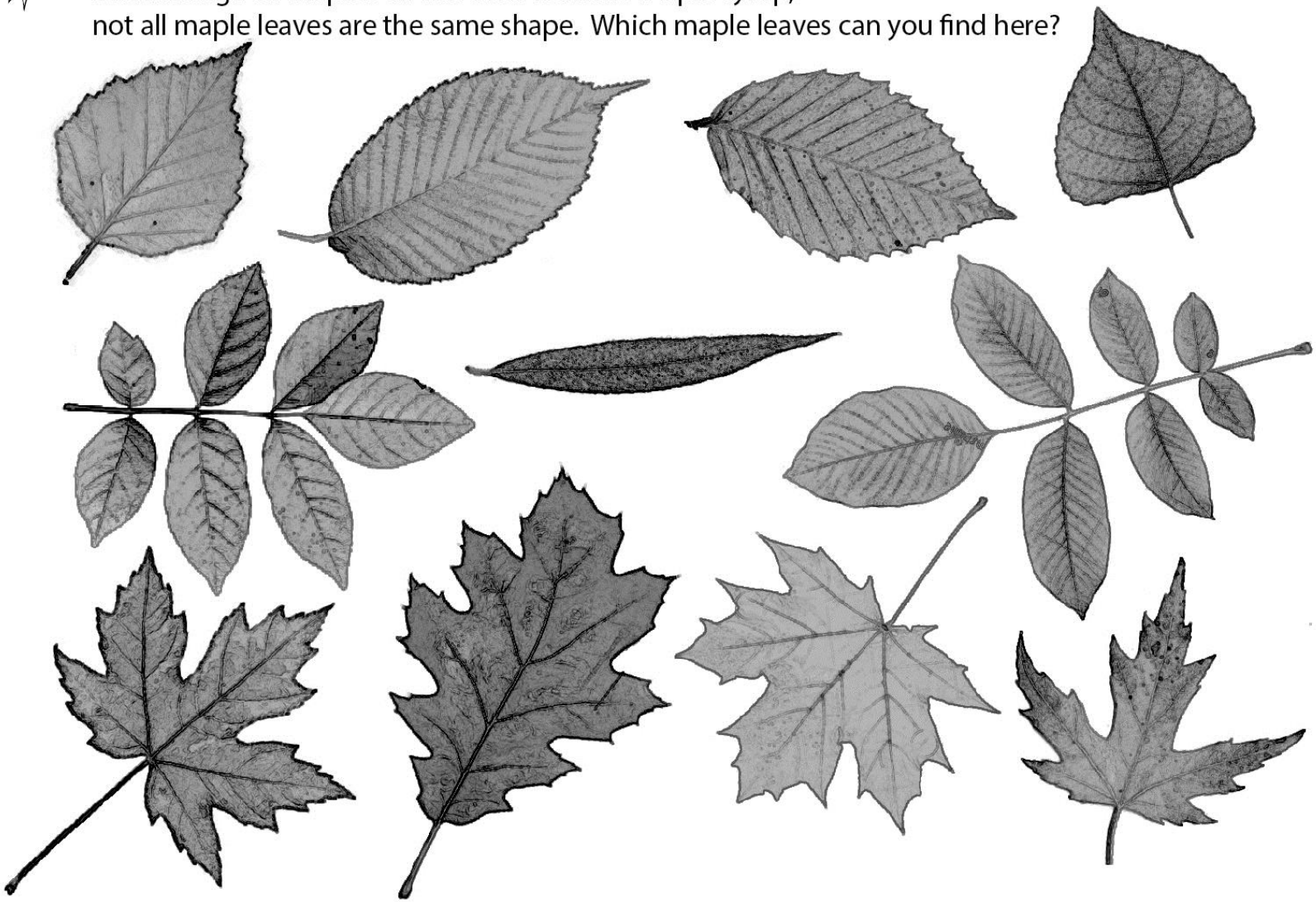

Even though all maples can be used to make maple syrup,
not all maple leaves are the same shape. Which maple leaves can you find here?

Maple Production - Maple Scramble

Name _____

Unscramble the names of the two maple countries below.
Then unscramble the names of the top maple states, listed in order of production.

COUNTRY SCRAMBLE

DIETUN ATTSSE _____

ANADAC _____

STATE SCRAMBLE

1. REVTOMN _____

2. EWN KROY _____

3. EMANI _____

4. NOWNISSIC _____

5. ALIVASPENNYN _____

6. WEN SHIPRAHEM _____

7. GHANICIM _____

8. OOIH _____

Maple Production - Maple Mapping

Name _____

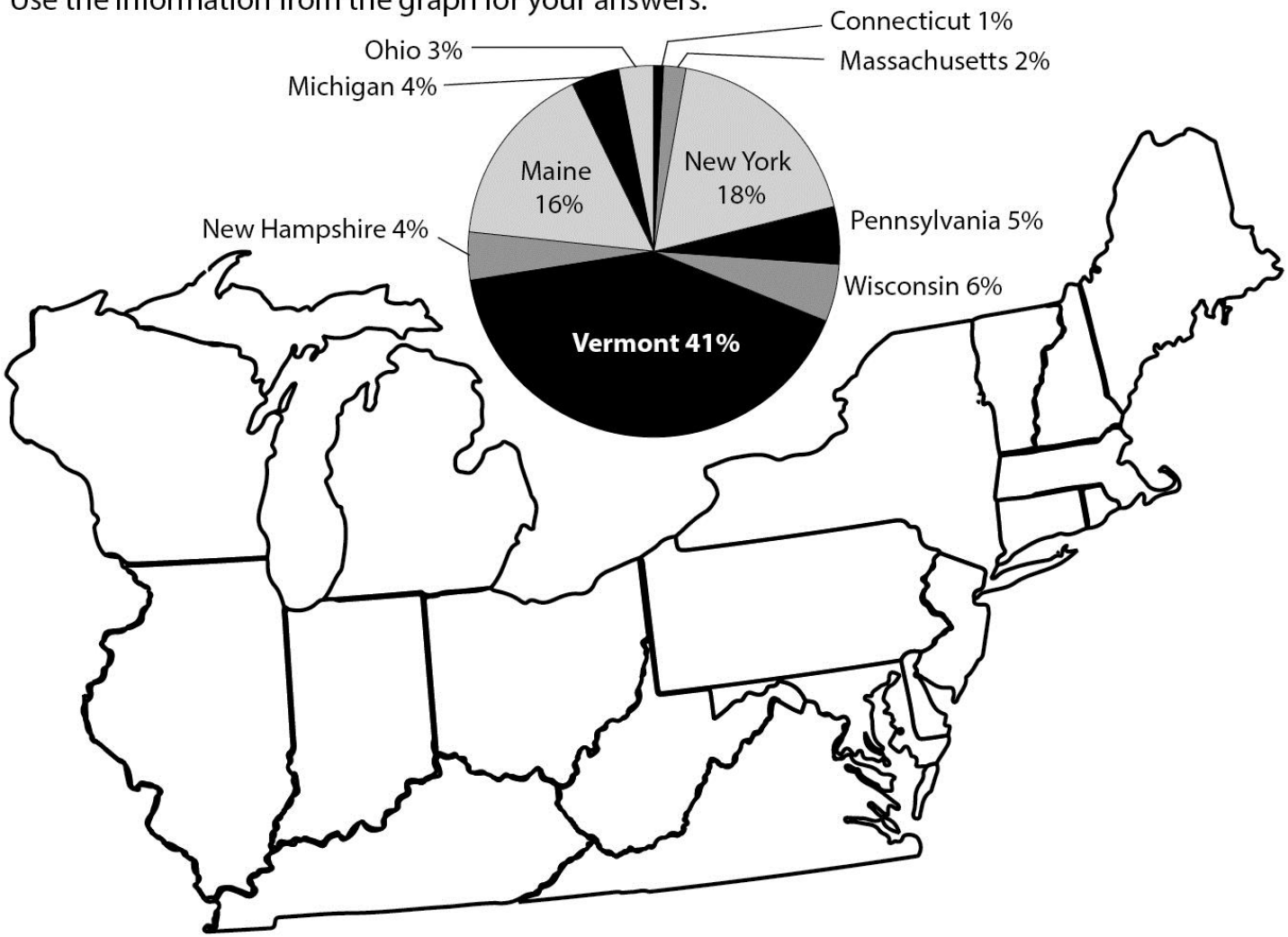

Write the state percentage (%) of maple production on each state on the map.
Use the information from the graph for your answers.

Maple Production - Maple Multiplication

Name _____

Solve each word problem below by multiplication. Show your work.

1. Joel and Daniel each purchased six maple suckers from Mr. Kelly's store. What was the total number of maple suckers the boys purchased?

2.

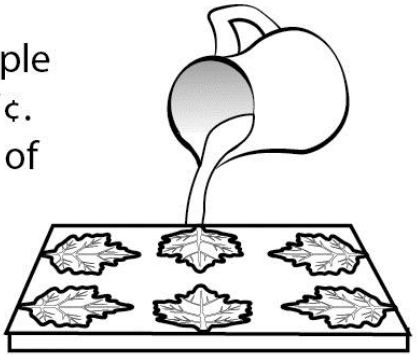

Megan purchased 8 maple suckers that each cost 7¢. What was the total cost of her suckers?

3. Eric bought nine maple suckers that cost 8¢ each. What was the total cost of his suckers?

4.

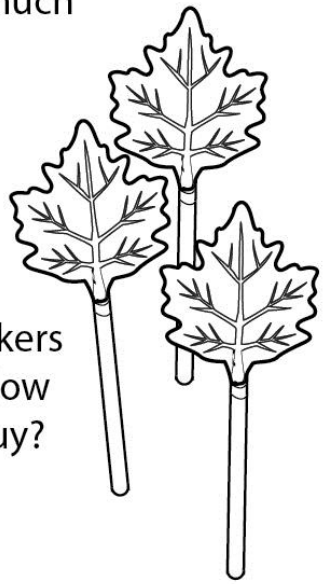

Sarah bought ten maple suckers that each cost 9¢ each. How much did Sarah spend?

5. Later, Sarah returned two of her 9¢ suckers to the store. How much money did she get back?

6. Mark bought three maple suckers for each of his three friends. How many maple suckers did he buy?

Maple Production - Practice Coordinates

Name _____

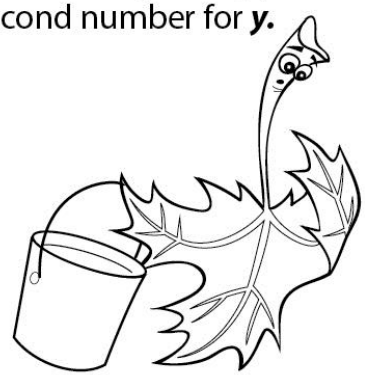

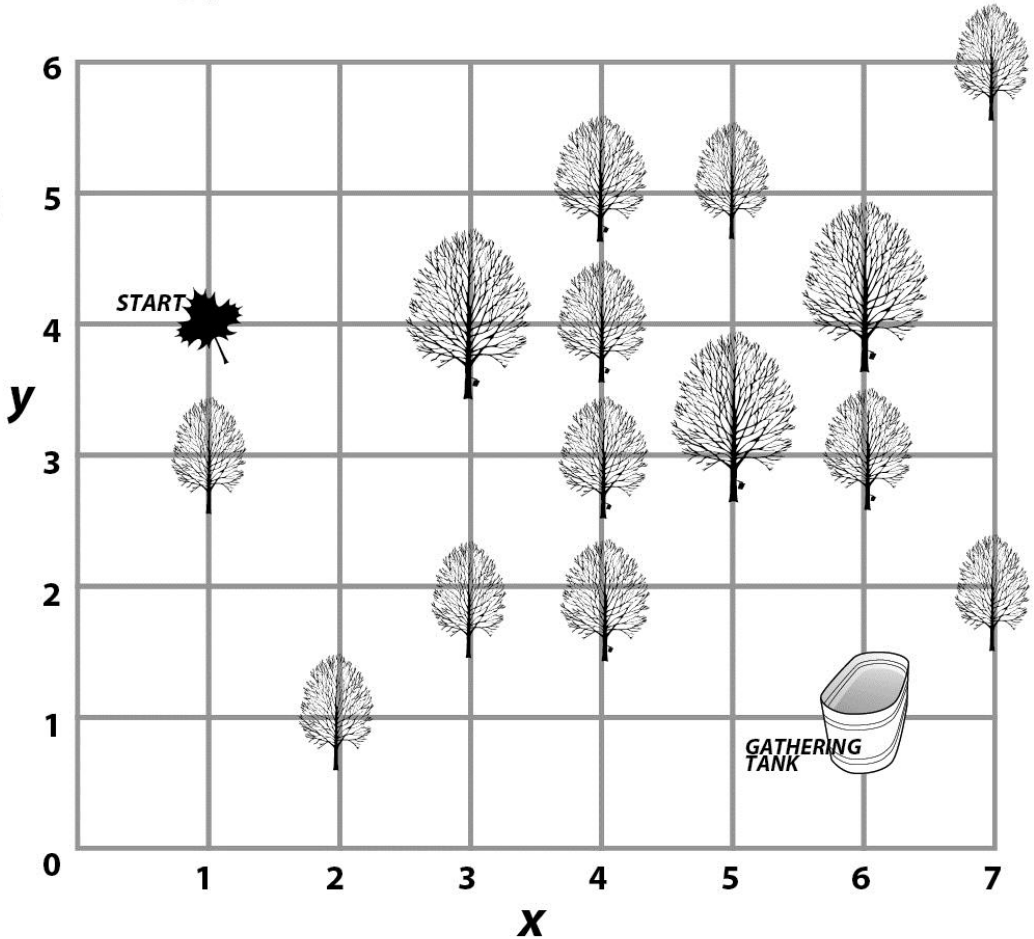

Help Amber collect the maple sap and take it to the collecting tank. Plot the coordinates listed below on the map, then draw a line between each point. Also, write the coordnates for both the beginning point and the ending point. Remember the first number is for ***x***, the second number for ***y***.

Start: _____ , _____
1. 4, 5
2. 3, 4
3. 4, 4
4. 4, 3
5. 4, 2
6. 5, 3
7. 6, 4
8. 6, 3
Tank: _____ , _____

Maple Production - Sensory Words for the Sugarhouse

Name _____

Good writers use sensory words describing something according to one or more of our five senses: taste, touch, sight, sound, smell.

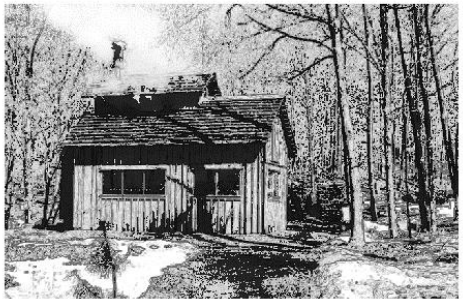

Sort each sensory word below according to its related sense. Write it in the correct box.

fragrant	mapley	cloudy	voices	salty
hot	humming	rough	colorful	roar
sweet	shiny	smokey	sticky	aroma

TASTE

_____
_____
_____

TOUCH

_____
_____
_____

SIGHT

_____
_____
_____

SOUND

_____
_____
_____

SMELL

_____
_____
_____

Maple Production - Photosynthesis

Name _____

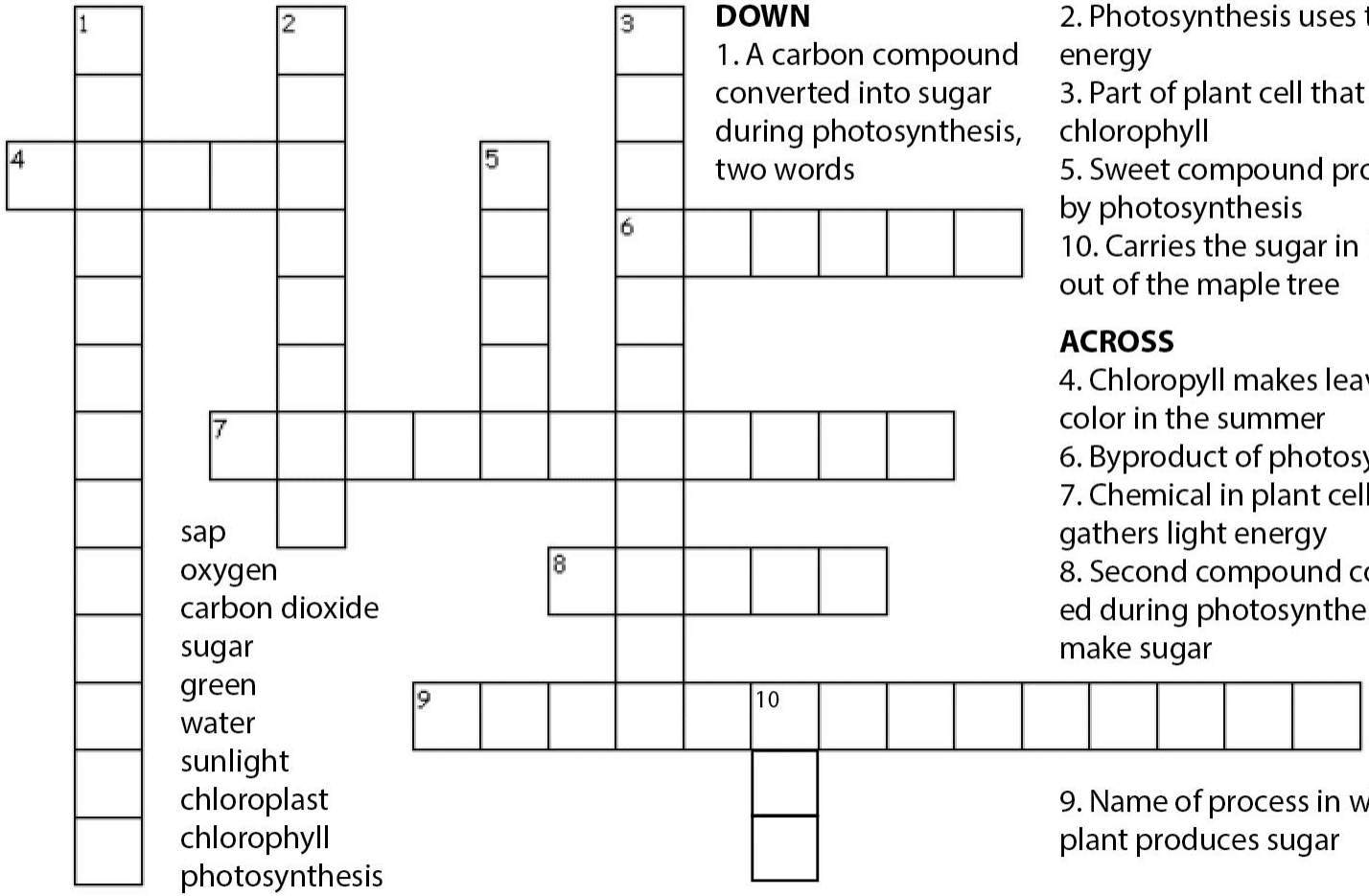

The sugar in maple syrup comes from photsynthesis that happened in the leaf the summer before. Complete the crossword puzzle using words from the list for your answers.

DOWN

1. A carbon compound converted into sugar during photosynthesis, two words
2. Photosynthesis uses this energy
3. Part of plant cell that holds chlorophyll
5. Sweet compound produced by photosynthesis
10. Carries the sugar in liquid out of the maple tree

ACROSS

4. Chloropyll makes leaves this color in the summer
6. Byproduct of photosynthesis
7. Chemical in plant cell that gathers light energy
8. Second compound converted during photosynthesis to make sugar
9. Name of process in which plant produces sugar

sap
oxygen
carbon dioxide
sugar
green
water
sunlight
chloroplast
chlorophyll
photosynthesis

Maple Production - Photosynthesis

Name _____

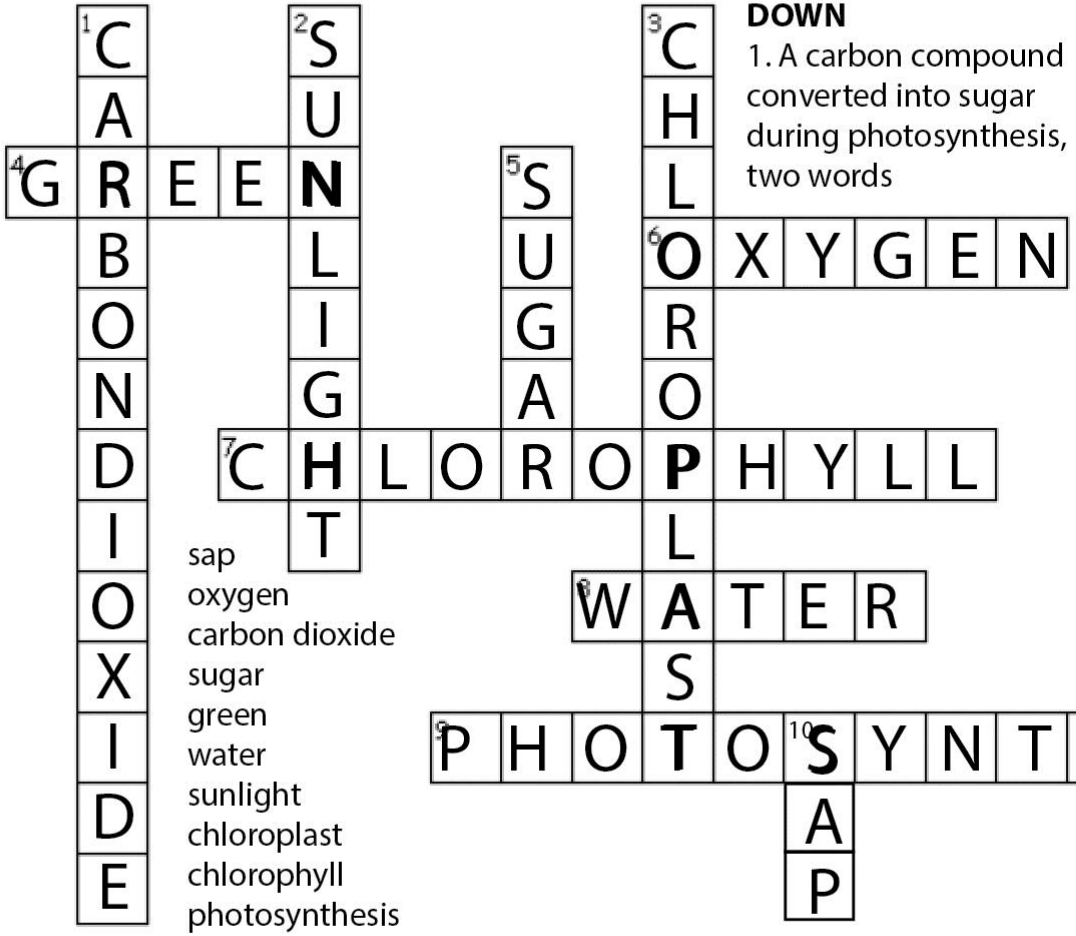

The sugar in maple syrup comes from photsynthesis that happened in the leaf the summer before. Complete the crossword puzzle using words from the list for your answers.

sap
oxygen
carbon dioxide
sugar
green
water
sunlight
chloroplast
chlorophyll
photosynthesis

DOWN

1. A carbon compound converted into sugar during photosynthesis, two words
2. Photosynthesis uses this energy
3. Part of plant cell that holds chlorophyll
5. Sweet compound produced by photosynthesis
10. Carries the sugar in liquid out of the maple tree

ACROSS

4. Chloropyll makes leaves this color in the summer
6. Byproduct of photosynthesis
7. Chemical in plant cell that gathers light energy
8. Second compound converted during photosynthesis to make sugar
9. Name of process in which plant produces sugar

Maple Production - Practice Coordinates

Name _____

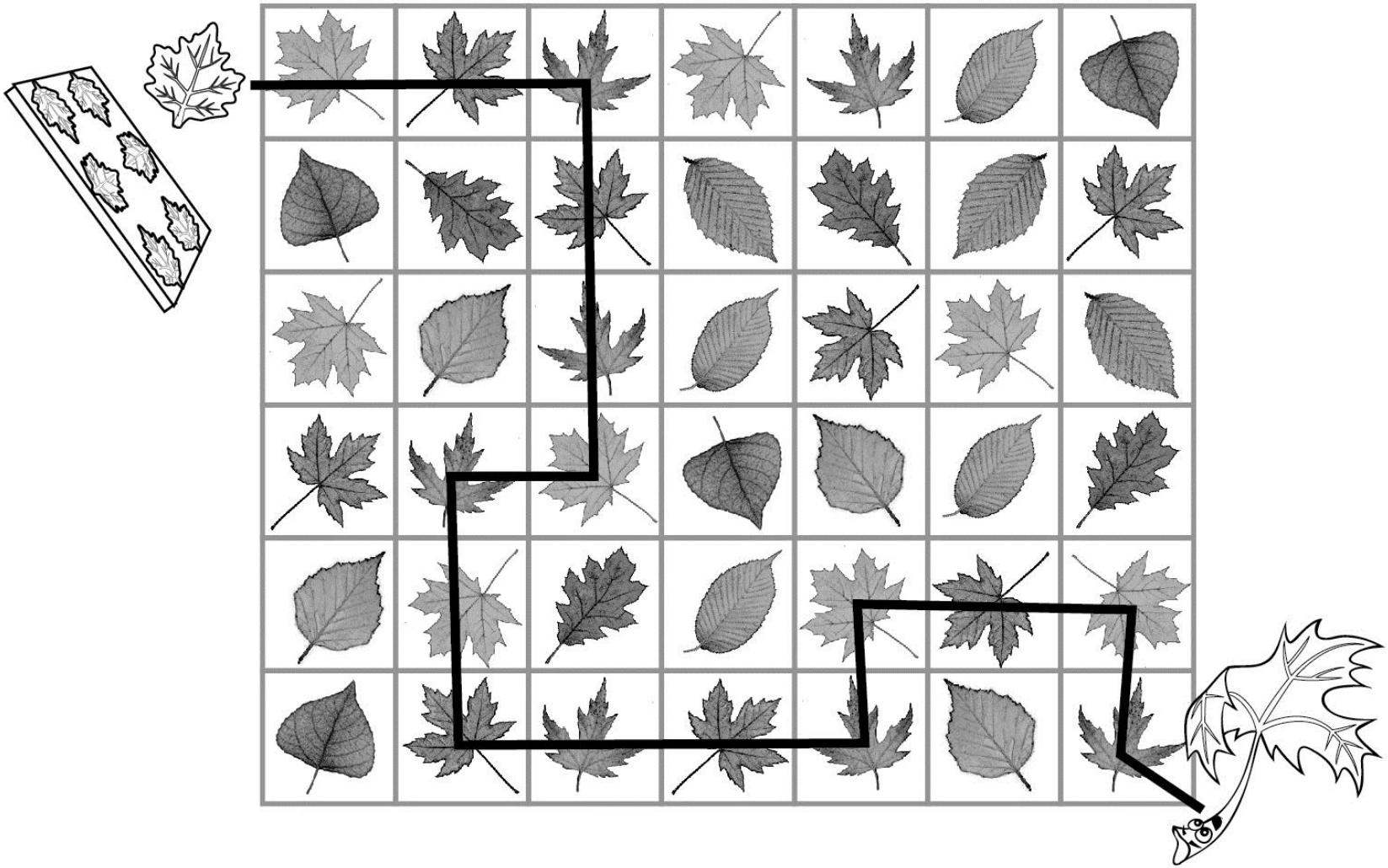

Follow the maple leaf candy from its mold to the hungry leaf waiting to for a sweet treat.
Only move through the squares with maple leaves to make your way through the maze.

Maple Production - Practice Coordinates

Name _____

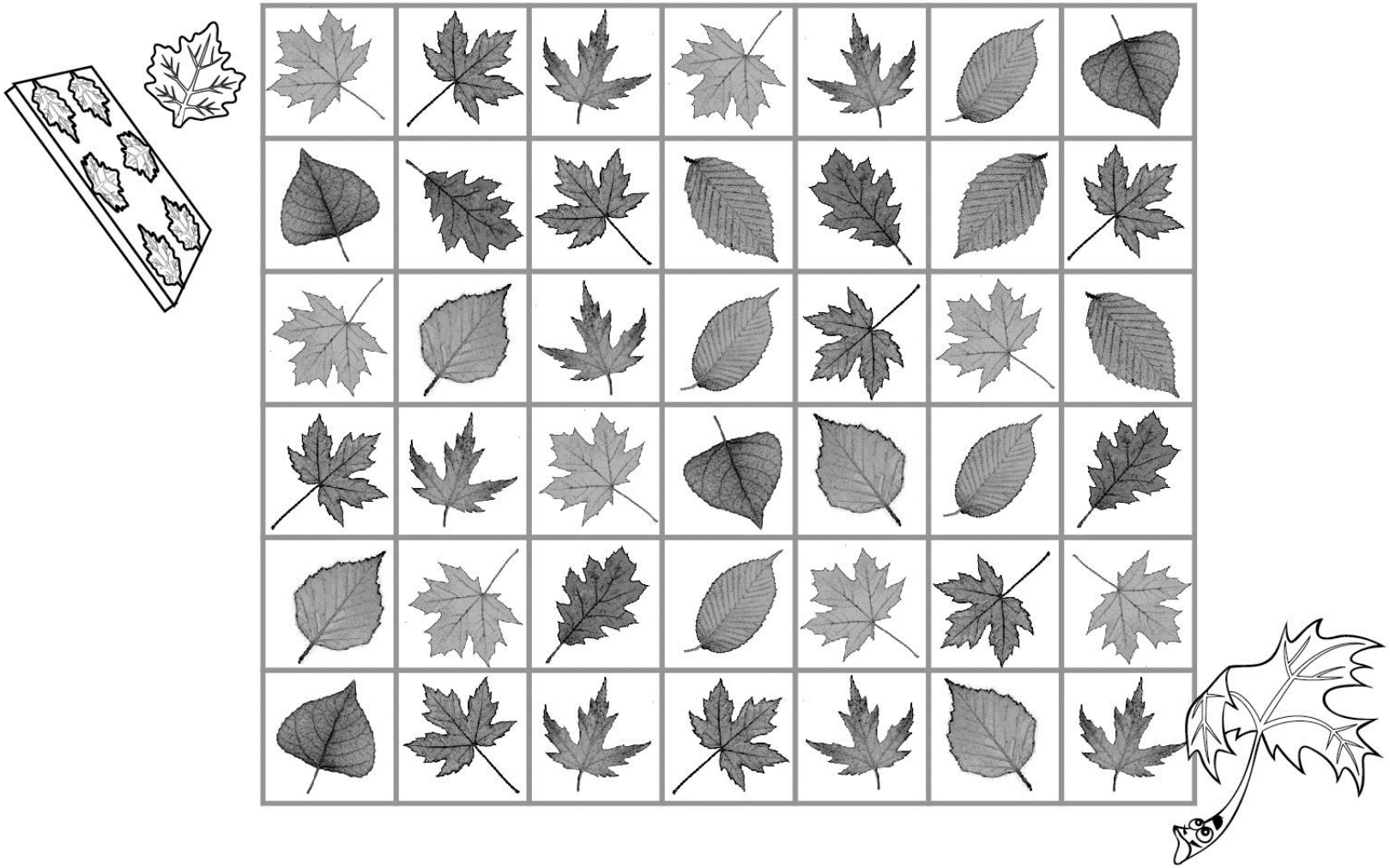

Follow the maple leaf candy from its mold to the hungry leaf waiting for a sweet treat.
Only move through the squares with maple leaves to make your way through the maze.

Maple Production - Hidden in the Sugarhouse

Name _____

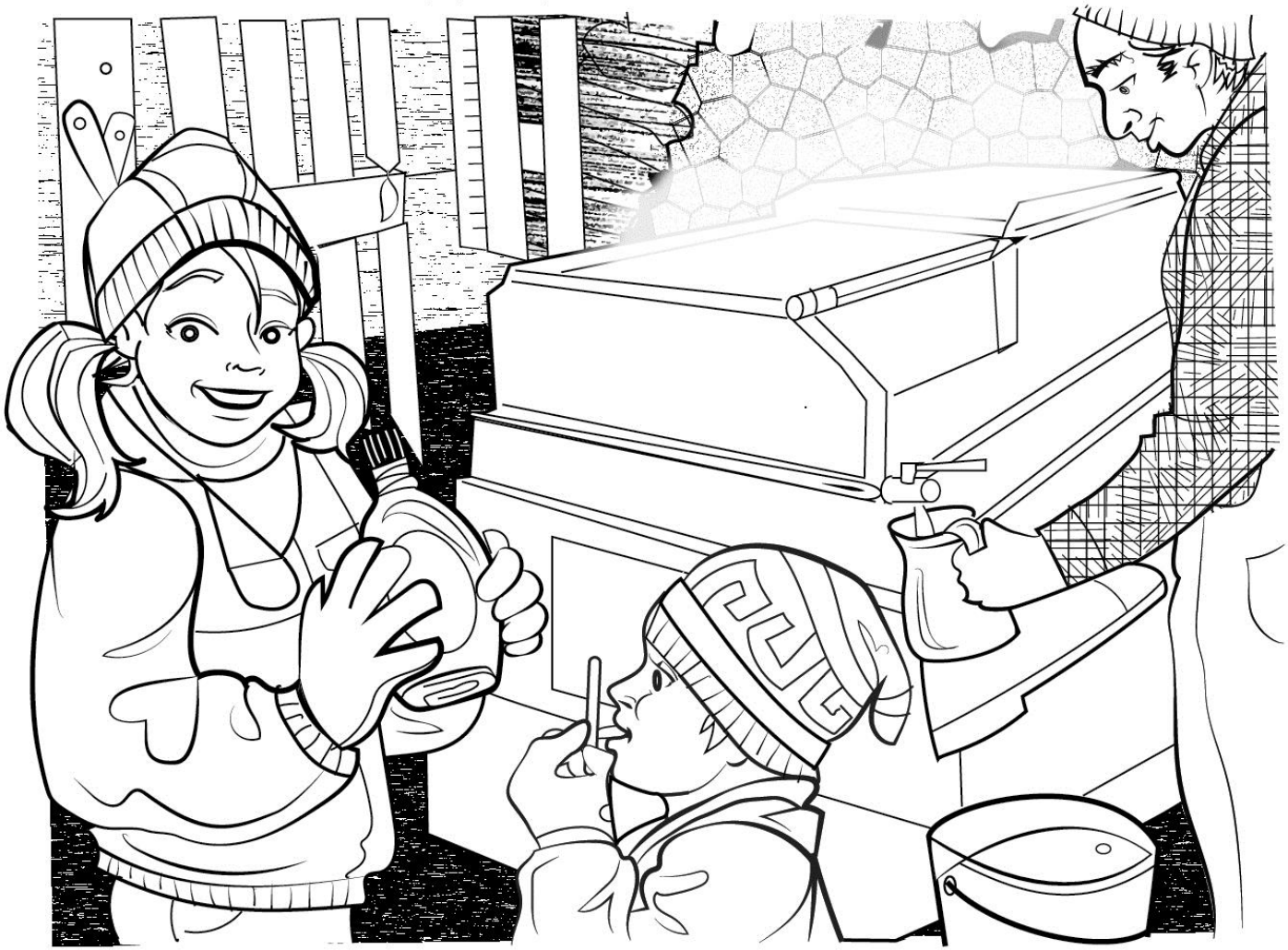

Find the following hidden objects in the picture below: banana, pencil, paintbrush, heart, needle, fish, toothbrush, bell, paper clip, ruler, shoe, ice cream cone, candle

Maple Production - Hidden in the Sugarhouse

Name _____

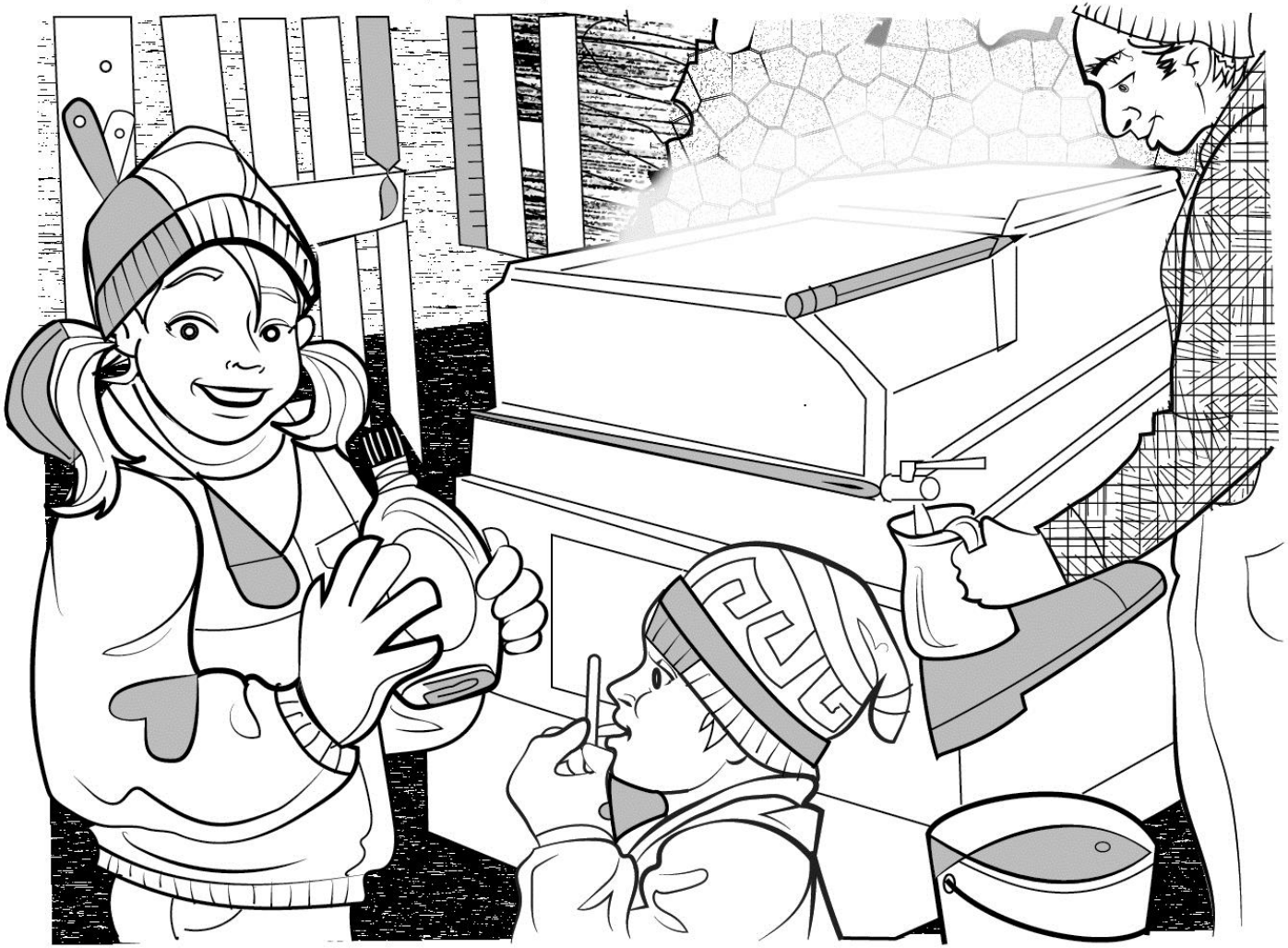

Find the following hidden objects in the picture below: banana, pencil, paintbrush, heart, needle, fish, toothbrush, bell, paper clip, ruler, shoe, ice cream cone, candle