4.3 Areas of Trapezoids

Essential Question How can you derive a formula for the area of a trapezoid?

1 ACTIVITY: Deriving the Area Formula of a Trapezoid

Work with a partner. Use a piece of centimeter grid paper.

a.

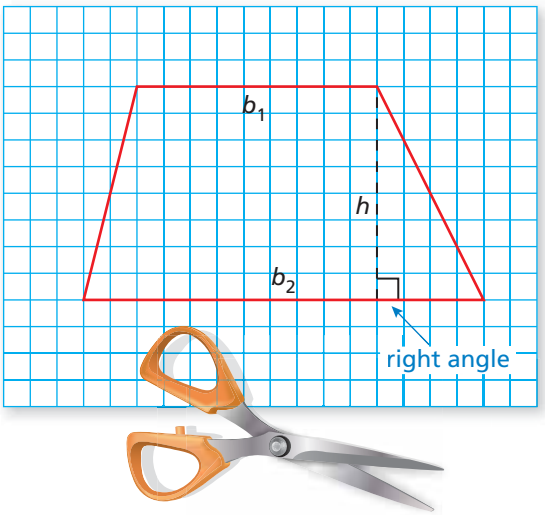

Draw *any* trapezoid so that its base lies on one of the horizontal lines of the paper.

b. Estimate the area of your trapezoid (in square centimeters) by counting unit squares.

Area ≈ _____ Estimate

c. Label the height and the bases *inside* the trapezoid.

d.

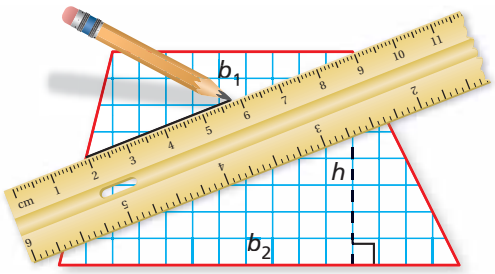

Cut out the trapezoid. Mark the midpoint of the side opposite the height. Draw a line from the midpoint to the opposite upper vertex.

e.

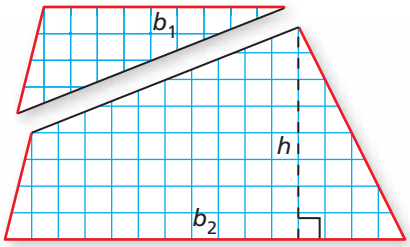

Cut along the line. You will end up with a triangle and a quadrilateral. Arrange these two figures to form a figure whose area you know.

f. Use your result to write a *formula* for the area of a trapezoid.

Area = _____ Formula

g. Use your formula to find the area of your trapezoid (in square centimeters).

Area = _____ Exact Area

h. Compare this area with your estimate in part (b).

Geometry

In this lesson, you will
- find areas of trapezoids.
- solve real-life problems.

2 ACTIVITY: Writing a Math Lesson

Work with a partner. Use your results from Activity 1 to write a lesson on finding the area of a trapezoid.

Math Practice

Use Clear Definitions

Do your steps for the *Key Idea* help another person understand how to solve the problem? Do the examples follow your steps?

Describe steps you can use to find the area of a trapezoid.

Write two examples for finding the area of a trapezoid. Include a drawing for each.

Write two exercises for finding the area of a trapezoid. Include an answer sheet.

Area of a Trapezoid

Key Idea Use the following steps to find the area of a trapezoid.

1.
2.
3.

Examples

a. b.

Exercises

Find the area.

1. 2.

What Is Your Answer?

3. **IN YOUR OWN WORDS** How can you derive a formula for the area of a trapezoid?

4. In this chapter, you used deductive reasoning to derive new area formulas from area formulas you have already learned. Describe a real-life career in which deductive reasoning is important.

Practice Use what you learned about the areas of trapezoids to complete Exercises 4–6 on page 170.

4.3 Lesson

Check It Out
Lesson Tutorials
BigIdeasMath.com

Key Idea

Area of a Trapezoid

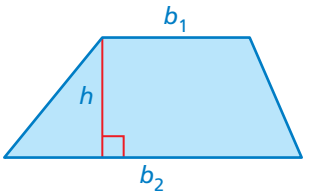

Words The area A of a trapezoid is one-half the product of its height h and the sum of its bases b_1 and b_2.

Algebra $A = \frac{1}{2}h(b_1 + b_2)$

EXAMPLE 1 Finding Areas of Trapezoids

Find the area of each trapezoid.

a.

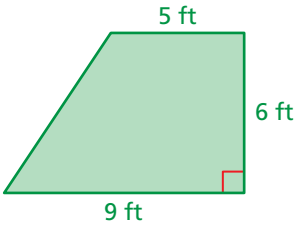

$A = \frac{1}{2}h(b_1 + b_2)$ Write formula.

$= \frac{1}{2}(6)(5 + 9)$ Substitute.

$= \frac{1}{2}(6)(14)$ Add.

$= 42$ Multiply.

The area of the trapezoid is 42 square feet.

b.

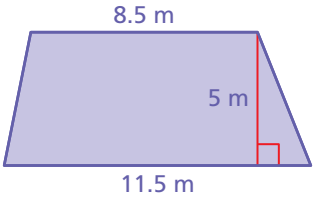

$A = \frac{1}{2}h(b_1 + b_2)$

$= \frac{1}{2}(5)(8.5 + 11.5)$

$= \frac{1}{2}(5)(20)$

$= 50$

The area of the trapezoid is 50 square meters.

On Your Own

Now You're Ready
Exercises 7–9

Find the area of the trapezoid.

1.

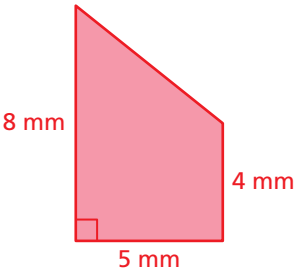

2.

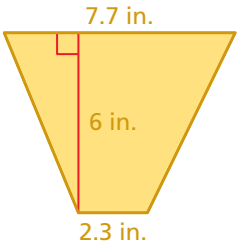

EXAMPLE 2

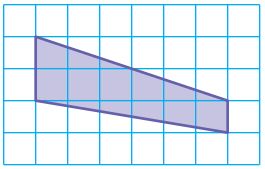

Finding the Area of a Trapezoid on a Grid

What is the area of the trapezoid?

Ⓐ 6 units^2 Ⓑ 7 units^2 Ⓒ 9 units^2 Ⓓ 12 units^2

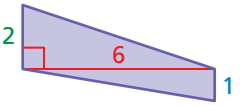

Count grid lines to find the dimensions. The height h is 6 units, base b_1 is 1 unit, and base b_2 is 2 units.

$$A = \frac{1}{2}h(b_1 + b_2) \quad \text{Write formula.}$$

$$= \frac{1}{2}(6)(1 + 2) \quad \text{Substitute values.}$$

$$= \frac{1}{2}(6)(3) \quad \text{Add.}$$

$$= 9 \quad \text{Multiply.}$$

The area of the trapezoid is 9 square units. The correct answer is Ⓒ.

EXAMPLE 3 Real-Life Application

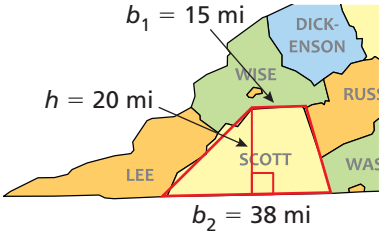

You can use a trapezoid to approximate the shape of Scott County, Virginia. The population is about 23,200. About how many people are there per square mile?

Find the area of Scott County.

$$A = \frac{1}{2}h(b_1 + b_2) \quad \text{Write formula for area of a trapezoid.}$$

$$= \frac{1}{2}(20)(15 + 38) \quad \text{Substitute 20 for } h\text{, 15 for } b_1\text{, and 38 for } b_2.$$

$$= \frac{1}{2}(20)(53) = 530 \quad \text{Simplify.}$$

The area of Scott County is about 530 square miles. Divide the population by the area to find the number of people per square mile.

So, there are about $\frac{23{,}200 \text{ people}}{530 \text{ mi}^2} \approx 44$ people per square mile.

On Your Own

Now You're Ready
Exercises 11–13

3.

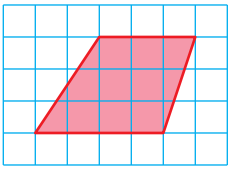

Find the area of the trapezoid.

4. **WHAT IF?** In Example 3, the population of Scott County decreases by 550. By how much does the number of people per square mile change? Explain.

4.3 Exercises

Check It Out
Help with Homework
BigIdeasMath.com

Vocabulary and Concept Check

1.

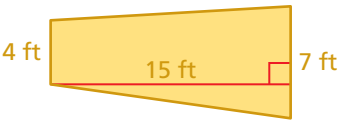

VOCABULARY Identify the bases and the height of the trapezoid.

2. **REASONING** What measures do you need to find the area of a trapezoid?

3. **WHICH ONE DOESN'T BELONG?** Which one does *not* belong with the other three? Explain your reasoning.

$\frac{1}{2}bh$ $\quad$ ℓw $\quad$ $2\ell + 2w$ $\quad$ $\frac{1}{2}h(b_1 + b_2)$

Practice and Problem Solving

Find the area of the trapezoid.

4. $b_1 = 4, b_2 = 8, h = 2$

5. $b_1 = 5, b_2 = 7, h = 4$

6. $b_1 = 12, b_2 = 6, h = 3$

1 7.

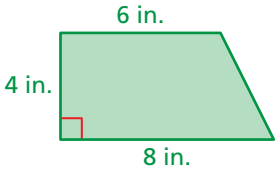

8.

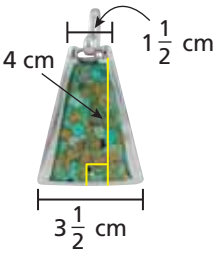

9.

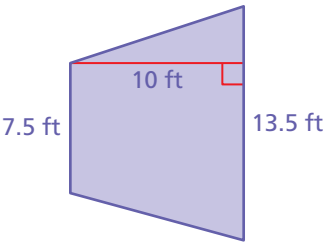

10.

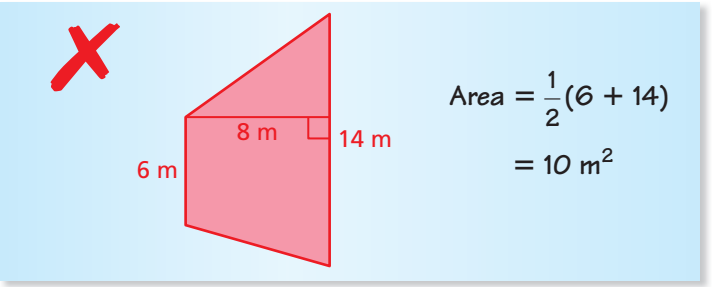

ERROR ANALYSIS Describe and correct the error in finding the area of the trapezoid.

Find the area of the trapezoid.

2 11.

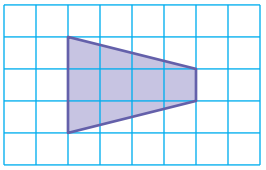

12.

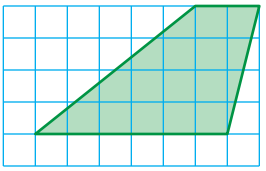

13.

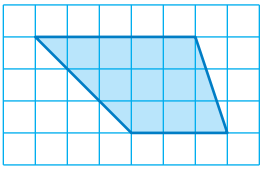

14.

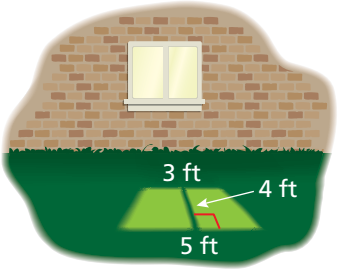

LIGHT Light shines through a window. What is the area of the trapezoid-shaped region created by the light?

Find the area of a trapezoid with height h and bases b_1 and b_2.

15. $h = 6$ in.
$b_1 = 9$ in.
$b_2 = 11$ in.

16. $h = 22$ cm
$b_1 = 10.5$ cm
$b_2 = 12.5$ cm

17. $h = 12$ mi
$b_1 = 5.6$ mi
$b_2 = 7.4$ mi

18. $h = 14$ m
$b_1 = 21$ m
$b_2 = 22$ m

19.

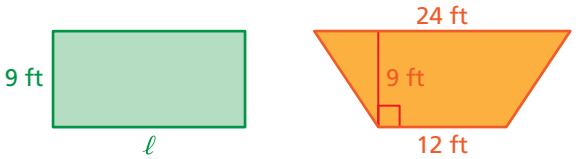

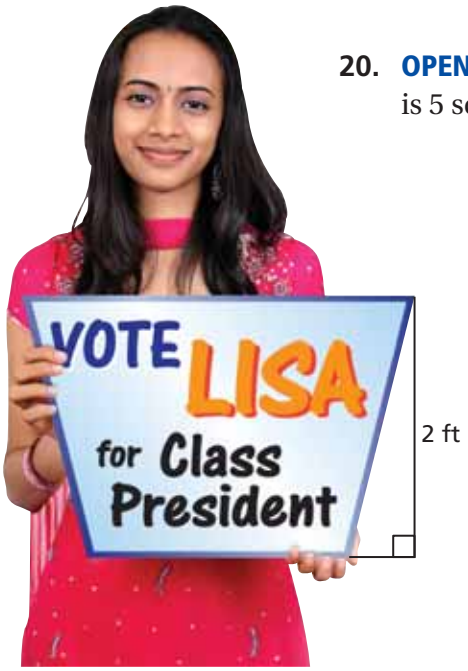

REASONING The rectangle and the trapezoid have the same area. What is the length ℓ of the rectangle?

20. **OPEN-ENDED** The area of the trapezoidal student election sign is 5 square feet. Find two possible values for each base length.

21.

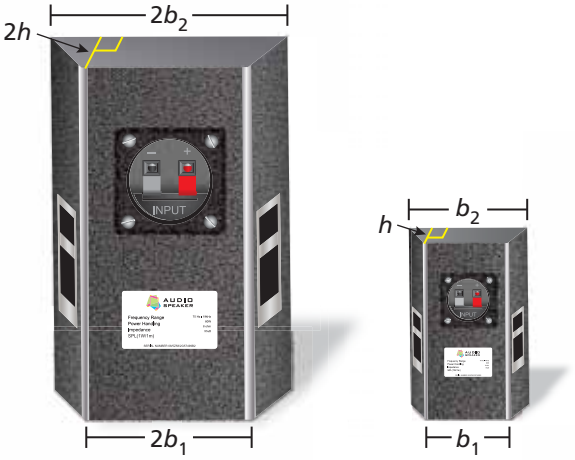

AUDIO How many times greater is the area of the floor covered by the larger speaker than by the smaller speaker?

22.

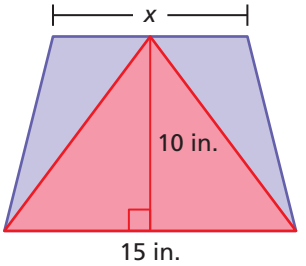

Critical Thinking The triangle and the trapezoid share a 15-inch base and a height of 10 inches.

a. The area of the trapezoid is less than twice the area of the triangle. Find the values of x. Explain your reasoning.

b. Can the area of the *trapezoid* be exactly twice the area of the triangle? Explain your reasoning.

Fair Game Review What you learned in previous grades & lessons

Plot the ordered pair in a coordinate plane. *(Skills Review Handbook)*

23. (5, 0) **24.** (2, 4) **25.** (0, 3) **26.** (6, 1)

27. **MULTIPLE CHOICE** Which expression represents "6 more than x"? *(Section 3.2)*

Ⓐ $6 - x$ Ⓑ $6x$ Ⓒ $x + 6$ Ⓓ $\frac{6}{x}$