CARMEL
JAMMU
BELIEF ENHANCES LIFE

HOLIDAYS HOMEWORK
(2021-22)

CLASS:-VI

Holidays are a well deserved opportunity to relax and rewind by indulging in activities that are pleasurable at the same time educative. It is a sincere request to all to complete holiday assignment on time. Engage yourself whole heartedly as you will learn a lot through it.

HERE ARE FEW TIPS FOR YOU TO FOLLOW:-

- Revise the entire syllabus done in the class. **Homework should be done on A4 size sheets in your handwriting and maintain a file of it.**
- **Do any two activities or as mentioned.**
- Get up early in the morning and pray.
- Keep your room clean and well organised.
- Assign a permanent place and work time.
- Play indoor games.
- Help your mother, do small household work like dusting, serving water, watering plants and so on.

NOTE:-

METHOD OF SUBMISSION –

1. MAKE A PDF OF YOUR HANDWRITTEN WORK.

2. SEND THE VIDEOS, PHOTOS OR PDF TO THE CONCERED (SUBJECT) TEACHERS EMAIL ID.

CARMEL
JAMMU
BELIEF ENHANCES LIFE

HOLIDAYS HOMEWORK
(2021-22)

CLASS:-VI

SOCIAL STUDIES

Activity 1- Make a model of any monument. Decorate it with waste material.

Activity 2- Name the following:
A. Five countries through which the Equator passes.
B. Two countries through which the Tropic of Cancer passes.
C. Five countries through which the Prime Meridian passes.
D. Two countries through which theTropic of Capricorn passes.
(Take the help of lesson no. 2 and this Video https://youtu.be/JI1Q5sVtuZw)

Activity 3- On a chart paper draw, colourful diagrams of the tools and weapons of early man.

Activity 4- Make a collage highlighting cultural heritage of India.

Activity 5- Collect some coins used by your great grandparents, parents and you, make a comparative study. List your observation and paste the coins or pictures of coins on a chart paper and write type, shape of currency, script, metal and the year in which coins minted.
(Take help of this video https://youtu.be/nME_72v1EH8)

Note: Do any three questions of your choice. (Question no. 2 is compulsory for all.)

URDU

Choose one of the following to make a couplet:-

- Corona
- National Integration
- Education

کرونا پر، تعلیم پر، یا پھر کسی قومی یکجہتی پر اپنی دس لائنیں لکھیں۔

CARMEL JAMMU
BELIEF ENHANCES LIFE

HOLIDAYS HOMEWORK (2021-22)

CLASS:-VI

MATHS

Activity- Collect information of how many COVID-19 cases currently active in the given below states/UTs of India. Do this activity on A4 sheets.

States/UTs: Delhi, Maharashtra, UP, Uttrakhand and Jammu and Kashmir.

a) Write the number of Active COVID cases according to international place value system

b) Write the successor and predecessor of number of cases in the given below table.

State/UTs	Active COVID cases	Successor	Predecessor
Delhi			
Maharashtra			
UP			
Uttarakhand			
Jammu and Kashmir			

c)

12	+		=	36				
		÷		÷				+
	-		=	4				23
x		=		=		÷		=
		6			x	5	=	
=						=		
56		20	-		=	11		3
		+		x				x
84	÷		=					13
		=		=				=
				63	-		=	

CARMEL JAMMU
BELIEF ENHANCES LIFE

HOLIDAYS HOMEWORK (2021-22)

CLASS:-VI

MATHS WORKSHEET

I. Multiple Choice Questions

1. 3×10000+0×1000+8×100+0×10+7×13×10000+0×1000+8×100+0×10+7×1 is same as
   a) 30087 c) 3807
   b) 30807 d) 3087
2. 1 billion is equal to
   a) 100 millions c) 1000 lakhs
   b) 10 millions d) 10000 lakhs
3. Which of the following numbers in Roman Numerals is incorrect?
   a) LXII c) LC
   b) XCI d) XLIV

II. Fill in the blanks

4. In Indian System of Numeration, the number 61711682 is written, using commas, as _____.
5. The smallest 4 digit number with different digits is _____ .

III. Solve following Problems

6. Population of Agra and Aligarh districts in the year 2001 was 36,20, 436 and 29,92,286, respectively. What was the total population of the two districts in that year?
7. In one state, the number of bicycles sold in the year 2002-2003 was 7,43,000. In the year 2003-2004, the number of bicycles sold was 8,00,100. In which year were more bicycles sold? and how many more?
8. The town newspaper is published every day. One copy has 12 pages. Everyday 11,980 copies are printed. How many total pages are printed everyday?
9. The number of sheets of paper available for making notebooks is 75,000. Each sheet makes 8 pages of a notebook. Each notebook contains 200 pages. How many notebooks can be made from the paper available?
10. Insert comas in appropriate place and write following numbers according to Indian and international system.
    a) 1900218 b) 50500401 c) 20600800

Note: - Kindly do the worksheet on the class notebook.

CARMEL JAMMU
BELIEF ENHANCES LIFE

HOLIDAYS HOMEWORK (2021-22)

CLASS:-VI

HINDI

1. भारत के मानचित्र में पूर्वोत्तर राज्य को दर्शाकर वहां की राजधानियों ,भाषा, खानपान ,त्योहारों एवं प्रमुख पर्यटन स्थलों का उल्लेख कीजिए।
2. अपने बचपन से आज तक जितनी भी तस्वीरें आपके पास हैं सभी लेकर एक कोलाज तैयार करें।
3. भारत के विविध त्योहारों की जानकारी एकत्रित करके परियोजना कॉपी पर एक निबंध लिखिए हो सके तो चित्र भी चिपकाइए।

Extra Work

a) पाठ-15 वाक्यांशों के लिए एक शब्द 1 से लेकर 18 तक याद करें।
b) पर्यायवाची शब्द 1 से 25 तक याद करें।
c) विलोम 1 से 25 तक याद करें।
d) शब्द अनेकार्थी शब्द 1 से 11 तक याद करें।
e) सम श्रुति भिन्नार्थक शब्द 1 से 15 तक याद करें।
f) पाठ 16 मुहावरे 1 से 30 तक याद करें।
g) हिंदी पाठमाला:- पाठ 4और 5 पढ़िए और उनके शब्द अर्थ याद कीजिए।

DOGRI

1. कोईइक डोगरीगीतलिखियै ओह्दा हिंदीच मतलबलिखो।
2. जम्मूच नराते कि' यां मनाएजंदे न ? इक अनछेद लिखो।
3. दस्सें फलें दे चित्तर समेत डोगरीच नांऽ लिखो।

Extra Work

पढ़ाया गेदा पाठ्यक्रम याद करो ।

नोट – पैह्ले त्र' ऊं सुआलें चा अपनी दिलचस्पी मताबक इक सुआल उप्पर कम्म करना ऐ ।

CARMEL
JAMMU
BELIEF ENHANCES LIFE

HOLIDAYS HOMEWORK
(2021-22)

CLASS:-VI

ENGLISH

1. Do you know of any 'bridge builders' in your community, state or country? What have they done for the youth?
2. Write any 20 tricky words with colour pencils.
3. Narrate the events of the text in about 250 words. Mention only the main events and use the past tense.

SCIENCE

1. Collect different fabrics from your home and paste them on a A4 sheet of paper.
2. Find out in which states of India, cotton is grown. Write their names on Science notebook.
3. Paste pictures of herbivores, carnivores and omnivores on a piece of chart paper.
4. Make a list of any two food items prepared in your home. Find out the ingredients used to make each of them.

MUSIC

Attempt any 3 of your choice

1. Write and describe 10 Musical Instruments
2. Write 10 Indian Classical Musicians Names
3. Write 1 Patriotic Song
4. Write 1 English Inspirational Song
5. Sing a song or play an instrument, record a video and send

ART

Art- Landscape with poster colour (size½chartpaper)
Craft- 3D painting

CARMEL
JAMMU
BELIEF ENHANCES LIFE

HOLIDAYS HOMEWORK
(2021-22)

CLASS:-VI

COMPUTER

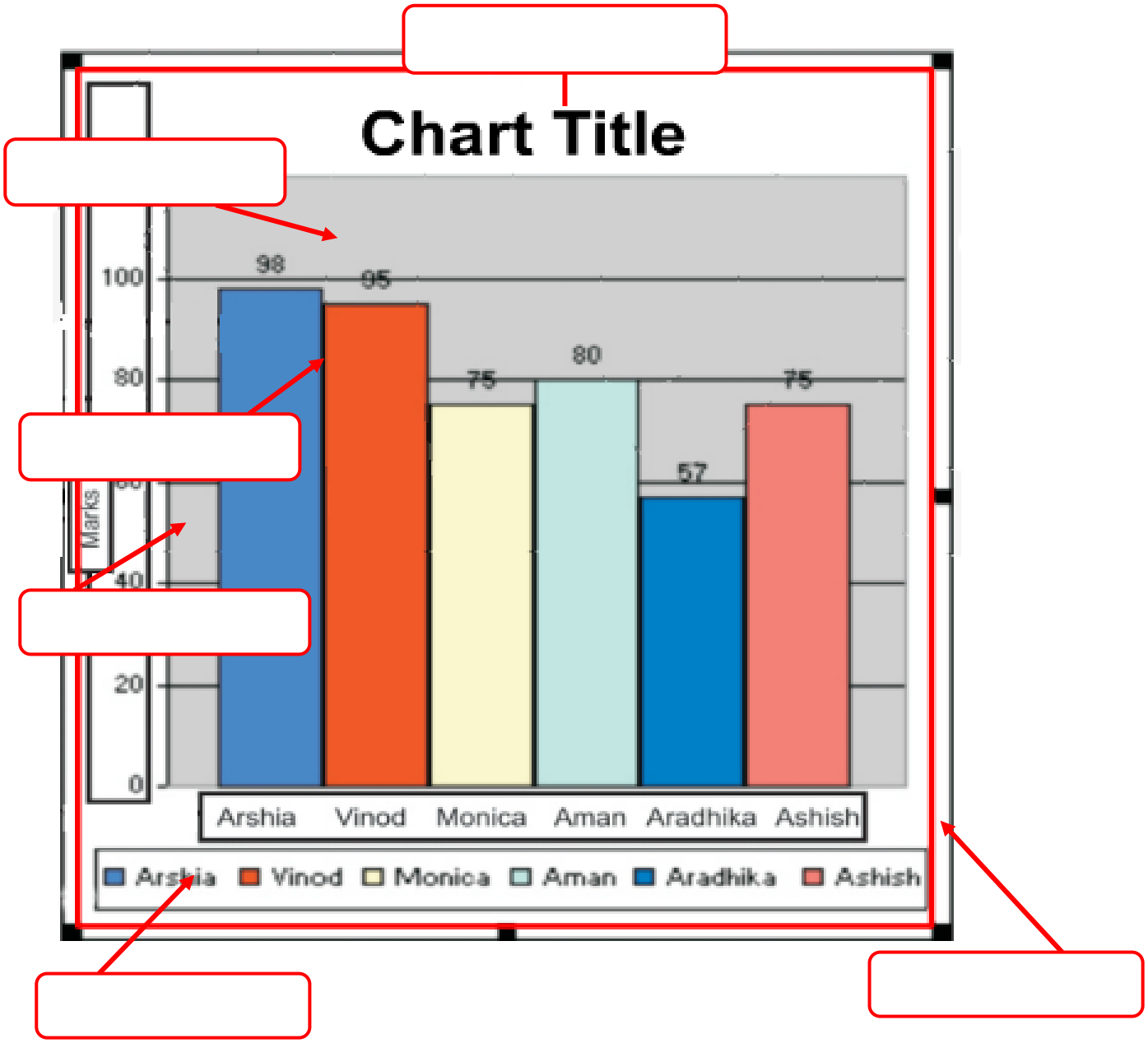

A. Label the components of the chart:

HOLIDAYS HOMEWORK (2021-22)

CLASS:-VI

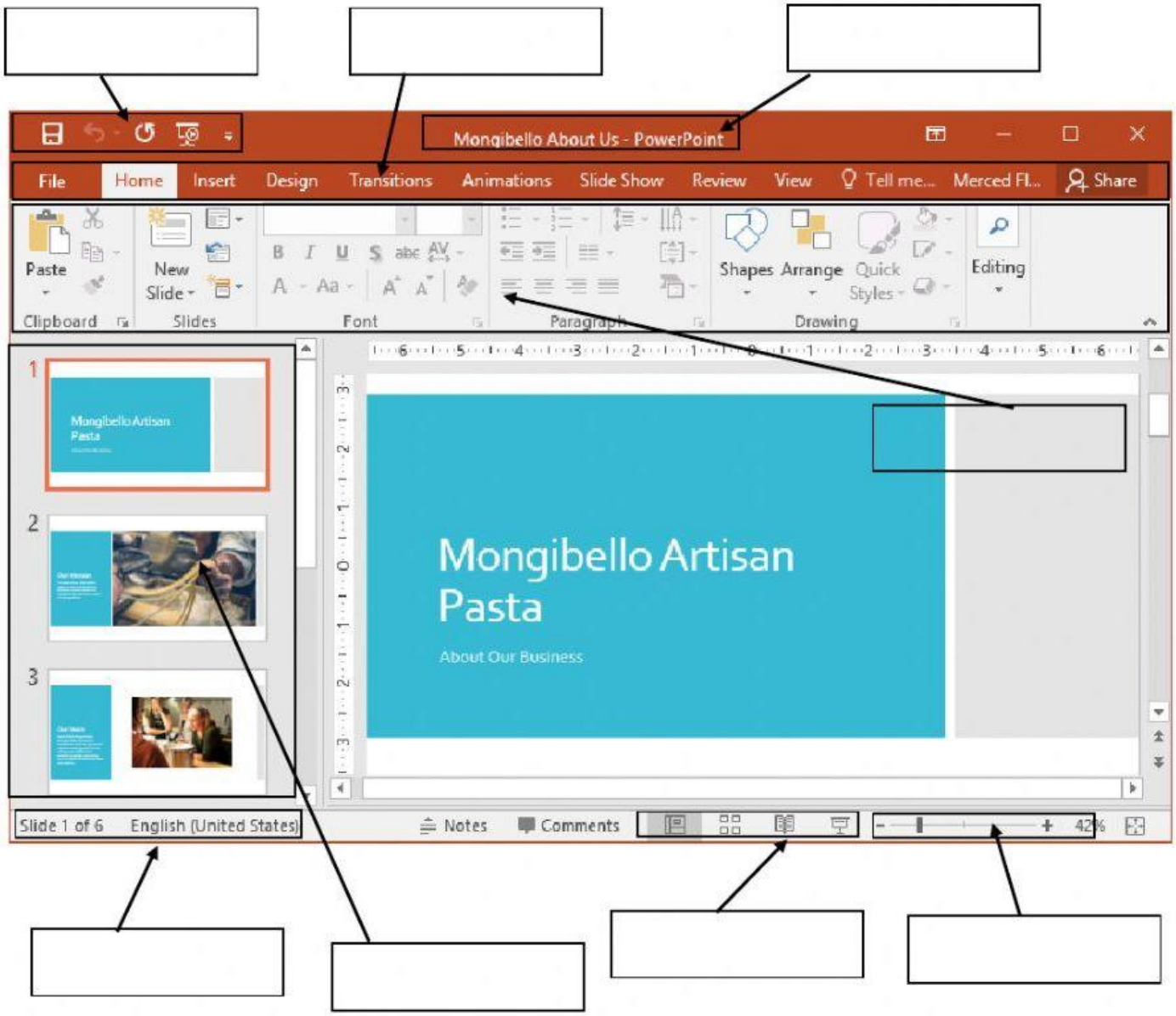

B. Label the MS - PowerPoint Window as per the hints mentioned below:

Title Bar

Zoom

Status Bar

Ribbon

Quick Access Toolbar

Outline Pane

Menu Bar

Document View

HOLIDAYS HOMEWORK (2021-22)

CLASS:-VI

C. MS - PowerPoint tool activity:

Can you match these icons with their correct meaning? Put the correct name on the line of each one of the Icons, then write the letter of the correct toolbar inside each box as you can see below. Guide yourself with the example

1. _PASTE__ H
2. _____ ☐
3. _____ ☐
4. _____ ☐
5. _____ ☐
6. _____ ☐
7. _____ ☐
8. _____ ☐
9. _____ ☐
10. _____ ☐
11. _____ ☐
12. _____ ☐
13. _____ ☐

MEANINGS

a. Cut
b. Justify
c. Size
d. Online Picture
e. Transitions
f. Animations
g. Paste
h. WordArt
i. Organize
j. Copy
k. New slide
l. Bold
m. Pictures

TOOLBAR

H	I	T	A
HOME	INSERT	TRANSITIONS	ANIMATIONS

HOLIDAYS HOMEWORK (2021-22)

CLASS:-VI

D. Create a presentation on "Beautiful Moments during Summer Vacation" of 10 - 15 slides. Those who are not able to do it using PowerPoint will do it in the given format:

Slide No._____

Slide No._____

To learn more about PowerPoint follow the given links:
https://youtu.be/oZ5fiKScdBg
https://youtu.be/ga65aW22GuU