Shapes

From Every Angle

1st GRADE

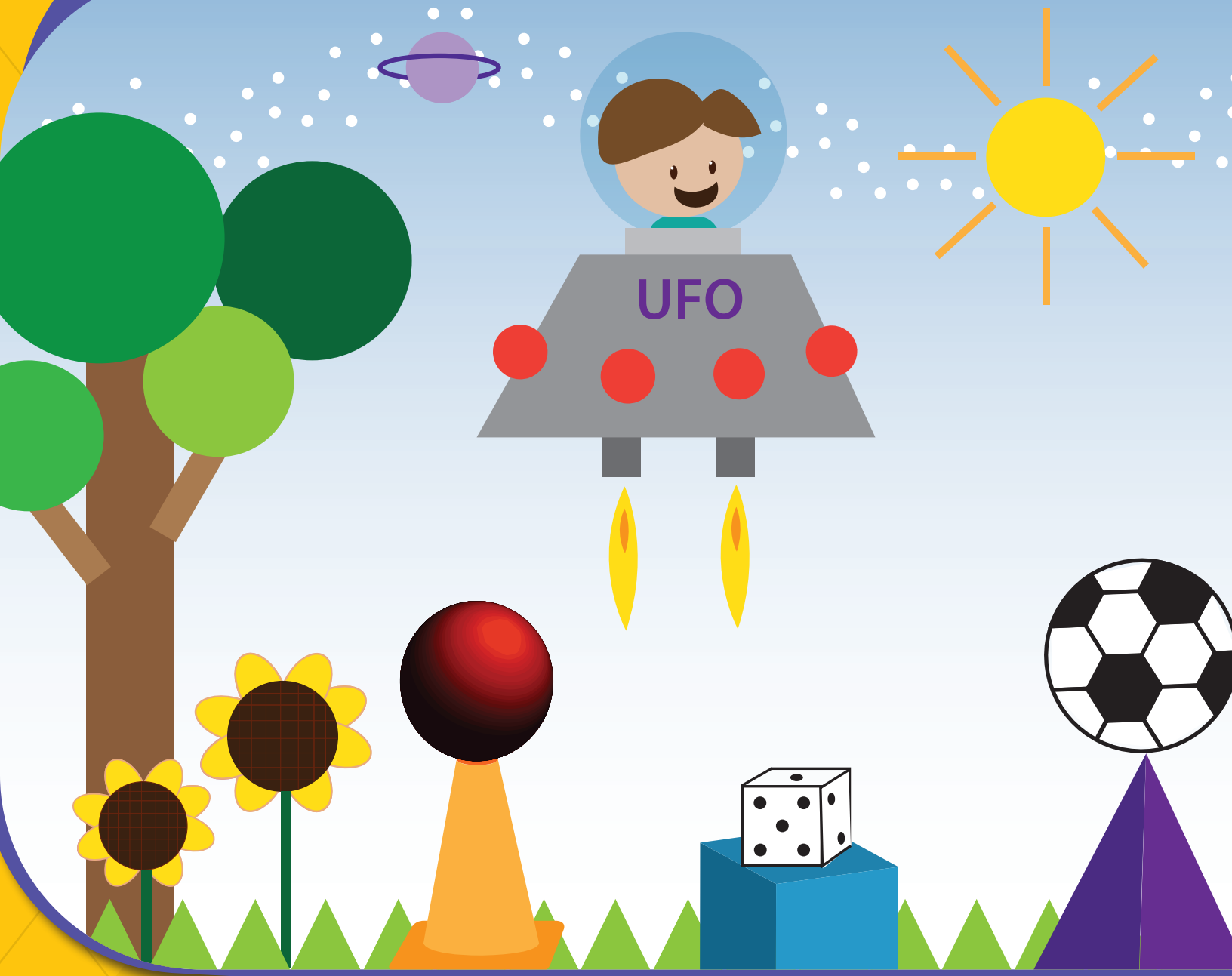

education.com

Table of Contents

Shapes From Every Angle

Do You Know Your Shapes?
Shapes and Pictures
Shapes in Pictures: My Kind of Town
Shapes in Pictures: The Secret Garden
Shapes in Pictures: Out to Space
Shape Challenge
Super Shapes
Shapes Composition
On the Edge
Which Shapes Are Polygons?
Match 3D and 2D
Shape Match #1
Shape Match #2
3-D Match-Up!
3-D Shapes!
Learning About Shape: Cones
Learning About Shape: Cylinders
Cones and Cylinders
Rectangular Prisms and Spheres
Shape Hunt!

Certificate of Completion

Want more workbooks? Join Education.com Plus to save time and money.
http://www.education.com/education-plus/

Copyright © 2012 Education.com. All Rights Reserved

Do You Know Your Shapes?

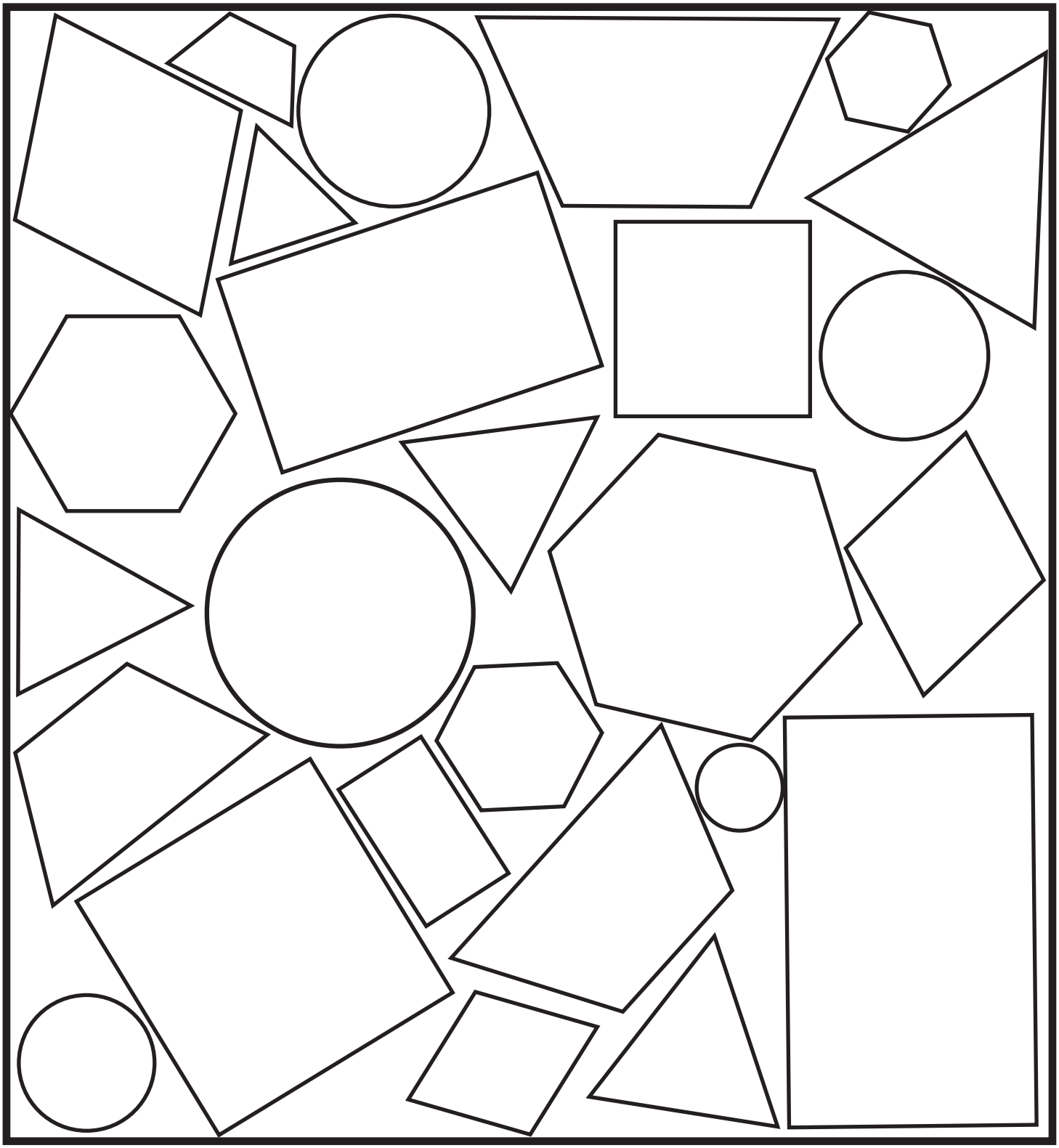

Color all the squares RED. Color all the circles BLUE. Color all the triangles GREEN.
Color all the trapezoids PURPLE. Color all the hexagons YELLOW.
Color all the diamonds PINK. Color all the rectangles ORANGE.

Created by: education.com

Copyright © 2012-2013 by Education.com

More worksheets at www.education.com/worksheets

1st Grade
Math
Geometry

Shapes & Pictures

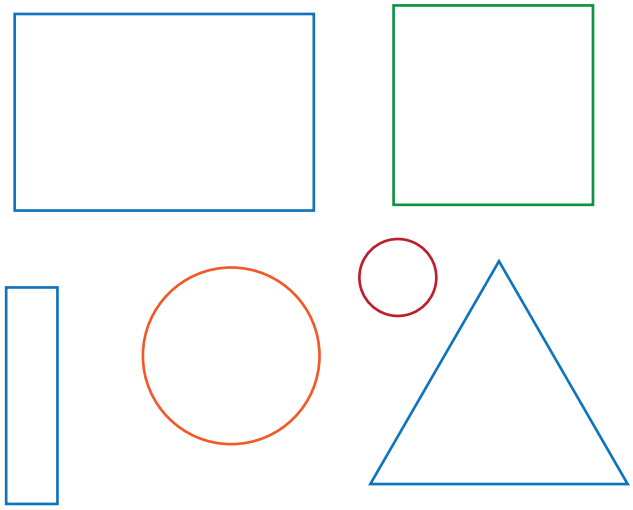

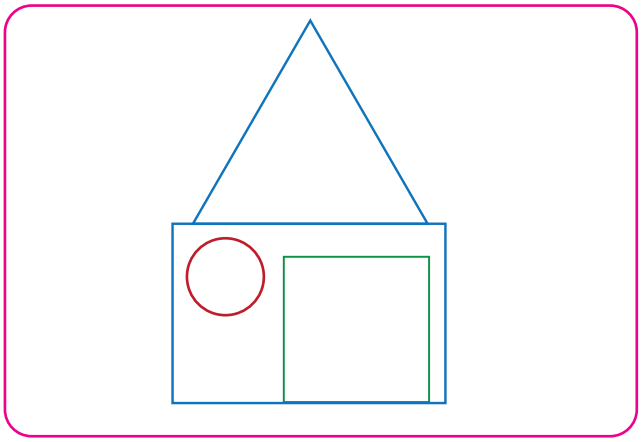

Use the shapes below to draw pictures. See the example.

A house

A cat

A cake

A train

education.com Copyright © 2010-2011 by Education.com

1st Grade Math Geometry

My Kind of Town

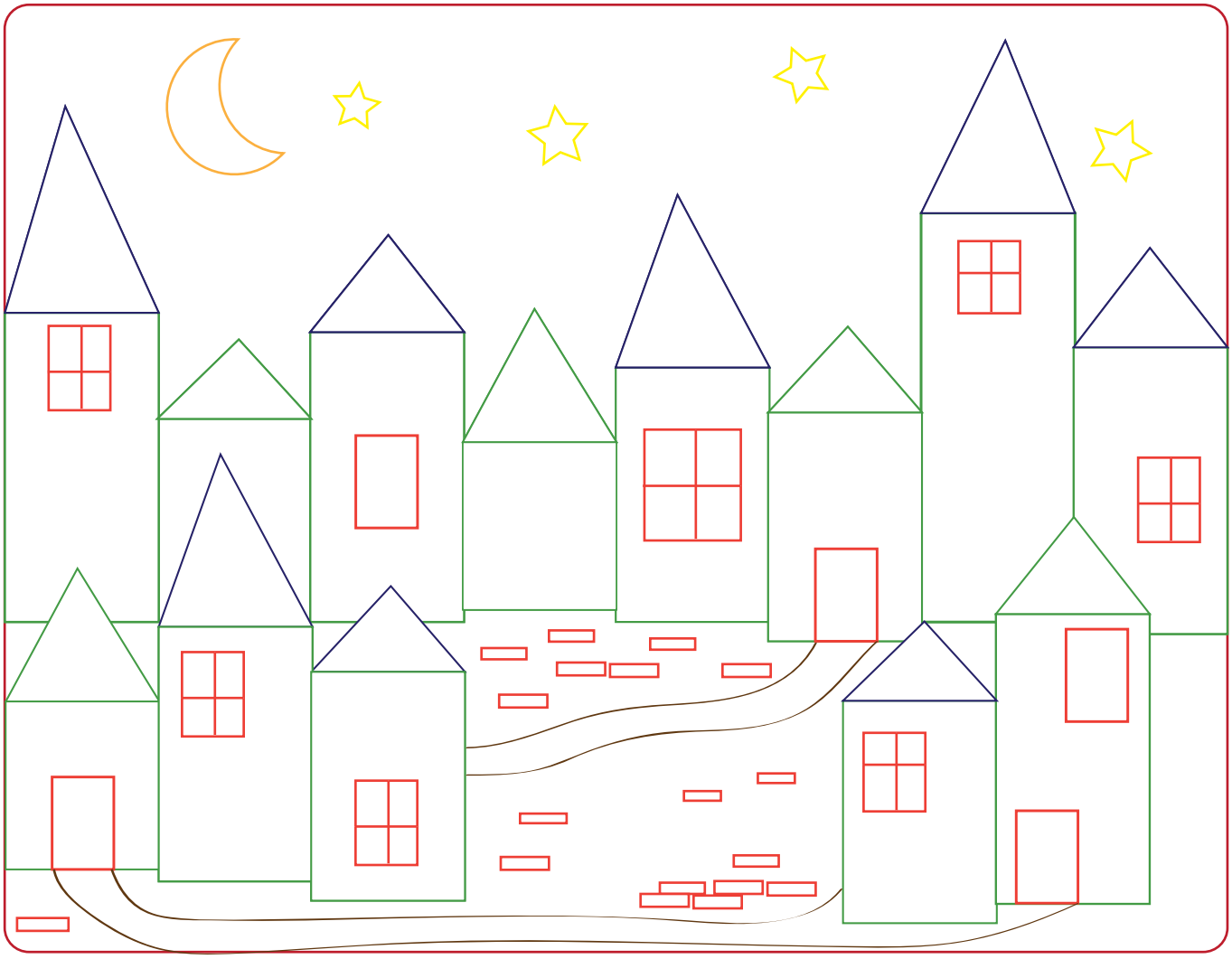

Look at the picture and answer the questions below.

1. How many rectangles are there?

2. How many triangles are there?

3. Draw 4 more rectangles and 3 more triangles in the picture.

education.com Copyright © 2010-2011 by Education.com

1st Grade
Math
Geometry

The Secret Garden

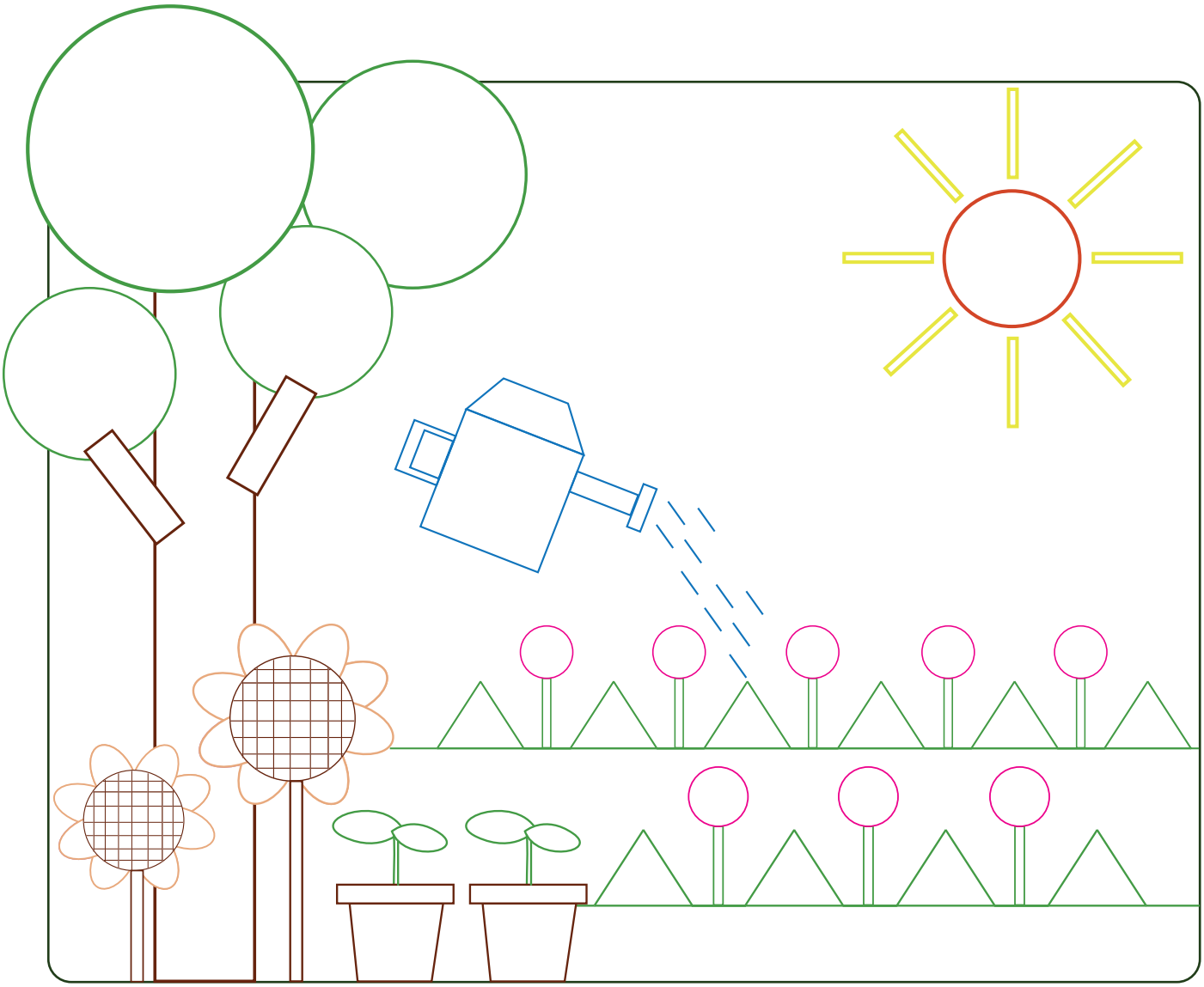

Look at the picture and answer the questions below.

1. How many circles are there?
2. How many squares are there?
3. How many rectangles are there?
4. How many triangles are there?

education.com Copyright © 2010-2011 by Education.com

1st Grade
Math
Geometry

Out To Space

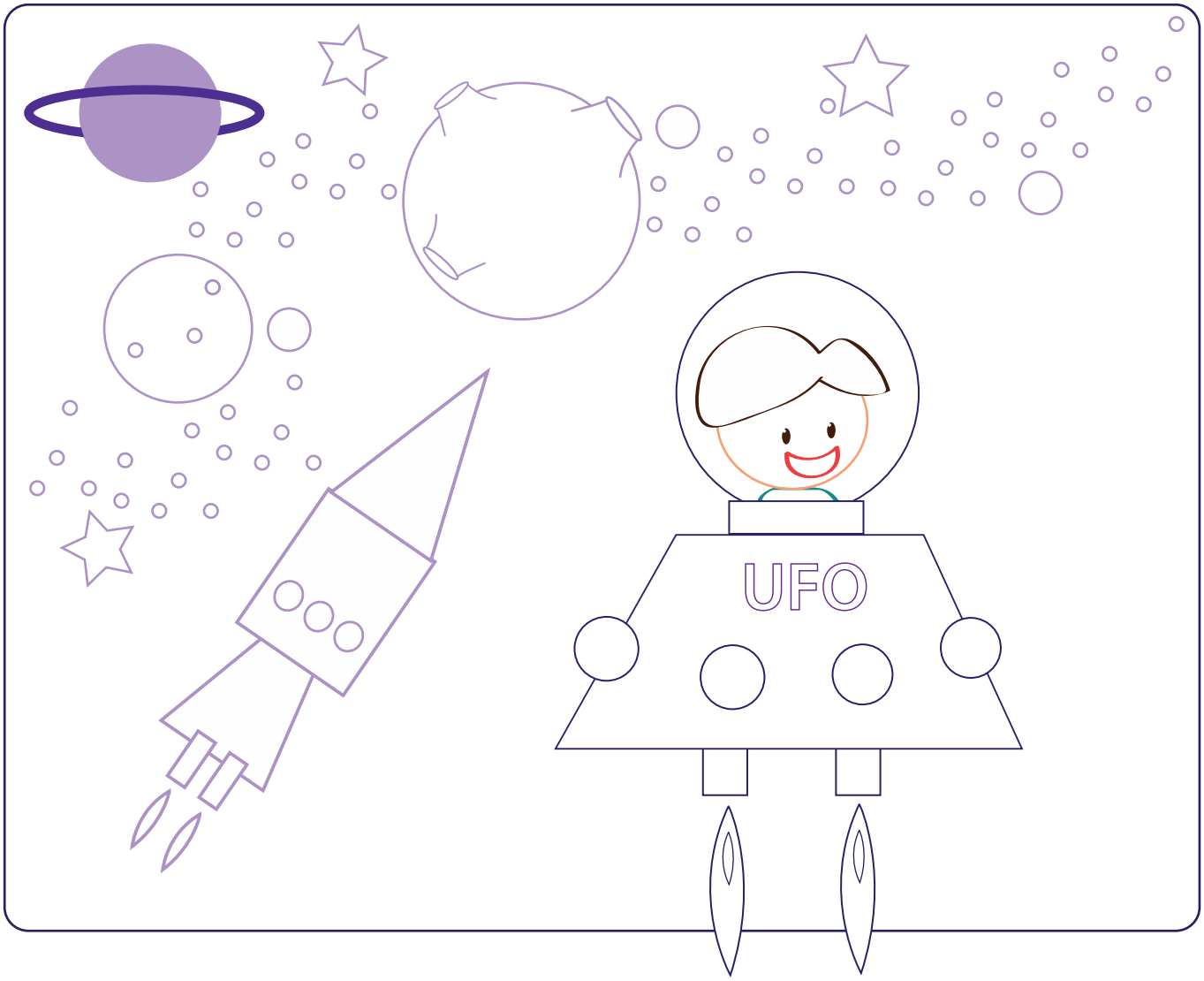

Look at the picture and answer the questions below.

1. How many circles are there?

2. What shapes are used to make the UFO?

3. What shapes are used to make the rocket?

education.com Copyright © 2010-2011 by Education.com

Shape Challenge

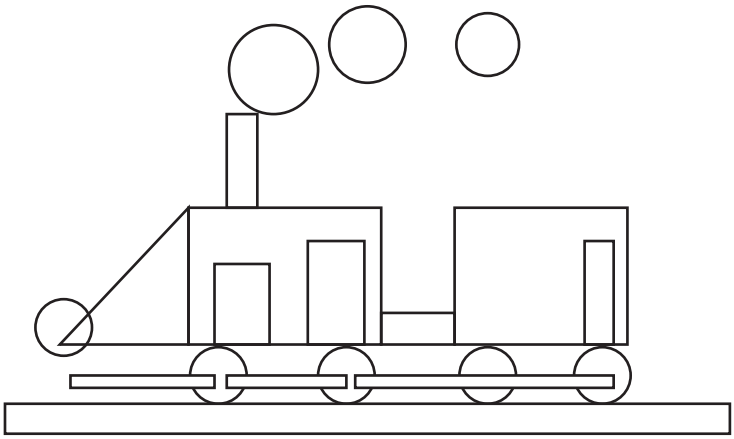

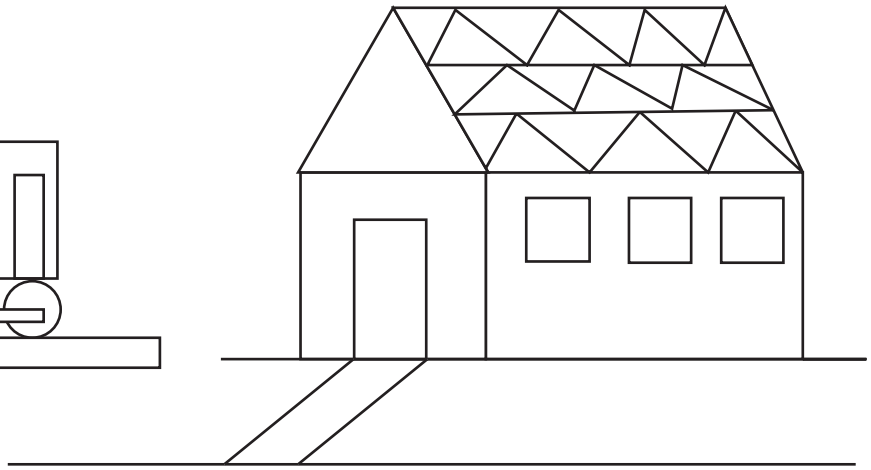

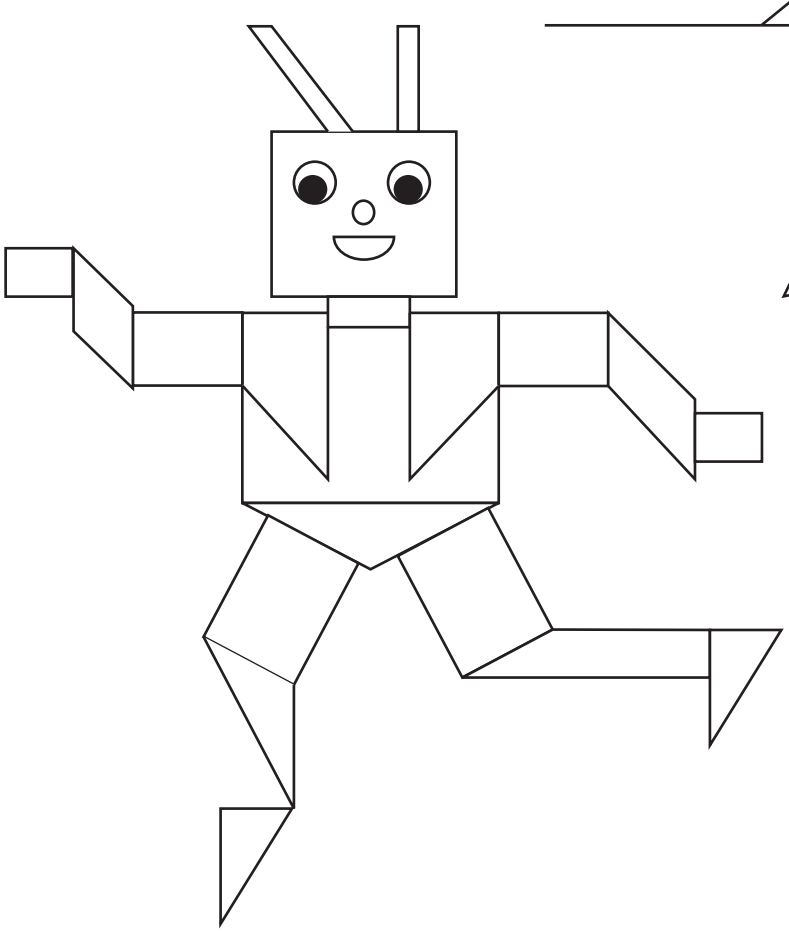

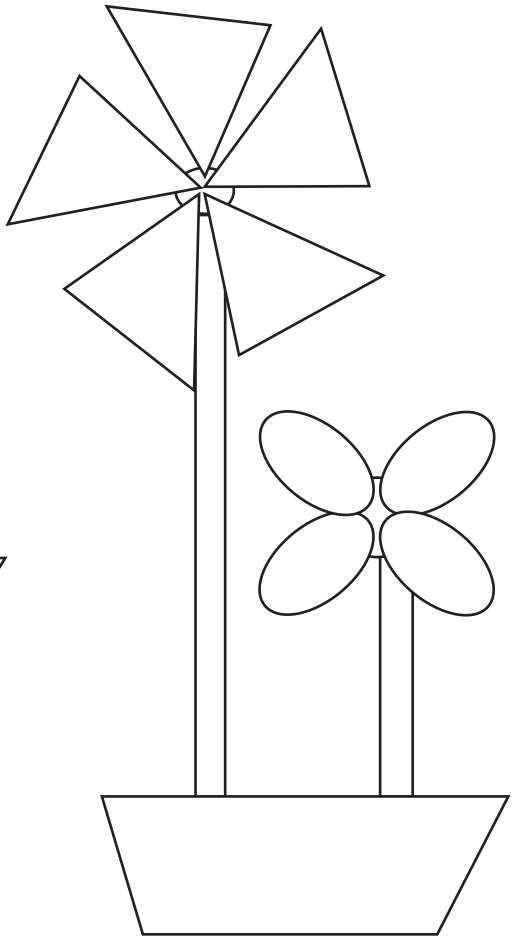

Can you figure out what shapes make up into these pictures? How many different shapes are there?

SUPER SHAPES

DIRECTIONS:

1. Color all the circles red.
2. Color all the squares blue.
3. Color all the stars green.
4. Color all the triangles purple.
5. Color all the rectangles orange.

CHART:

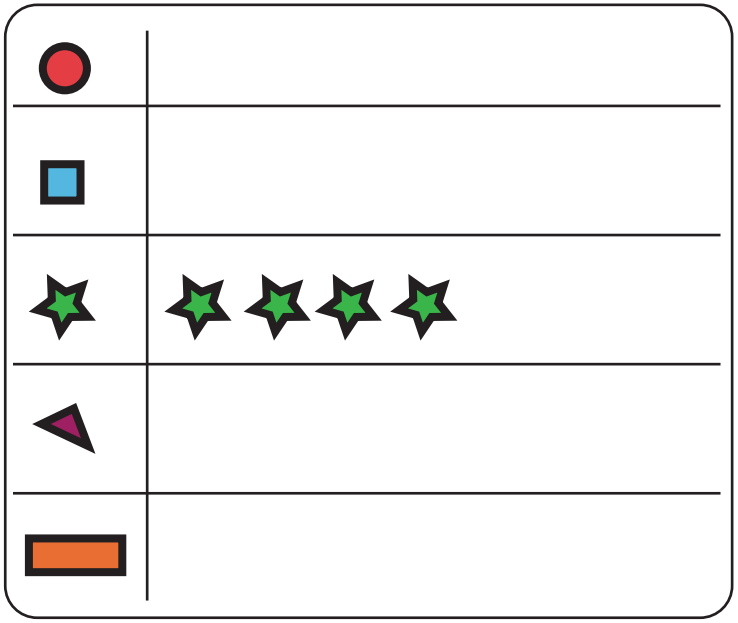

Follow the row of stars as an example.
Count and chart how many shapes there are.

Which shape is pictured most?

_____

Which shape is pictured least?

_____

education.com Copyright 2012-2013 by Education.com

1st Grade
Math
Geometry

Shapes Composition

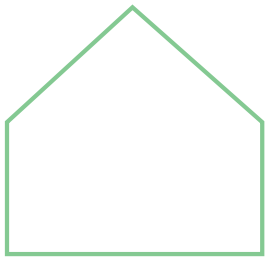

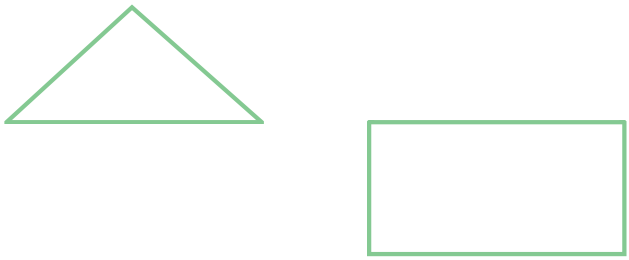

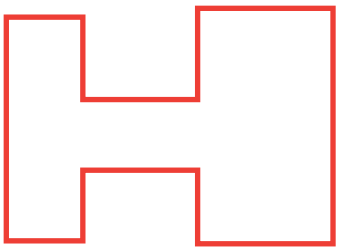

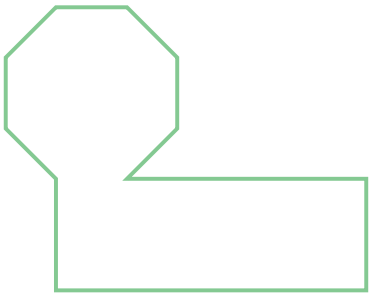

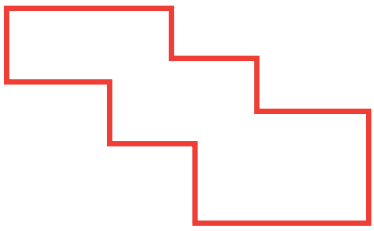

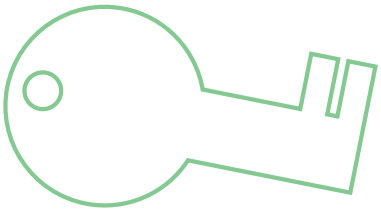

What shapes make up each object? Draw all the different shapes in the space on the right. See the example below.

education.com Copyright © 2010-2011 by Education.com

1st Grade

Math

Geometry

On the Edge

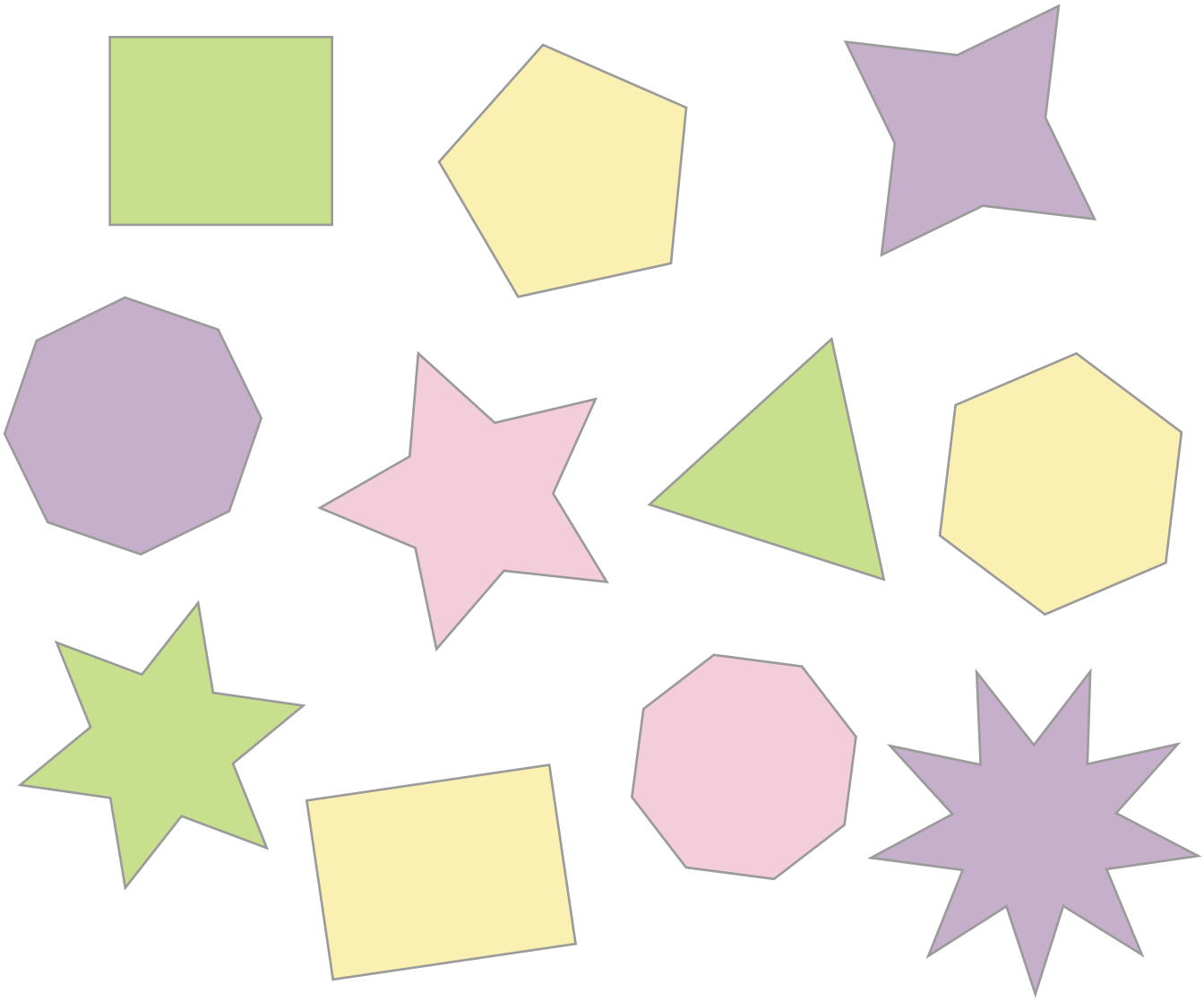

Count how many sides each shape has and write the number inside the shape.

Draw a shape that has 6 sides

Draw a shape that has 3 sides

education.com Copyright © 2010-2011 by Education.com

Which Shapes Are Polygons?

A polygon is a **closed** plane figure with 3 or more **straight sides** and angles.

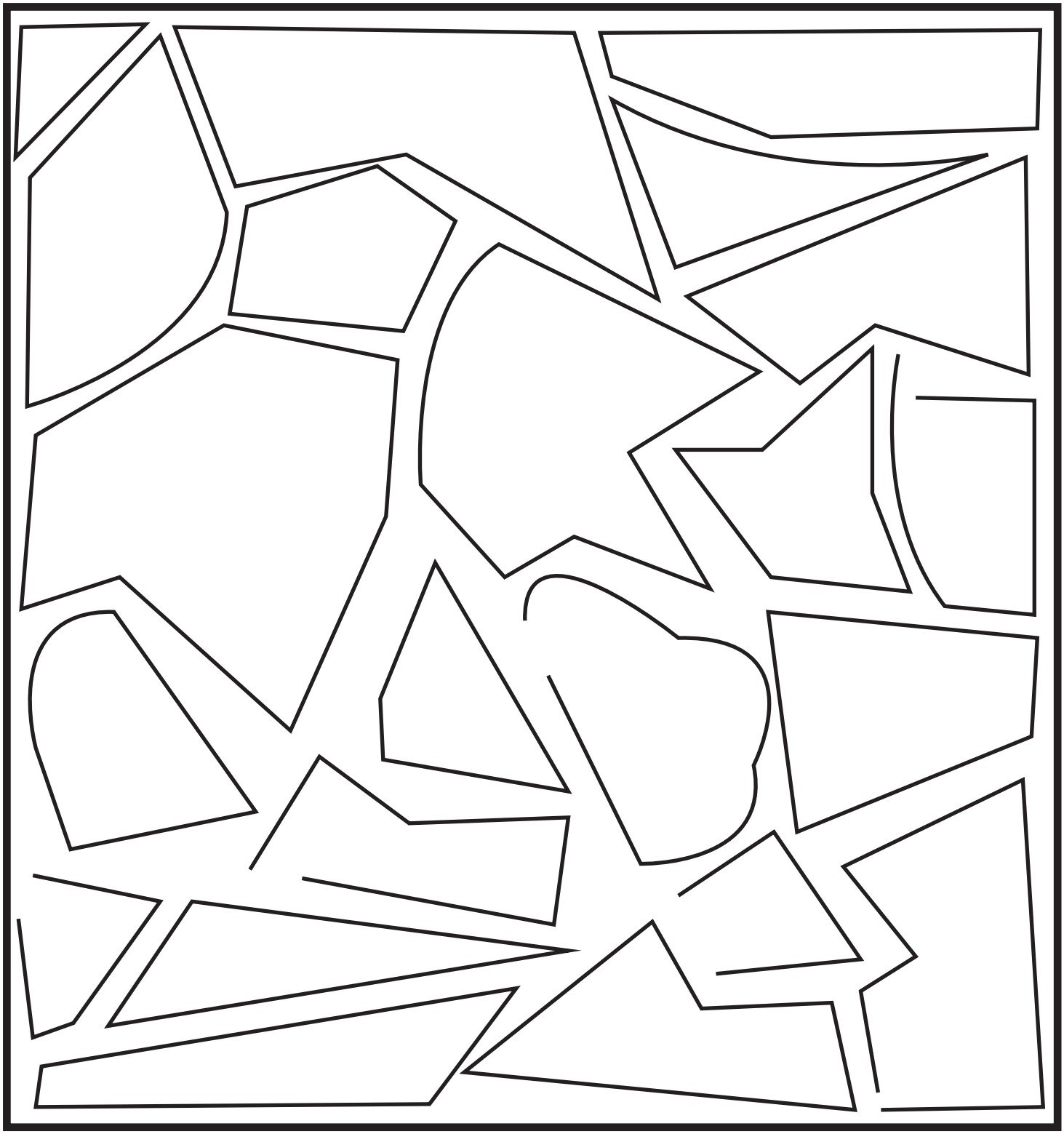

Color all the polygons BLUE.
Place a GREEN X over all the shapes that don't represent polygons.

Copyright © 2012-2013 by Education.com

1st Grade
Math
Geometry

Match 3D and 2D

Draw a line to match the 3D objects to their 2D look alikes.

Cube

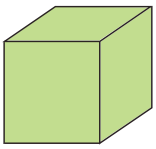

Rectangular prism

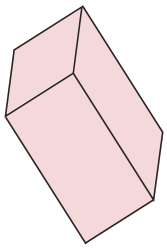

Triangular prism

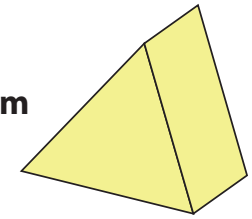

Hexagonal prism

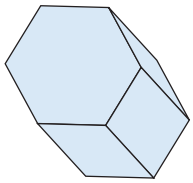

Sphere

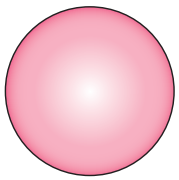

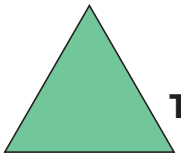

Triangle

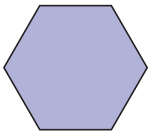

Hexagon

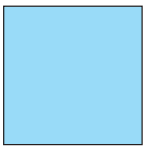

Square

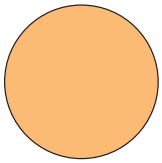

Circle

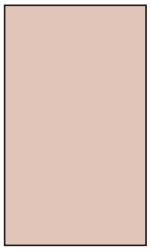

Rectangle

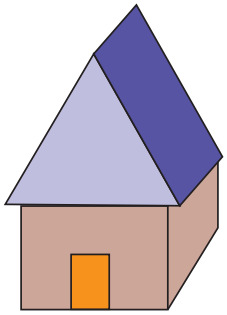

Name the shapes this house is made of.

education.com Copyright © 2010-2011 by Education.com

Shape Match

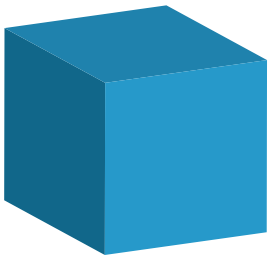

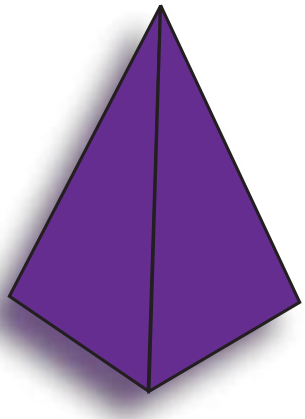

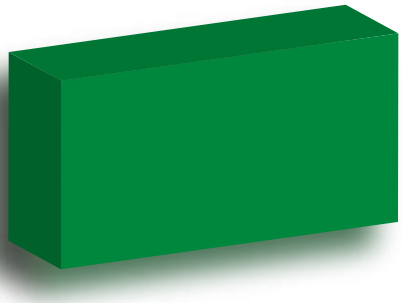

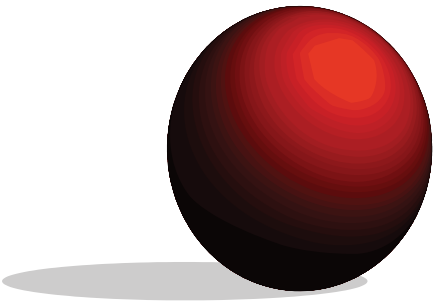

Draw a 2-dimensional shape that is
similar to each 3-dimensional shape that is shown.

Copyright 2008-2009 Education.com

Created by : education.com
www.education.com/worksheets

Shape Match

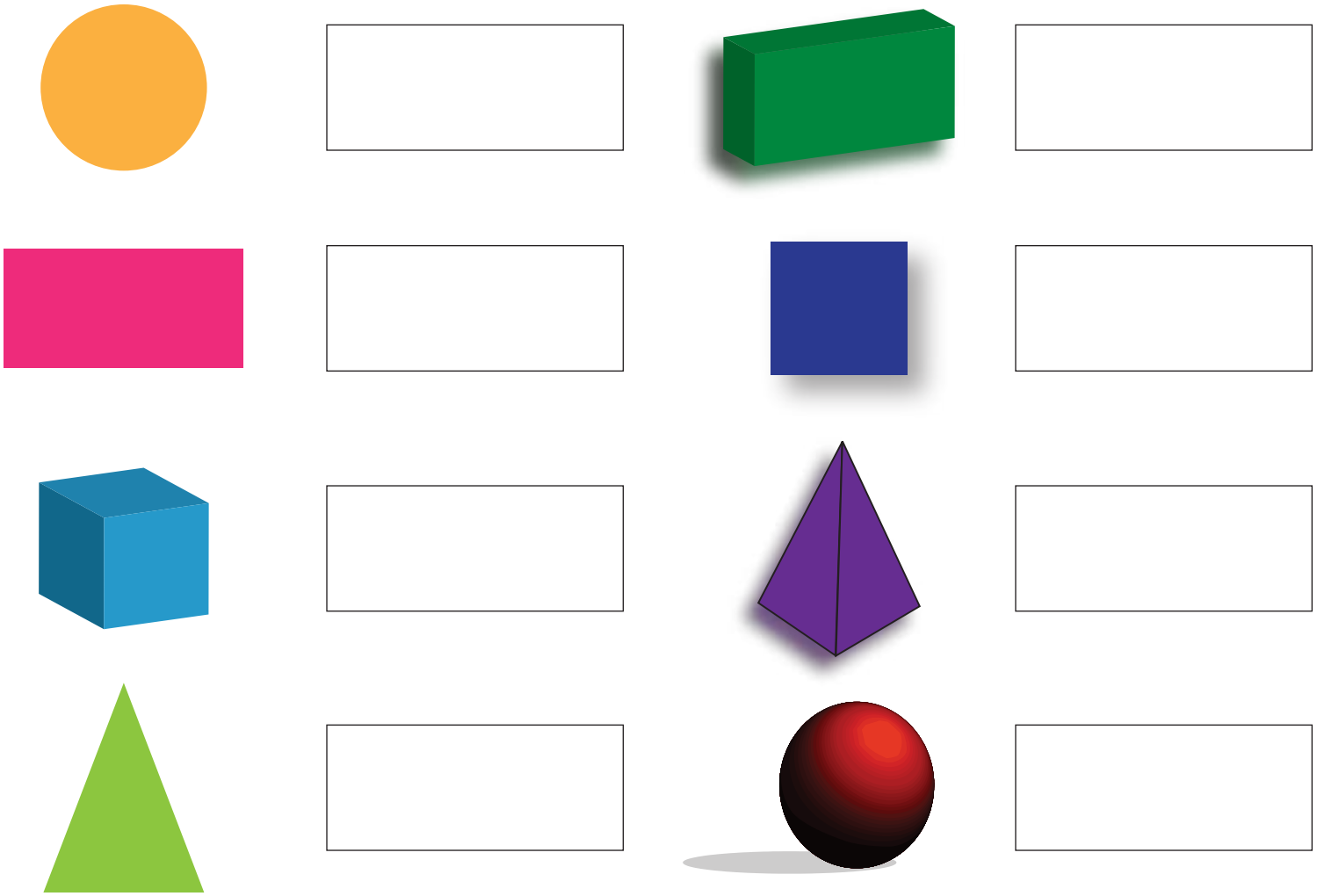

Cut out the names of each shape then paste them next to the correct object.

pyramid	triangle	circle	sphere
cube	square	rectangle	rectangular prism

Copyright 2008-2009 Education.com

Created by : education.com
www.education.com/worksheets

3-D Match-Up!

Match up the 3-D shapes with these everyday things and draw a line to connect them.

Cone

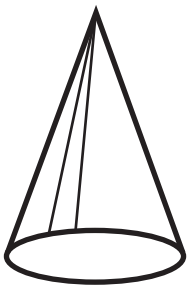

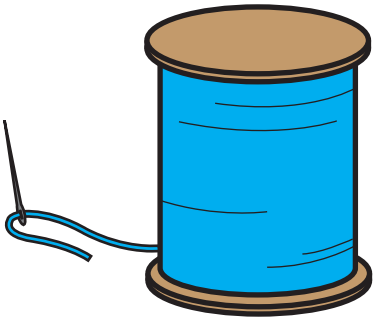

Cube

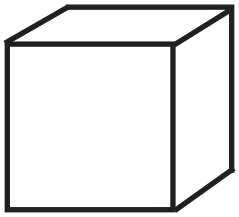

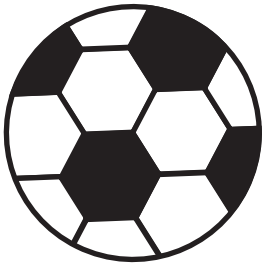

Cylinder

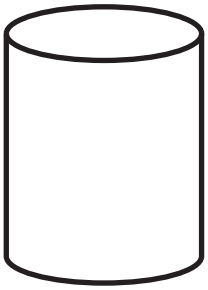

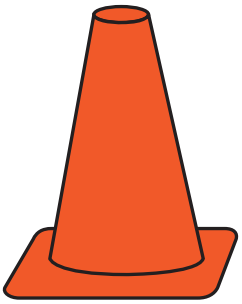

Sphere

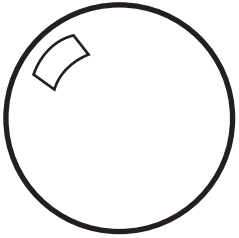

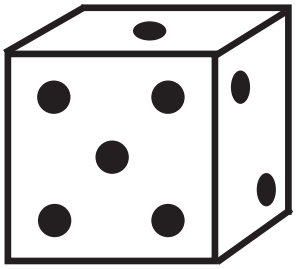

Copyright © 2012-2013 by Education.com

3-D Shapes!

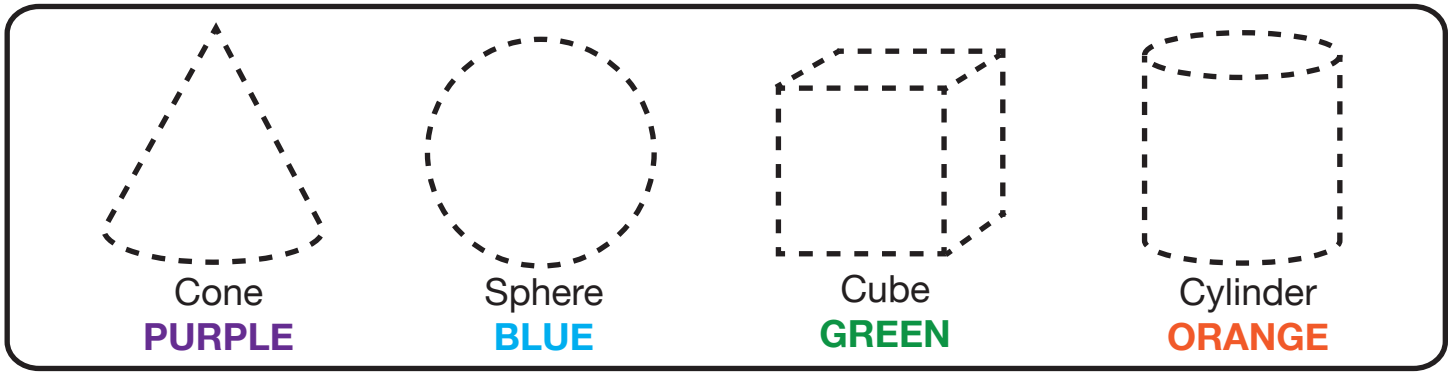

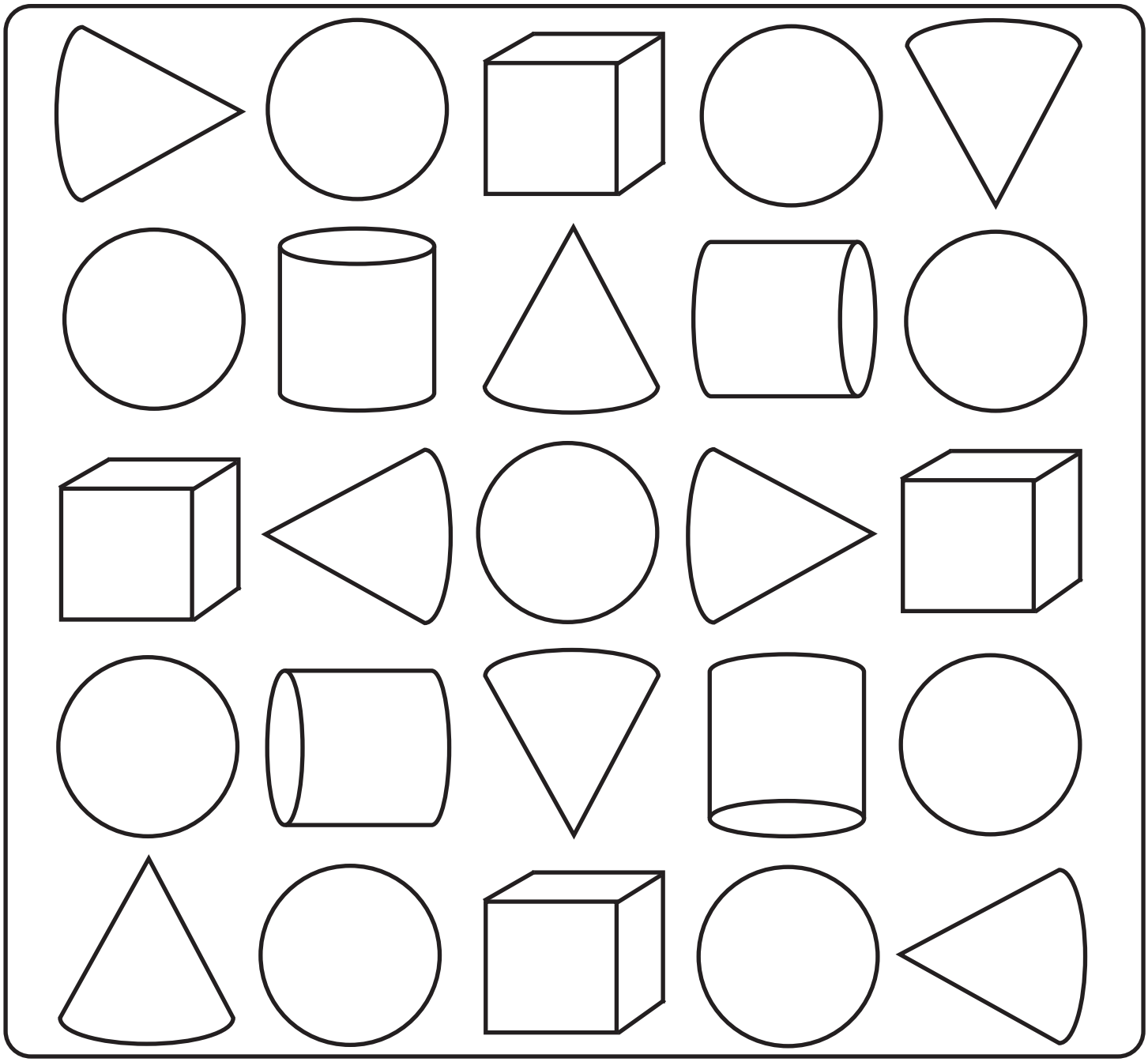

Trace the 3-D shapes below and then color in all the shapes you see using the key.

Copyright © 2012-2013 by Education.com

1st Grade
Math
Geometry

Learning About Shape: Cones

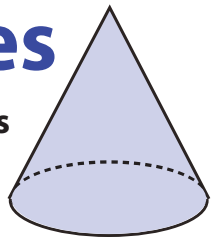

Circle the objects that are cone-shaped. Can you think of other things that are cone-shaped? Draw them in the space below.

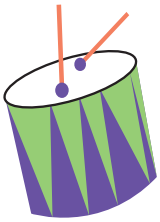

Drum

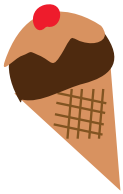

Waffle cone

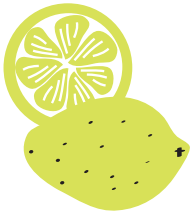

Lemon

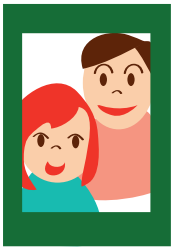

Picture frame

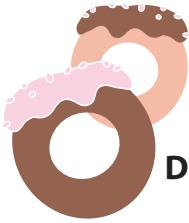

Donuts

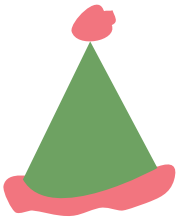

Party hat

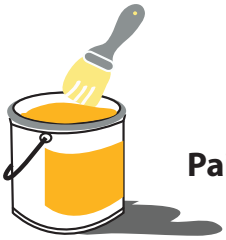

Paint can

Draw more pictures here.

education.com Copyright © 2010-2011 by Education.com

1st Grade

Math

Geometry

Learning About Shape: Cylinders

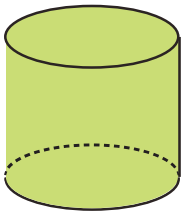

Circle the objects that are cylinder-shaped. Can you think of other things that are shaped like cylinders? Draw them in the space below.

Pie

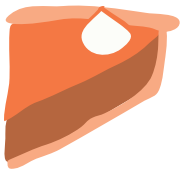

Straw

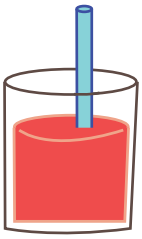

Glass

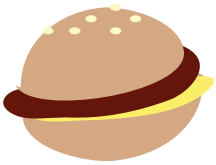

Hamburger

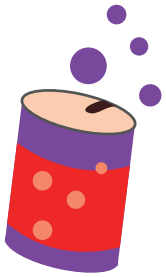

Soda can

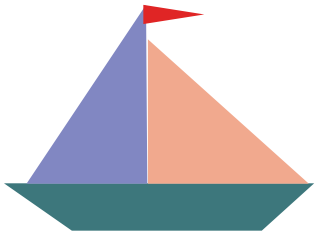

Sailboat

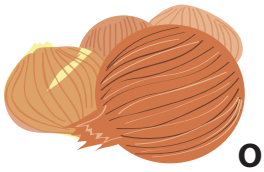

Onion

Draw more pictures here.

education.com Copyright © 2010-2011 by Education.com

Cones and Cylinders

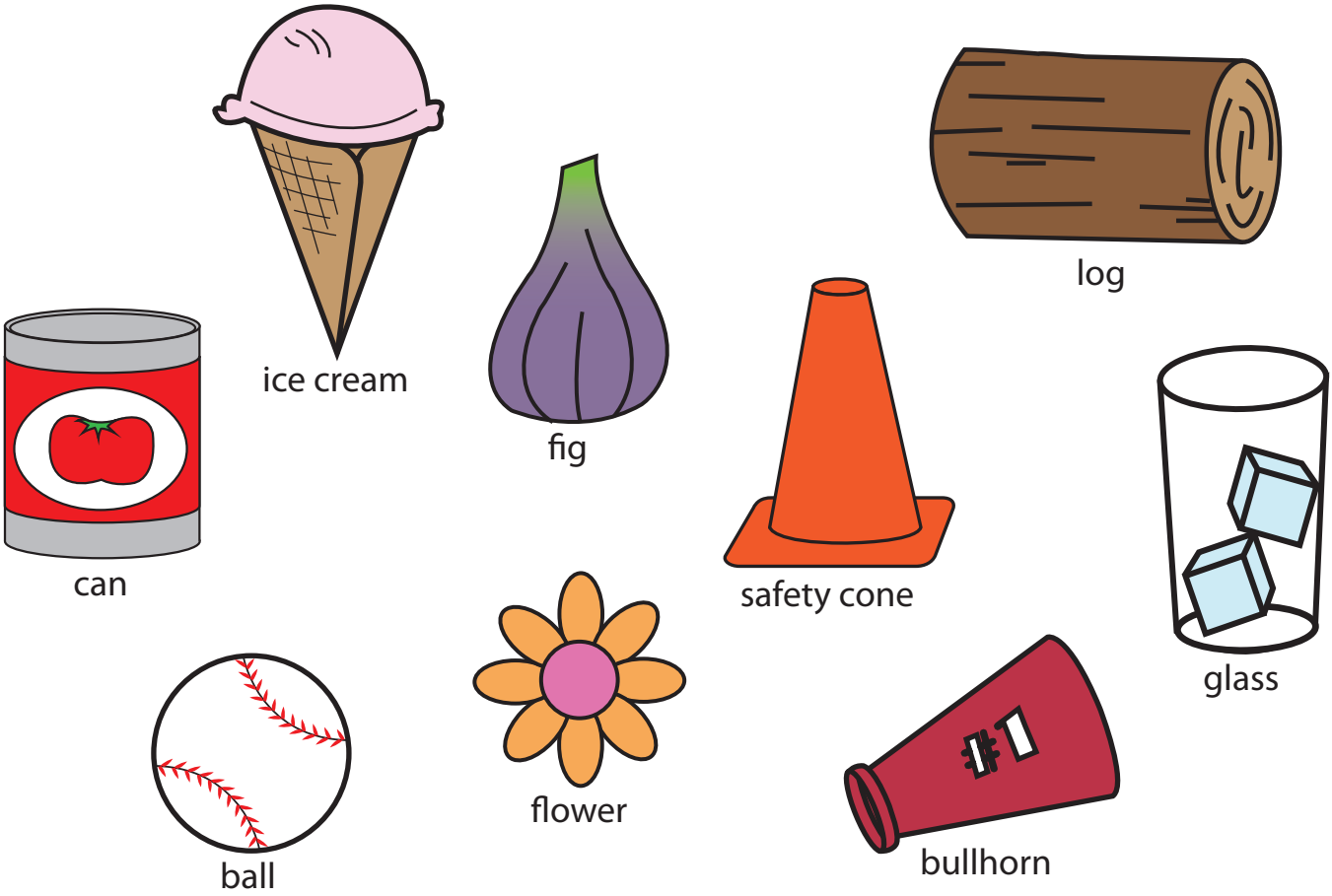

Draw a triangle around the objects that are cone-shaped. Draw a circle around the objects that are shaped like a cylinder. Can you think of other things that look like a cone or a cylinder? Draw them in the space below.

Copyright © 2012-2013 by Education.com

Rectangular Prisms and Spheres

Draw a rectangle around the objects that are shaped like rectangular prisms. Draw a circle around the objects that are shaped like a sphere. Can you think of other things that look like a rectangular prism or a sphere? Draw them in the space below.

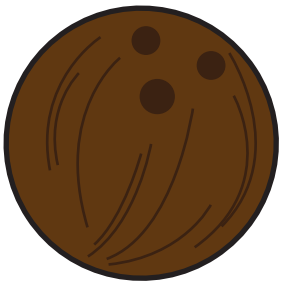

coconut

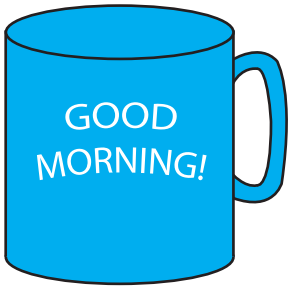

mug

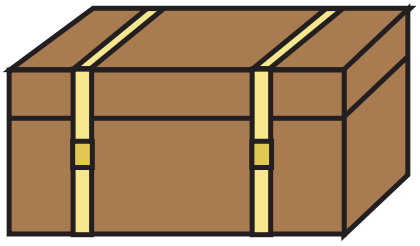

chest

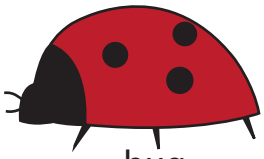

bug

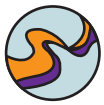

marble

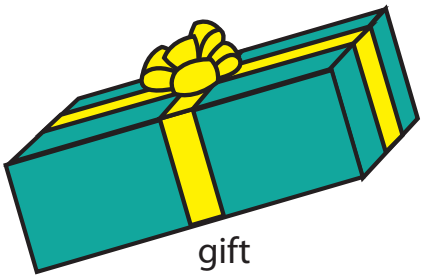

gift

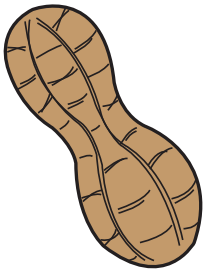

peanut

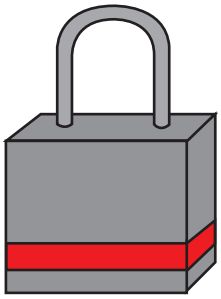

lock

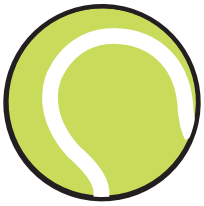

ball

Copyright © 2012-2013 by Education.com

Shape Hunt!

Now that you are a shape expert, look around your house, backyard, and neighborhood. Can you find a real-life, everyday object that represents one of the shapes on the chart below? Draw a picture of what you find in the correct box.

Cone	Circle
Triangle	Cylinder
Cube	Hexagon

Copyright © 2012-2013 by Education.com

Great job!

_____

is an Education.com math superstar

education.com