ISD Grade Level: Kindergarten
ISD Content: ELA
Week: May 18-22

Inspiring Greatness

INDEPENDENCE SCHOOL DISTRICT

Choice Board

Kindergarten/ ELA

Play tic tac toe using sight words or letter sounds.	Grab a partner and a ball or stuffed animal. Spell out tricky words as you toss your item back and forth.	**Write about your favorite memory from your Kindergarten year.**
Make a list of words that rhyme with wig.	**Write cvc words with liquid glue. When dry, use those words to create a rainbow rubbing. Read the words when done.**	**Read your favorite book. Retell the book to a family member. Add an alternate ending.**
Write CVC words on paper. Freeze the paper in ice cubes. Blow on the ice cube through a straw to melt it. Read the word when done.	**Write a story about your favorite vacation or a place you would like to visit.**	**Make a game of memory using tricky words and paper. Play a few rounds with a family member.**

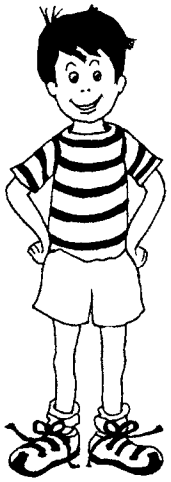

Read the words. Write them in the correct ‘oi’ sound.

oi

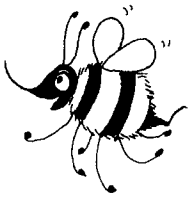

boy

oil

joy

point

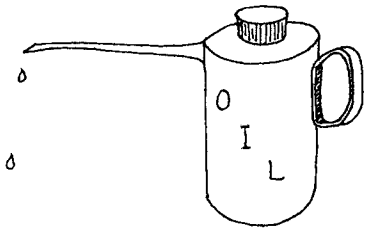

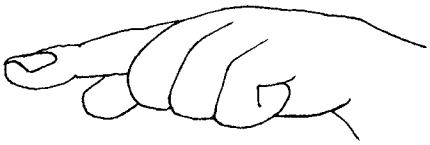

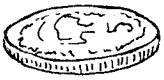

toy

coin

spoil

enjoy

oy

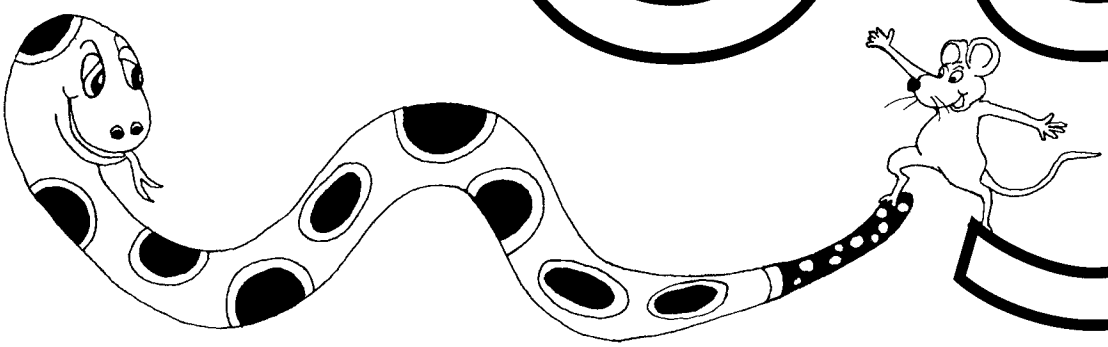

Kindergarten Writing May 18-22
Lesson 1

Beginning:

Middle:

Ending:

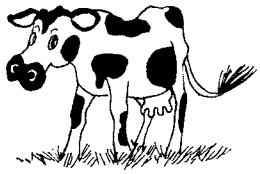

Read the words. Write them in the correct ‘ou’ sound.

mouth
found
owl
clown

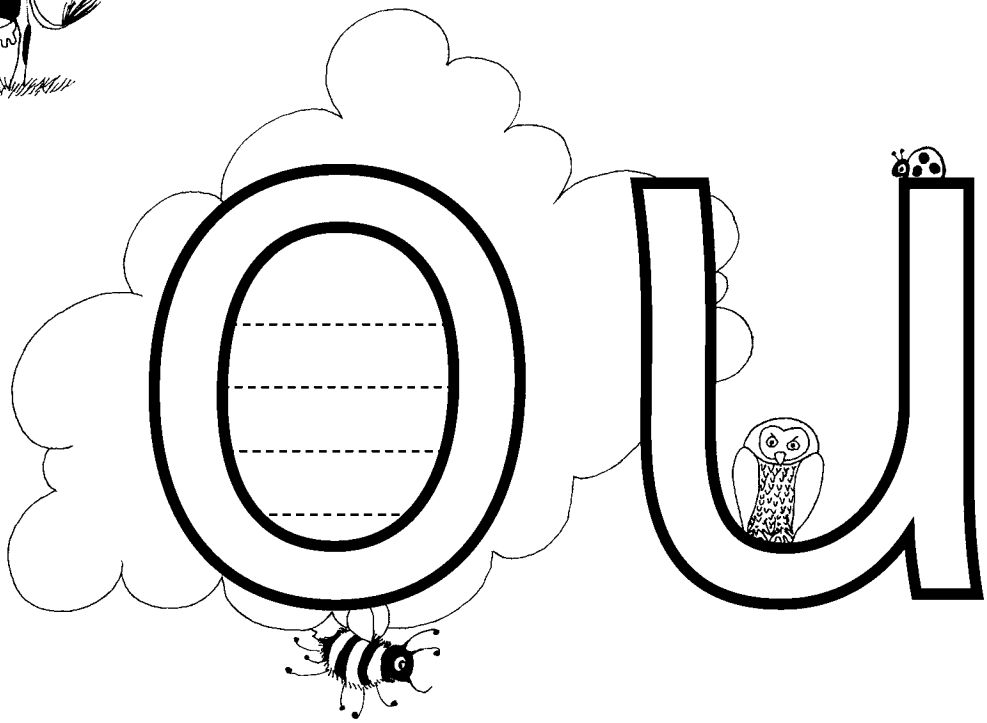

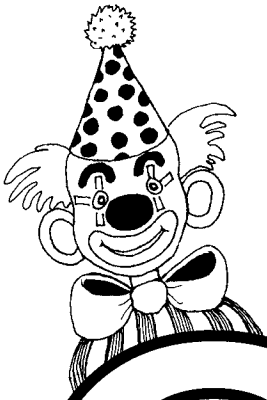

cloud

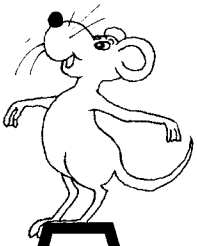

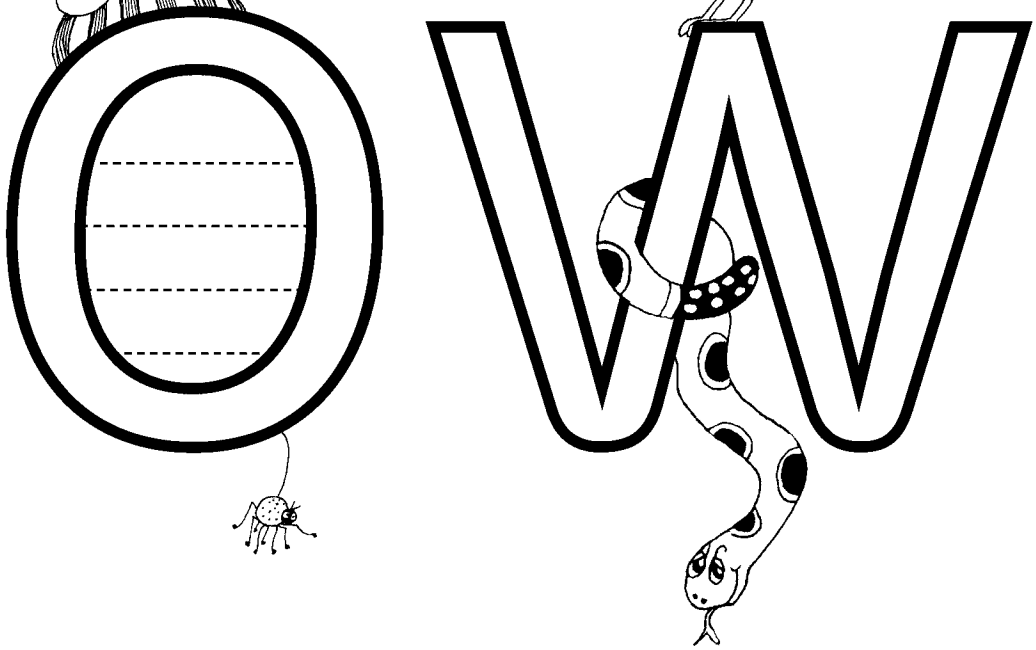

cow
brown
mouse

Sight Word of the Day

they

Write it 2 times

Write it in a sentence.

Draw a picture of your sentence.

2017 Sweet for Kindergarten Kristin Horra

Kindergarten Writing May 18-22
Lesson 2

Beginning:

Middle:

Ending:

Student Name _____ Date _____

Let's Practice: they

they they they they

they they they they

they they they they

Watch this amazing 5 minute video on the best way to teach reading - visit www.ReadingKEY.com

Materials provided from your friends at www.handwritingworksheets.com

Kindergarten Writing May 18-22
Lesson 4

Beginning:

Middle:

Ending:

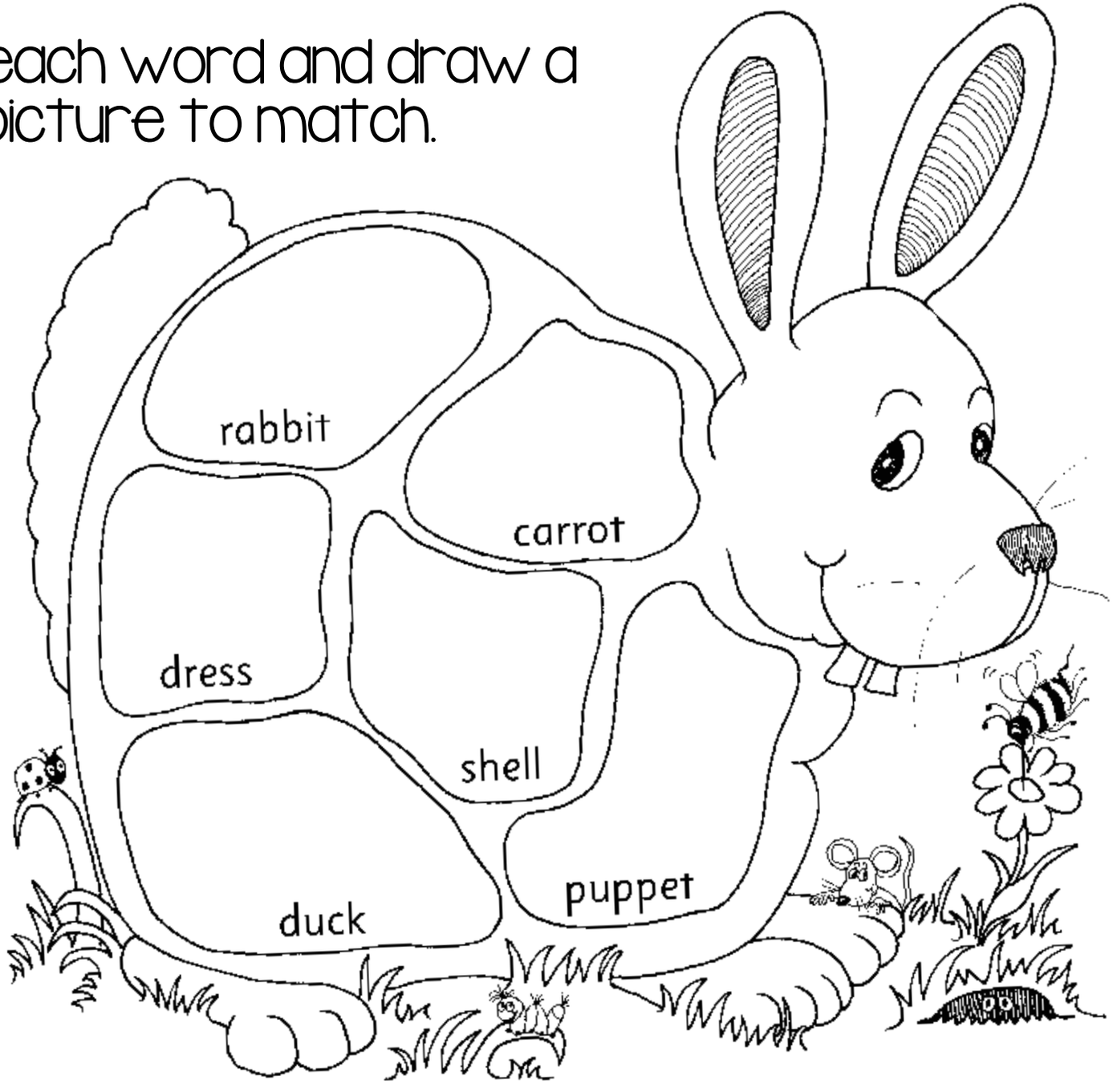

Read each word and draw a picture to match.

Sight Word of the Day

give

Write it 2 times

Write it in a sentence.

Draw a picture of your sentence.

2017 Sweet for Kindergarten Kristin Horra

Kindergarten Writing May 18-22
Lesson 3

Beginning:

Middle:

Ending:

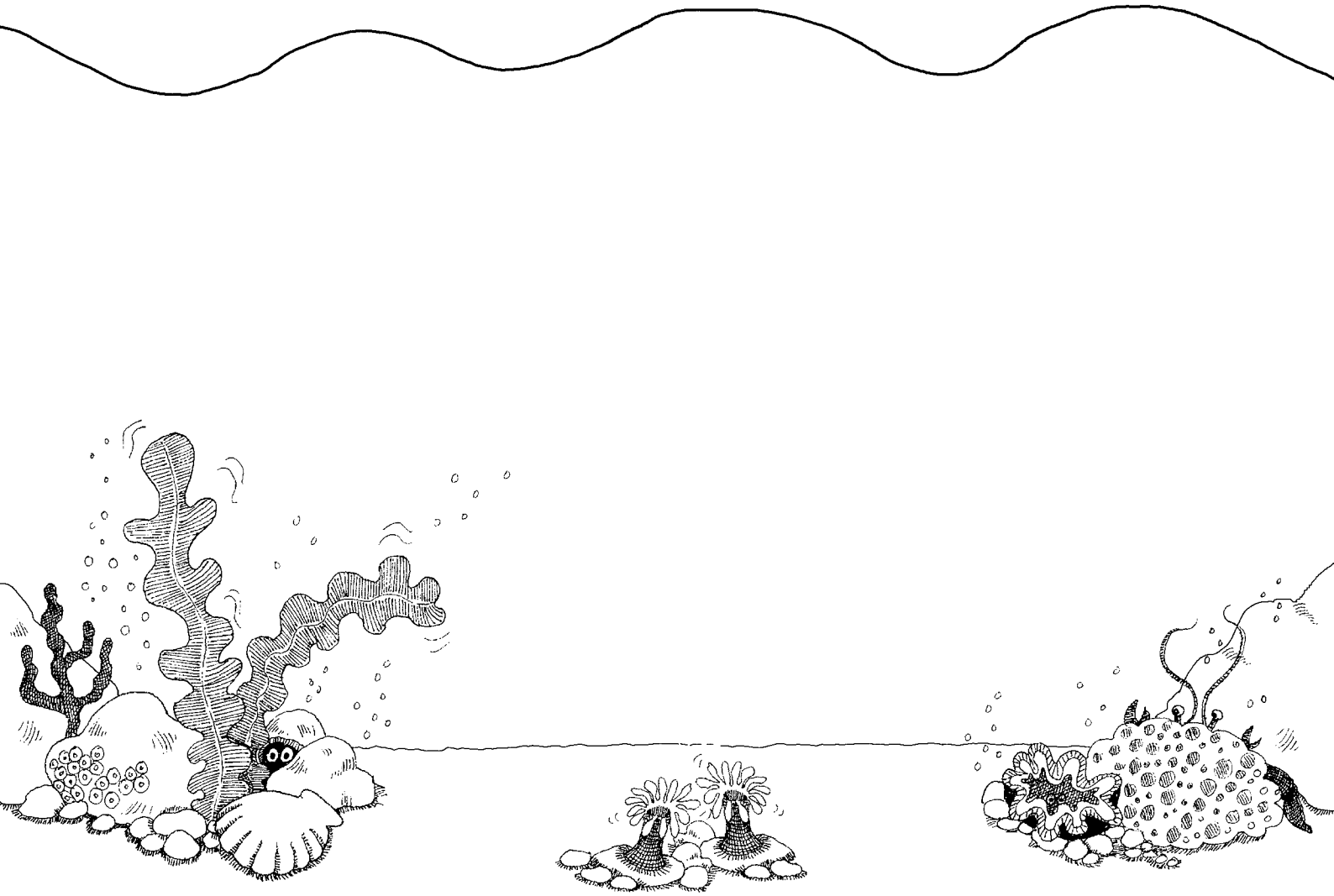

Add:

six fish
a boat
2 star fish
a big crab
three red shells
a shark with big teeth
a yellow sun in the sky
a man on the boat
a seagull flying

Kindergarten Writing May 18-22
Lesson 5

Beginning:

Middle:

Ending:

Work Page

ISD Grade Level: Kindergarten
ISD Content: Social Studies
Week: May 18-22

Inspiring Greatness

ISD

INDEPENDENCE SCHOOL DISTRICT

Name: _____ Date: _____

when I grow up I want to be...

_____

Name: _____ Date: _____

Title: But It's Not My Fault
Author: Julia Cook

Book Rating: ☆☆☆☆☆

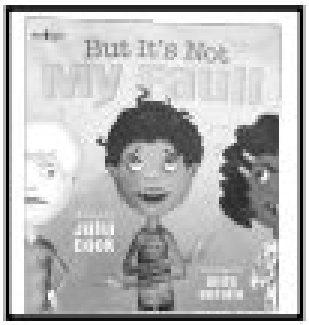

But It's Not My Fault!

I Can Be Accountable For...

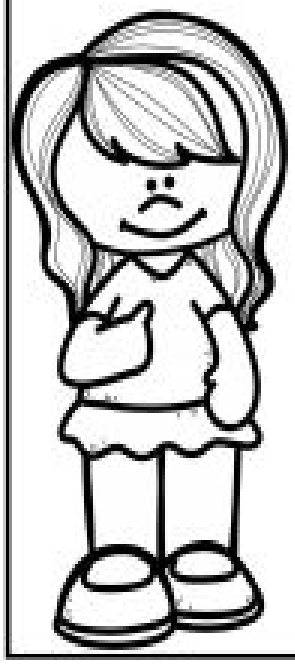

©Melissa Finch 2017

We are learning to show **integrity.**

Integrity means _____

_____

_____

I can show integrity by:

- _____

  _____

- _____

  _____

Name _____

Cooperation Quilt

Read each square. Use **red** to color the examples of friends cooperating. Use **blue** to color examples of friends not cooperating.

fighting for a jump rope	sharing a cookie	grabbing a book a friend is reading	stirring and baking homemade cookies with a friend
helping a friend learn to ride a bike	stealing a friend's pencil	cleaning the bathroom for your mom or dad	hitting your sister or brother
telling friends they can't be on your team	helping sound out the hard words for a friend	making noises so your teacher can not be heard	lending an eraser to a classmate
untangling a set of earphones at a listening center	throwing food at a classmate in the lunchroom	babysitting a younger brother or sister	calling a classmate a mean name
poking someone in line with a pencil	feeding your dog or cat so they stay healthy	hiding a friend's homework	helping a friend know how to spell a word

Challenge: Make a life-size cooperation quilt by drawing a picture of your favorite things on 8½" X 12" (20 cm x 30 cm) construction paper. Place everyone's picture in a quilt pattern on the wall. Can you think of a good title for your class quilt?

© Teacher Created Resources, Inc.

We are learning to show **perseverance.**

Perseverance means _____

_____

_____

I can show perseverance by:

- _____

  _____

- _____

  _____

Work Page

ISD Grade Level: Kindergarten
ISD Content: Math
Week: May 18-22

Inspiring Greatness

INDEPENDENCE SCHOOL DISTRICT

Choice Board

Week of May 18, 2020
Kindergarten/ Math

Have a family board game night.	***Practice writing your numbers 1-20***	**Use toothpicks and marshmallows to make 3D shapes.**
Measure how tall each person in your family is!	**FIND 3D SHAPES AROUND THE HOUSE, CONE, SPHERE, CUBE...**	**Make patterns with legos.**
Sort your toys by color and size	Make shapes with popsicle sticks, pipe cleaners or pretzels.	**PUT A PUZZLE TOGETHER WITH YOUR FAMILY.**

Name : _____ Score : _____

Teacher : _____ Date : _____

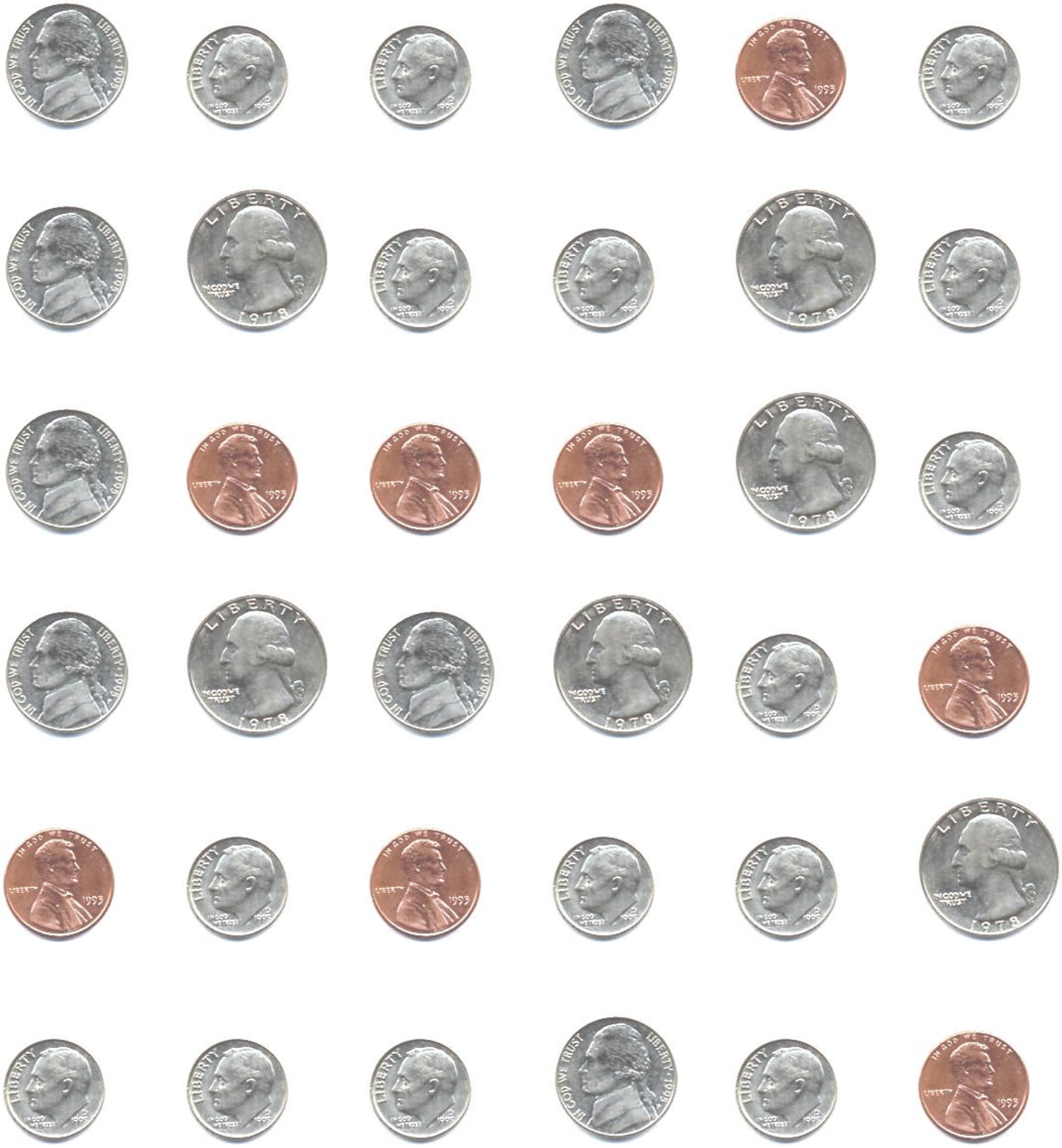

Label the Penny with a P

Math-Aids.Com

Name: _____ Date: _____

What's Missing?

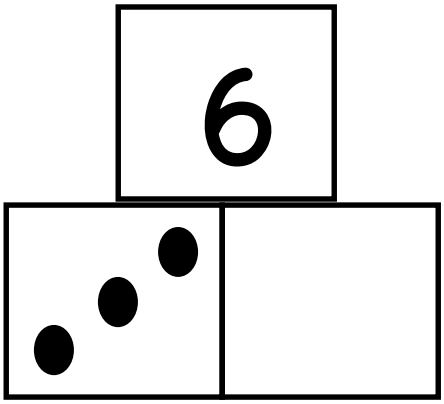

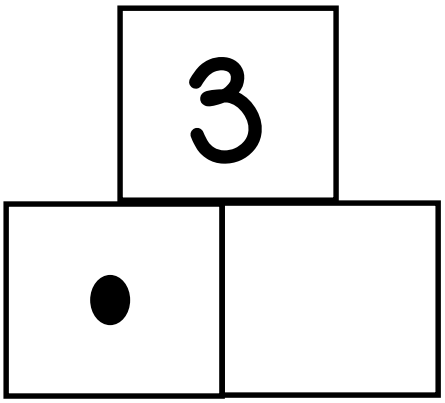

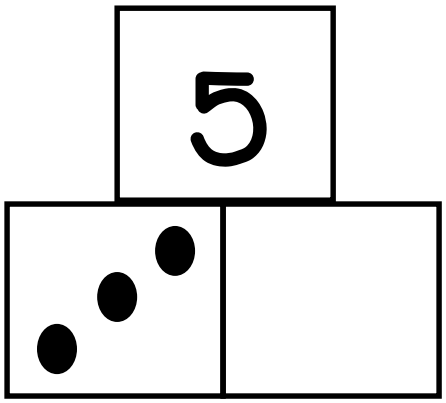

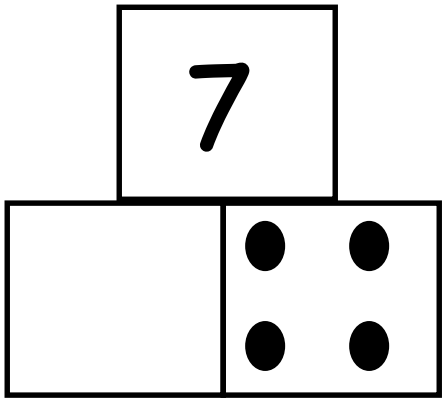

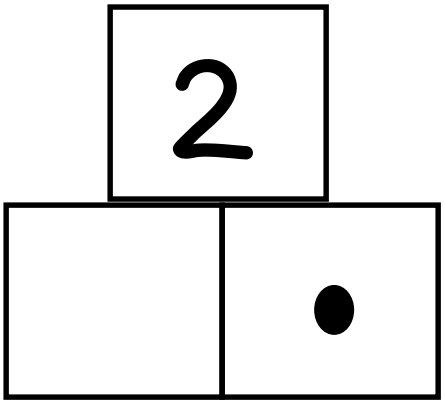

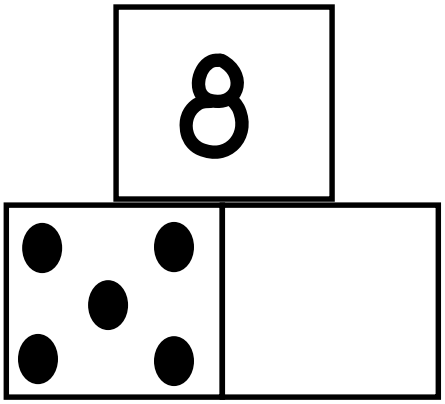

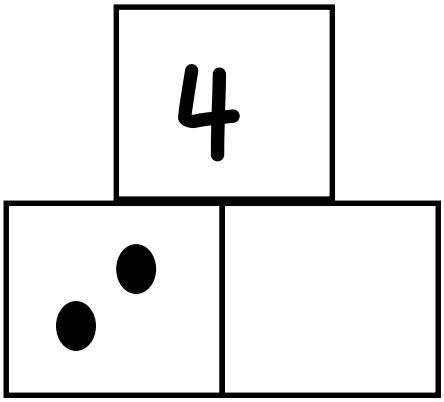

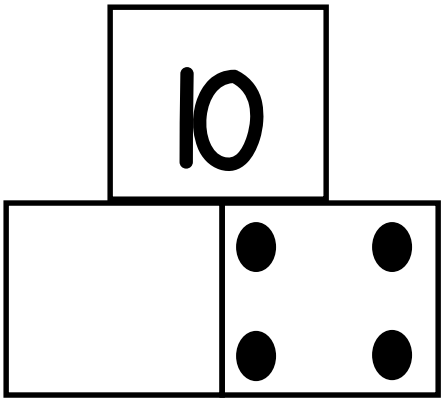

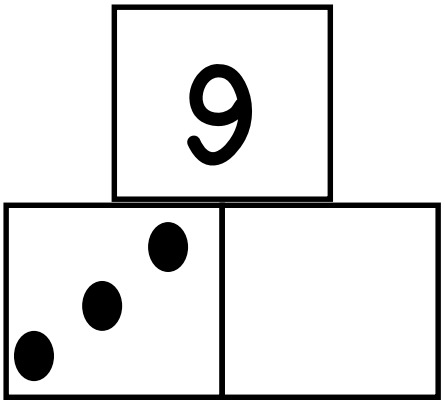

Name : _____ Score : _____

Teacher : _____ Date : _____

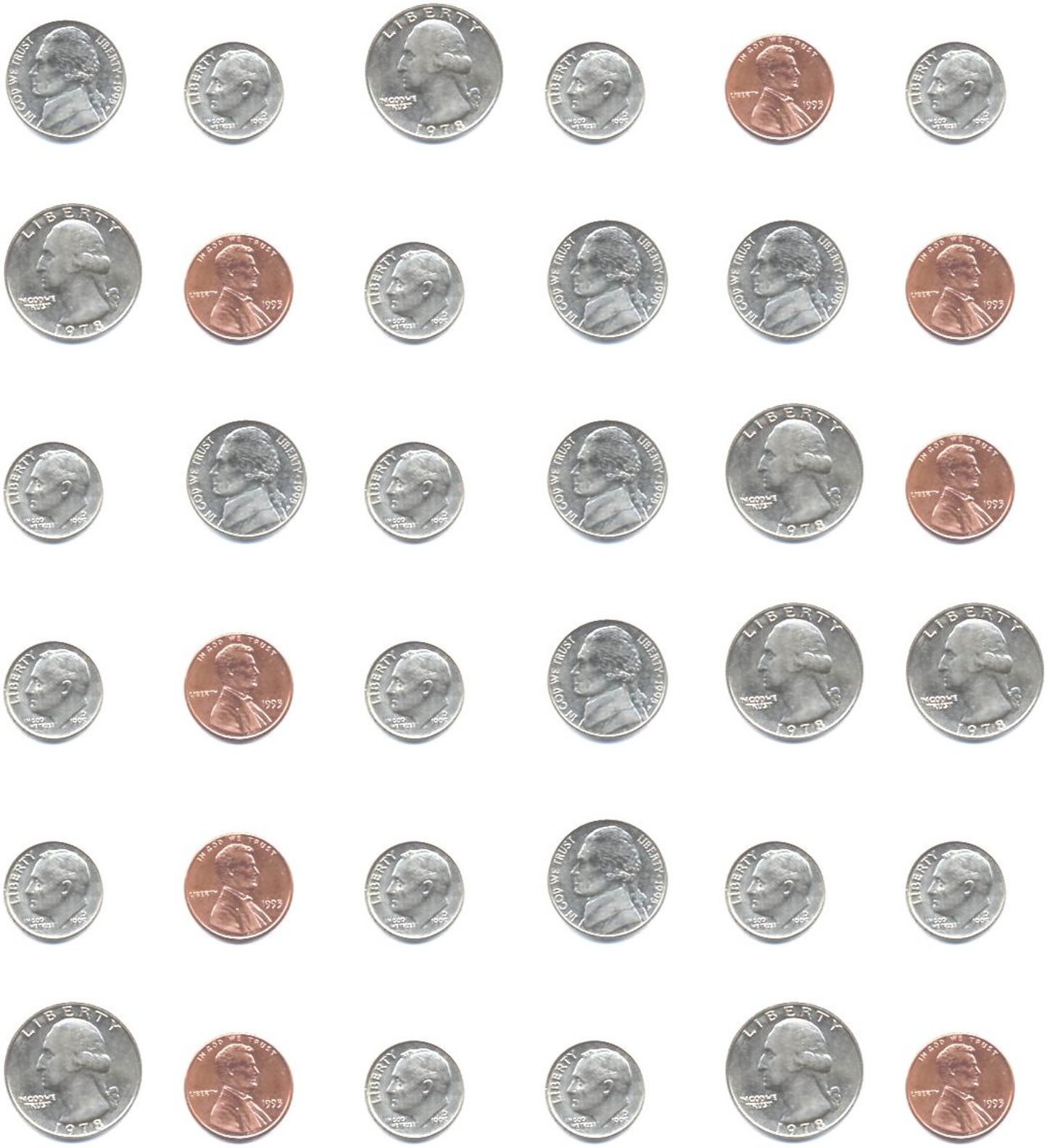

Label the Penny with a P Nickel with a N

Math-Aids.Com

Number Bonds

Directions: Fill in the missing number to complete the number bond.

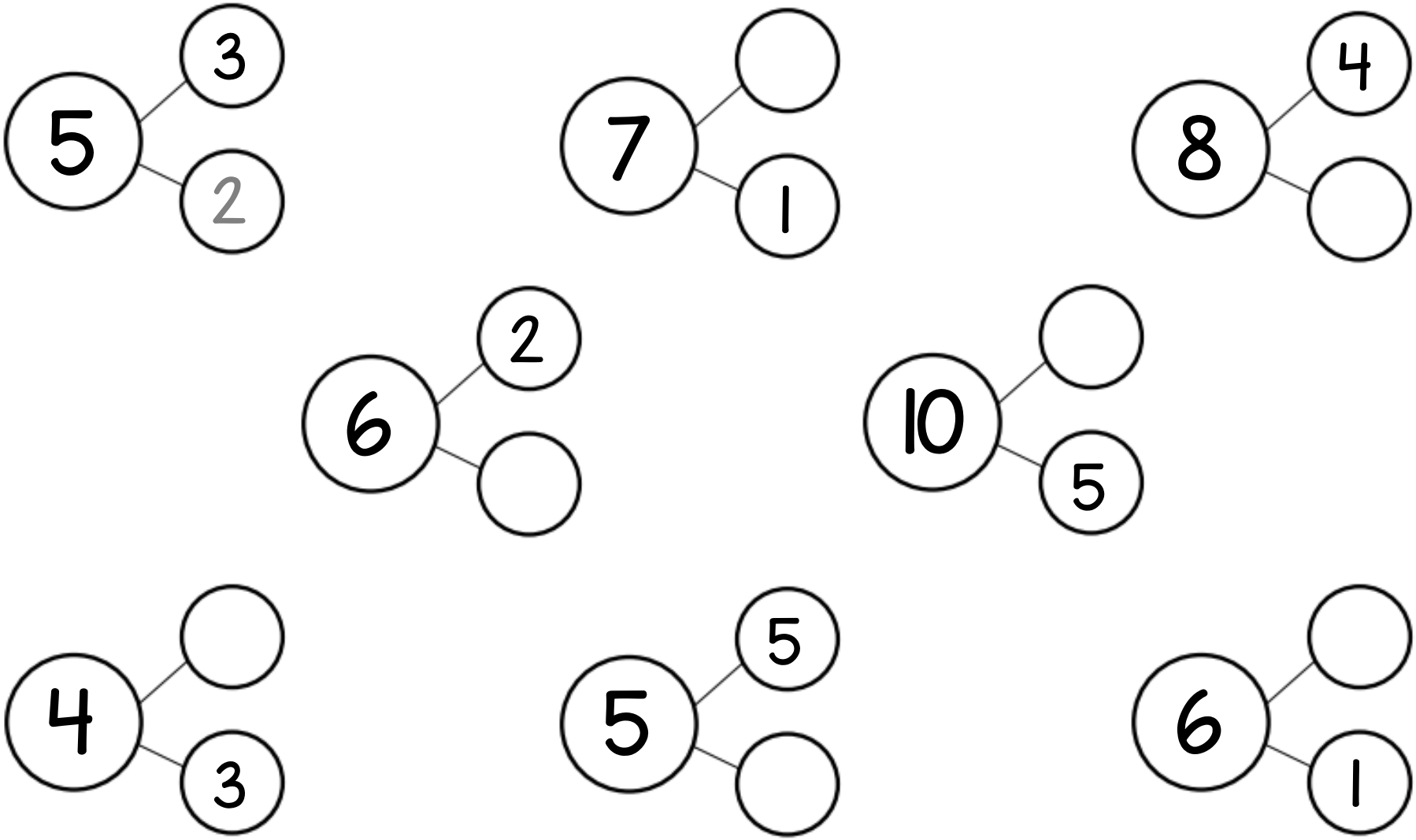

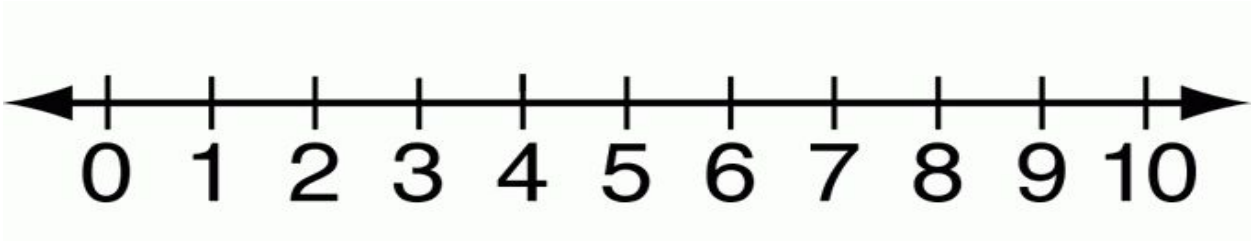
0 1 2 3 4 5 6 7 8 9 10

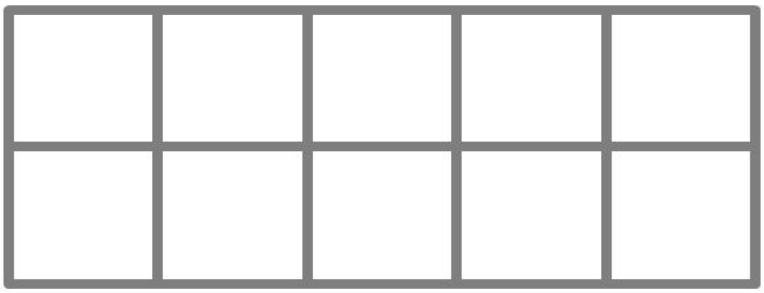

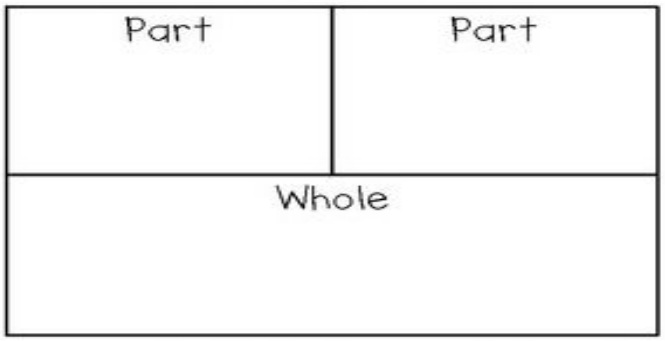
Part
Part
Whole

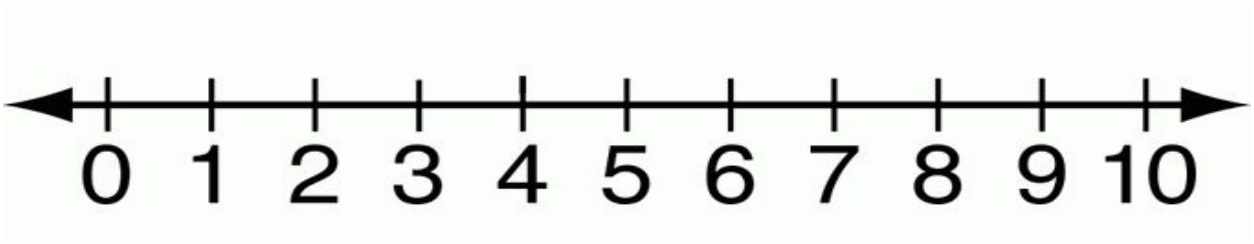
0 1 2 3 4 5 6 7 8 9 10

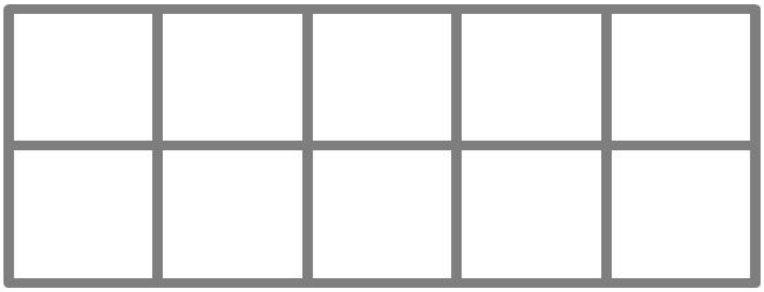

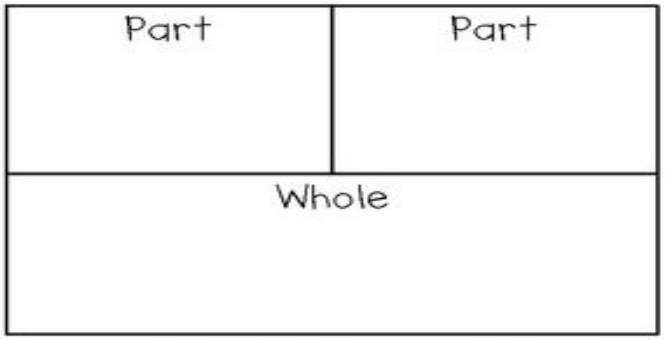
Part
Part
Whole

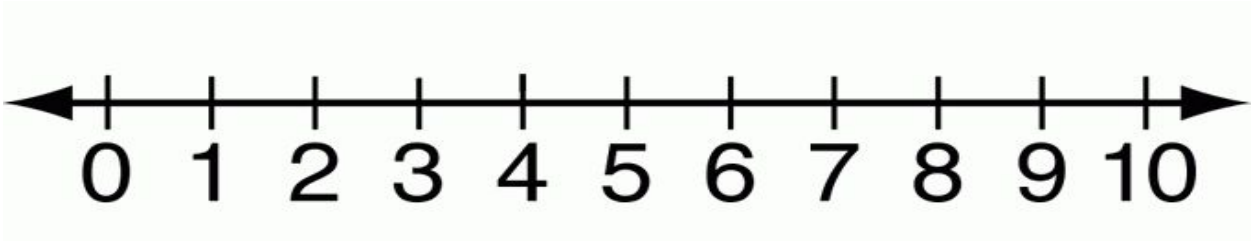
0 1 2 3 4 5 6 7 8 9 10

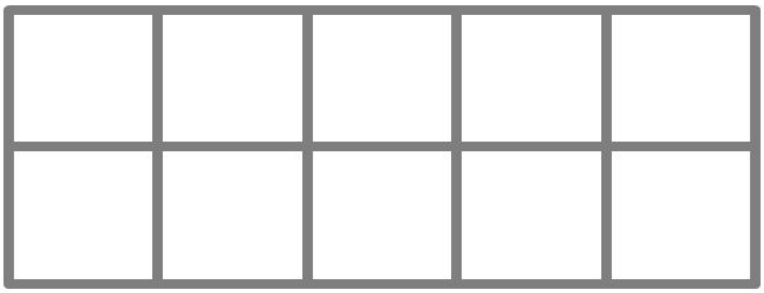

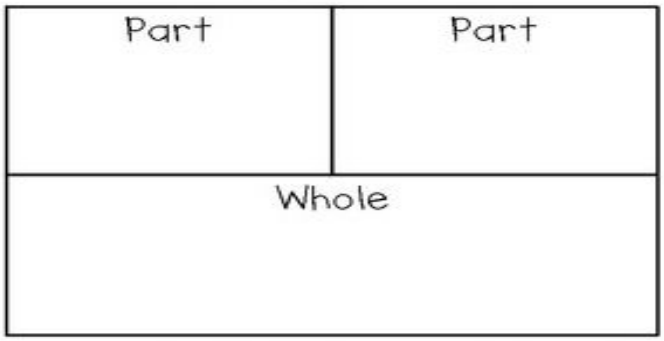
Part
Part
Whole

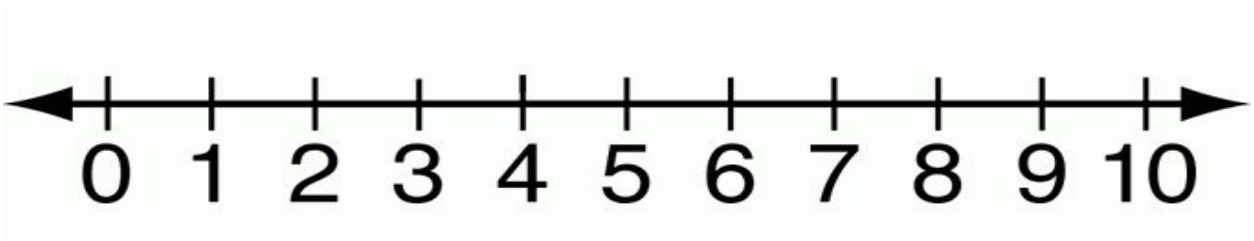
0 1 2 3 4 5 6 7 8 9 10

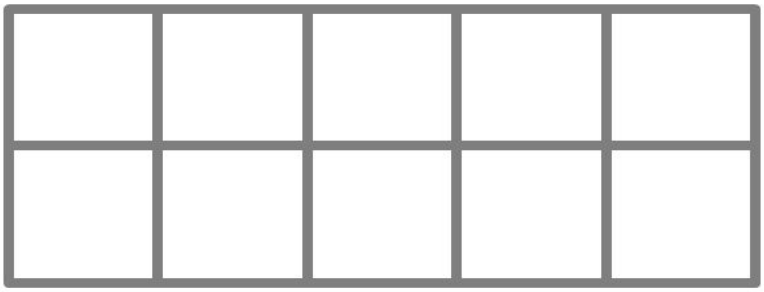

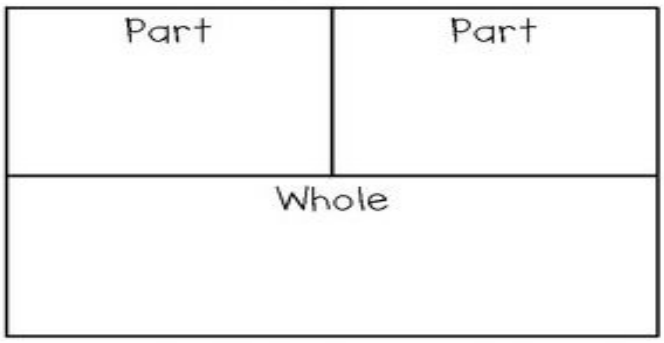
Part
Part
Whole

Identify The Coins

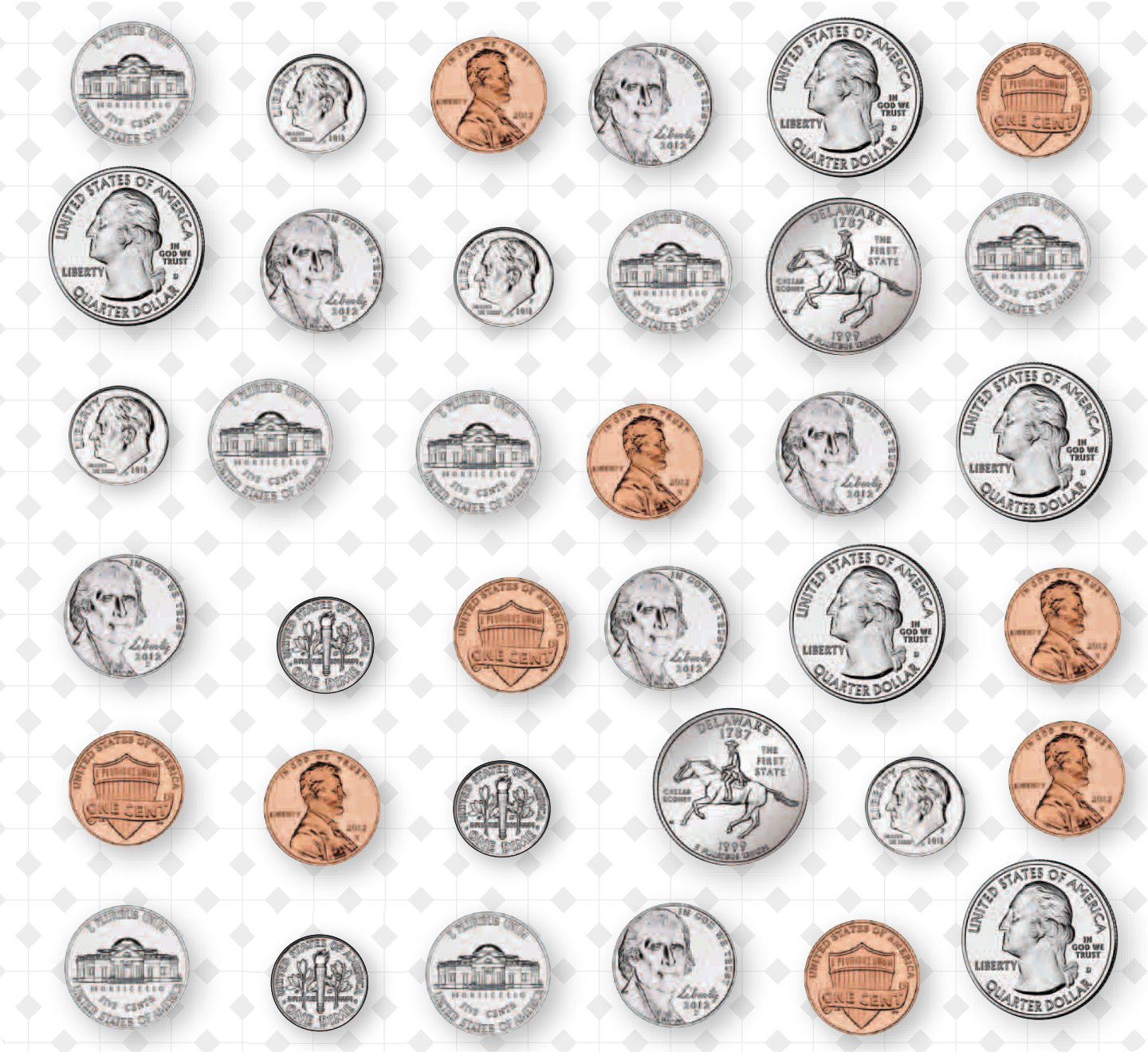

Can you tell the difference between a quarter and a nickel? What is different about a penny and a dime? Look at the coins shown below. Underline all the quarters. Circle all the dimes. Place an X on all the nickels. Put a square around all the pennies.

How many quarters did you find? ____ How many nickels did you find? ____

How many dimes did you find? ____ How many pennies did you find? ____

© 2007 - 2020 Education.com

Name_____

Missing Parts of 10

Complete the number bonds.

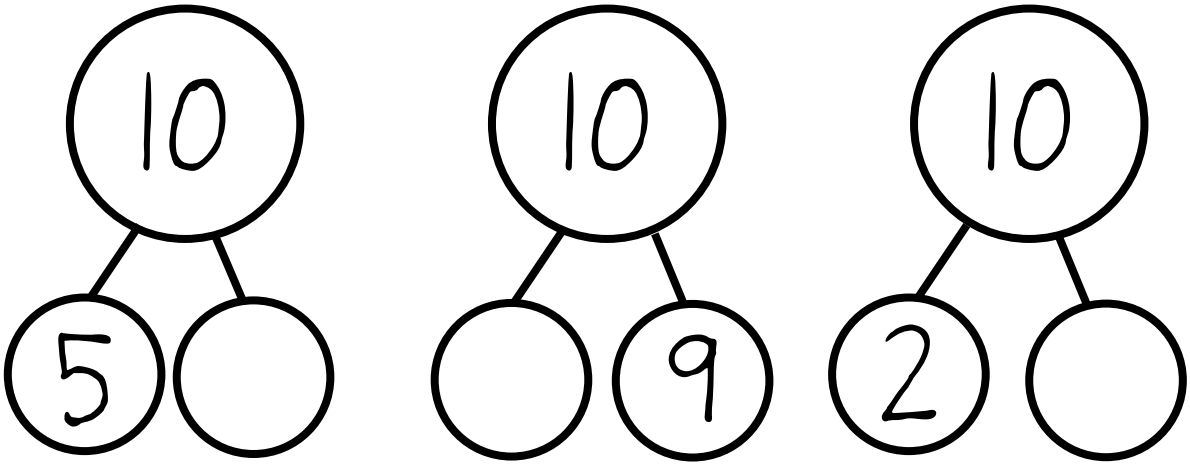

Find the missing parts.

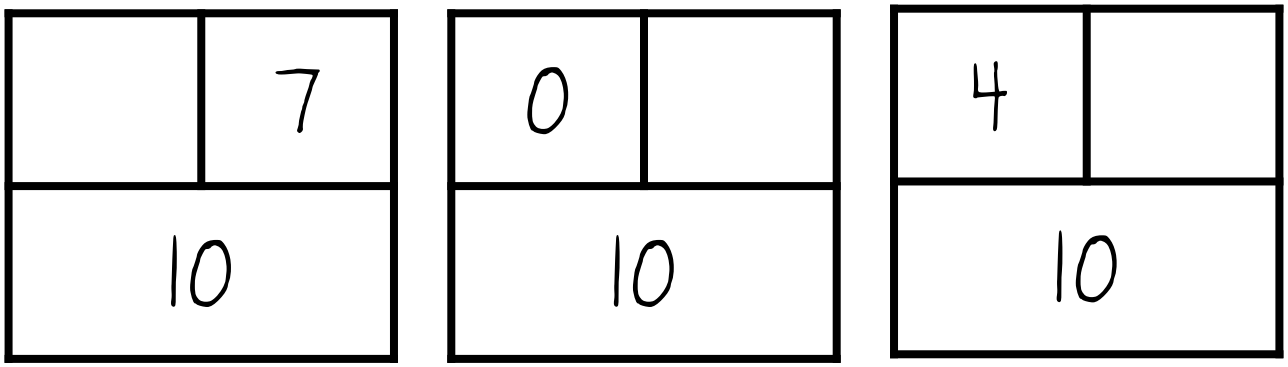

Draw the missing dots to make 10.

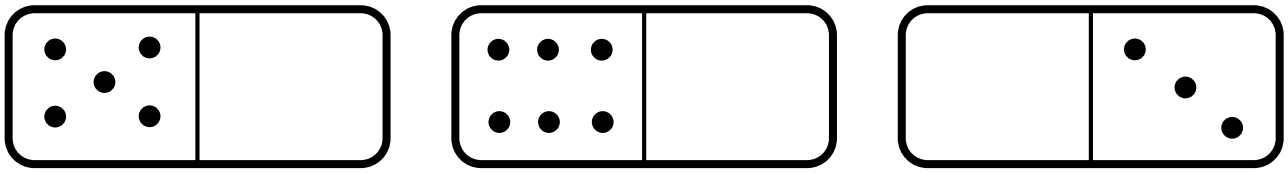

Finish the number sentences.

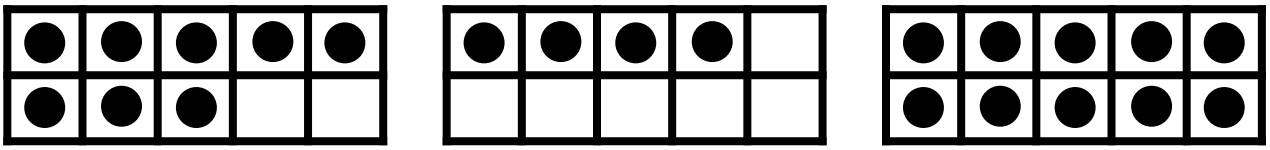

8 + ___ = 10 4 + ___ = 10 10 + ___ = 10

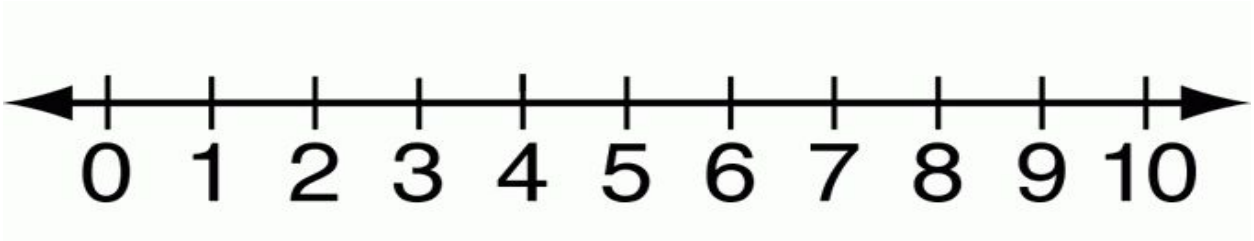
0 1 2 3 4 5 6 7 8 9 10

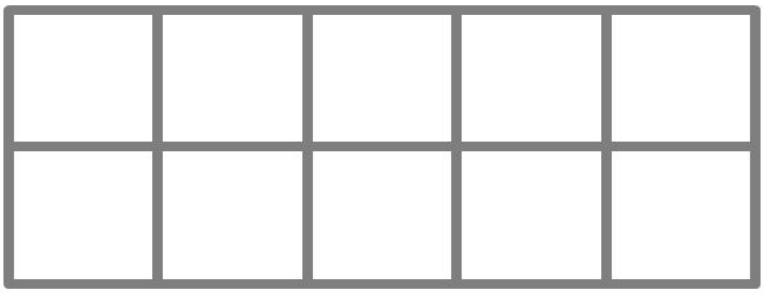

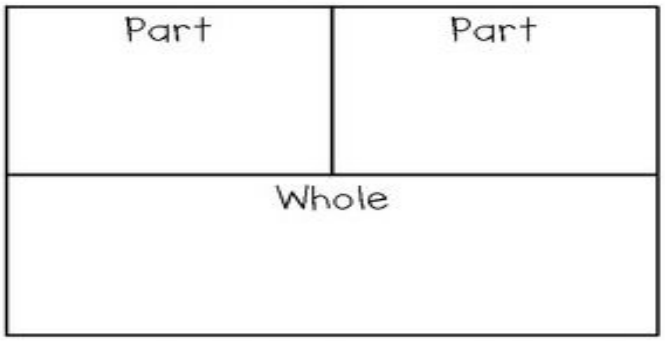
Part
Part
Whole

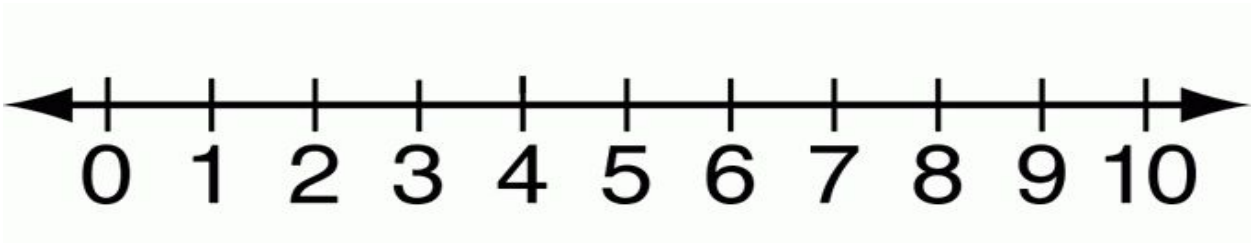
0 1 2 3 4 5 6 7 8 9 10

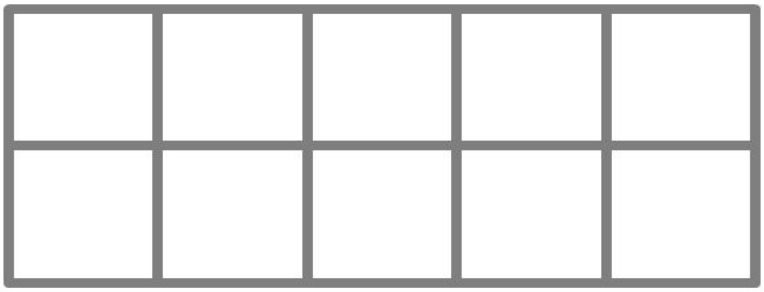

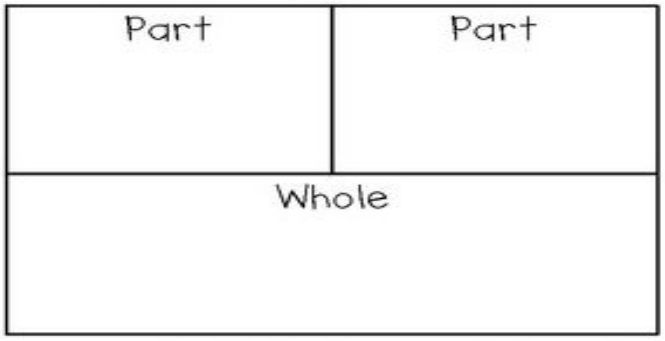
Part
Part
Whole

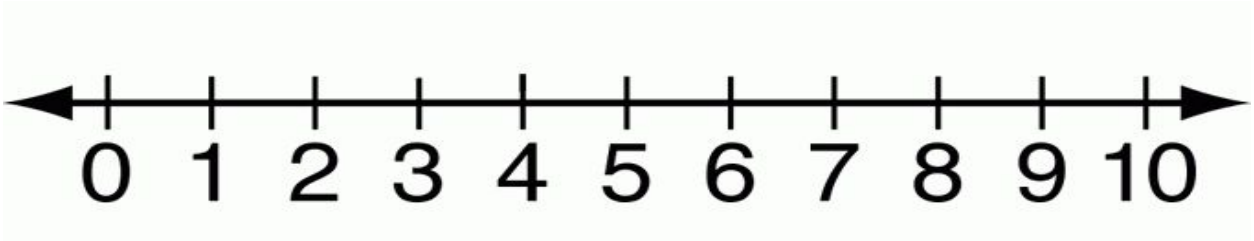
0 1 2 3 4 5 6 7 8 9 10

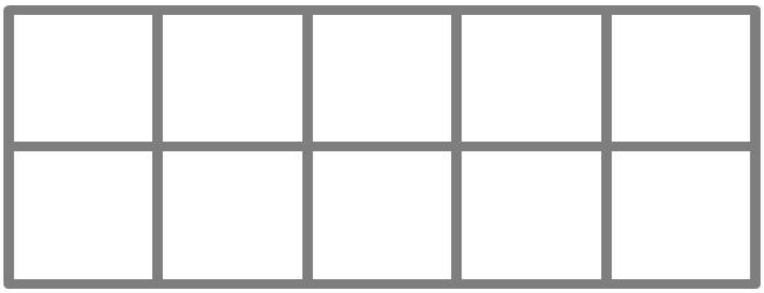

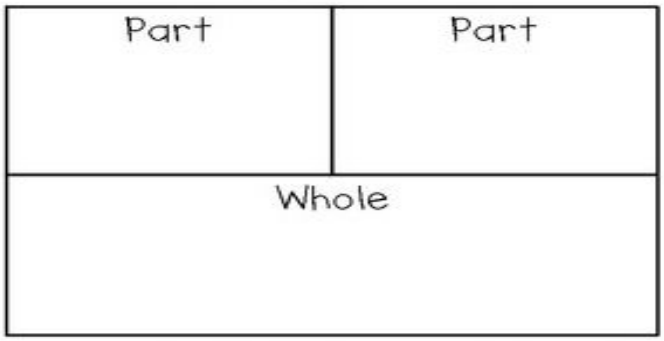
Part
Part
Whole

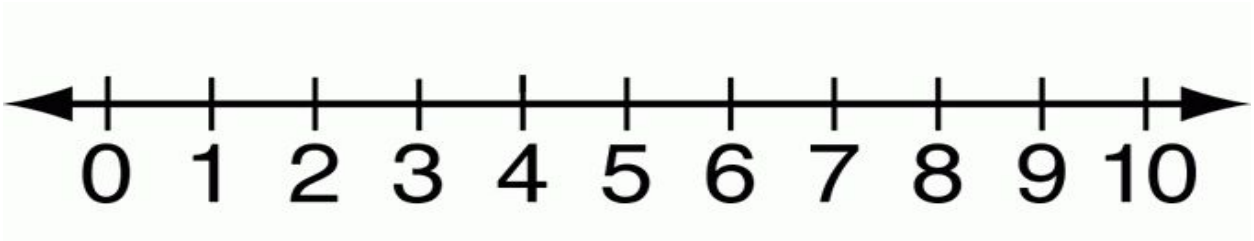
0 1 2 3 4 5 6 7 8 9 10

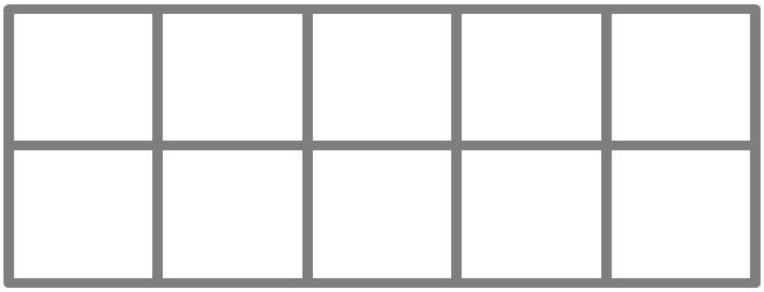

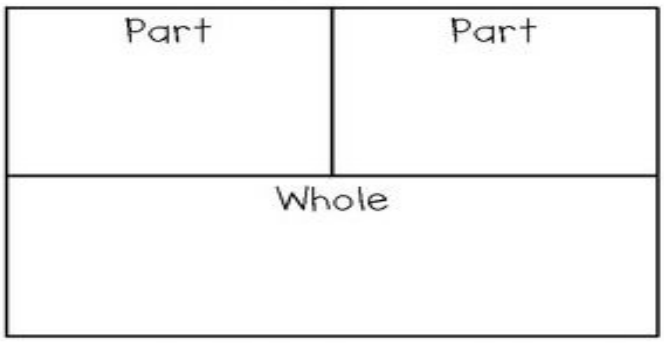
Part
Part
Whole

Name _____ Date _____

1)

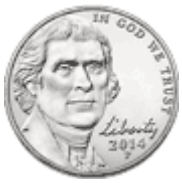

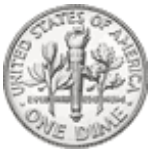

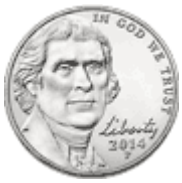

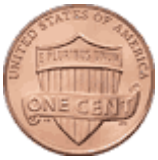

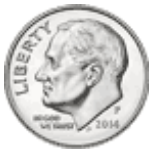

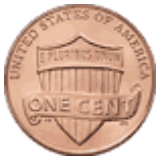

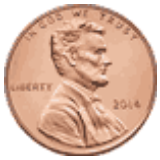

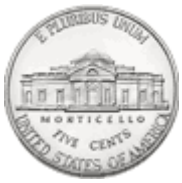

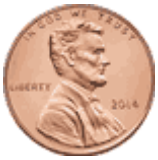

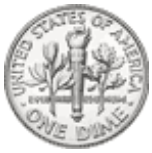

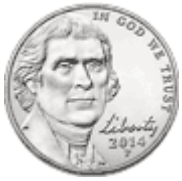

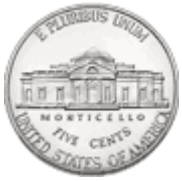

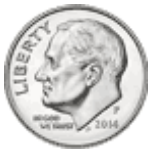

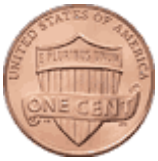

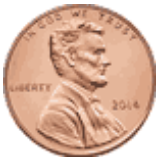

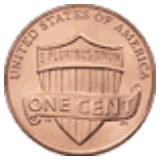

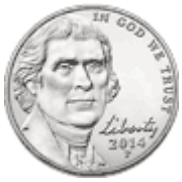

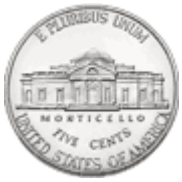

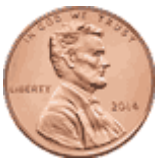

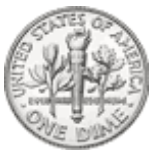

How many pennies? _____

2) How many nickels? _____

3) How many dimes? _____

Name _____ Date _____

1)

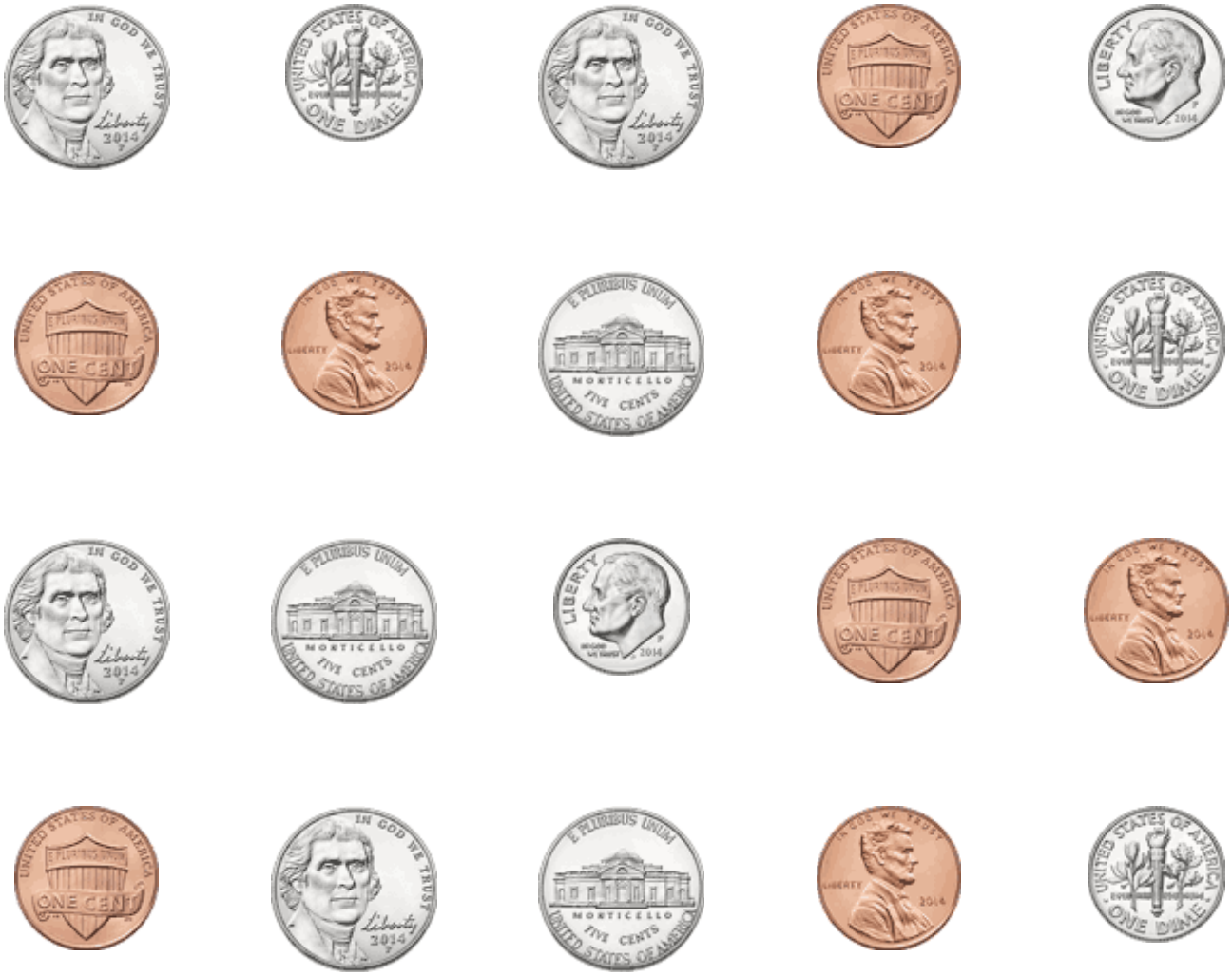

How many pennies? 8

2) How many nickels? 7

3) How many dimes? 5

Domino Number Bonds

Directions: Fill in the missing parts to complete the number bond.

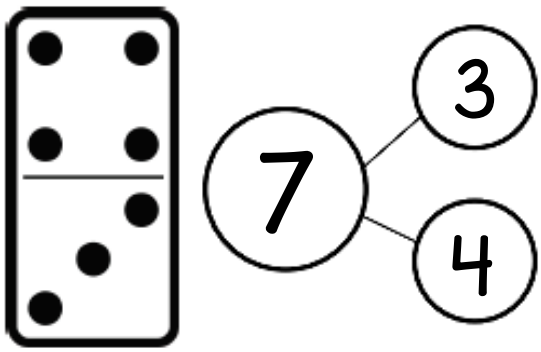

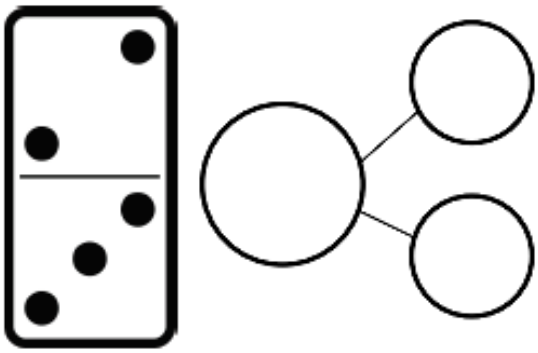

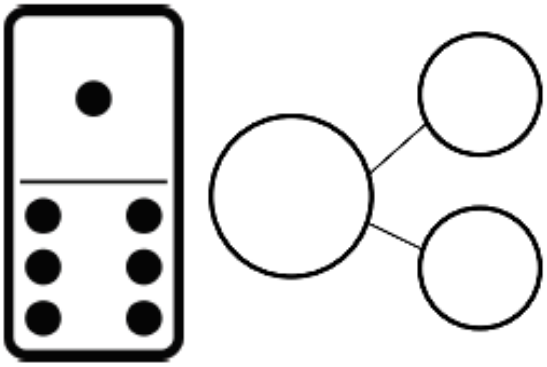

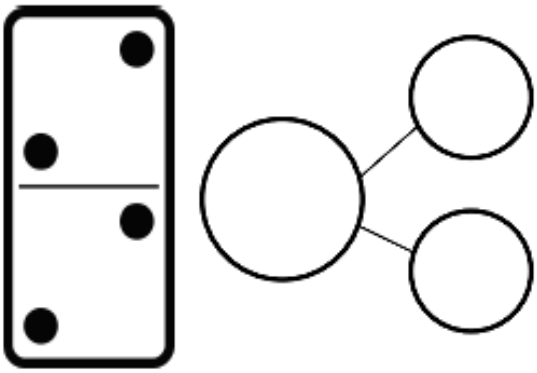

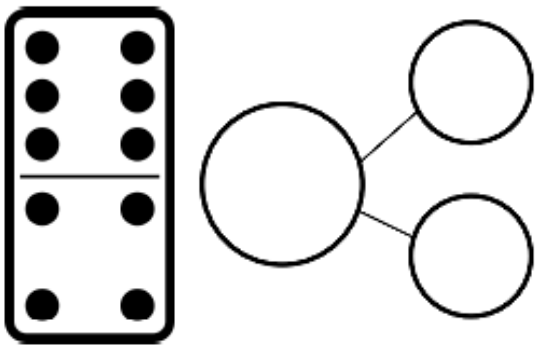

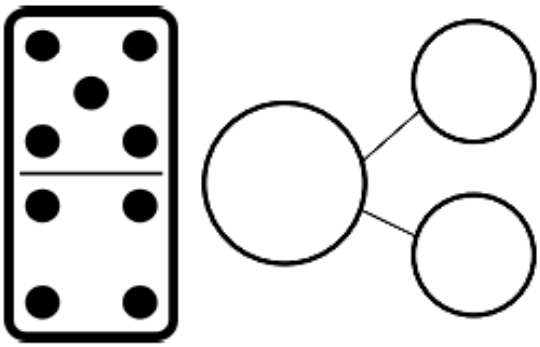

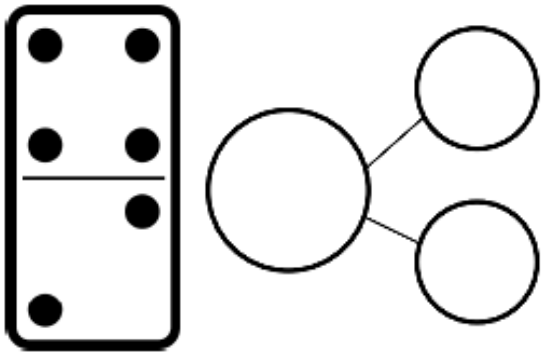

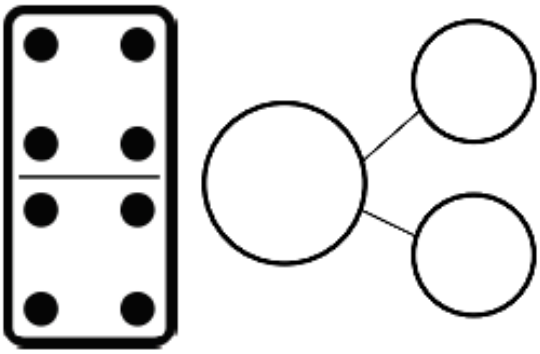

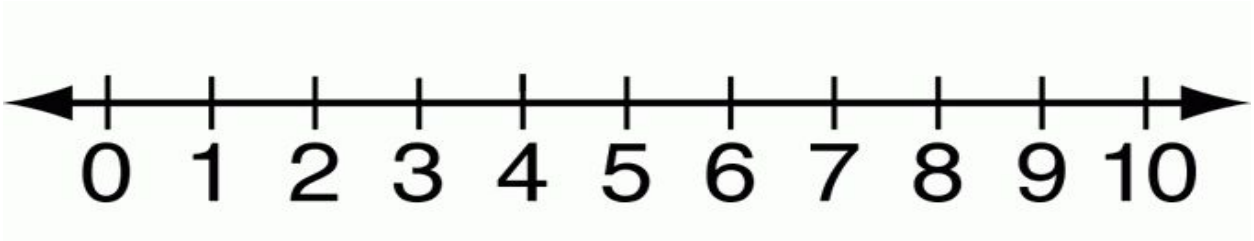
0 1 2 3 4 5 6 7 8 9 10

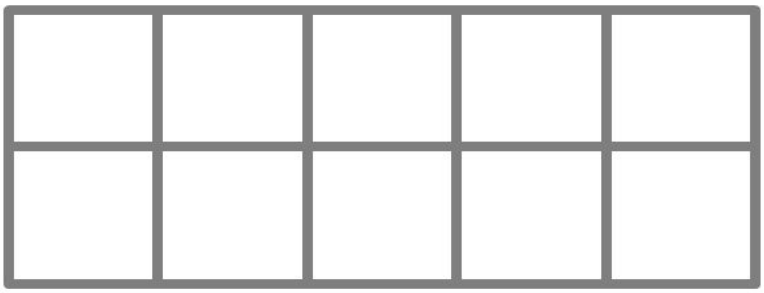

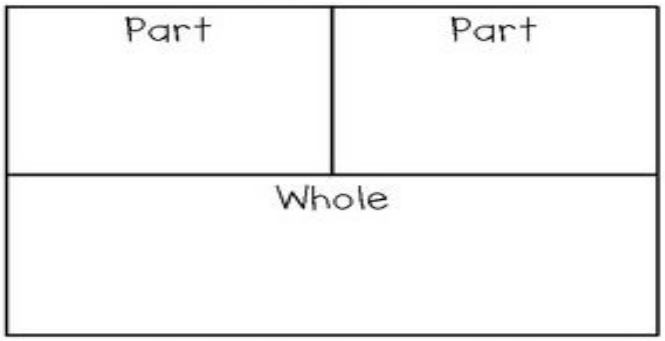
Part
Part
Whole

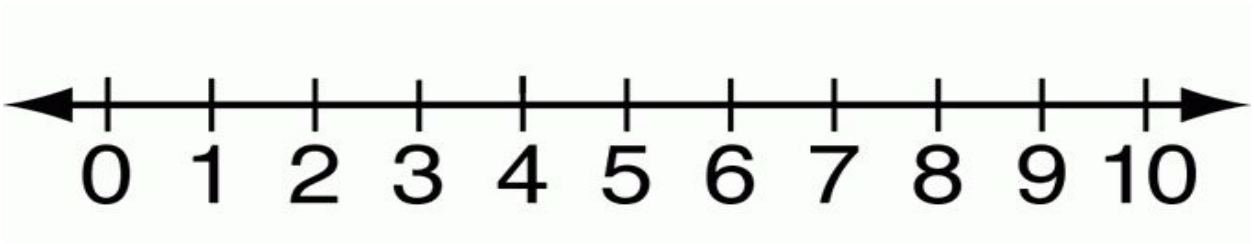
0 1 2 3 4 5 6 7 8 9 10

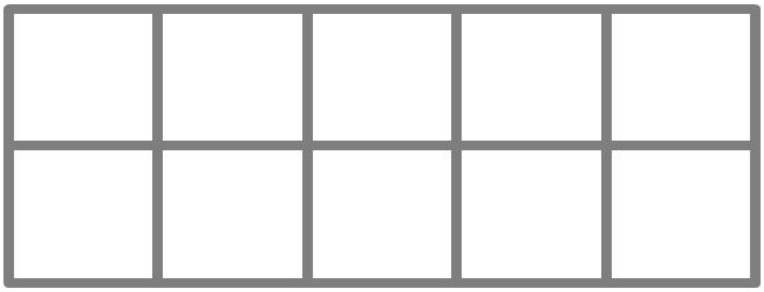

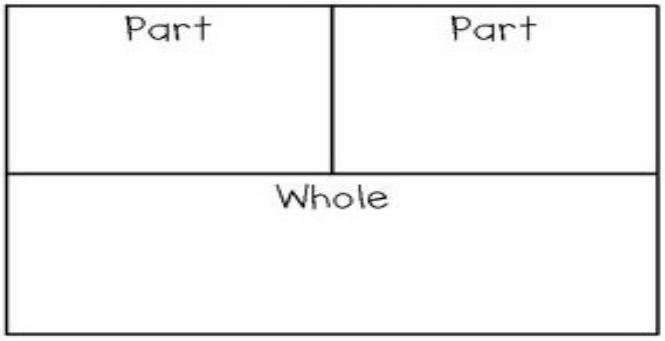
Part
Part
Whole

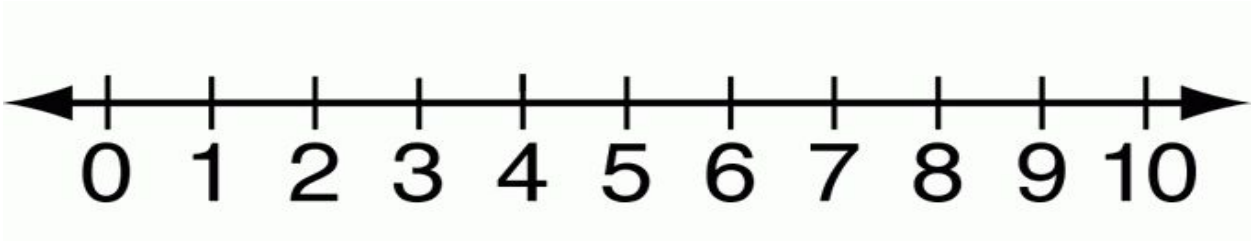
0 1 2 3 4 5 6 7 8 9 10

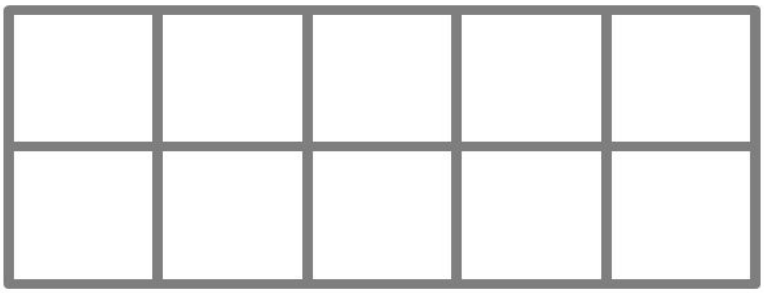

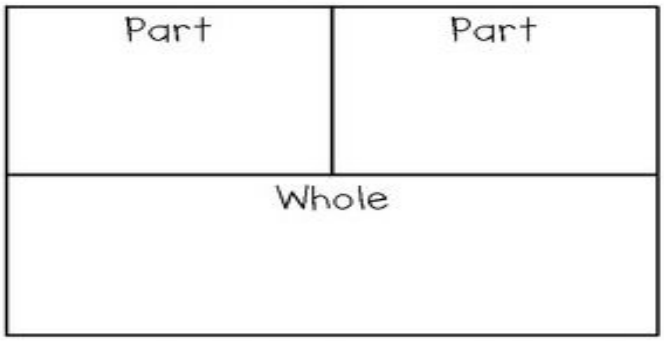
Part
Part
Whole

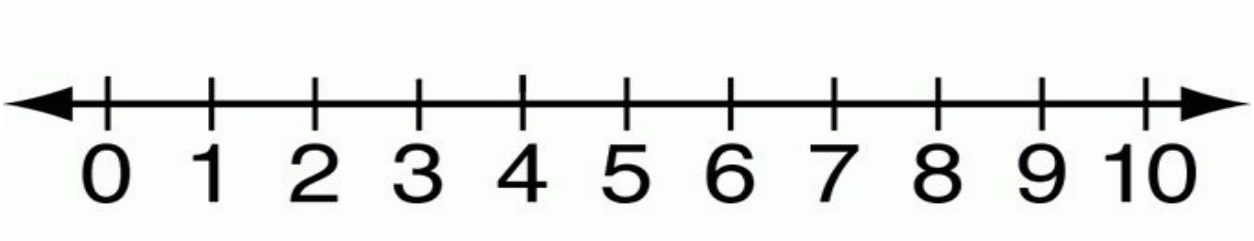
0 1 2 3 4 5 6 7 8 9 10

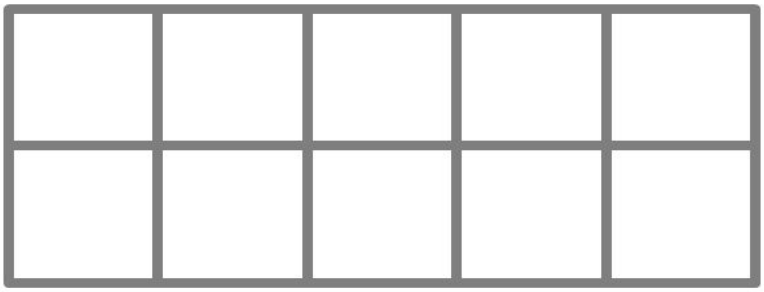

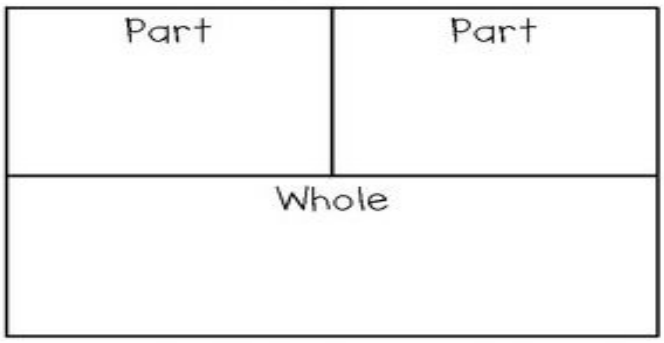
Part
Part
Whole

MATCH THE COINS

Draw a line to connect each coin on the left to its name on the right.

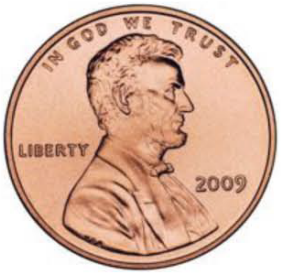

Quarter

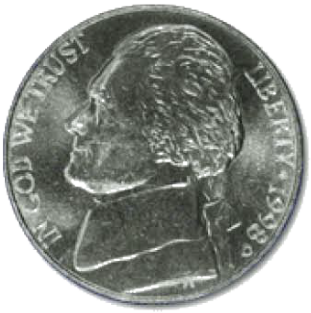

Penny

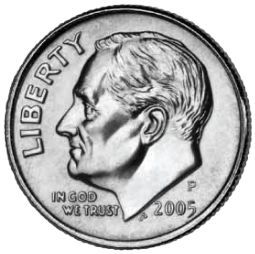

Nickel

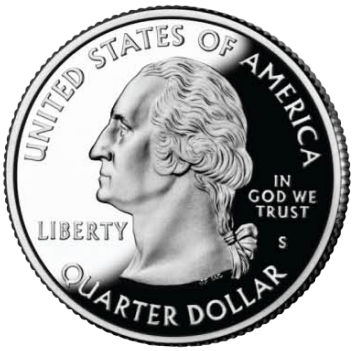

Dime

© 2007 - 2020 Education.com

Number Bonds

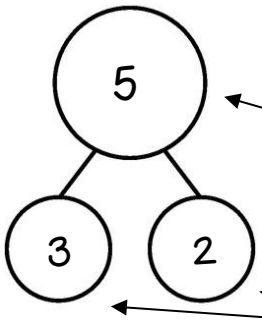

Use the subtraction problem to fill in the number bond!

Remember:

The number that is made up of the parts is the total.

The numbers that are building the total are the parts.

5-3=2

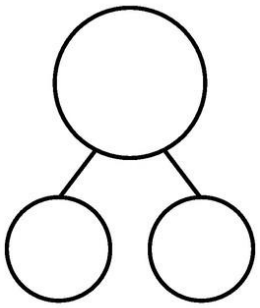

7-1=6

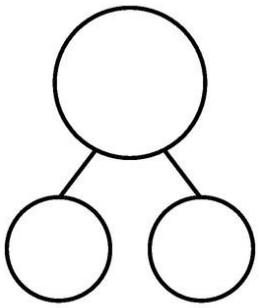

5-0=5

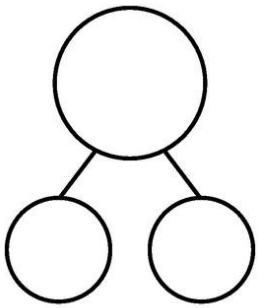

10-3=7

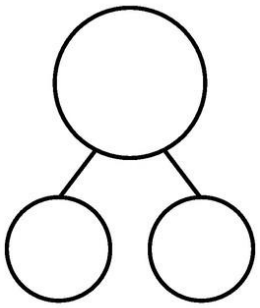

9-5=4

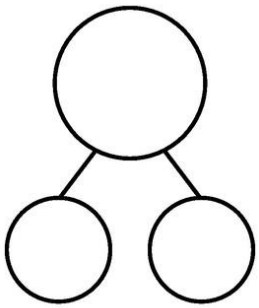

6-3=3

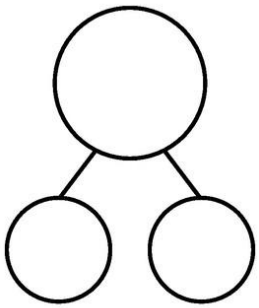

8-6=2

Work Page

ISD Grade Level: Kindergarten
ISD Content: Science
Week: May 18-22

Inspiring Greatness

ISD

INDEPENDENCE SCHOOL DISTRICT

Work Page