IMMERSE YOURSELF

MAUI OCEAN CENTER

LEARNING WORKSHEETS
FIFTH GRADE

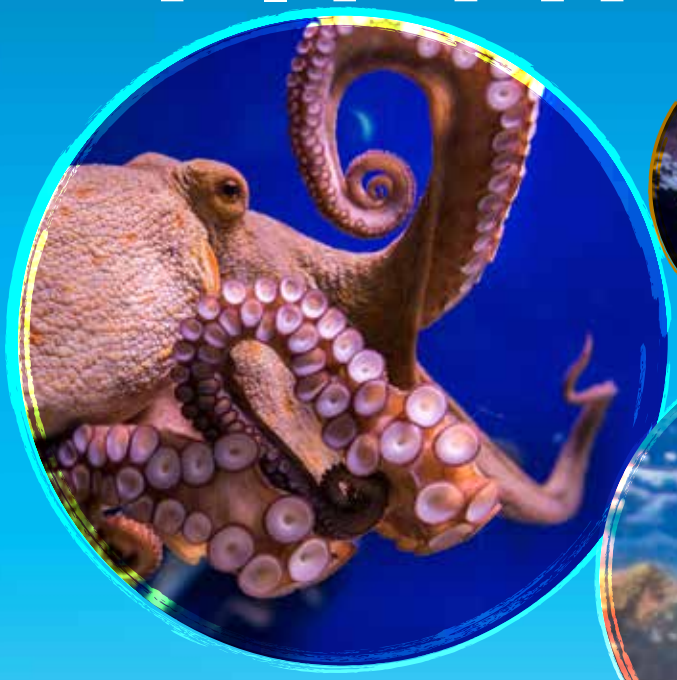

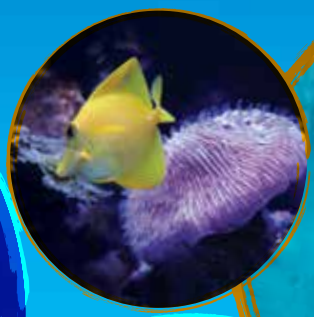

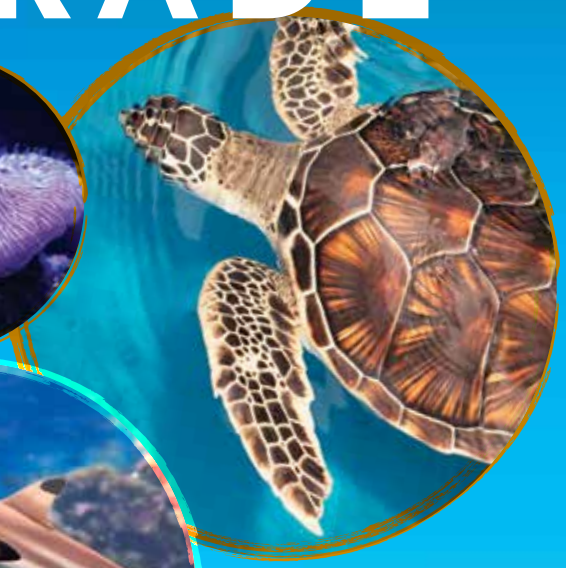

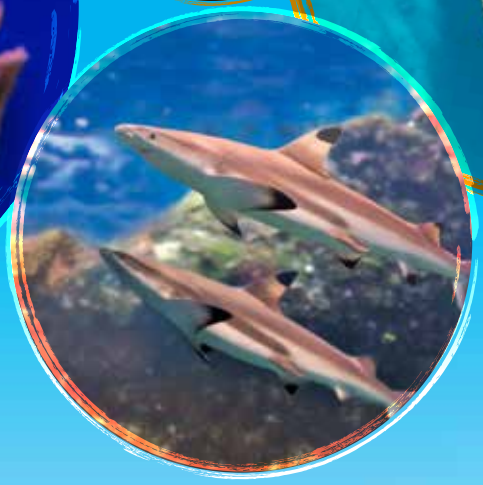

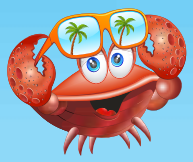

NAME:_____

Our Mission: To foster understanding, wonder, and respect for Hawaii's marine life.
E paipai i ka 'i'ini e ulu ai ka 'ike ku'una Hawai'i e ola mau ka nohona moana.

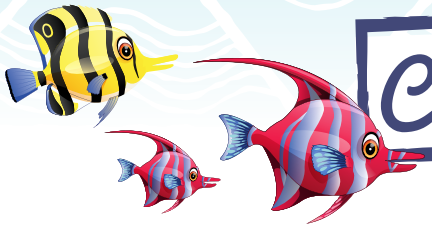

Create A Food Chain

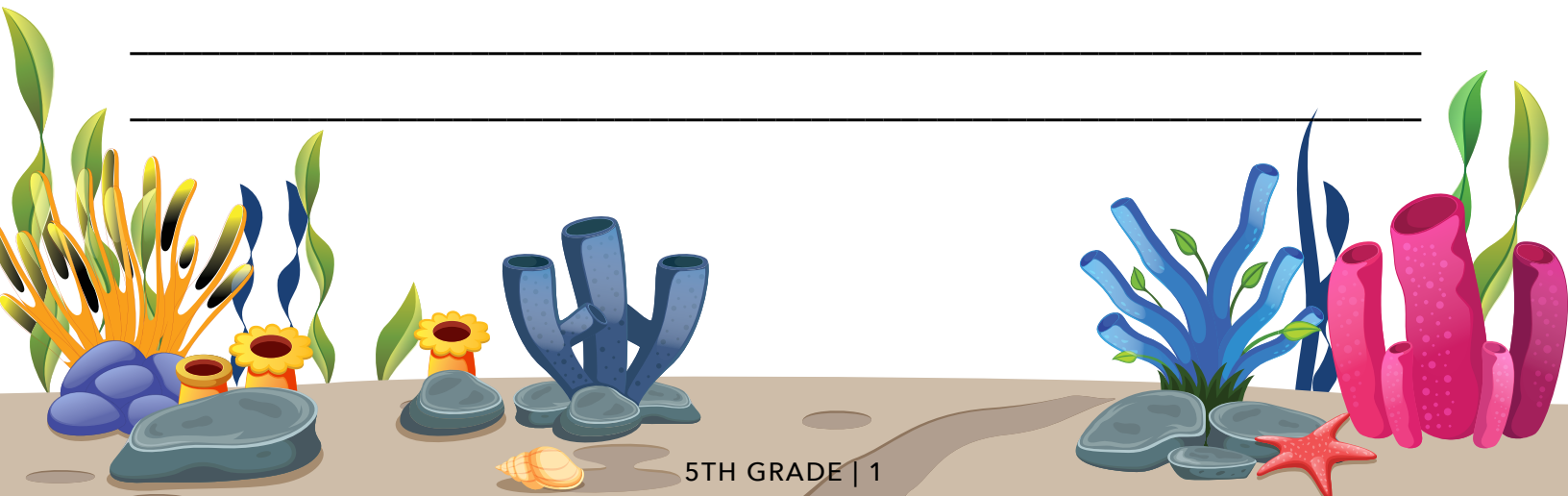

Create two different marine food chains. Be sure to begin each food chain with a Producer (plant) and end each food chain with a Decomposer (such as shrimp, crabs, or marine bacteria). Each food chain should have at least four steps.

Label the Producers (P), Consumers (C) and Decomposers (D) in each of your food chains.

Why do all food chains or food webs begin with a plant?

_____

_____

Explain the role of Consumers in a food chain or food web?

_____

_____

Describe why Decomposers are so important in a food chain or food web.

_____

_____

Inherited Traits vs. learned Behavior

Some behaviors and physical traits of living organisms are determined by genetics and are inherited (e.g. eye color), while others are learned behaviors, (e.g. communication, riding a bike). Below is a list of traits or behaviors of some marine animals. Mark whether these traits are learned or inherited by checking the corresponding box. Keep in mind that for most fish, there is little to no interaction between the young and their parents; however, in marine mammals (such as dolphins and whales) the young stay with their mothers for years.

Traits	Inherited/ instinctual	Learned behavior
Migration habits for Sea Turtles		
Migration in Humpback Whales		
The color of a fish		
Shark hunting techniques		
Learning to swim in Monk Seal Pups		
Spawning in Coral		
Communication in Dolphins		
Knowing which foods to eat		
Dolphin hunting techniques		

Look at your chart. What can you conclude about the differences between fish and marine mammals with regard to their brains?

Anatomy of A Shark

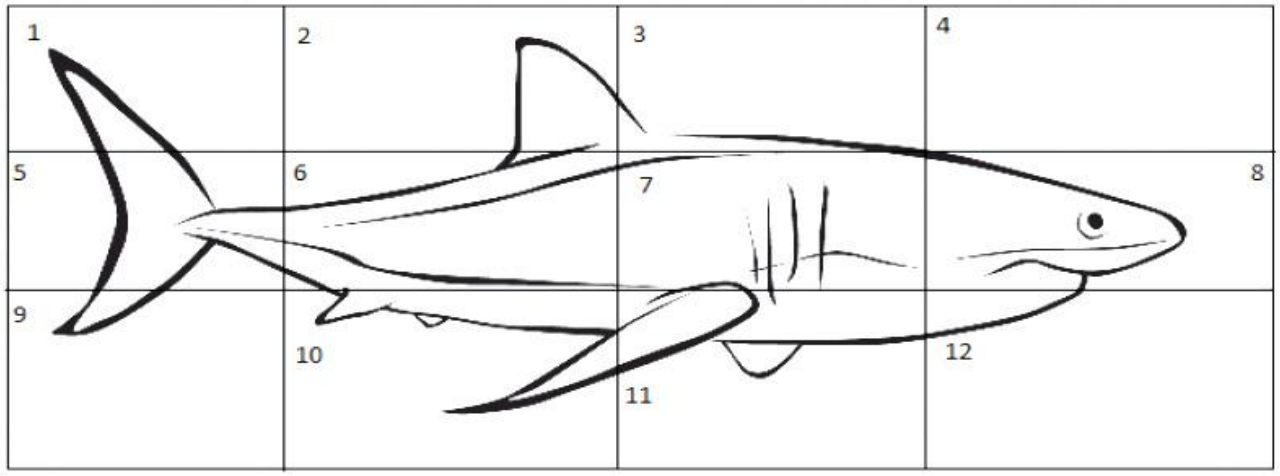

Visit our Open Ocean exhibit and observe the species of sharks that live there. Now draw a shark in the empty squares below. Use the numbered chart immediately below as a guide to help you complete your drawing.

On your drawing, label the sharks pectoral fins, caudal fin, dorsal fin, gills, mouth, and eyes.

1	2	3	4
5	6	7	8
9	10	11	12

Sharks are ancient animals that have been on Earth for a long time and still serve a very useful purpose. They eat sick and injured animals. Name one species of shark you observed in the Open Ocean exhibit._____

Fish and Their Shapes!

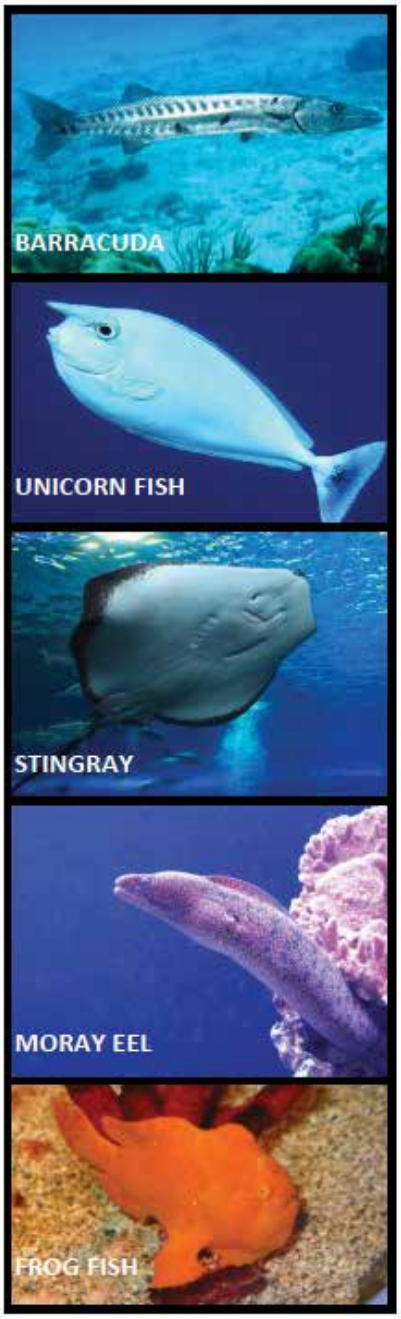

Fish come in many different shapes, sizes and colors. For part of this worksheet you will be asked to observe and make predictions about fish based on their shapes. Here is some helpful information about common fish shapes:

Body Shape –
Directly related to the lifestyle of the fish

Streamlined: Also called Fusiform, these fish are fast swimmers, gliding through water with less resistance. Usually fish that are this shape swim for long distances and are found in the open ocean.

Example: Jacks, Barracuda, Wrasse, Sharks

Laterally compressed: These fish are tall and their compressed, or flattened, body allows them to fit into narrow places and turn quickly. They are slower swimmers but can speed up for short bursts.

Example: Yellow Tang (surgeonfish), Butterflyfish, Damselfish, Unicornfish

Depressed (flat): These fish are well suited to living on or near the bottom or even in the sand.

Example: Stingrays, Flounders

Elongated: These fish have long bodies and are slow swimmers that stay close to the reef.

Example: Eels, Sea Horses, Trumpetfish

Sphere: These fish have stocky bodies and are slow swimmers. Some even use lures and light to attract prey to them rather than swimming after the food.

Example: Frogfish, Pufferfish, Porcupinefish

Staying Hydrated In Salt Water

There are two types of fish: freshwater and saltwater fish. Generally, saltwater fish cannot live in freshwater and freshwater fish cannot live in saltwater. How is it that saltwater fish are able to survive in an environment with such a high concentration of salt? The key factor behind this is a process called osmosis. To explain osmosis, we will take a look at the cells, the building blocks of all living things.

There are two main parts of the cell on which we will focus; the cell membrane and the cytoplasm. Think of the cell membrane as a "skin" that surrounds the cell and the cytoplasm as the gel-like substance that fills the cell and surrounds its contents. The job of the cell membrane is to keep everything inside safe, and to keep a balance between the levels of chemicals (mostly salts) in the cell and in the surrounding environment. Cells work to keep the levels (or concentrations) of chemicals on the inside the same as those on the outside. This is accomplished because the cell membrane allows water to pass in and out of the cell.

What does this all mean?...

If a cell that was previously surrounded by freshwater is suddenly exposed to saltwater, the cell membrane will allow most of the water inside the cell to leave. This makes the cell shrink, and increases the concentration of salt in the cytoplasm so that the concentration inside the cell becomes equal to the concentration outside the cell again. So the cell membrane lets water move through it from areas of low concentration (less salt, more water) to areas of high concentration (more salt, less water). The process is called osmosis. This helps to keep the concentration of chemicals the same inside and outside of the cell.

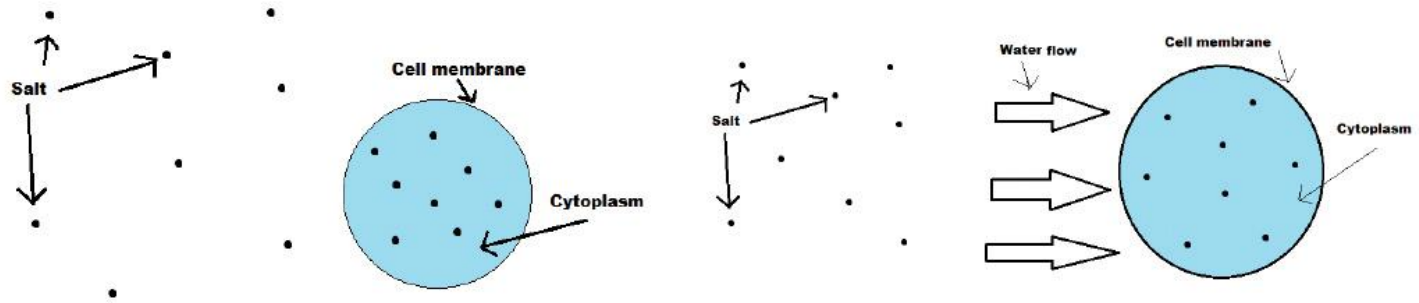

In the example below, you can see how the water moves into the cell from an area of low concentration to an area of high concentration. The cell getslarger because it filled with water.

Just like humans, fish need salt in their bodies to keep them alive, but too much or too little is not a good thing. Fish found in saltwater use their kidneys to filter out the extra salt and get rid of it through waste, just like in people. By getting rid of all that extra salt water they are able to maintain a healthy level of salt in their body and stay hydrated.

Saltwater Fish vs. Freshwater Fish

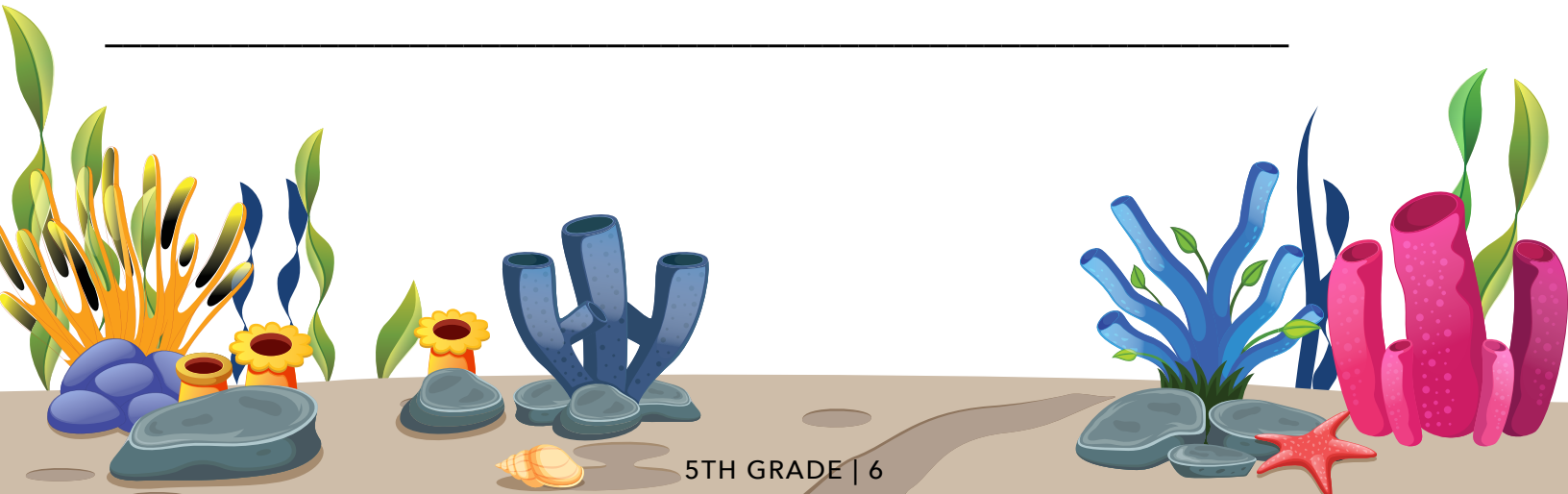

Using what you have learned about osmosis, predict what would happen to the cell of a saltwater fish if it swam into freshwater (where the salt concentration is extremely low) and what would happen to the cell of a freshwater fish if it swam into saltwater (where the salt concentration is extremely high).

Saltwater fish in freshwater:

_____

_____

_____

_____

_____

_____

_____

_____

Freshwater fish in saltwater:

_____

_____

_____

_____

_____

_____

_____

_____

Coral Reef Dwellers

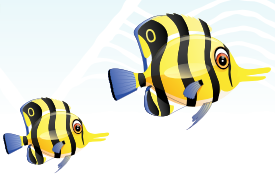

Find two animals that live in different sections of the reef. Draw these animals and write where on the coral reef you found them (shallow, mid, deep). Explain why you are likely to see them in these different parts of the reef.

Animal #1

_____

_____

_____

Animal #2

_____

_____

_____

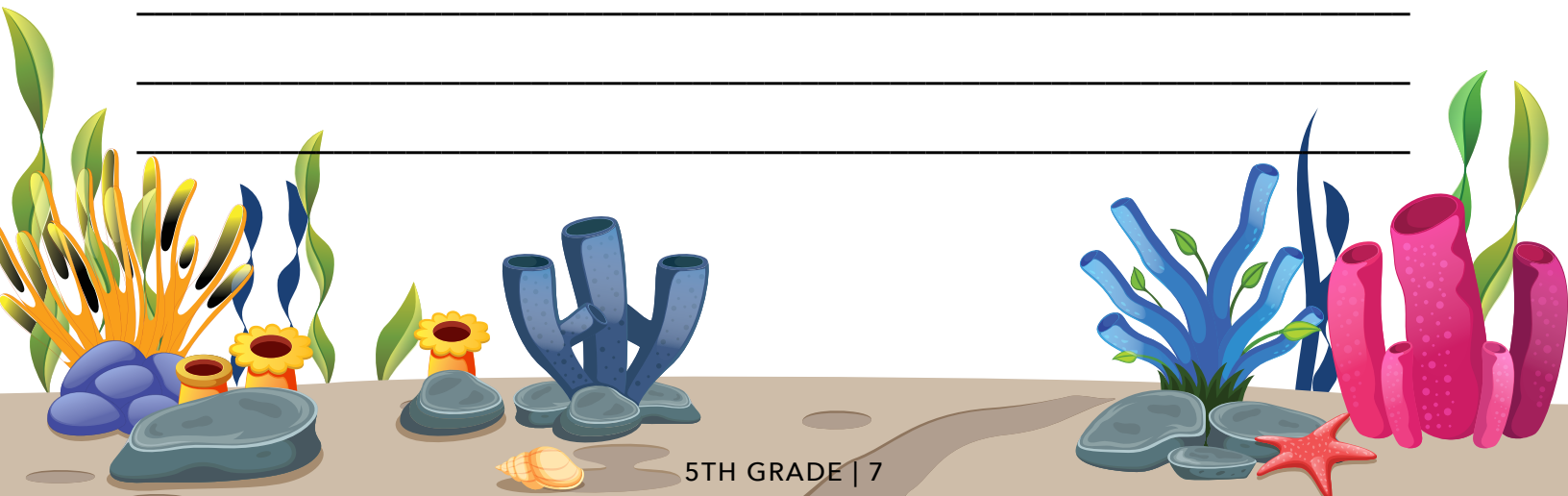

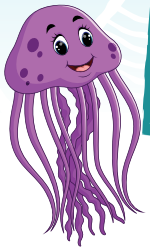

Ocean Drifters

Plankton are animals that drift with the ocean currents. Marine plankton includes both plants (phytoplankton) and animals (zooplankton). Visit the Sea Jelly exhibit in the Open Ocean building and answer the following questions:

1. Draw a sea jelly and label the tentacles.

2. Are sea jellies a type of plankton? Why?

_____

_____

_____

3. A mutualistic relationship is when two animals are beneficial to one another. The upside down sea jelly displays a unique relationship with a type of plant. Describe this symbiotic relationship and the type of plant it benefits from. How did this sea jelly get it's name?

_____

_____

_____

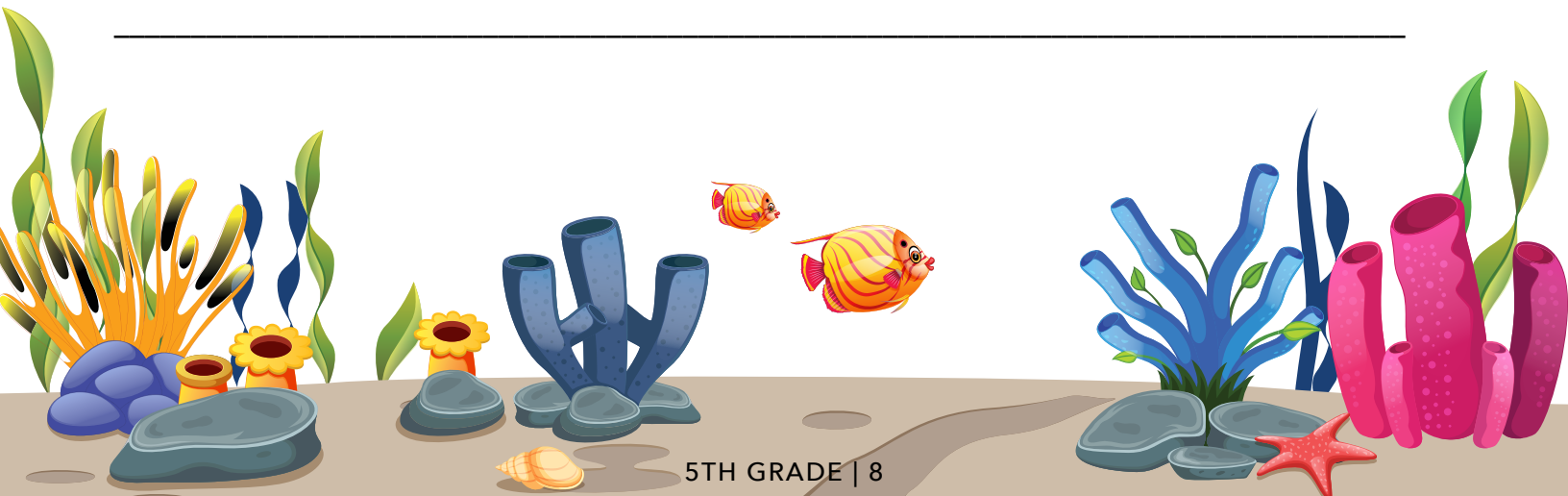

Scavenger Hunt

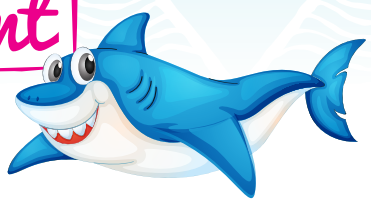

Can you find all the different animals listed in the chart below?
Challenge yourself to find each one and answer the questions.

Fish: Vertebrate animals that live in the water, breathe with gills and usually have fins and scales.
Crustaceans: Invertabrates that mostly live in water and have a hard shell, a segmented body and jointed appendages.
Mollusk: Invertabrates that include snails, slugs, mussels and octopus

Animal Name	Name a unique characteristic (color, shape, abilities, where it lives)	What kind of an animal is it? (fish, crustacean, mollusk)
Convict tang		
Knobby sea star		
Tiger cowry		
Cardinal fish		
Whitemouth moray		
Milletseed butterflyfish		
Banded coral shrimp		
Green sea turtle		
Scalloped hammerhead		
Moon sea jelly		
Mushroom coral		
Hawaiian Squirrelfish		