Name: _____

Geese that lay eggs should have about seventeen hours of light each day. How many hours of darkness do the geese have?

Jessica has 22 long books and 15 short books. How many books does she have in all?

One year on Pluto is equal to 248.54 Earth years. Round the decimal off to the nearest tenth.

How many total legs are on 7 owls?

12 + 6 - 12

24 ÷ 4 =

Mary and her family are going on a trip to the beach. It is 28 miles from their house to Jonesboro, 21 miles from Jonesboro to Charlotte, and 26 miles from Charlotte to the beach. How far is it from Mary's house to the beach?

The delegates to the World Hello Day meeting were divided into equal groups. If each group had 6 people and there are 144 people at the meeting, how many groups will be at the meeting?

Mr. Brown bought a western saddle for his horse at a cost of $337.76. He also bought 12 silver conchos for $3.84 each and a pair of stirrups for $100.63. How much did he spend in all?

Is 428 closer to 400 or 500?

Write the least possible 2-digit number without repeating any numbers.

The number 63 is more than the number 7 by how much?

Name: _____

Jacob has a cube with a different color on each side. It is part of his Knights and Dragons game. If he rolls the cube and it has red, blue, or green up, he moves five spaces. If it has any other color up, he moves two spaces. What is the probability he will move five spaces on his first roll?

Amanda is going to stay with her grandmother this summer. She will be there for 4 weeks. She packed all her clothes in a red suitcase. The suitcase has 4 sides. Two of the sides are 24 inches long. One side is 30 inches long. One side is 20 inches long. What is the perimeter of the suitcase?

In the parking lot there are 12 vehicles. There are 4 SUVs. What fraction of the vehicles are not SUVs?

A book has 5 pages. Each page has 10 dimes. How many dimes in the book?

How many hundreds are in the number 3,100?

For the summer program 138 children came to the park. They were divided into 6 groups. How many children were in each group?

There are 6 cats, 9 dogs, and 10 other kinds of pets in the Dress Up Your Pet Day parade. What is the chance that one of the dogs will win the first place ribbon?

Amy is quietly counting the money from her pocket. She has 5 quarters and 4 nickels. Rosa has the same amount of money in dimes and nickels. She has 20 coins. How many dimes and nickels does Rosa have?

20 + ____ + 25 = 61

Write the number that has exactly 10 ones.

5 x 2 - 8

Name: _____

Our class bought balloons for the first grade students on Mirth Day. We bought 14 red balloons, 12 green balloons, 8 blue balloons, and 11 yellow balloons. How many balloons did we buy in all?

On Monday, Paul chopped down 3,258 trees. On Tuesday, he did not feel well. He only chopped down 1,112 trees. How many trees did he chop down on Monday and Tuesday?

Two prime numbers are each greater than 1 and less than 21. When these two prime numbers are added together, they have a sum of 28.

What are the two prime numbers?

Pumpkins are on sale for $2.27 per pound. Hunter bought a 3-pound pumpkin. Adam bought a 7-pound pumpkin. How much more did Adam pay?

word root **com** can mean **festivity** **comedy, comedian**

Name: _____

Complete each pattern, using the same rule. Write what the rule is.

2, 0, 0, 0, 0, 2, 0, 0, 0, 0, 0, 0, 2, 0,

0, 0, 0, 0, 0, 0, 0, 2, 0, 0, ___, ___, ___, ___

7, 5, 5, 5, 5, 7, 5, 5, 5, 5, 5, 5, 7, 5,

5, 5, 5, 5, 5, 5, 5, 7, 5, 5, 5, ___, ___, ___

Complete each pattern. Write what the rule is.

33, 37, _____, _____, 53, 61, 69, 79, 89, 101, 113, 127, 141, 157, 173, 191

35, 39, 43, 49, 55, _____, _____, 81, 91, _____, 115, 129, 143, 159

Name: _____

Jenna's grandfather is a truck driver. She made some cookies for him during Truck Driver Appreciation Week. She took $5 to the store. She spent $2.45 for chocolate chips and $1.65 for milk. How much change did she get back?

Ms. Clark went to the store to buy fruit. She wanted to make a salad for the picnic. She bought 3.2 pounds of bananas, 2.7 pounds of sugar, 3.5 pounds of hot dogs, 2.2 pounds of strawberries, 4.2 pounds of oranges, and 4.3 pounds of ground beef. How many pounds of fruit did she buy?

Eggs cost $1.35 for one dozen. How much would it cost to buy three dozen eggs?

How many days are there in three full weeks?

_____

Write the number for four thousand, two hundred seven.

_____

$$\begin{array}{r} 20 \\ 54 \\ +\ 12 \\ \hline \end{array} \qquad \begin{array}{r} 74 \\ 96 \\ +\ 18 \\ \hline \end{array}$$

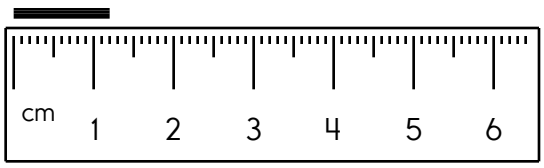

Write the length in centimeters.

_____

Which is larger, 0.9 or 8?

_____

$$\begin{array}{r} 51 \\ +\ 75 \\ \hline \end{array}$$

How many hours are in two days?

_____

09:00

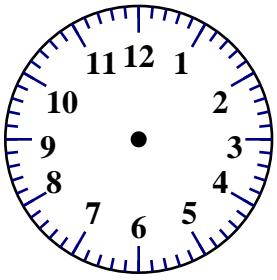

How many days are in March?

_____

$$\begin{array}{r} 3 \\ \times\ 8 \\ \hline \end{array}$$

word root **se** can mean **apart or aside** **secede, secession, seclude**

Name: _____

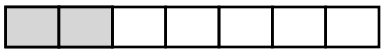

Write a fraction to represent what is shaded.

_____

What is the area of a square that measures 8 ft on one of its sides?

_____

What is half of 26?

_____

What is the value of the BIG digit?

40,6**4**9

_____

$$\begin{array}{r} 9 \\ \times\ 5 \\ \hline \end{array}$$

Color in $\frac{1}{3}$ of the rectangle.

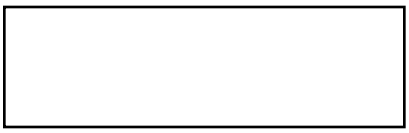

Locate where to put the number 700,000 and label the point B.

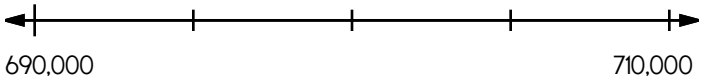

Write the ordinal number that comes after ninety-third.

_____

Write 326 in expanded notation.

_____

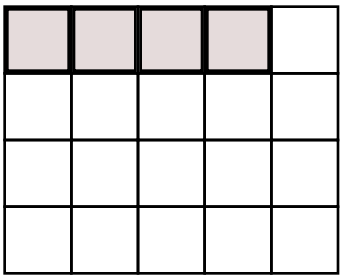

What fraction of the box is shaded?

$\frac{\square}{5}$

What are 34 tens equal to?

_____

Write two odd numbers that when added together equal the even number 12.

_____

Share 20 equally among 4.

_____

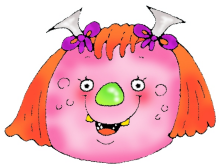

- ○ uly
- ○ ugy
- ○ ugly
- ○ ugl

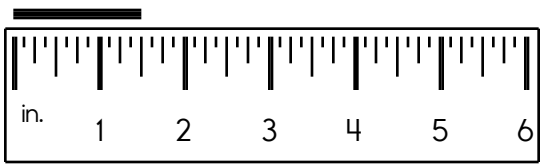

Write the length in inches.

_____

Name: _____

Fill in the blanks with these numbers:
8, 5, 3

	8	8
-	☐	☐
	☐	0

Fill in the blanks with these numbers:
3, 6, 1

	7	9
-	6	☐
	☐	☐

What polygon has six sides?

_____

Do you use A.M. or P.M. to write 8:00 in the evening?

_____

This is the look at one cube that is turned around a few times.

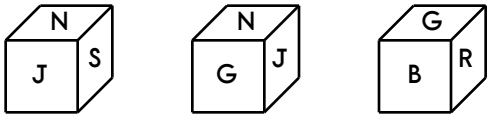

This pattern can be folded into the cube. Fill in the missing boxes.

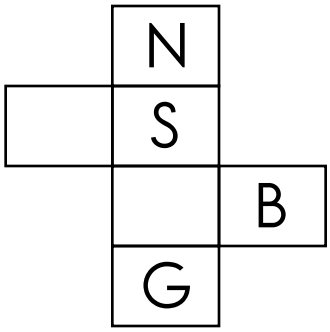

- ○ bihga
- ○ bihgann
- ○ began
- ○ bega

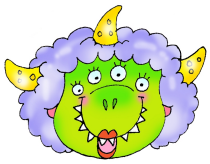

What are the first four multiples of 5?

_____

Write an odd number with a five in the hundreds place.

_____

Is 78 smaller than 87?

_____

Round the number to the place value of the BIG number.

96,348

_____

How many inches are in three feet?

_____

The factors of 15 are ____ 3 5 ____

	9 8
-	1 0

What is a good estimate for 269 times 12?

_____

Name: _____

13,409 - 8,916	6,668 - 1,478	15,018 - 6,739	7,948 + 3,031
3,922 + 1,844	5,866 + 6,315	10,821 - 1,019	14,990 - 5,359
5,845 + 5,604	3,761 + 3,734	10,346 - 1,928	8,272 + 3,900
5,059 - 2,666	1,547 + 1,692	12,709 - 3,093	18,468 - 9,931
8,031 + 6,503	4,201 + 1,657	6,431 + 5,111	7,226 - 4,663
7,255 - 5,585	8,776 + 3,362	11,537 - 7,512	8,823 + 6,242
5,661 + 6,885	7,452 - 5,436	11,509 - 7,602	11,330 - 9,168

7
+ 7
□

+ 2
□

+ 4
□

+ 6
□

- 4
22
+ □

27
- 5
□

+ 4
□

- 4
22
+ □

30
- □
22

Name: _____

1 • 4 • - • 9 • = • 7 • - • 2 • - • - • 0 • 5 • - • 1 • 7 • 7 • 5
3 • 4 • 2

Use the pieces above to help you fill in the runaway math puzzle.

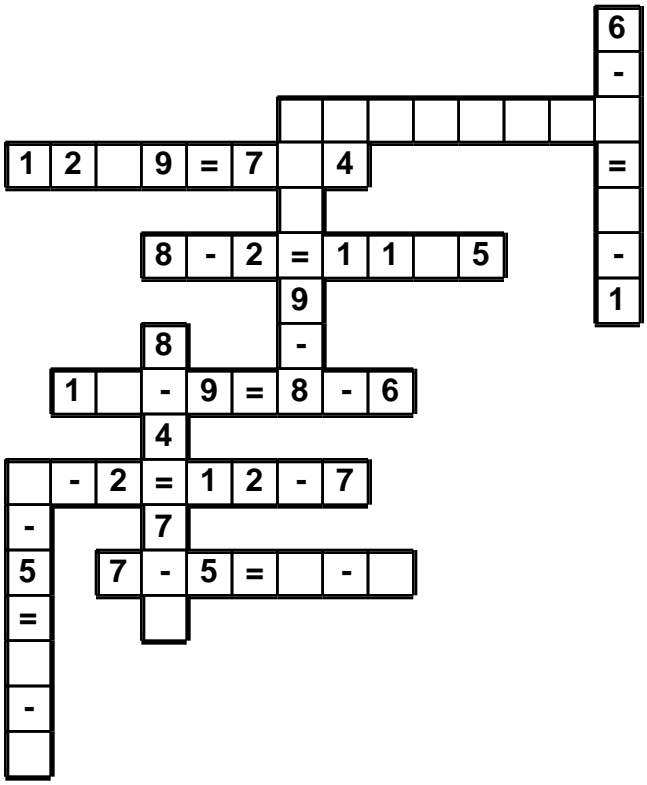

Write the hidden word. Start at one letter and then move either left or right.

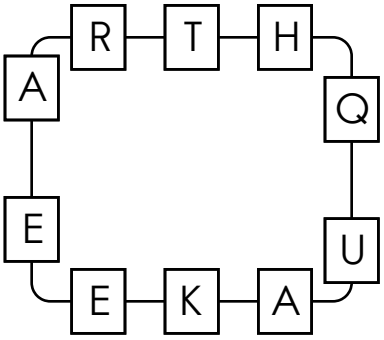

_____

Which is larger, $\frac{2}{3}$ or $\frac{1}{3}$?

_____

The candy factory made 3,758 pounds of peanut butter fudge. What is the value of the digit 5 in 3,758?

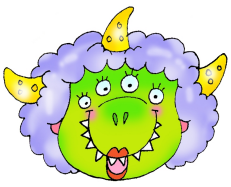

- ○ uhlawn
- ○ alang
- ○ along
- ○ elang

Name: _____

	1	6
x		9

	8	8
x		4

	1	4
x		3

	6	7
x		8

	5	8
x		4

	2	8
x		7

	7	3
x		5

	5	5
x		9

	5	3
x		8

	8	4
x		8

	6	3
x	2	8

	3	7
x	4	1

	4	2
x	9	1

	9	4
x	9	0

	6	6
x	6	4

	4	7
x	9	3

	6	0
x	6	7

	3	8
x	6	4

Name: _____

	2	7
x		5

	1	1
x		6

	7	6
x		3

	3	8
x		4

	6	3
x		3

	9	5
x		8

	3	1
x		5

	6	3
x		7

	1	6
x		6

	8	6
x		2

			6	6
		x	3	9

			3	9
		x	7	6

			7	7
		x	9	6

			1	8
		x	5	2

			2	6
		x	5	7

			3	8
		x	8	2

			1	8
		x	5	5

			5	1
		x	5	8

Name: _____

This puzzle has a large number in the middle, which is the sum of the four numbers that surround it.

Example:
80 + 30 + 2 + 90 = 202

Example:
90 + 30 + 2 + 60 = 182

Sample:

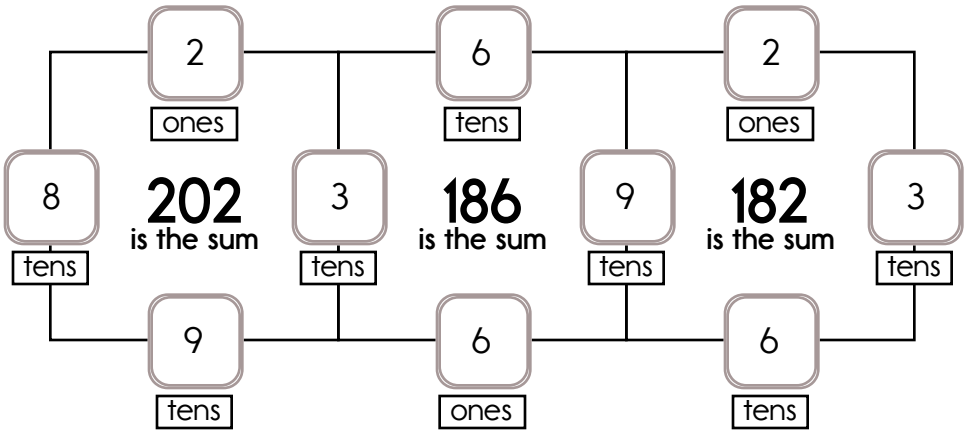

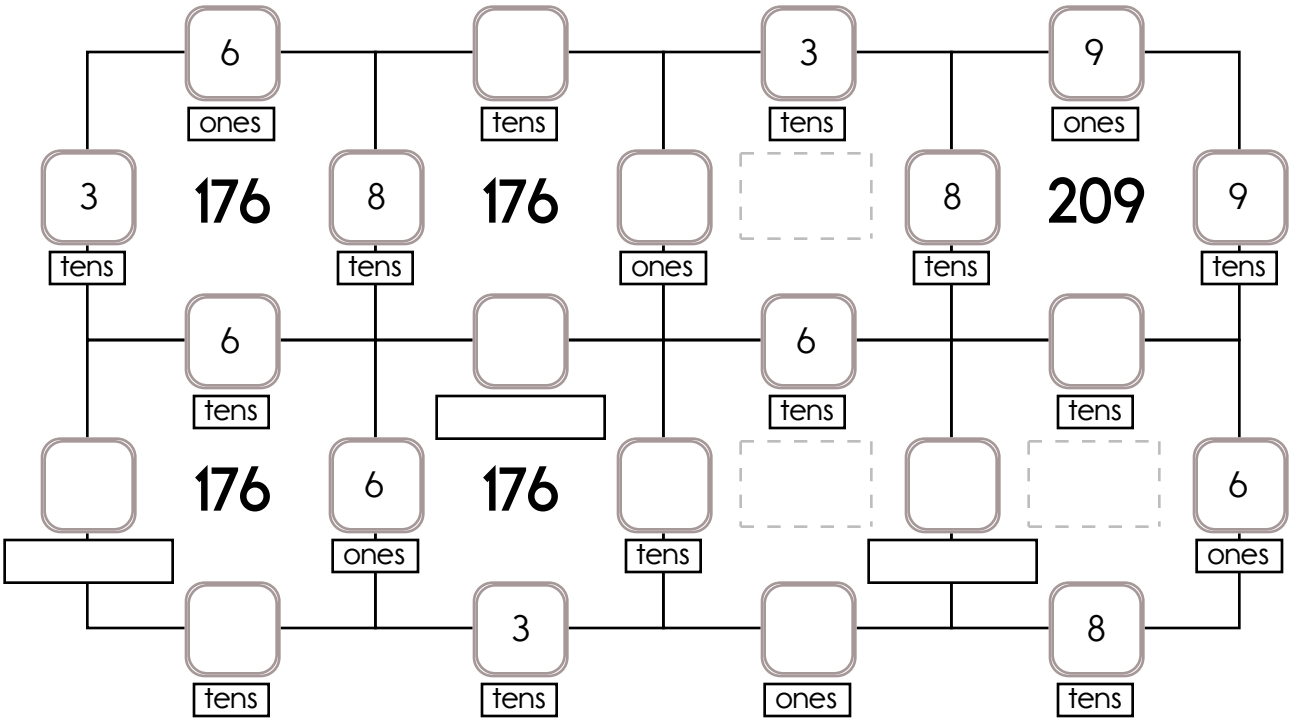

Fill in the missing numbers. How? The sum of the four surrounding numbers is in the center of each square.

Exactly one of the four numbers has to be one of these numbers: 6 ones, 2 ones, or 9 ones.

The other three numbers have to all be DIFFERENT and must be from these: 6 tens, 8 tens, 9 tens, or 3 tens.

Name: _____

Fill in the missing numbers. How? The sum of the four surrounding numbers is in the center of each square.

Exactly one of the four numbers has to be one of these numbers: 2 tens, 3 tens, or 7 tens.

The other three numbers have to all be DIFFERENT and must be from these: 4 ones, 2 ones, 8 ones, 6 ones, or 9 ones.

	8 ones		9 ones		4 ones		3 tens	
6 ones	38	4 ones	39	2 tens	41		45	
	2 tens		ones		ones			
ones	34	ones		ones	43	ones	39	tens
	ones		7 tens				ones	
tens	38		86	ones	34		93	tens
	ones				ones		ones	
	89		39	ones				
	tens		tens		ones		ones	

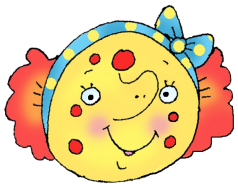

Add the correct end punctuation for this sentence.

Do you think we will get to play outside today

Name: _____

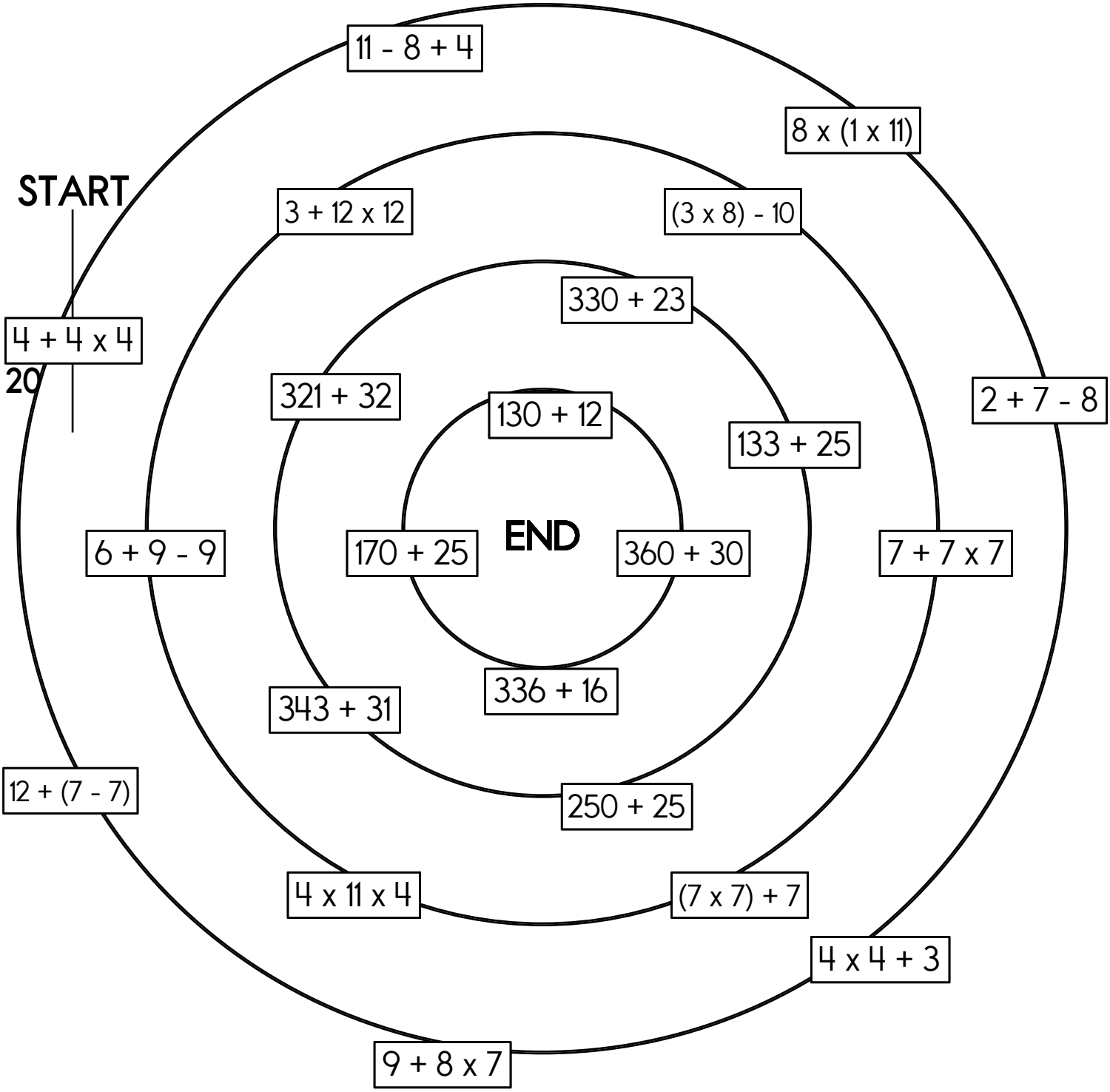

Draw a line from START to END.

14 158 ~~20~~

195

Cross out the number you use above and then write it below.

Name: _____

Ashley's family consists of Justin, Jordan, Rachel, and Andrew. They are Ashley's mother, father, younger brother, and younger sister.

Name which person is the mother, father, younger brother, and younger sister.

1. Justin is not Ashley's mother. He is also not Ashley's younger sister.
2. Rachel has no sisters.
3. Andrew is younger than Ashley.
4. Jordan is not Ashley's father.
5. Andrew likes to jog. He jogs every morning.

Justin is Ashley's _____.

Jordan is Ashley's _____.

Rachel is Ashley's _____.

Andrew is Ashley's _____.

Write four words to describe this cat.

1. _____
2. _____
3. _____
4. _____

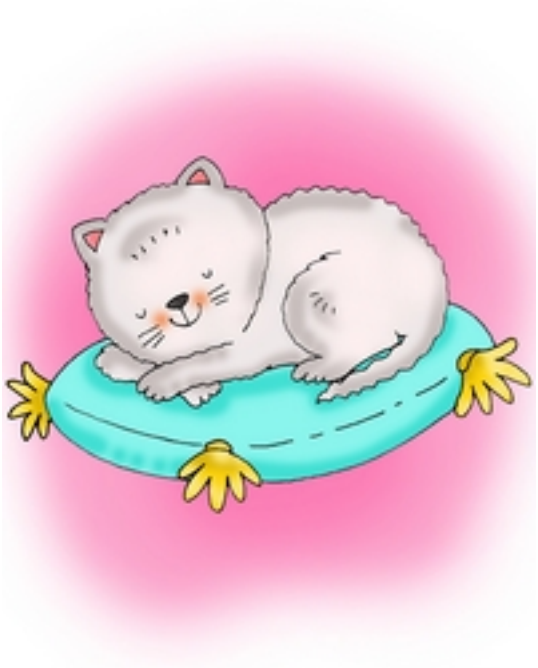

©edHelper

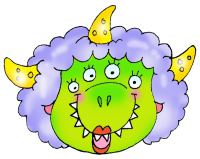

Cross out all of the prepositional phrases in the sentence.

All through the day and into the night, we were playing in the snow.

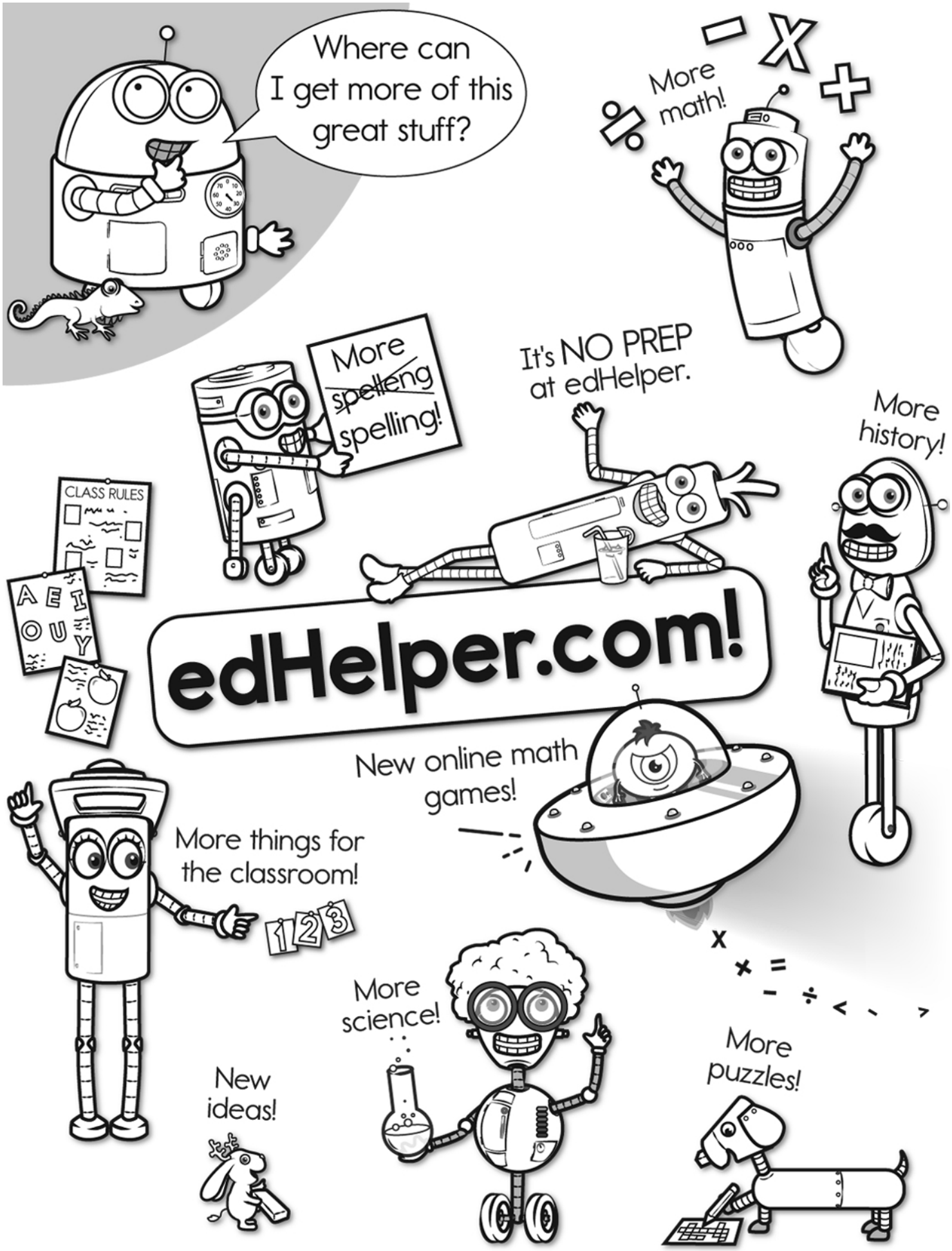
Where can I get more of this great stuff?
More math!
More spelleng spelling!
It's NO PREP at edHelper.
More history!
CLASS RULES
A E I O U Y
edHelper.com!
New online math games!
More things for the classroom!
1 2 3
More science!
More puzzles!
New ideas!

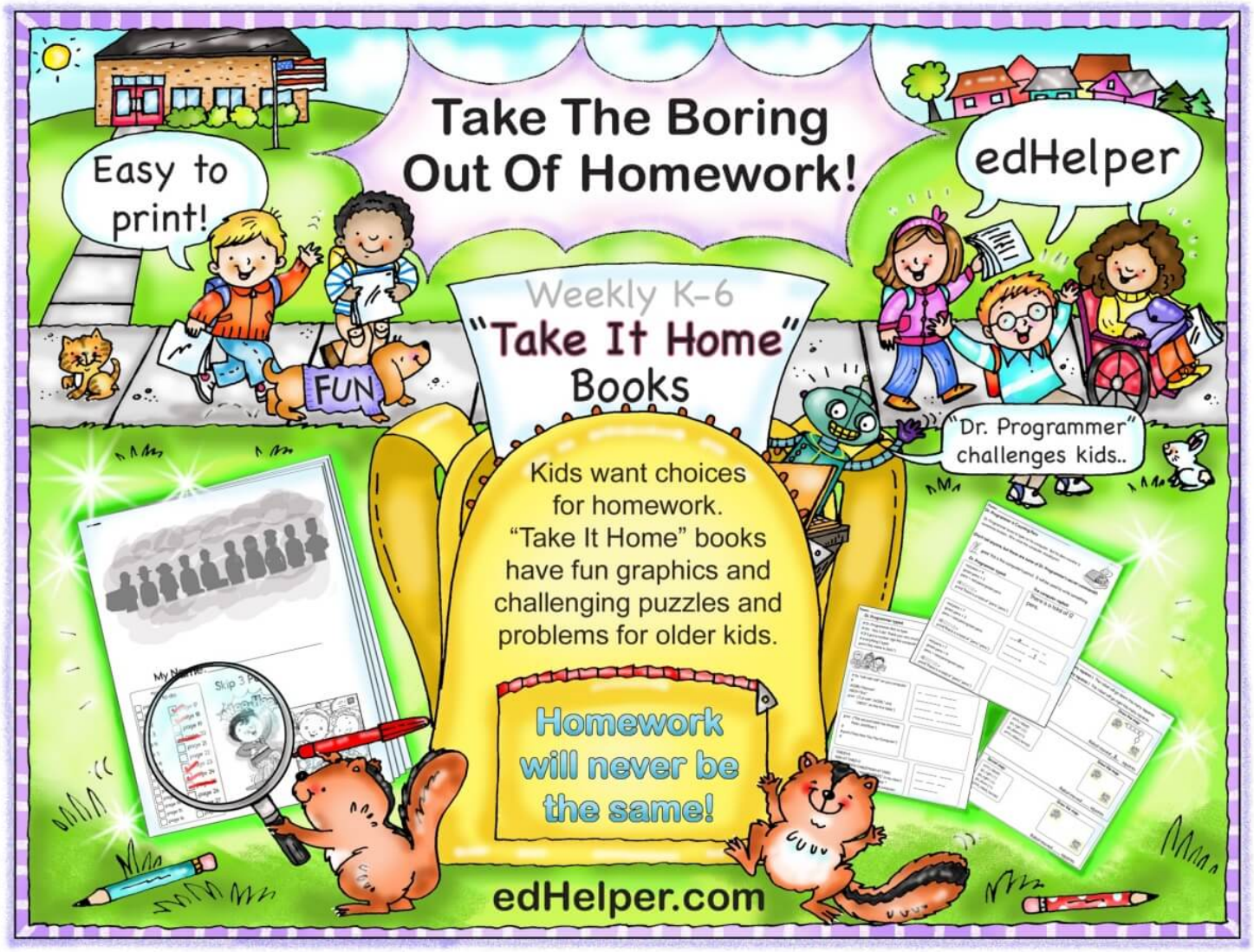
Take The Boring Out Of Homework!
Easy to print!
edHelper
Weekly K-6
"Take It Home" Books
FUN
"Dr. Programmer" challenges kids..
Kids want choices for homework. "Take It Home" books have fun graphics and challenging puzzles and problems for older kids.
Homework will never be the same!
edHelper.com