Name _____ Date _____

1. Solve. Show your mental math strategy.

a. 35 + 25 = _____	b. _____ = 27 + 46	c. _____ – 19 = 73
d. 89 – 52 = _____	e. 61 – _____ = 32	f. 75 – _____ = 29
g. 32 $\xrightarrow{+1}$ _____ $\xrightarrow{+\_\_\_\_}$ 43	h. 60 $\xrightarrow{-\_\_\_\_}$ _____ $\xrightarrow{-\_\_\_\_}$ 49	i. _____ $\xrightarrow{+10}$ _____ $\xrightarrow{+1}$ 73

2. Solve and show your work with a model.

a. 116 + 74 = _____ Model:	b. 147 + 28 = _____ Model:

This work is derived from Eureka Math ™ and licensed by Great Minds. ©2015-Great Minds. eureka math.org
This file derived from G2-M4-TE-1.3.0-06.2015
This work is licensed under a Creative Commons Attribution-NonCommercial-ShareAlike 3.0 Unported License.

c. 84 – 59 = _____ Model:	d. 62 – 45 = _____ Model:

3. Label each as true or false. Use a place value strategy to show how you know.

   a. 23 – 14 = 14 + 23 _____

   b. 45 – 19 = 22 + 4 _____

   c. 93 – 56 = 84 – 37 _____

   d. 8 ones + 5 tens = 85 _____

This work is derived from Eureka Math ™ and licensed by Great Minds. ©2015-Great Minds. eureka math.org
This file derived from G2-M4-TE-1.3.0-06.2015
This work is licensed under a Creative Commons Attribution-NonCommercial-ShareAlike 3.0 Unported License.

4.

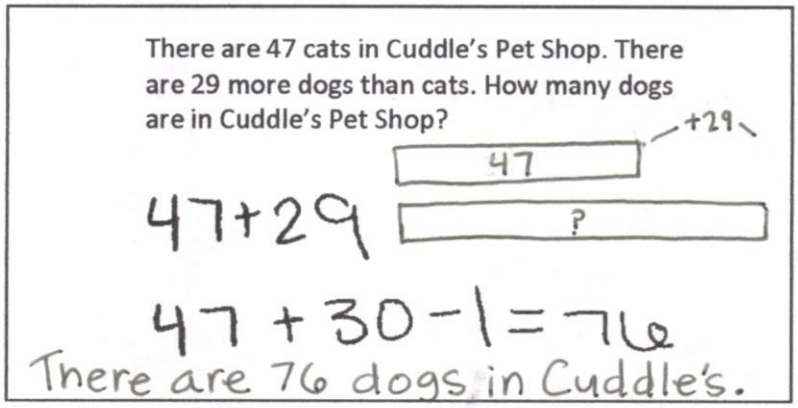

Sarah solved the word problem below.

a. Explain why Sarah's addition strategy worked.

b. There are 18 fewer cats than birds. How many birds are in Cuddle's Pet Shop? Use another place value strategy to find the answer. Show your work.

This work is derived from Eureka Math ™ and licensed by Great Minds. ©2015-Great Minds. eureka math.org
This file derived from G2-M4-TE-1.3.0-06.2015
This work is licensed under a Creative Commons Attribution-NonCommercial-ShareAlike 3.0 Unported License.

Mid-Module Assessment Task Standards Addressed	Topics A–C

Represent and solve problems involving addition and subtraction.

2.OA.1 Use addition and subtraction within 100 to solve one- and two-step problems involving situations of adding to, taking from, putting together, taking apart, and comparing, with unknowns in all positions, e.g., by using drawings and equations with a symbol for the unknown number to represent the problem.

Use place value understanding and properties of operations to add and subtract.

2.NBT.5 Fluently add and subtract within 100 using strategies based on place value, properties of operations, and/or the relationship between addition and subtraction.

2.NBT.7 Add and subtract within 1000, using concrete models or drawings and strategies based on place value, properties of operations, and/or the relationship between addition and subtraction; relate the strategy to a written method. Understand that in adding or subtracting three-digit numbers, one adds or subtracts hundreds and hundreds, tens and tens, ones and ones; and sometimes it is necessary to compose or decompose tens or hundreds.

2.NBT.8 Mentally add 10 or 100 to a given number 100–900, and mentally subtract 10 or 100 from a given number 100–900.

2.NBT.9 Explain why addition and subtraction strategies work, using place value and the properties of operations. (Explanations may be supported by drawings or objects.)

Evaluating Student Learning Outcomes

A Progression Toward Mastery is provided to describe steps that illuminate the gradually increasing understandings that students develop on their way to proficiency. In this chart, this progress is presented from left (Step 1) to right (Step 4). The learning goal for students is to achieve Step 4 mastery. These steps are meant to help teachers and students identify and celebrate what the students CAN do now and what they need to work on next.

This work is derived from Eureka Math ™ and licensed by Great Minds. ©2015-Great Minds. eureka math.org
This file derived from G2-M4-TE-1.3.0-06.2015
This work is licensed under a Creative Commons Attribution-NonCommercial-ShareAlike 3.0 Unported License.

A Progression Toward Mastery				
Assessment Task Item and Standards Assessed	**STEP 1 Little evidence of reasoning without a correct answer.** **(1 Point)**	**STEP 2 Evidence of some reasoning without a correct answer.** **(2 Points)**	**STEP 3 Evidence of some reasoning with a correct answer or evidence of solid reasoning with an incorrect answer.** **(3 Points)**	**STEP 4 Evidence of solid reasoning with a correct answer.** **(4 Points)**
1 **2.NBT.5** **2.NBT.8**	The student correctly solves one or two of the nine problems and models mental strategies fewer than three times.	The student correctly solves three to five of the nine problems and models mental strategies at least three times.	The student correctly solves six to eight of the nine problems and models mental strategies at least six times.	The student correctly solves to find: a. 60 b. 73 c. 92 d. 37 e. 29 f. 46 g. 33, +10 h. –10, 50, –1 or –1, 59, –10 i. 62, 72 The student correctly uses and models a place value strategy such as arrow notation, adding the same amount to the subtrahend as to the minuend to make a multiple of ten, adding or subtracting a multiple of 10 and adjusting the solution as necessary, or other strategies as noted in the Module Overview.

This work is derived from Eureka Math ™ and licensed by Great Minds. ©2015-Great Minds. eureka math.org
This file derived from G2-M4-TE-1.3.0-06.2015
This work is licensed under a Creative Commons Attribution-NonCommercial-ShareAlike 3.0 Unported License.

A Progression Toward Mastery				
2 **2.NBT.7** **2.NBT.8**	The student correctly answers one or two of eight parts.	The student correctly answers three to five of eight parts.	The student correctly answers six or seven of eight parts (one part being the equation and one part being the model).	Student shows accurate models and finds: a. 190 b. 175 c. 25 d. 17
3 **2.NBT.5**	The student correctly answers one of four problems and models mental strategies fewer than two times.	The student correctly answers two of four problems and models mental strategies at least twice.	The student correctly answers three or four problems and models mental strategies at least three times.	The student correctly: ▪ Answers a. False b. True c. False d. False ▪ Uses and models a mental strategy such as arrow notation, adding the same amount to the subtrahend as to the minuend to make a multiple of ten, adding or subtracting a multiple of 10 and adjusting the solution as necessary, or other strategies as noted in the Module Overview.
4 **2.OA.1** **2.NBT.5** **2.NBT.9**	The student correctly answers both parts.	The student correctly answers one of the parts.	The student correctly answers Parts (a) and (b) but does not show work in Part (b), or the student answers one part incorrectly but shows correct work in Part (b).	The student correctly: ▪ Demonstrates an understanding of the role of place value and the arithmetic properties in Sarah's strategy. ▪ Uses an alternate place value strategy to solve Part (b) (e.g., 47 + 18 = 45 + 20 = 65).

This work is derived from Eureka Math ™ and licensed by Great Minds. ©2015-Great Minds. eureka math.org
This file derived from G2-M4-TE-1.3.0-06.2015
This work is licensed under a Creative Commons Attribution-NonCommercial-ShareAlike 3.0 Unported License.

Name Lola Date

1. Solve. Show mental strategy.

a. 35 + 25 = 60 35 $\xrightarrow{+20}$ 55 $\xrightarrow{+5}$ 60	b. 73 = 27 + 46 3 43 30 + 43 = 73	c. 92 – 19 = 73 73 + 20 = 93 93 - 1 = 92
d. 89 – 52 = 37 89 $\xrightarrow{-50}$ 39 $\xrightarrow{-2}$ 37	e. 61 – 29 = 32 61 $\xrightarrow{-30}$ 31 $\xrightarrow{+1}$ 32	f. 75 – 46 = 29 29 $\xrightarrow{+1}$ 30 $\xrightarrow{+40}$ 70 $\xrightarrow{+5}$ 75
g. 32 $\xrightarrow{+1}$ 33 $\xrightarrow{+10}$ 43	h. 60 $\xrightarrow{-10}$ 50 $\xrightarrow{-1}$ 49	i. 62 $\xrightarrow{+10}$ 72 $\xrightarrow{+1}$ 73

2. Solve and show your work with a model.

a.

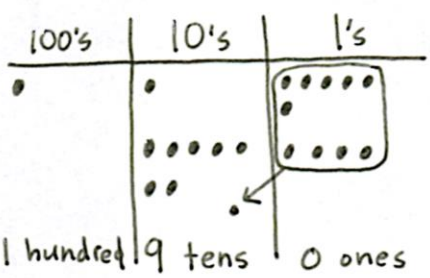

116 + 74 = 190

Model:

$$\begin{array}{r} 116 \\ +\ 74 \\ \hline 190 \end{array}$$

b.

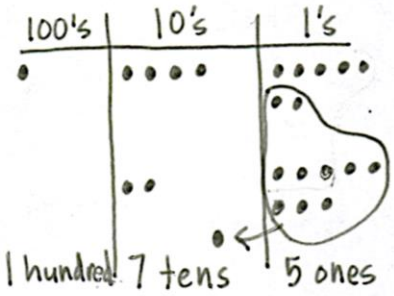

147 + 28 = 175

Model:

$$\begin{array}{r} 147 \\ +\ 28 \\ \hline 175 \end{array}$$

This work is derived from Eureka Math ™ and licensed by Great Minds. ©2015-Great Minds. eureka math.org
This file derived from G2-M4-TE-1.3.0-06.2015
This work is licensed under a Creative Commons Attribution-NonCommercial-ShareAlike 3.0 Unported License.

c.

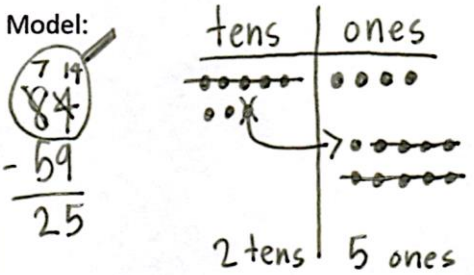

84 – 59 = 25

Model:

d.

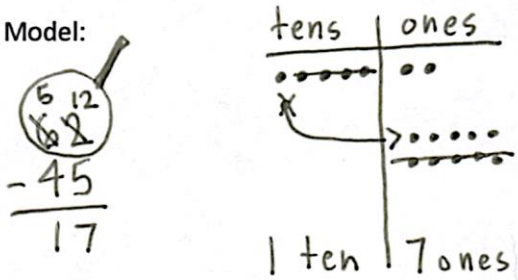

62 – 45 = 17

Model:

3. Label each as true or false. Use a place value strategy to show how you know.

a. 23 – 14 = 14 + 23 false

$23 \xrightarrow{-10} 13 \xrightarrow{-4} 9$ $14 \xrightarrow{+20} 34 \xrightarrow{+3} 37$

b. 45 – 19 = 22 + 4 true

$45 \xrightarrow{-20} 25 \xrightarrow{+1} 26$ $22+4=26$

c. 93 – 56 = 84 – 37 false

$93 \xrightarrow{-50} 43 \xrightarrow{-6} 37$ $84 \xrightarrow{-30} 54 \xrightarrow{-7} 47$

d. 8 ones + 5 tens = 85 false

$8+50=58$

This work is derived from Eureka Math ™ and licensed by Great Minds. ©2015-Great Minds. eureka math.org
This file derived from G2-M4-TE-1.3.0-06.2015
This work is licensed under a Creative Commons Attribution-NonCommercial-ShareAlike 3.0 Unported License.

4.

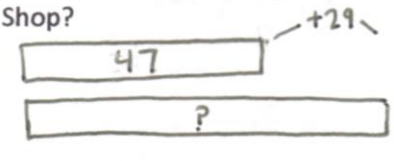

Sarah solved the word problem below.

There are 47 cats in Cuddle's Pet Shop. There are 29 more dogs than cats. How many dogs are in Cuddle's Pet Shop?

47+29

47 + 30 − 1 = 76

There are 76 dogs in Cuddle's.

a. Explain why Sarah's addition strategy worked.

Sarah added 30 because it is easier to add only tens (instead of tens and ones). Then she subtracted 1 because she only needed to add 29 to find the answer.

b.

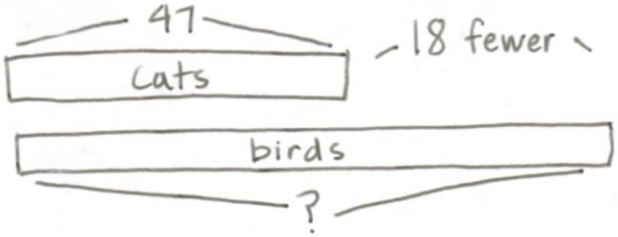

There are 18 fewer cats than birds. How many birds are in Cuddle's Pet Shop? Use another place value strategy to find the answer. Show your work.

47 + 18

47 $\xrightarrow{+10}$ 57 $\xrightarrow{+3}$ 60 $\xrightarrow{+5}$ 65

There are 65 birds in Cuddle's Pet Shop.

This work is derived from Eureka Math ™ and licensed by Great Minds. ©2015-Great Minds. eureka math.org
This file derived from G2-M4-TE-1.3.0-06.2015
This work is licensed under a Creative Commons Attribution-NonCommercial-ShareAlike 3.0 Unported License.