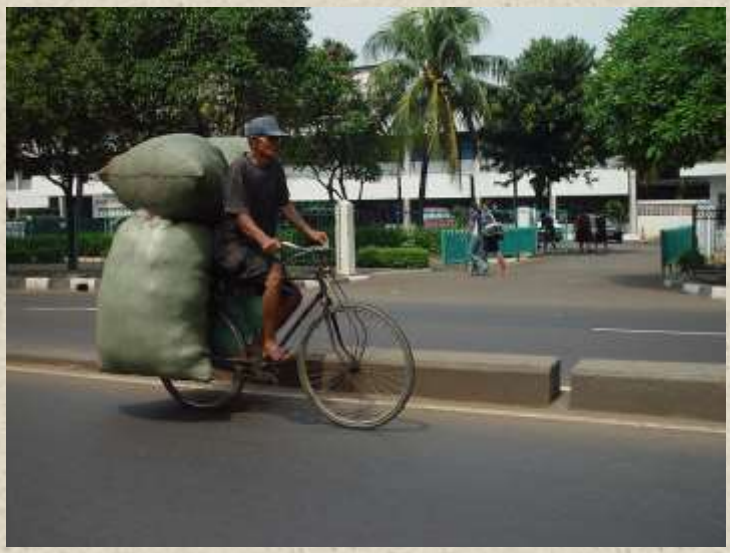

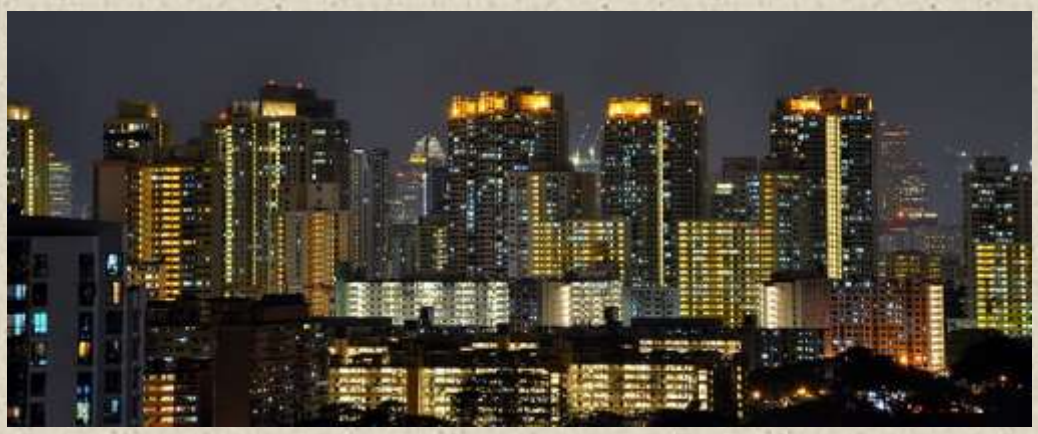

Physical Geography of SE Asia

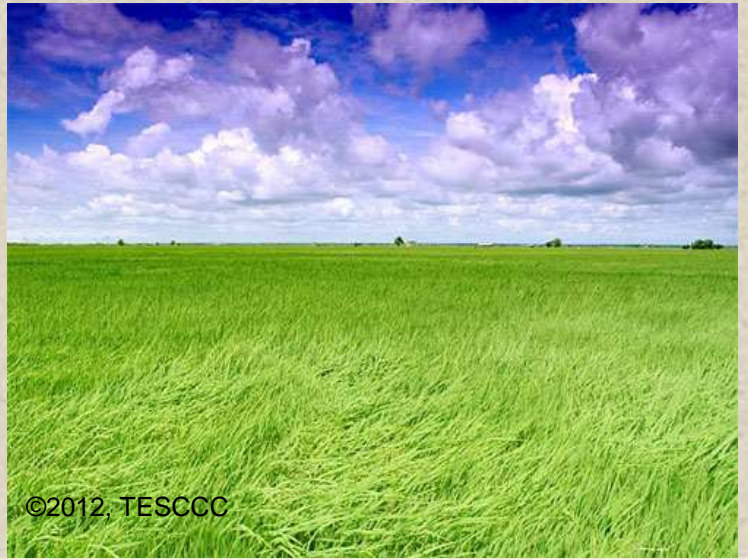

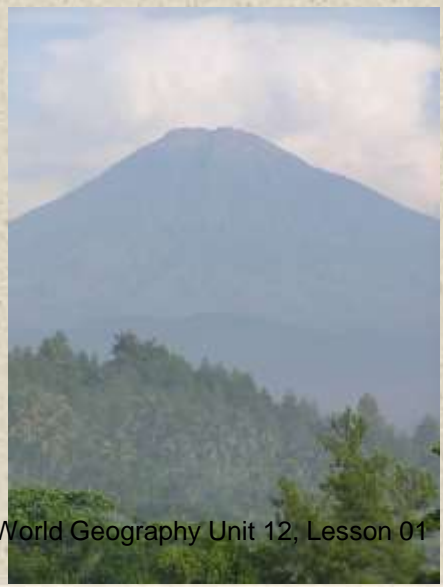

©2012, TESCCC

Archipelago

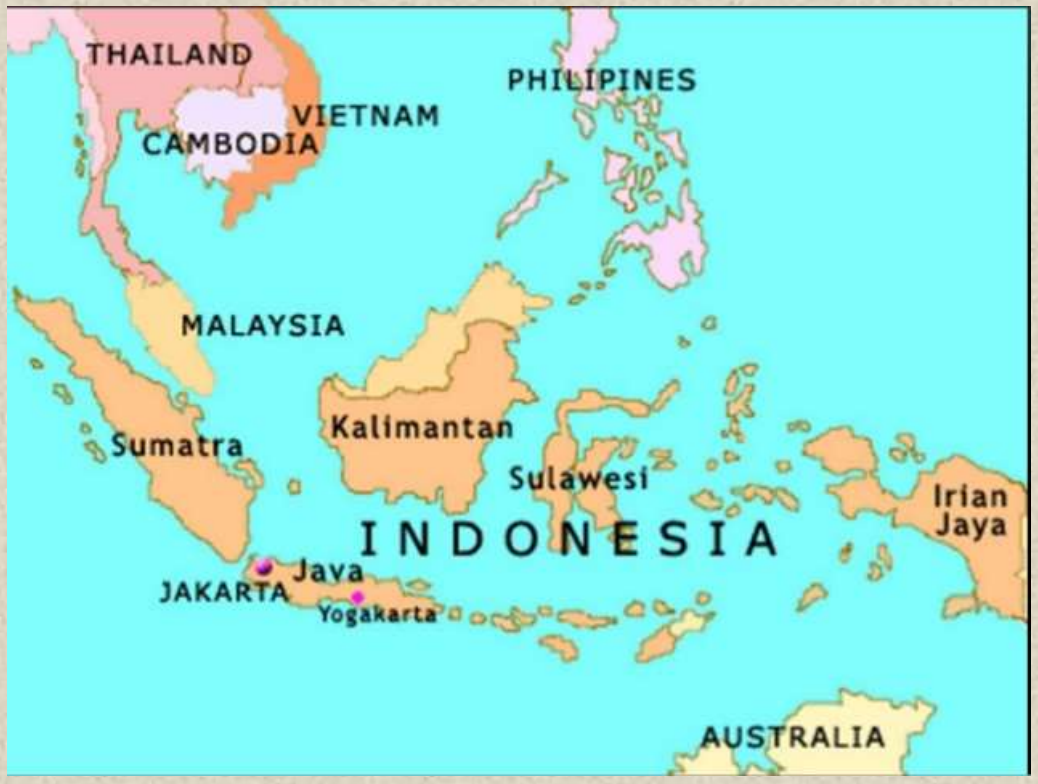

- A group of islands.

Cordilleras

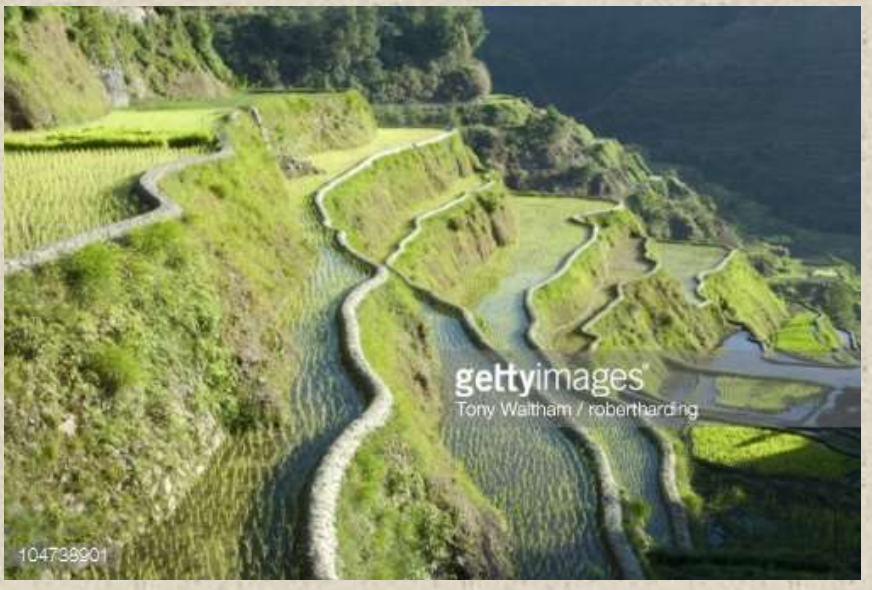

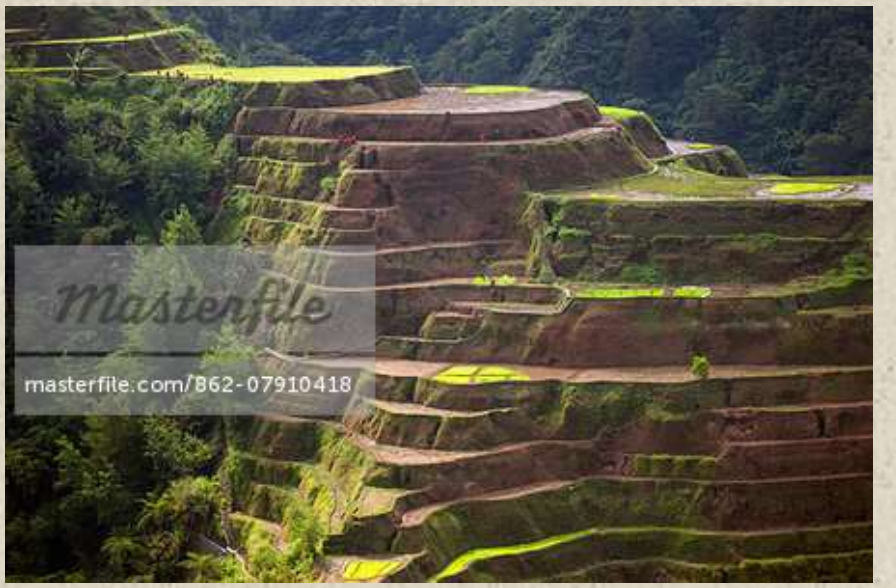

- Parallel mountain ranges and plateaus, that extend into the Indochina Peninsula.

Living on the Mainland

- Mainland countries include Myanmar, Thailand, Cambodia, Vietnam, and Laos
- Laos is a landlocked country
- The landscape is characterized by mountains, rivers, river deltas, and plains
- The climate includes tropical and mild
- The monsoon creates a dry and rainy season

©2012, TESCCC

Identify the mainland countries on your map.

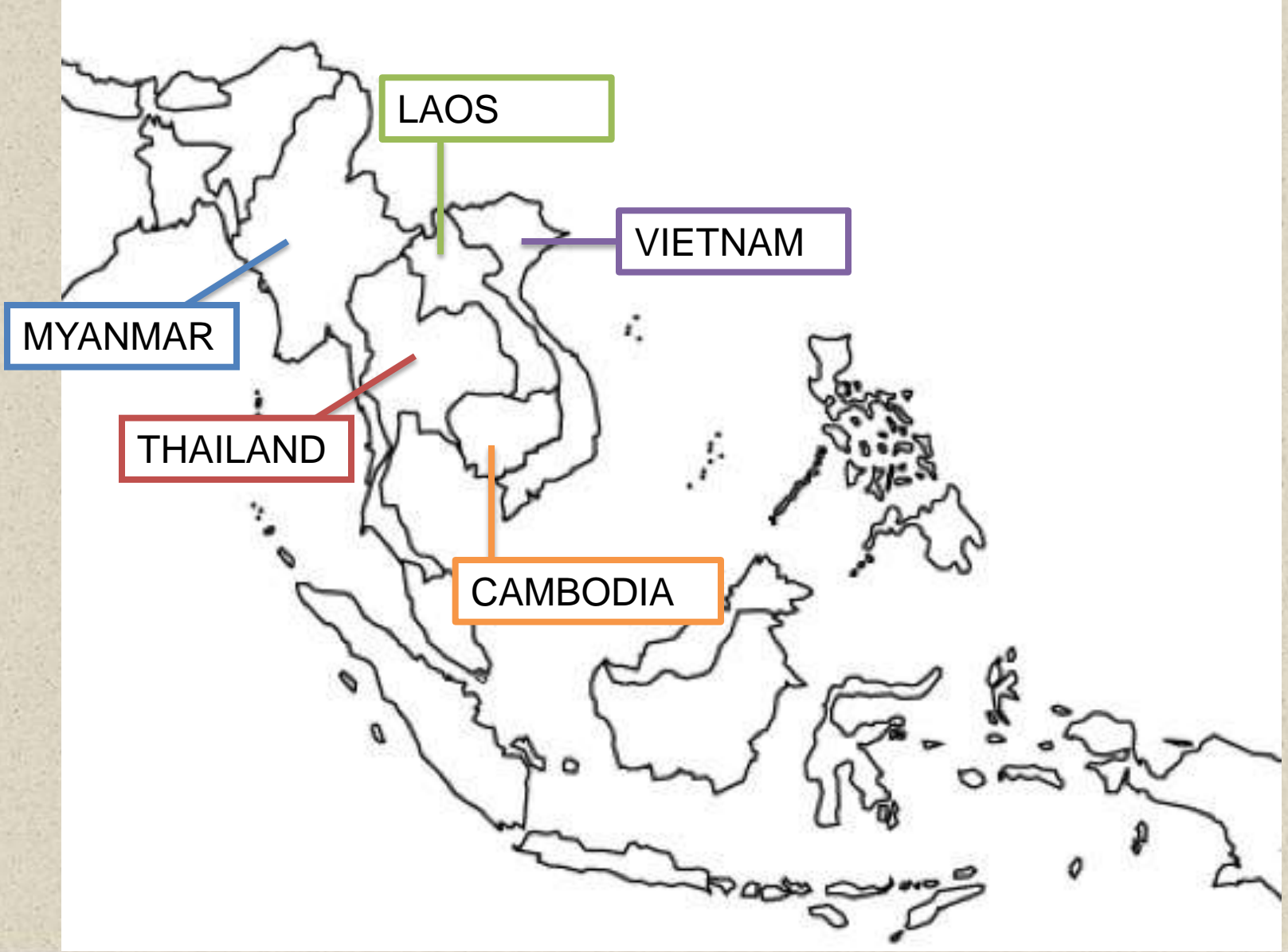

Human Settlement on the Mainland

- People rely on the rivers that begin in the mountains as a source of water for drinking, transportation, and irrigation
- Many people live in small villages
- The river deltas create dense population centers
- River create rich deposits of sediment that settle along central plains

©2012, TESCCC

Major Cities on the Mainland

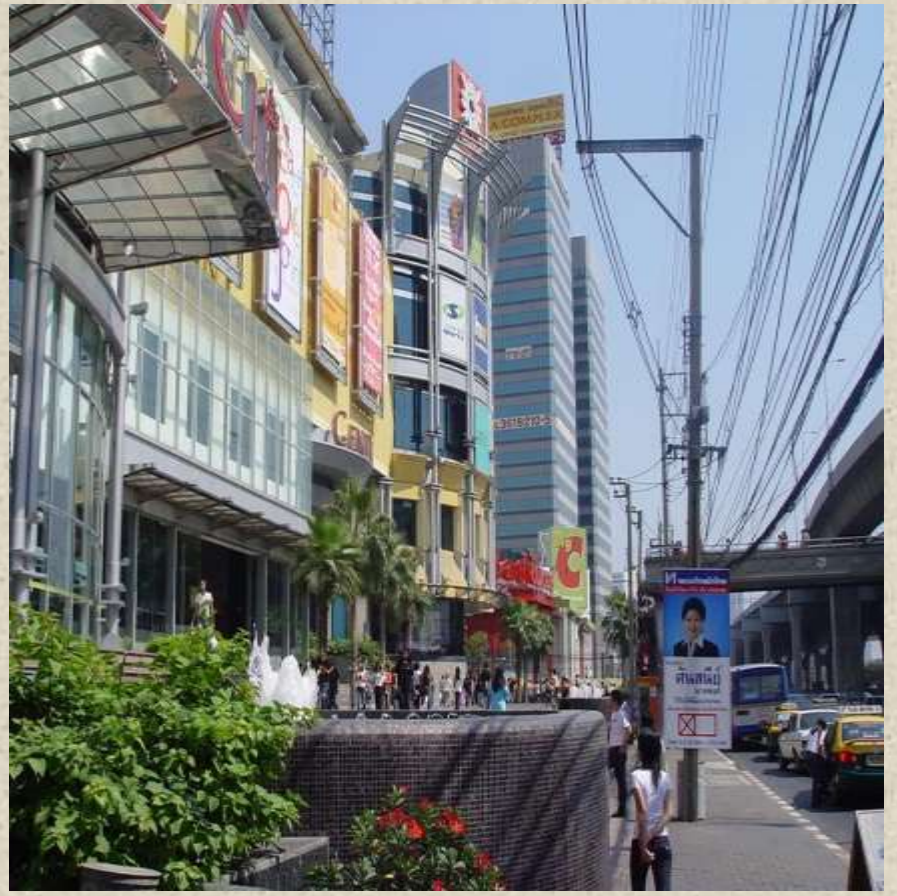

- Myanmar- Yangon (Rangoon), Mandalay
- Thailand- Bangkok
- Vietnam- Hanoi, Ho Chi Minh City (Saigon)
- Cambodia- Phnom Penh

©2012, TESCCC

Label the major cities on your map

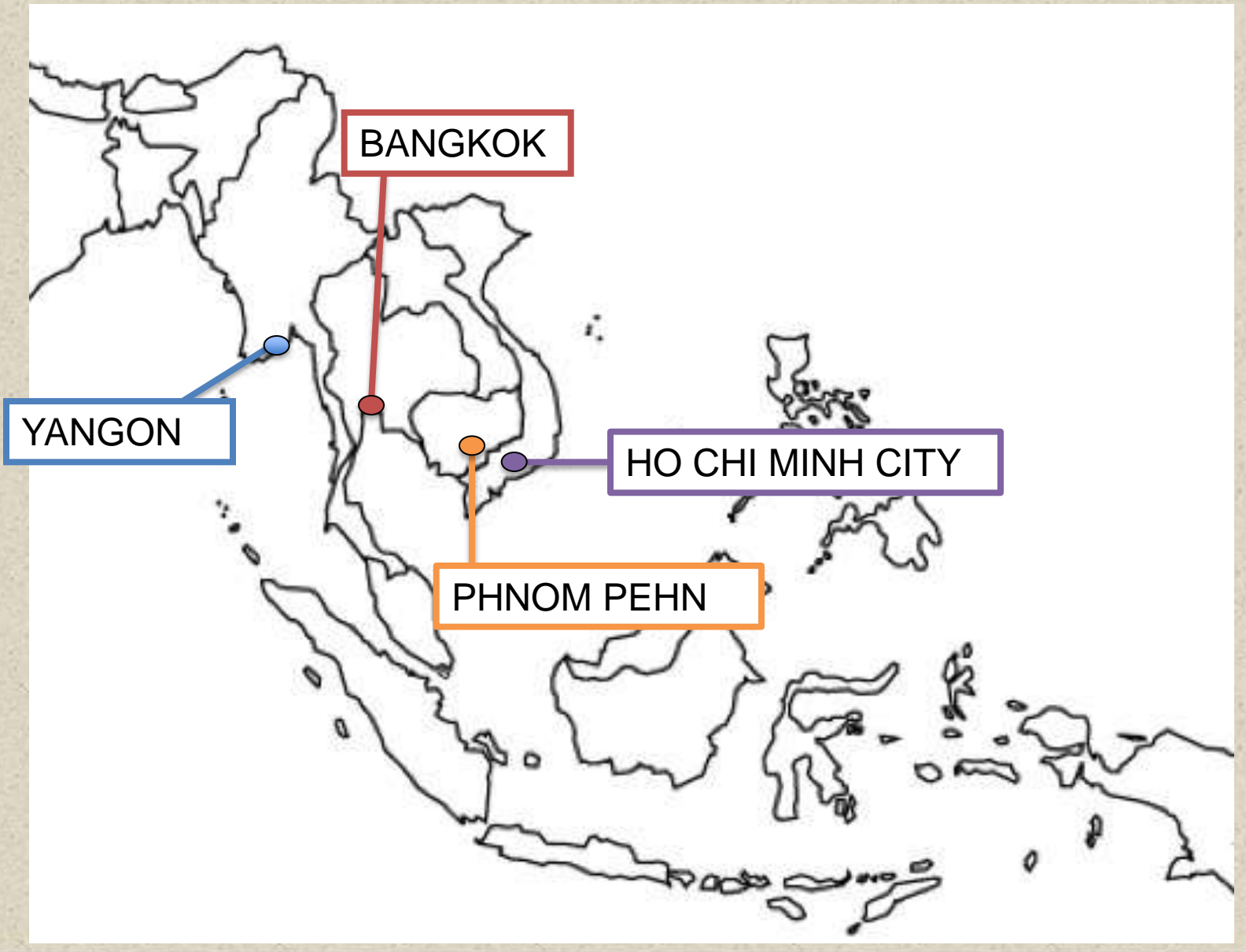

Chao Phraya River

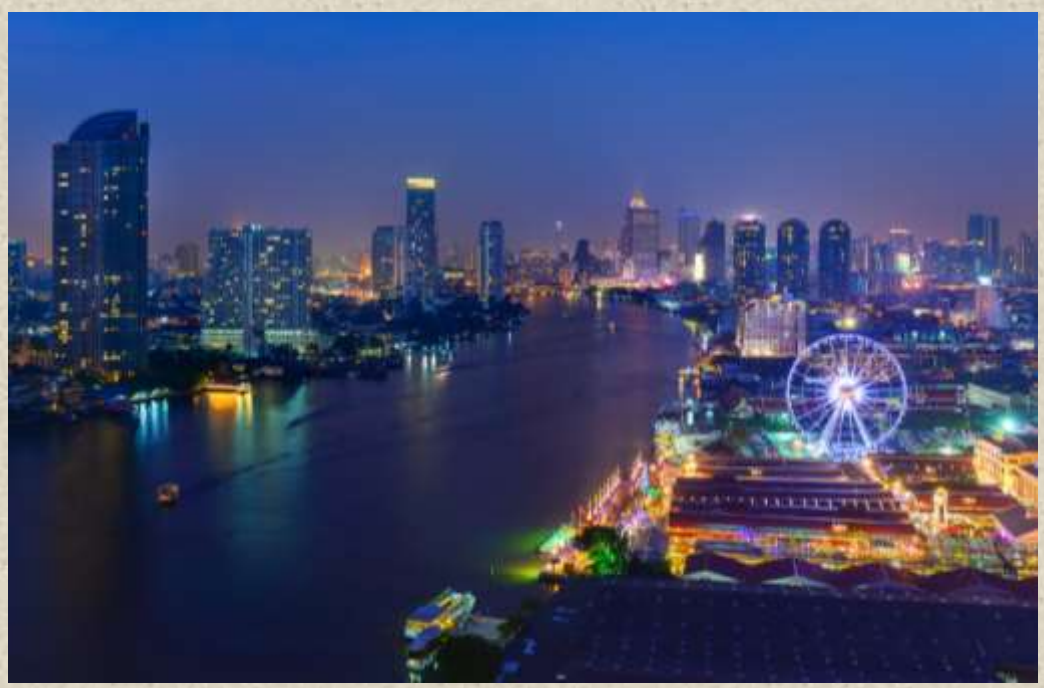

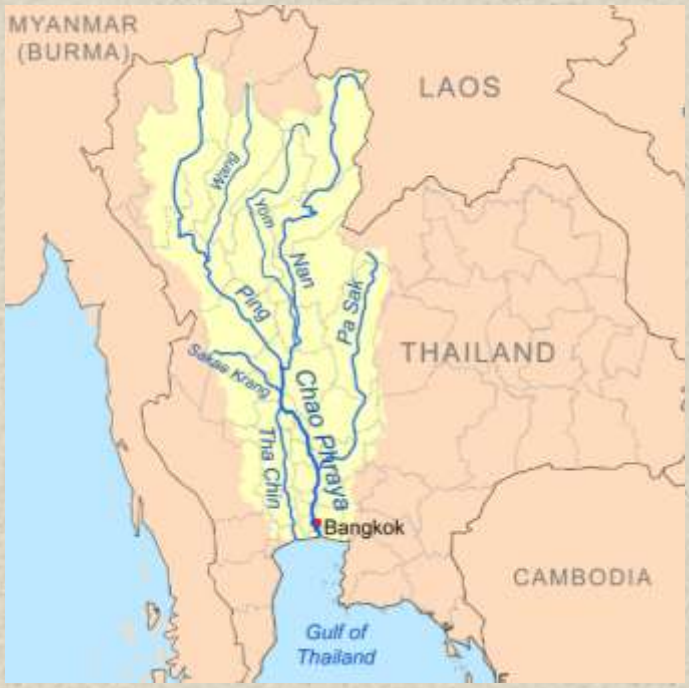

- Flows into the Gulf of Thailand, Bangkok is located along the river's delta

Irrawaddy River

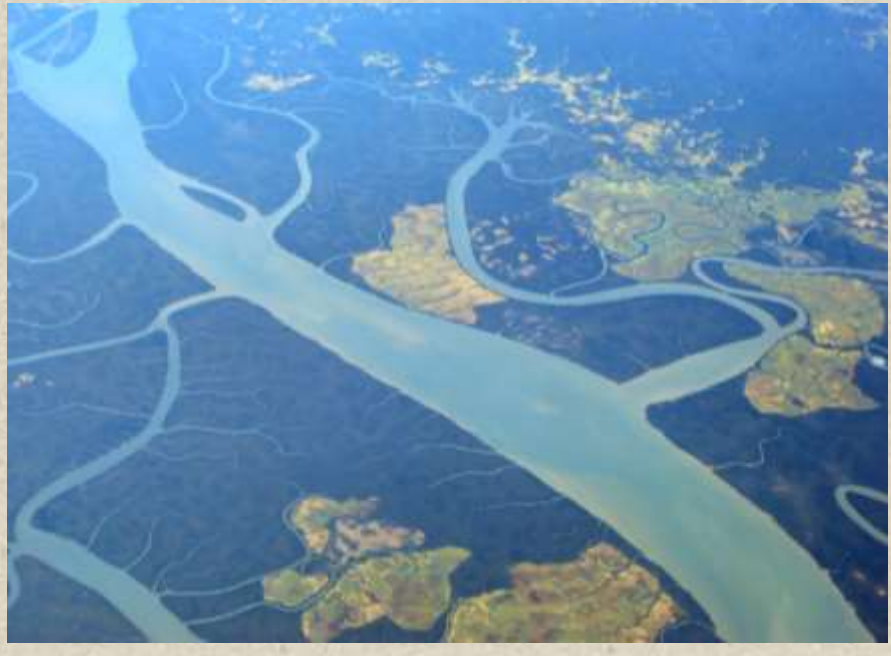

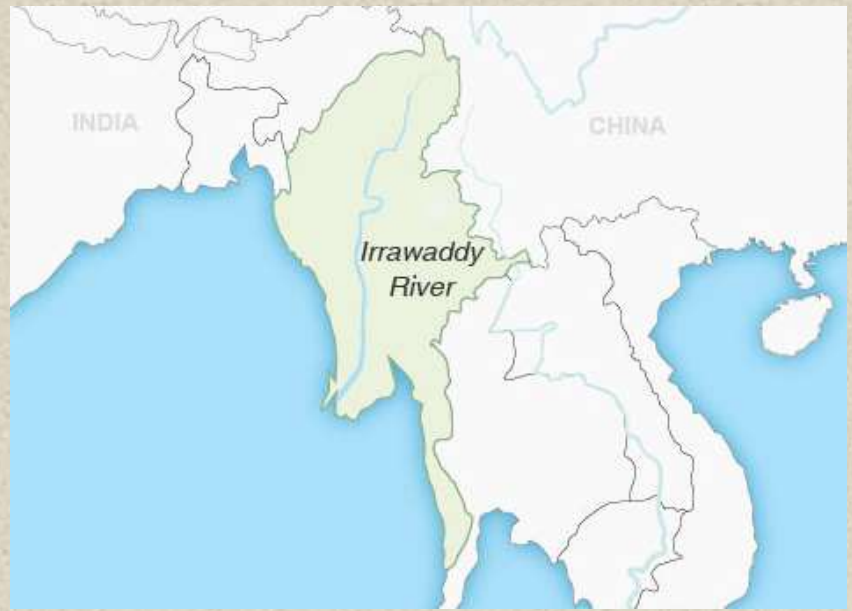

- Located in Myanmar, Rangoon located along the river

Mekong River

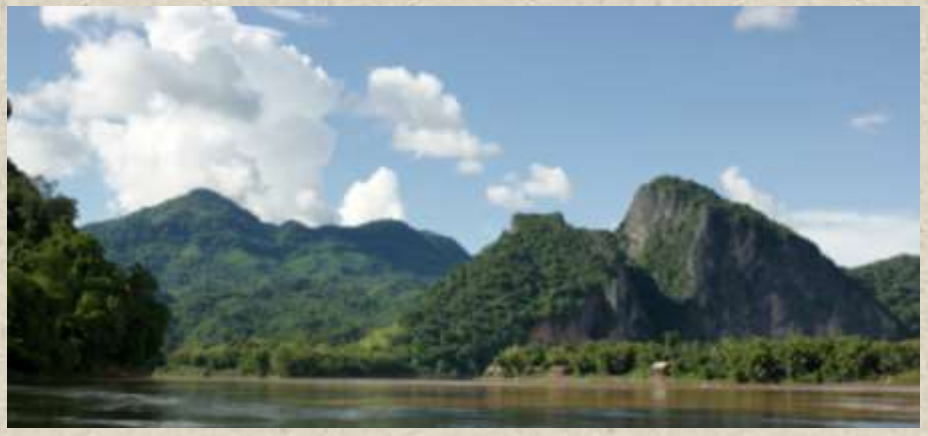

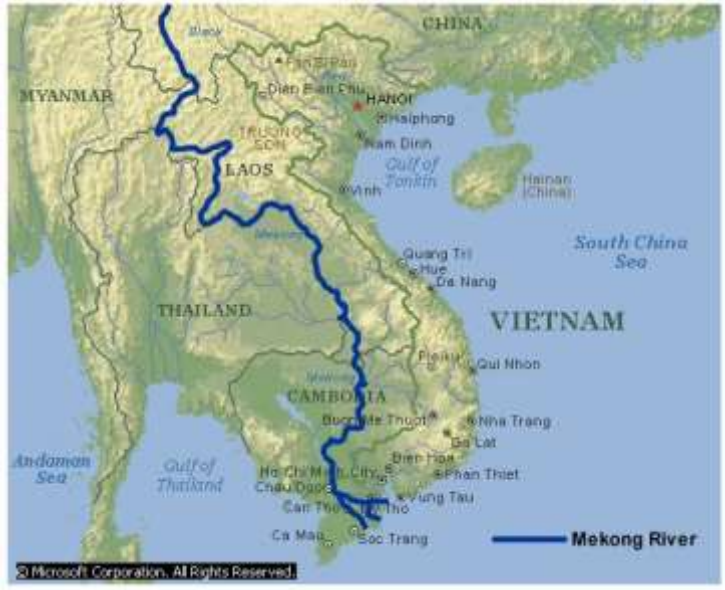

- Longest river in the region, forms part of the borders of Myanmar, Laos, and Thailand, empties into the South China Sea in Vietnam

Label the important rivers and the bodies of water on your map.

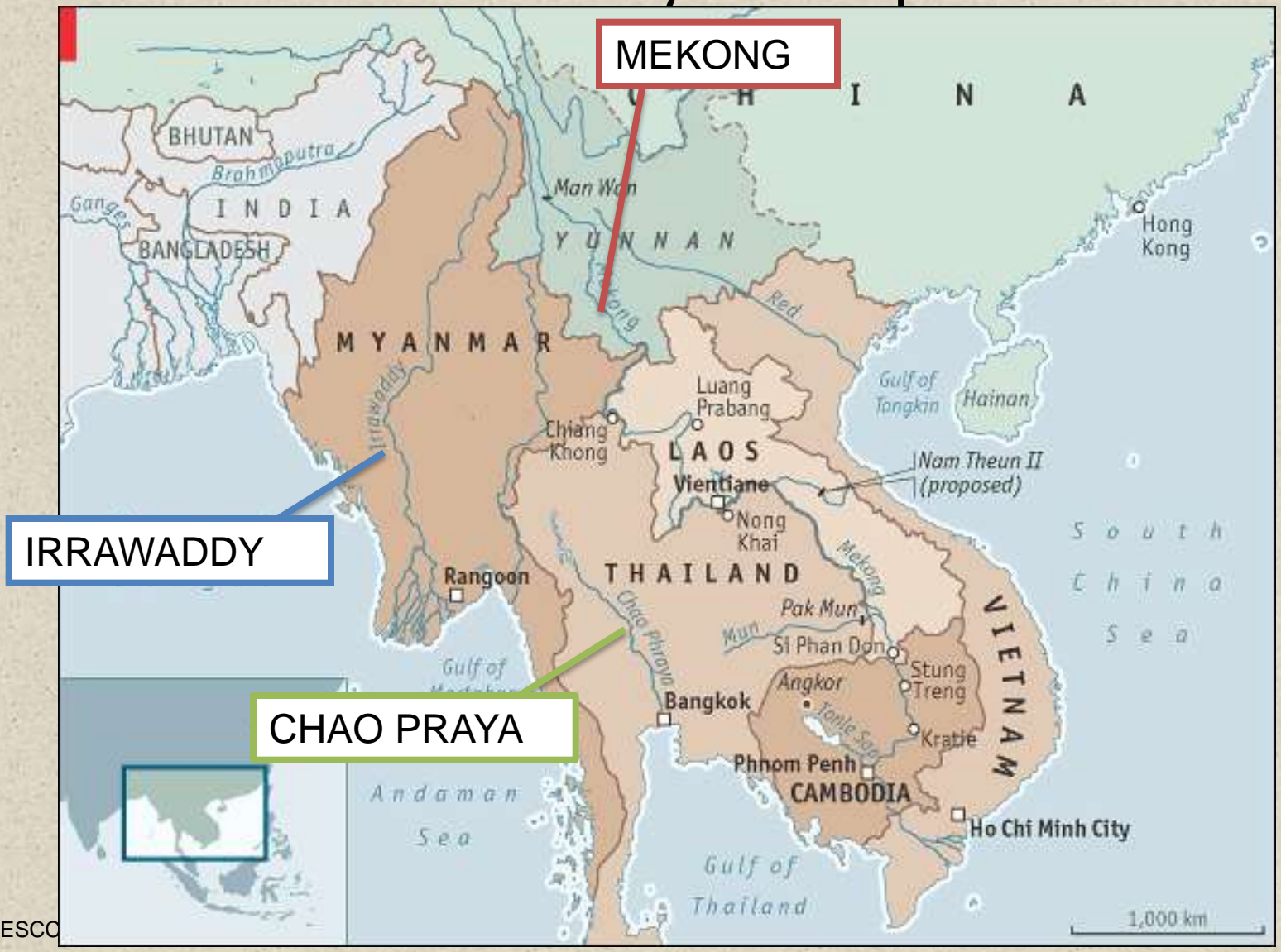

©2012, TESCO

Living on the Islands

- The island nations are fragmented
- Nations are on islands are made up of island groups.
- Nations include Indonesia, the Philippines, Singapore, Brunei, East Timor, Malaysia
- Islands are characterized by volcanic mountains (dormant and active)

©2012, TESCCC

Identify the island nations on your map.

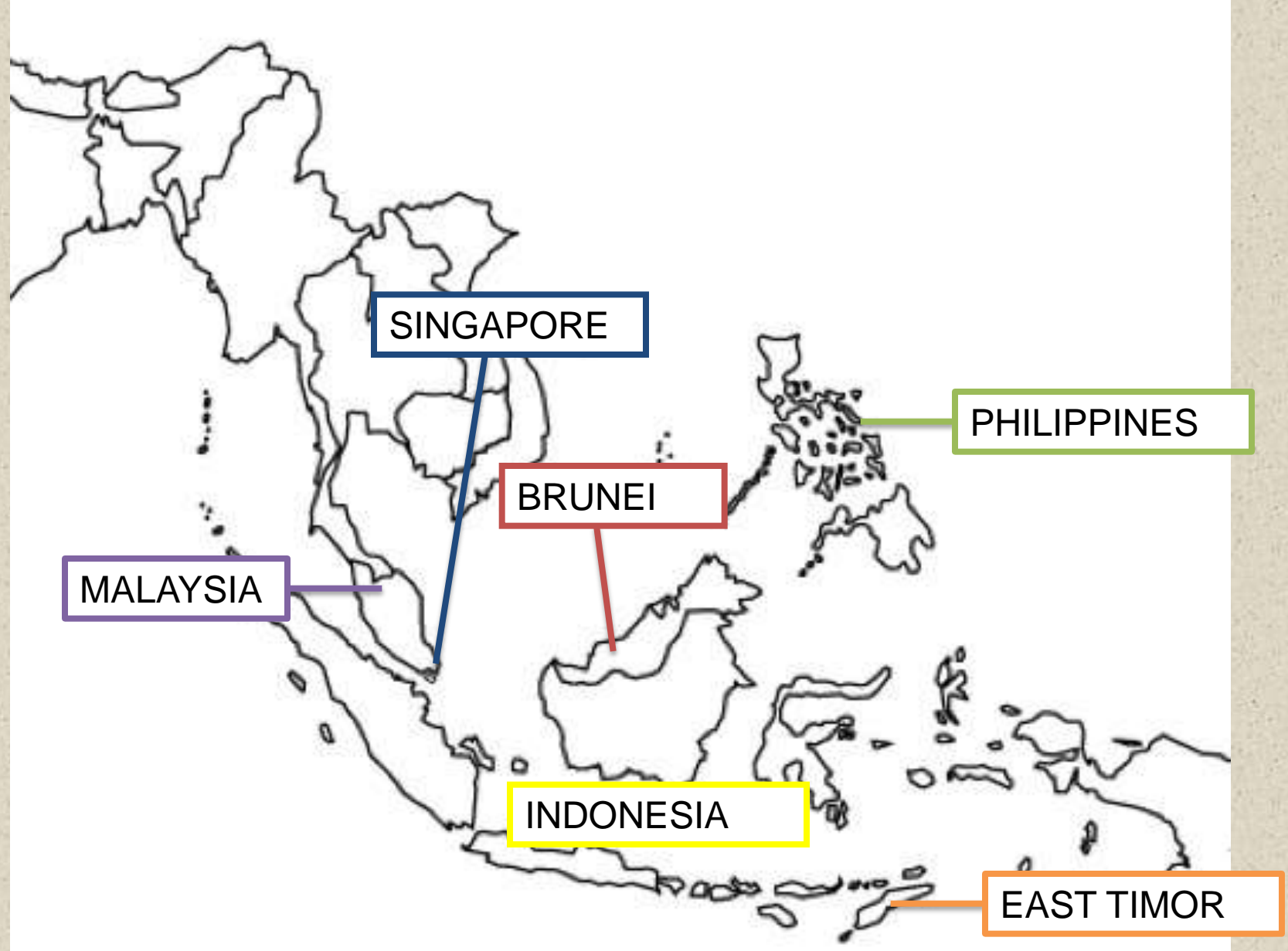

Ring of Fire

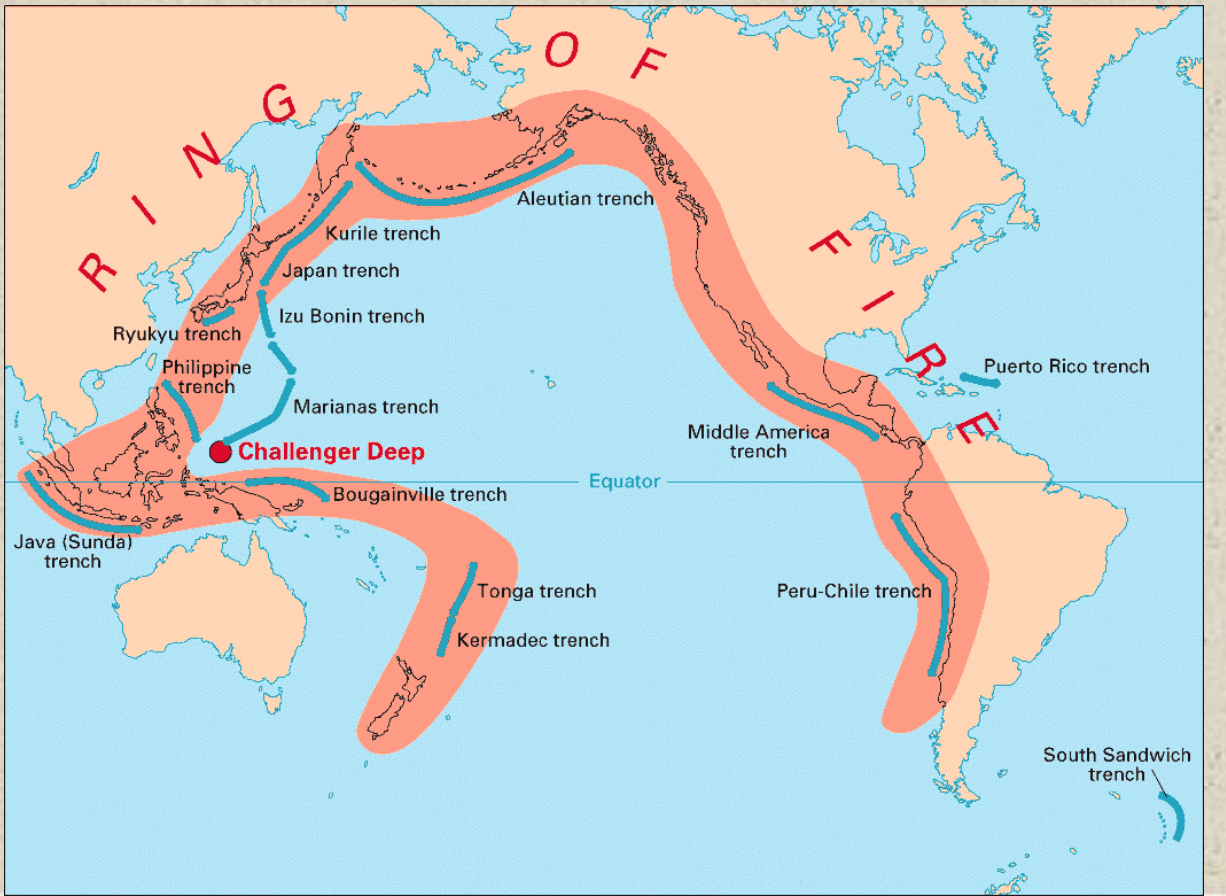

- An area of seismic (earthquake) and volcanic activity located along the eastern edge of Asia along the Pacific Plate boundaries.

Label the Ring of Fire on your map.

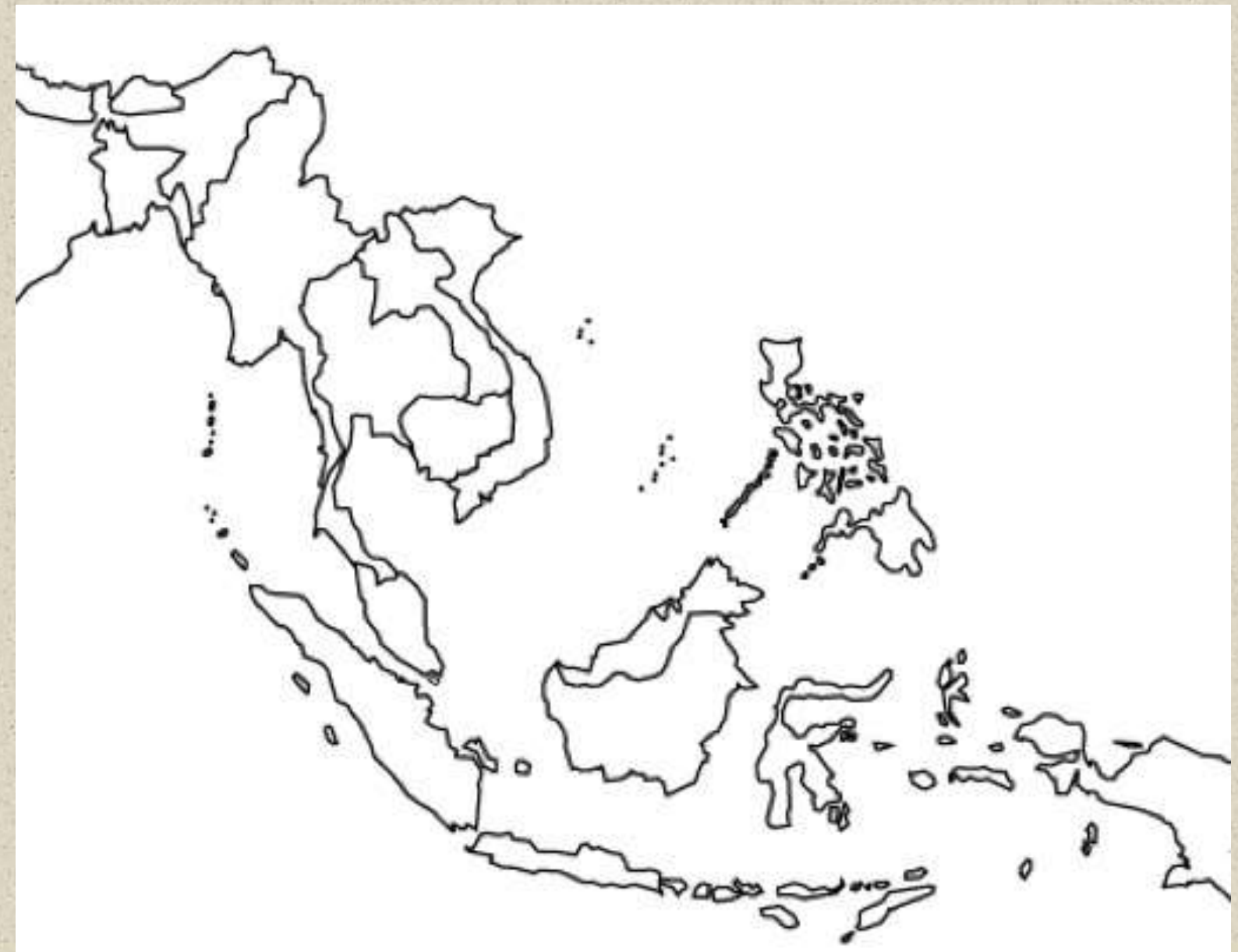

Tsunamis

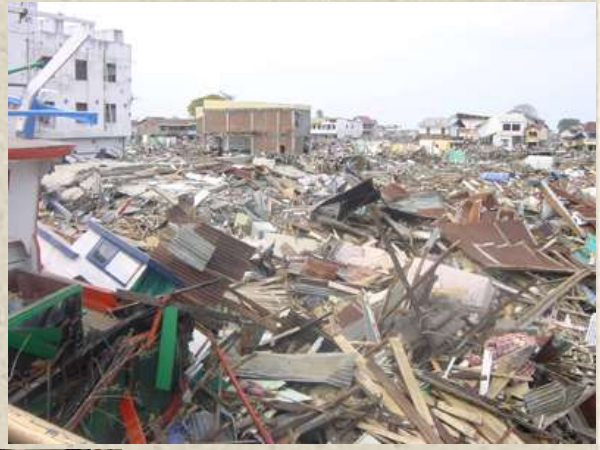

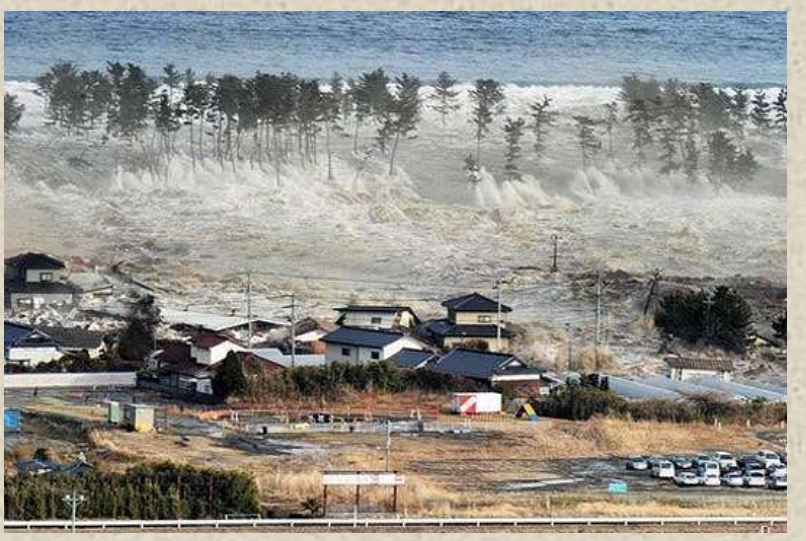

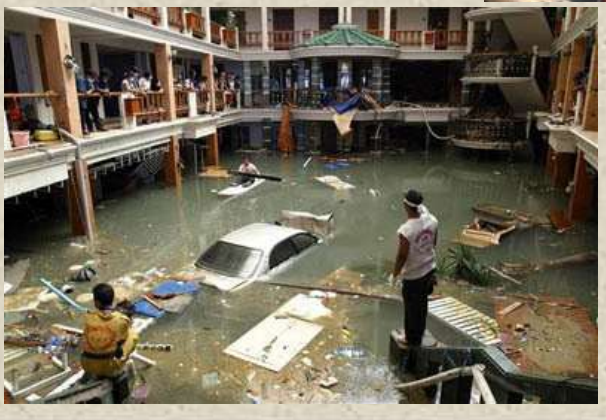

- Undersea earthquakes can cause tsunamis. This natural force is common in the region as a result of plate movement.

Smokey crater on the island of Java

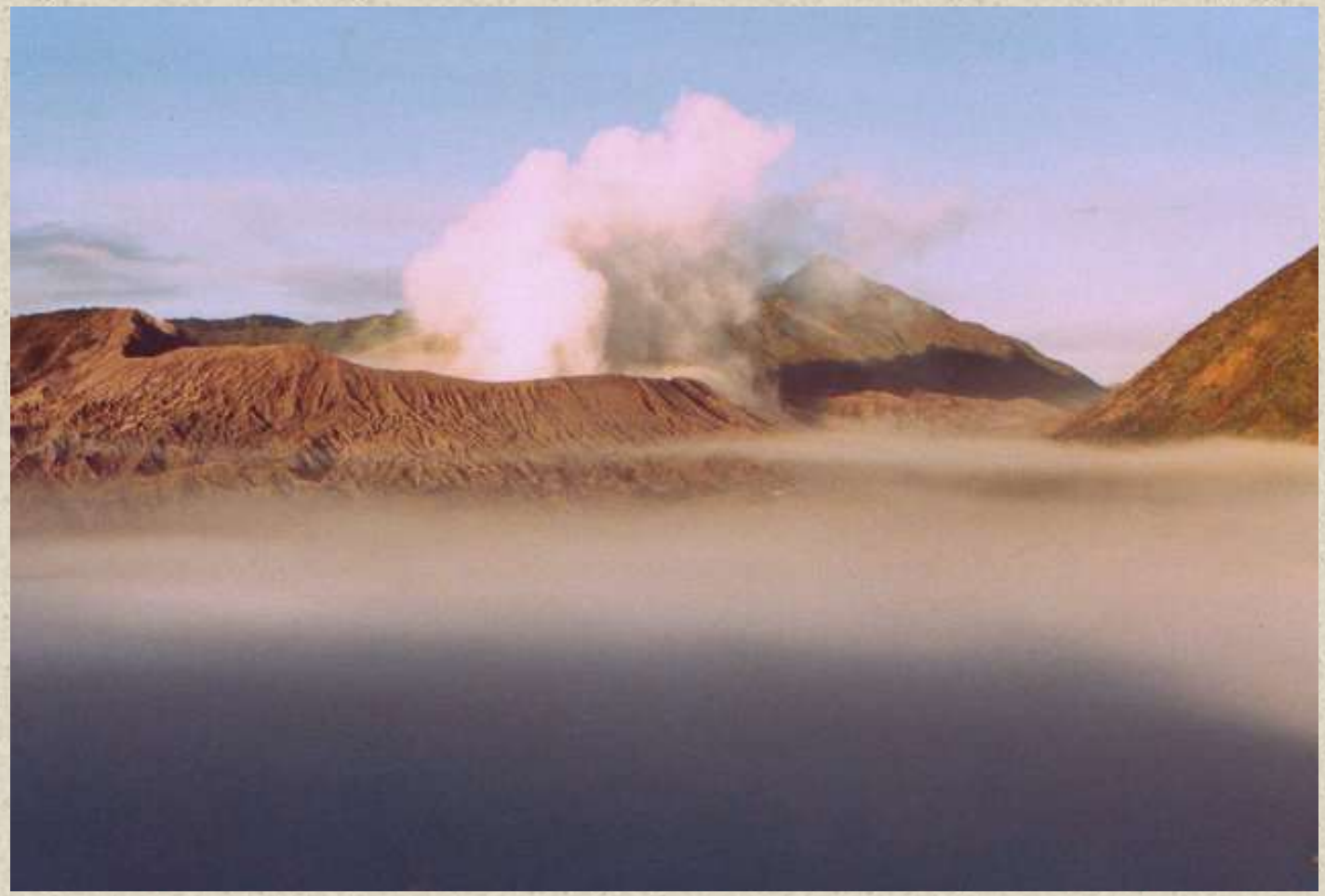

©2012, TESCCC

Population clusters on the islands

- Java is the most populated island in Indonesia- more than half of the total population lives on the island.

- The greatest population centers in the Philippines live on the lowland plains. Manila, the capital city is heavily populated.

©2012, TESCCC

Label population centers of the islands on your map.

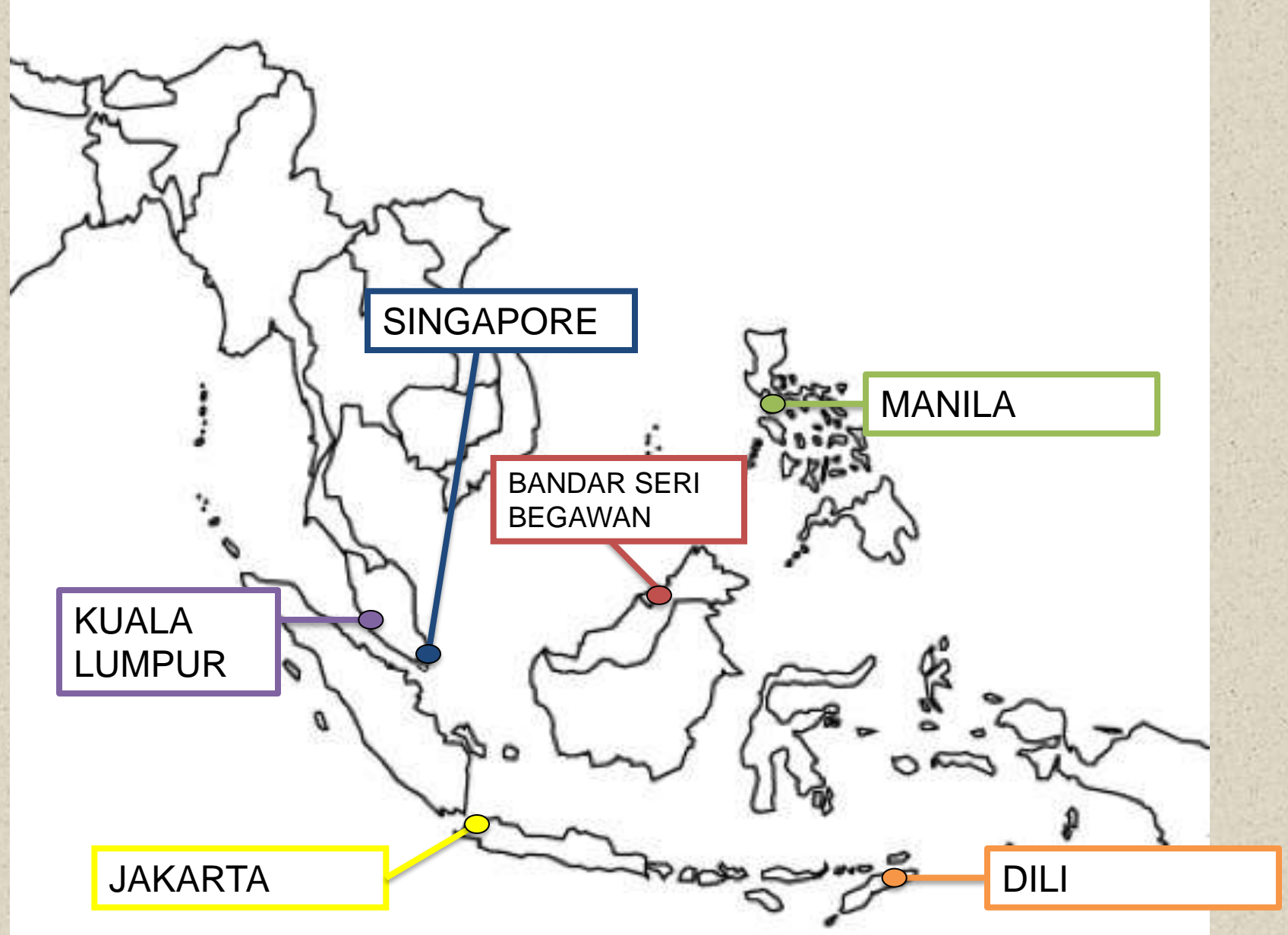

Singapore

Location

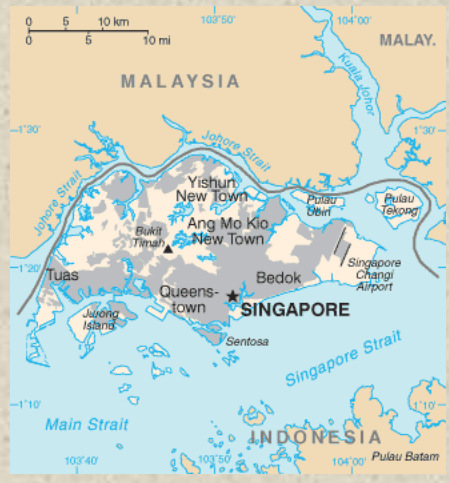

Located off the southern tip of the Malay Peninsula

Discussion: Effects of geographic location

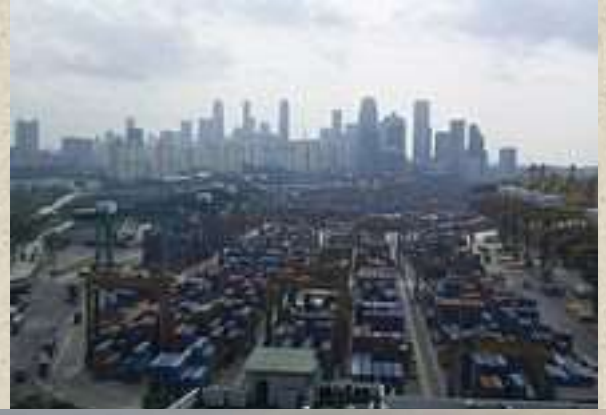

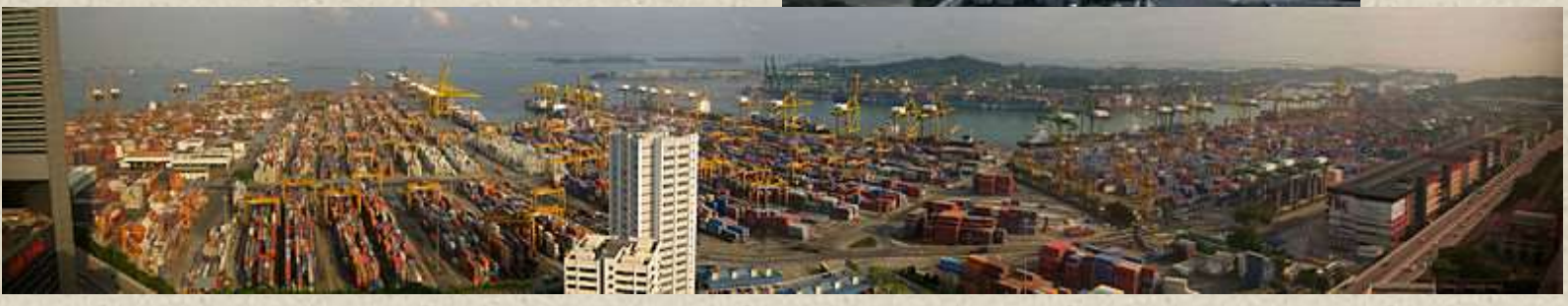

- **How does the location of Singapore contribute to its economic growth?**

©2012, TESCCC

Population Clusters

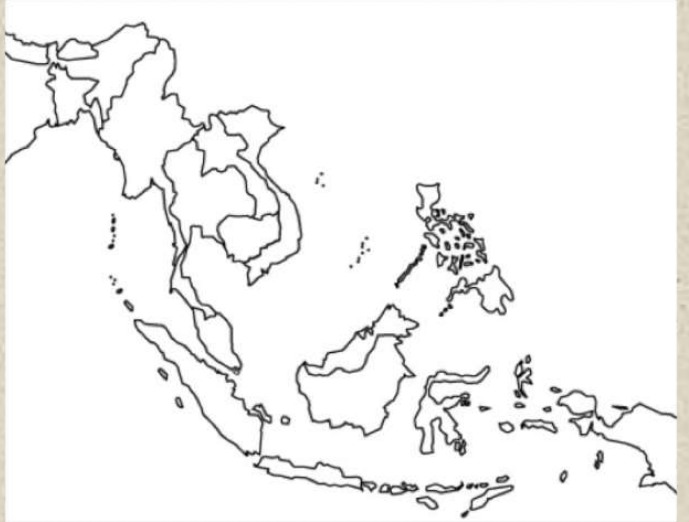

Examine a population density map of Southeast Asia. [Students may refer to a student atlas or textbook]

Place an X on population clusters in Southeast Asia.

©2012, TESCCC

Resources on the Mainland and Islands

- Fertile soils allows bountiful rice and tea fields in the plains
- Climate in some areas provides for year round farming
- Farming along rivers and coastlines
- Commercial Fishing
- Subsistence farming and fishing in rural areas
- Mineral resources include petroleum, tin, and gems

©2012, TESCCC

Fish caught along the Mekong River

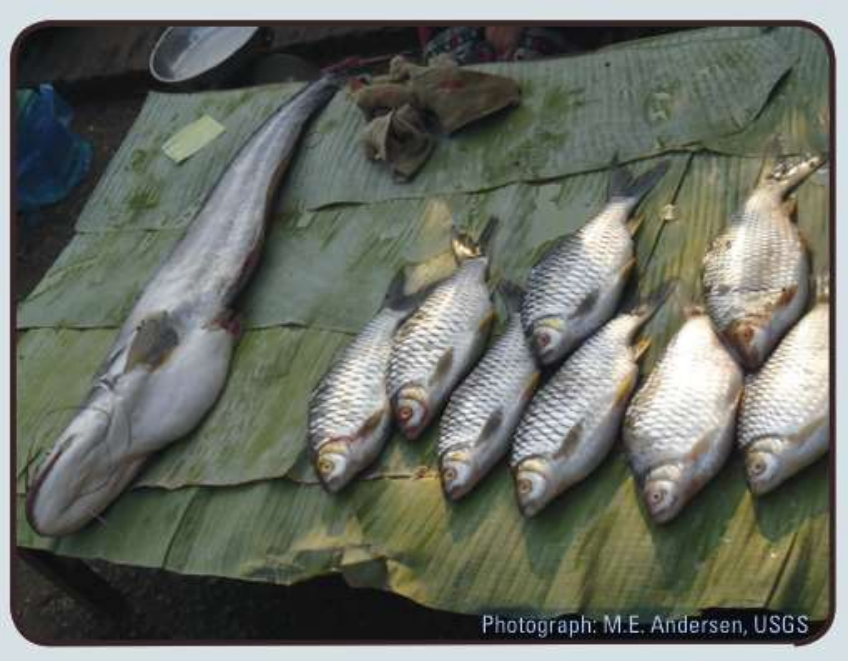

- The Mekong River in Southeast Asia travels through a basin rich in natural resources. The river originates on the northern slope of the world's tallest mountains, the Himalaya Range, and then drops elevation quickly through steep mountain gorges, tumbling out of China into Myanmar (Burma) and the Lao People's Democratic Republic (Lao PDR). The precipitous terrain of Lao PDR and Thailand generates interest in the river and its tributaries for hydropower development. The terrain, soils, water, and climate make it one of the world's most biologically rich regions. The Mekong's bounty is again on display in the Mekong River Delta, where rice production has successfully been increased to high levels making Vietnam second only to Thailand as the world's largest rice exporters. At least 800 fish species contribute to the natural resource bounty of the Mekong River and are the basis for one of the world's most productive fisheries that provide the primary protein source to more than 50 million people.

©2012, TESCCC

Tea harvesters in Java

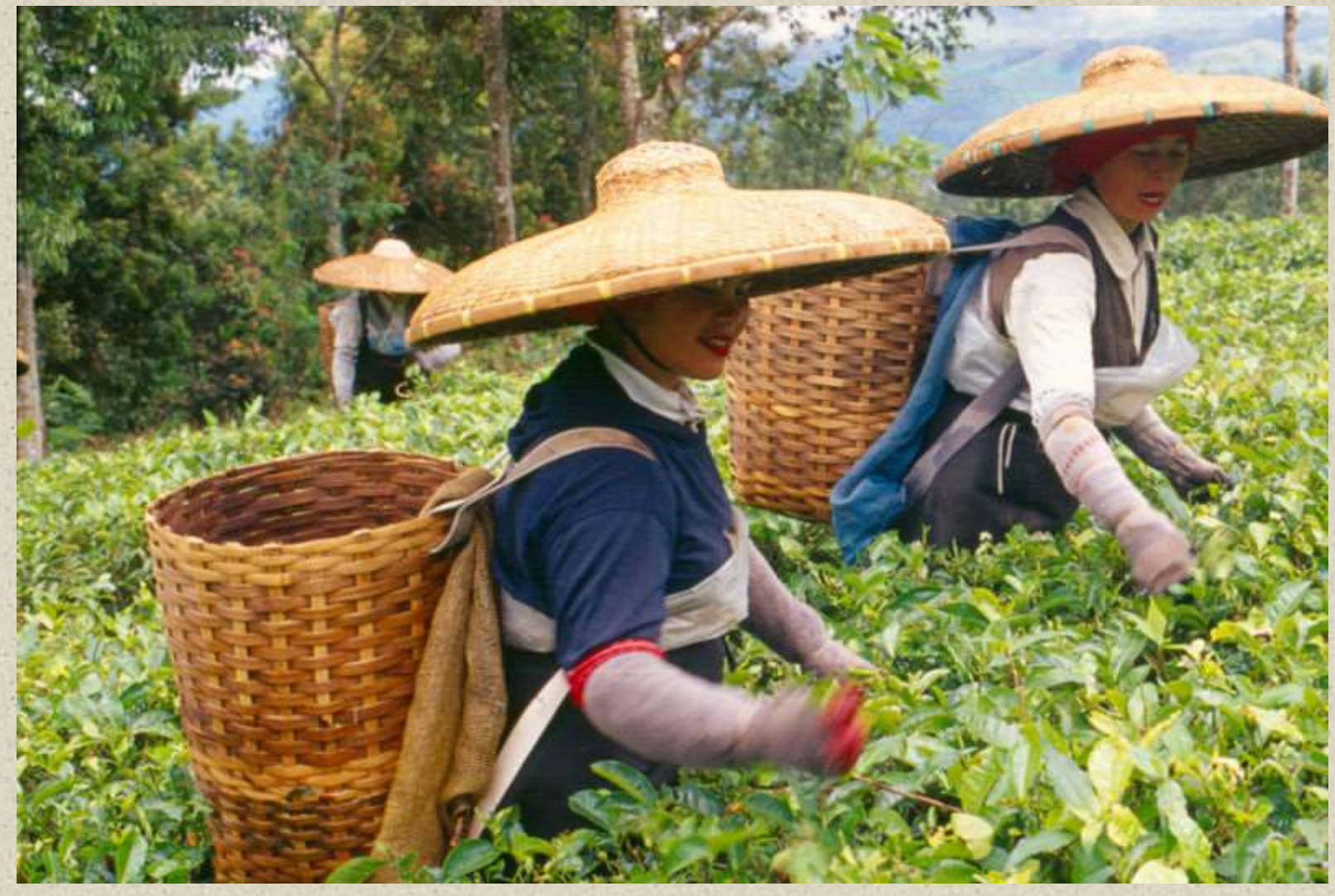

©2012, TESCCC

Fishing boats in Indonesia

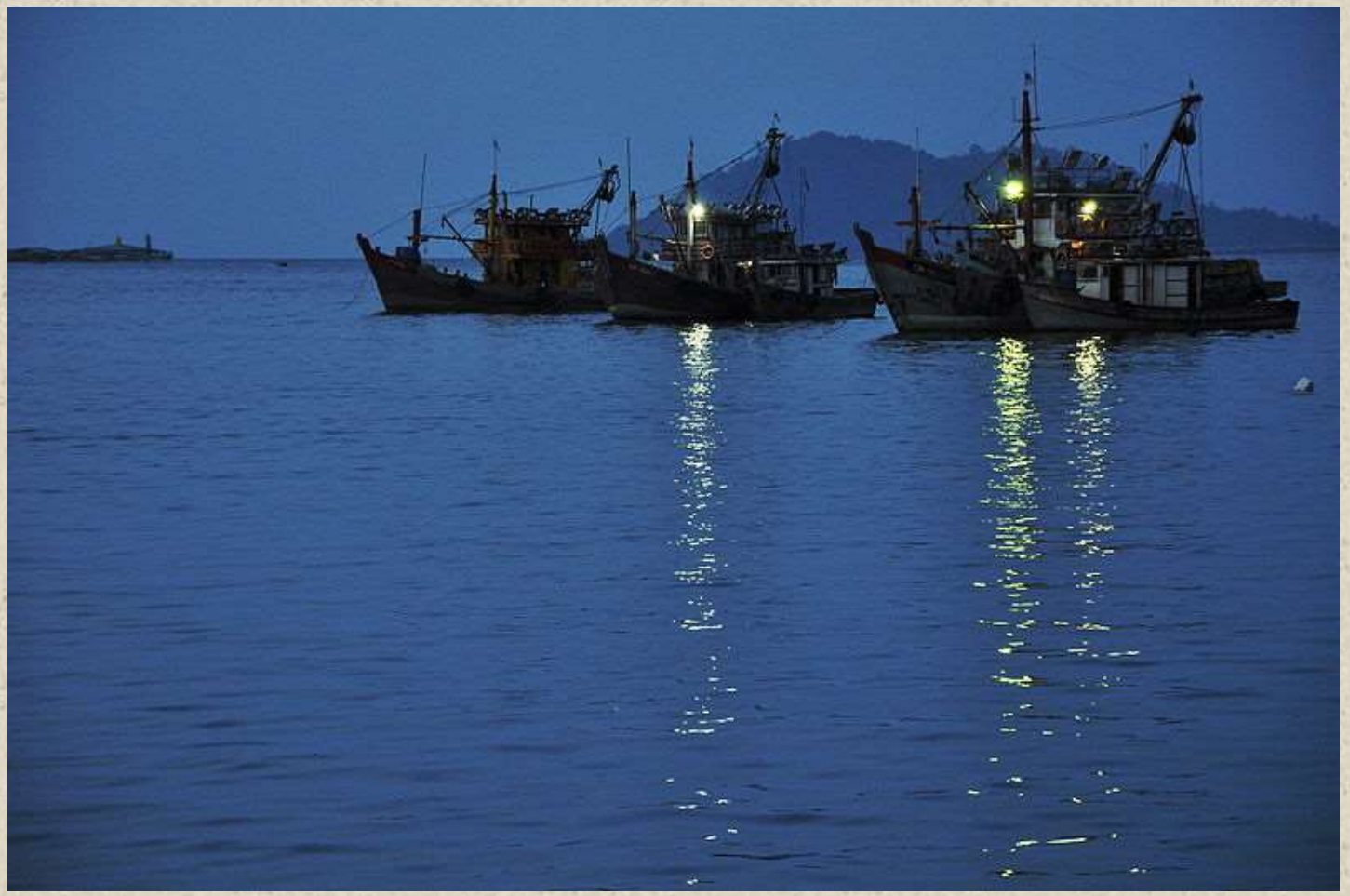

©2012, TESCCC

Terraced rice fields in Vietnam

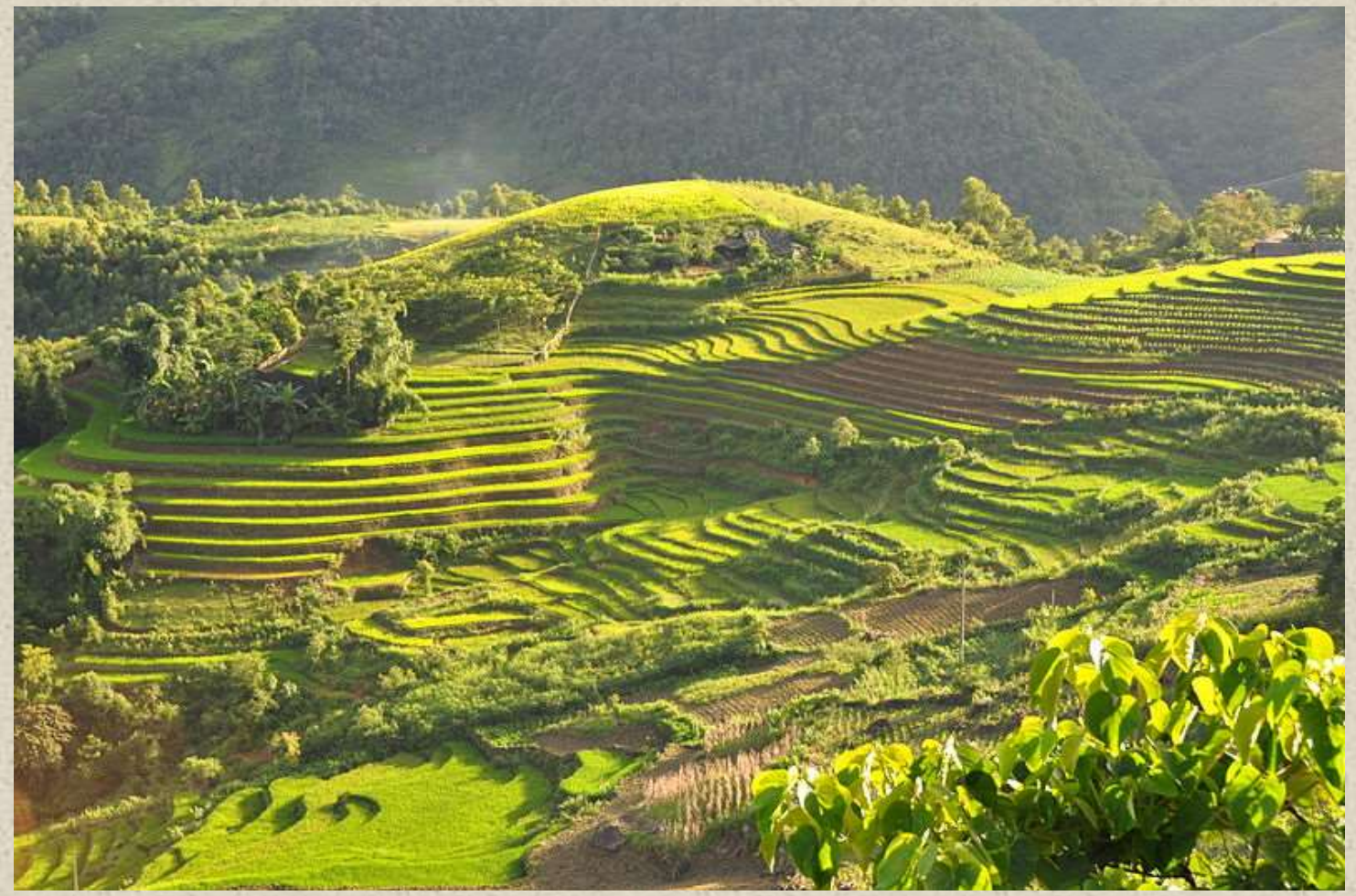

©2012, TESCCC

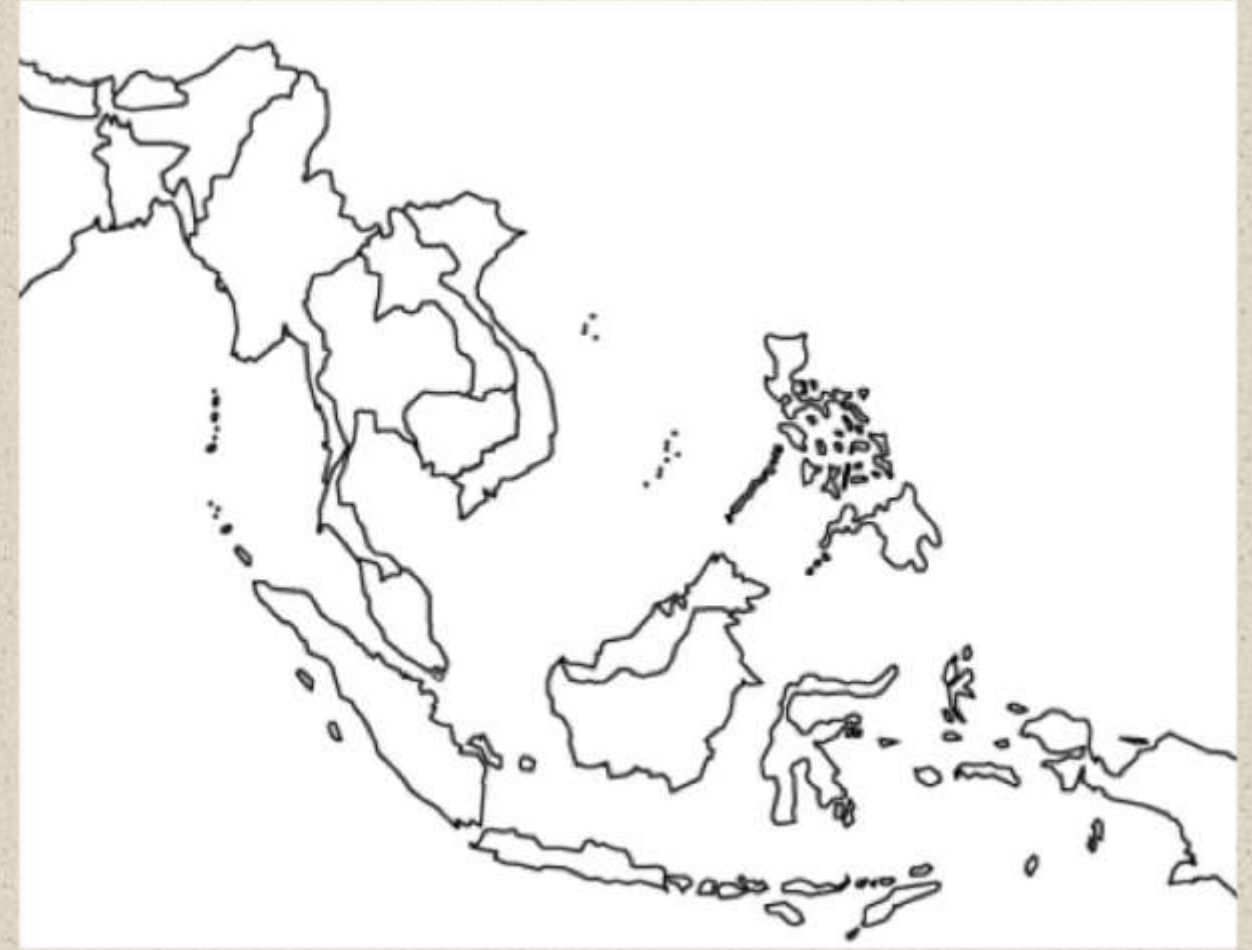

Create a key (symbol) for natural resources in the region.
Place symbols on your map for natural resources in the region.
[Students may refer to their student atlas or textbook.]

©2012, TESCCC

Climate in the Region

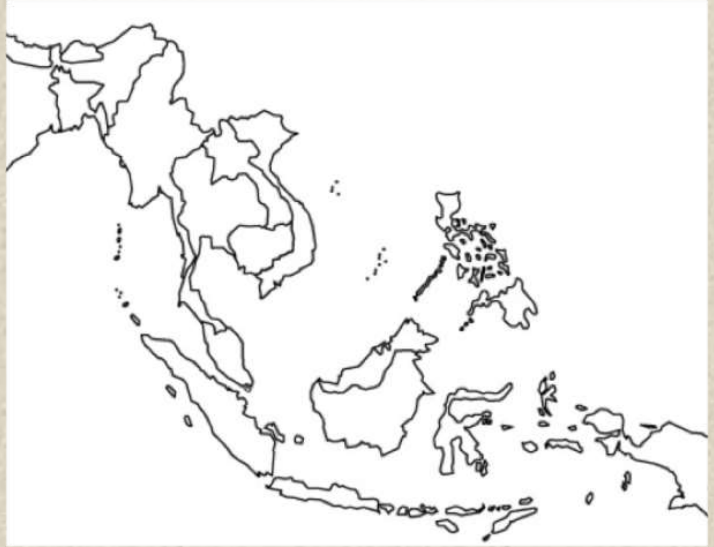

[Students may use a student atlas or textbook.]

- Locate the Equator, draw a line that represents the Equator on your map.
- Identify the major climate regions on your map.
- **Discussion: How do the climate regions affect economic activity in the region?**

©2012, TESCCC