African Regions

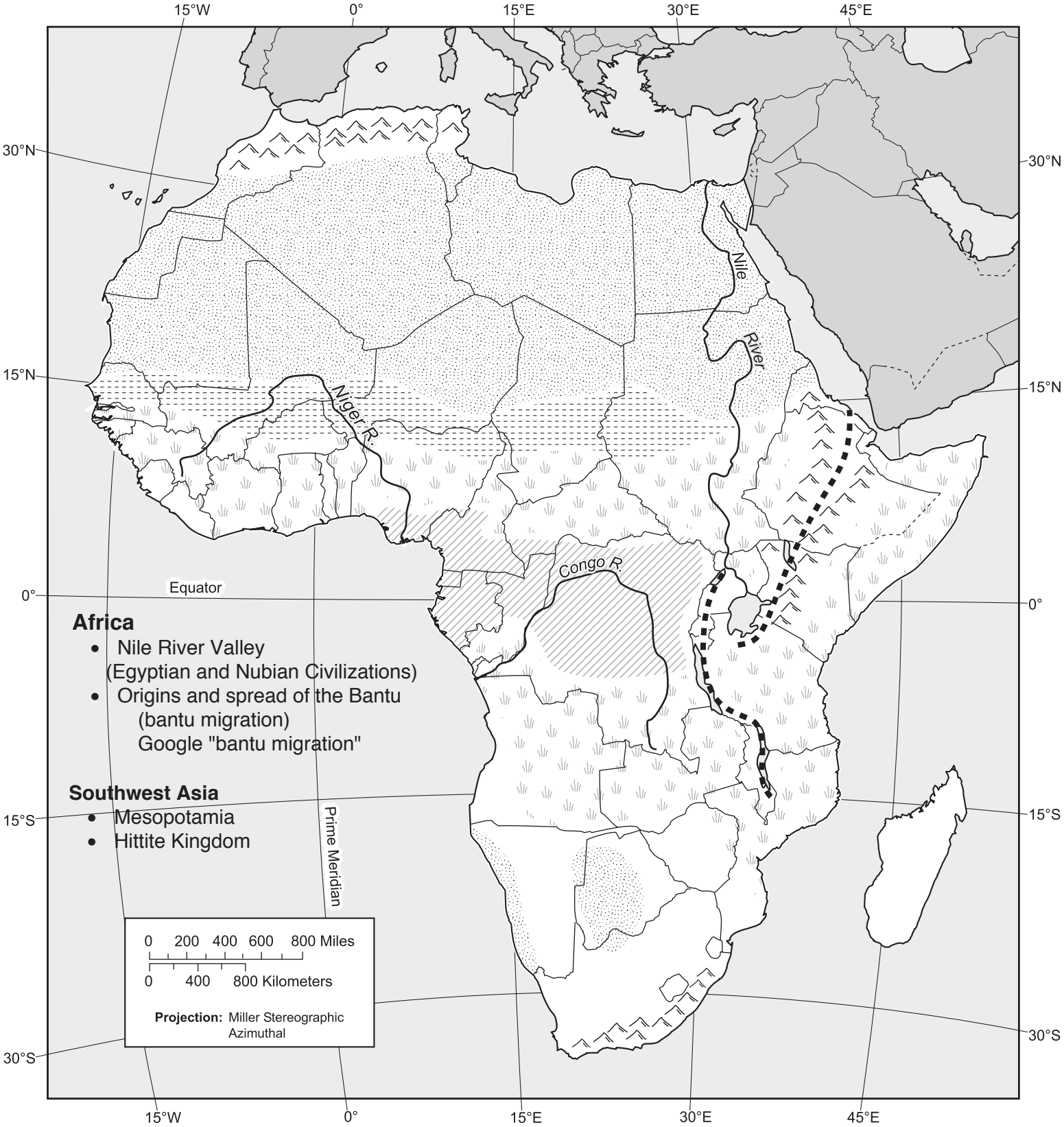

Directions: Outline the location/place of the following from Period I (to 600 B.C.E) then answer the questions that follow.

Africa

- Nile River Valley (Egyptian and Nubian Civilizations)
- Origins and spread of the Bantu (bantu migration) Google "bantu migration"

Southwest Asia

- Mesopotamia
- Hittite Kingdom

Questions

1. Why do think the Bantu migrated southward rather than northward?

Desert	Tropical Rainforest
Sahel	Mountains
Savanna	Great Rift Valley

2. What role does geography play in the development of civilization?

ARIZONA GEOGRAPHIC ALLIANCE

Please color the AP regions for Africa and Southwest Asia Create a key.

Europe

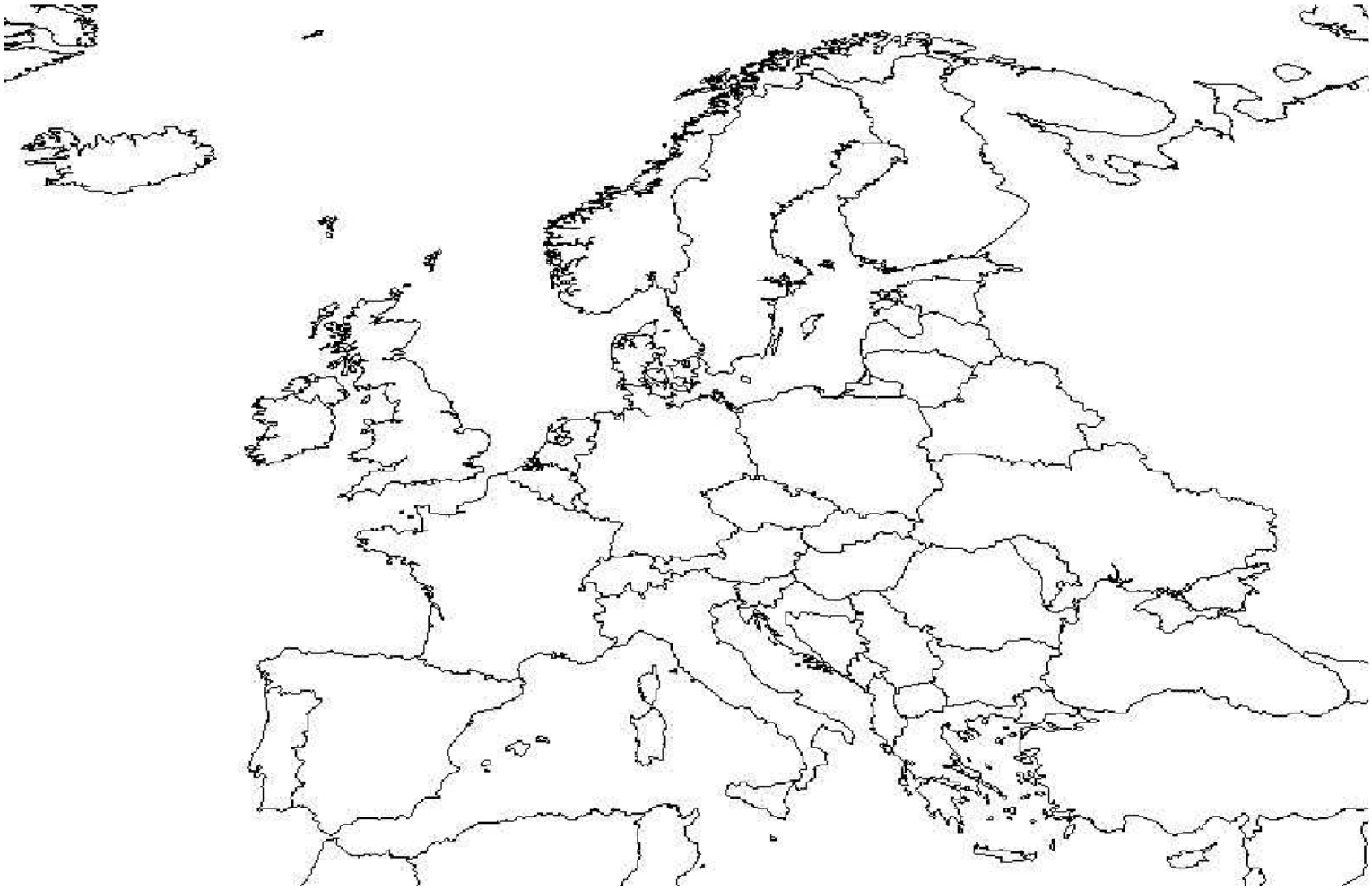

Directions: Outline/label the location of the following from Period II (600 B.C.E to 600 C.E) then answer the questions that follow.		
Greek City States Athens Sparta **Region of Macedonia** **Roman Empire** **Mediterranean Sea** **Bosporus Strait** **Black Sea**	**Questions** 1. What do you think is the likely impact of the Mediterranean on European civilizations? 2. Why might a city on the Bosporus Strait become a center of trade?	3. Which geographic features might have kept the Greek city states from uniting?

Please **color** each of the following regions a different color: Western Europe and Eastern Europe

☐ ☐

South and Southeast Asia

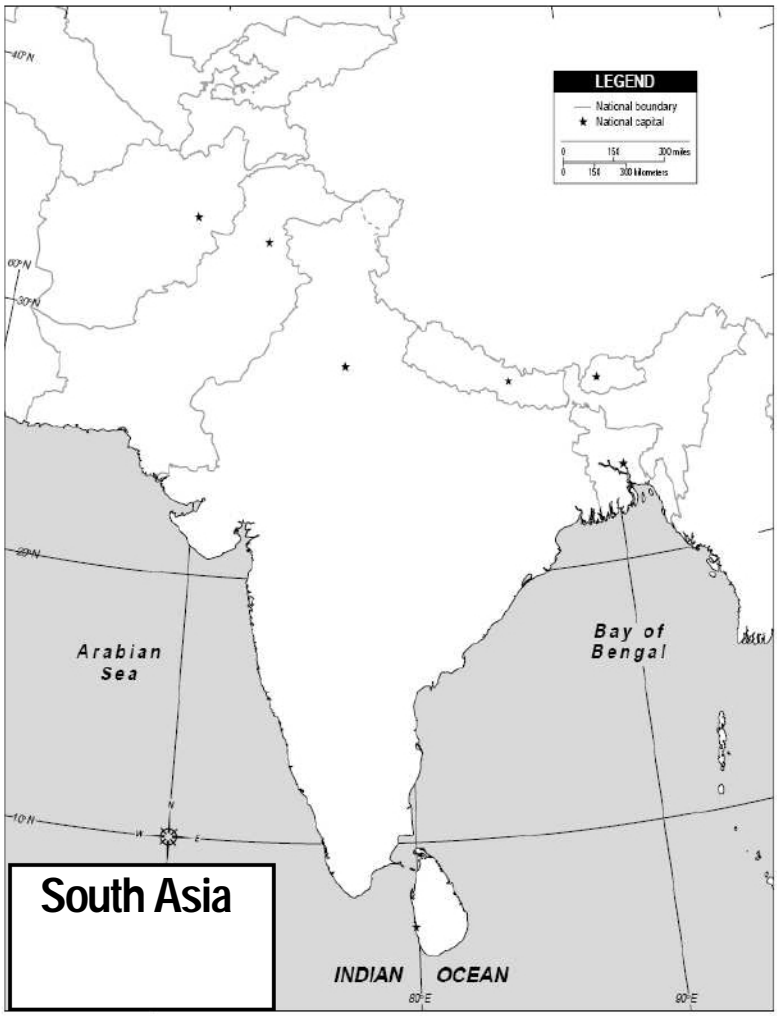

Directions: Outline/label the location of the following then answer the questions that follow

South Asia

Indus River
Ganges River
Himalayan Mountains
Hindu Kush Mountains
Khyber pass

Indus Valley Civilization

Draw an arrow representing the migration of the Aryans (Indo Europeans) into South Asia. Use the following link to help you or Google "Aryan migration"

http://brian.hoffert.faculty.noctrl.edu/REL315/AryanMigrationMap.html

Question
Identify one geographic feature in South Asia and explain how it may have impacted the development of South Asia.

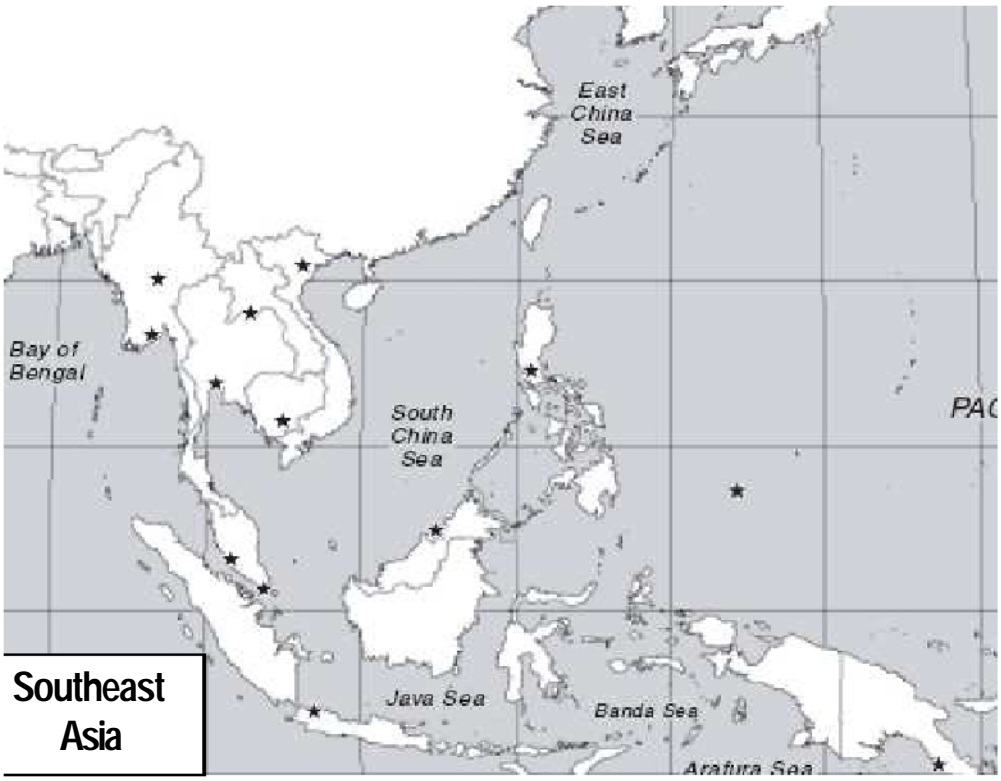

Directions: Label the map of South East Asia with the following Modern Day countries in Southeast Asia.

Southeast Asia

Thailand
Laos
Cambodia
Malaysia
Indonesia
Vietnam
Burma
Philippines
Papua New Guinea

Central America, The Caribbean, and South America

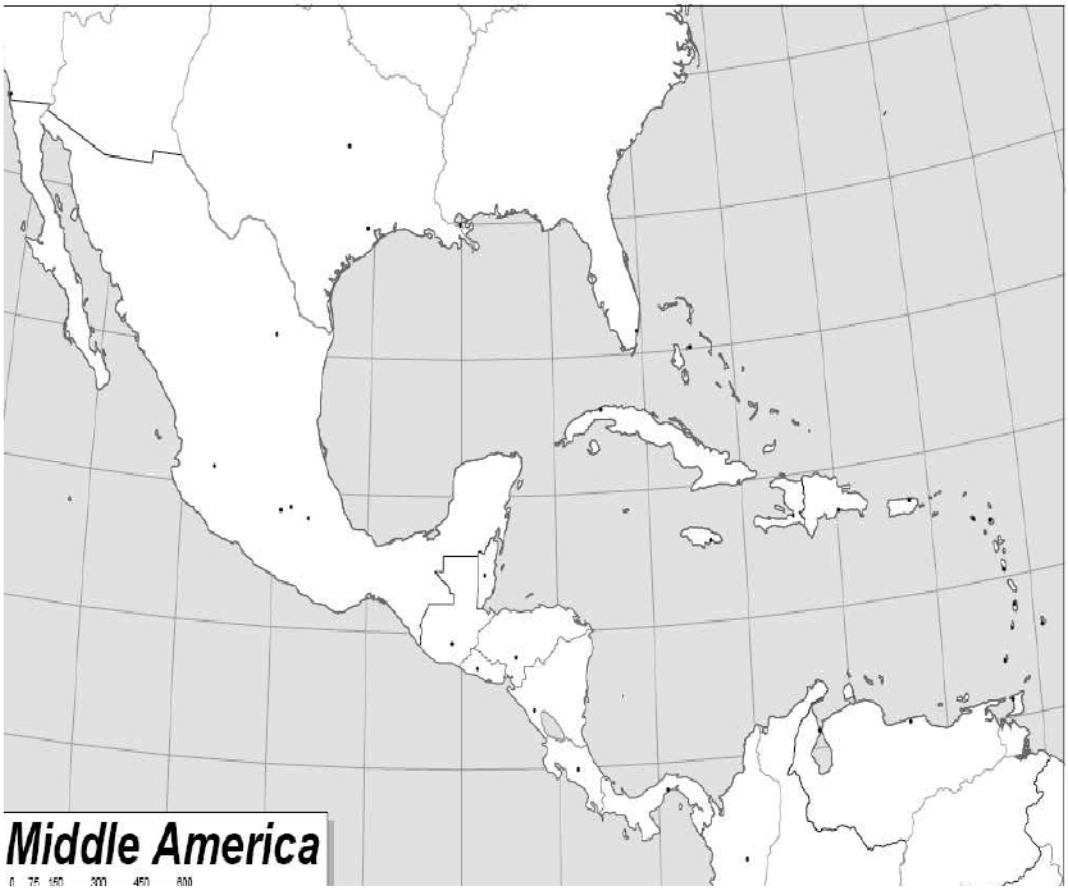

Directions: Outline the location/place of the following from then answer the questions that follow.

The Olmec Civilization
The Mayan Civilization
The Pacific Ocean
The Atlantic Ocean

Questions:

1. Why will Central America and the Caribbean have no contact with the Afro-Eurasian world?

2. How, do you think, this will affect the development of civilization in the Americas?

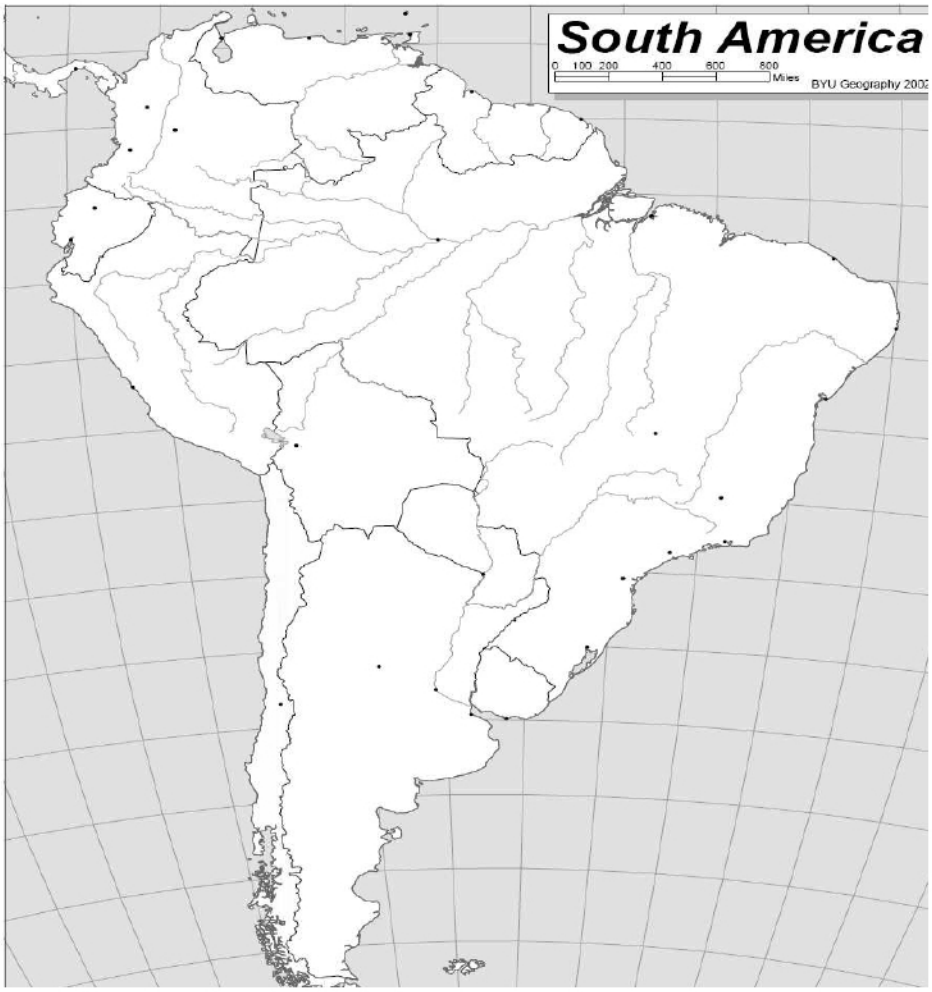

Directions: Outline the location/place of the following then answer the questions that follow.

The Andes Mountains
Incan Civilization

Questions:

1. What geographic features dominate the continent of South America?

2. How did the geography of western South America pose problems for the Inca Empire?

3. How do you think the Incas responded to these geographic challenges?

East Asia

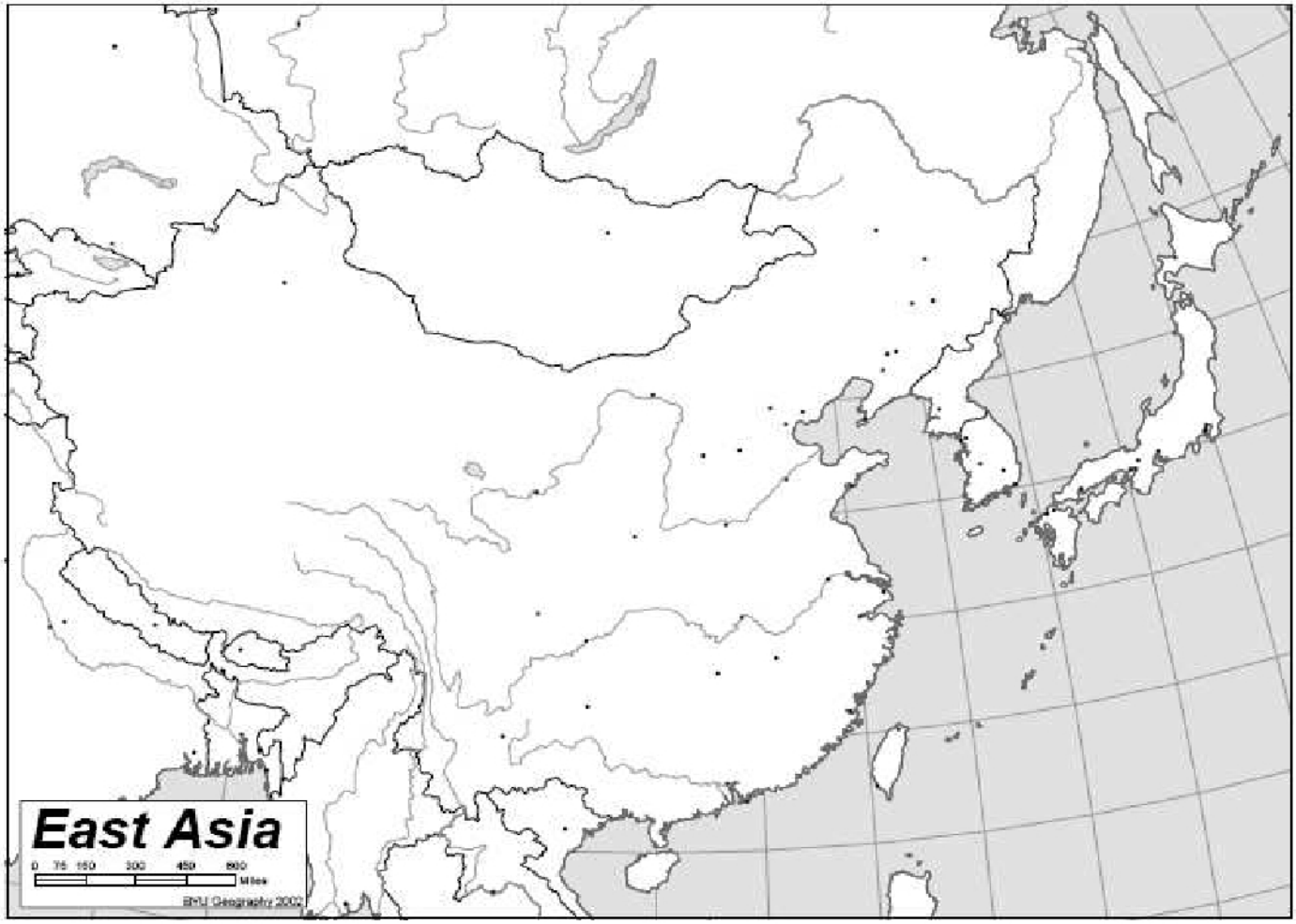

Directions: Outline the location/place of the following then answer the questions that follow.

- Huang He River
- Yangtze River
- Pacific Ocean
- Himalayan Mountains
- Tian Shan Mountains
- Gobi Desert
- Shang Dynasty

Questions:

1. Given its location, how much contact will East Asia have with other civilizations in Period I (to 600 B.C.E)? Why?

2. Where and why, do you think, most East Asians will settle?