6.1 Properties of Exponents

Essential Question How can you write general rules involving properties of exponents?

EXPLORATION 1 Writing Rules for Properties of Exponents

Work with a partner.

WRITING GENERAL RULES

To be proficient in math, you need to understand and use stated assumptions, definitions, and previously established results in writing general rules.

a. What happens when you multiply two powers with the same base? Write the product of the two powers as a single power. Then write a *general rule* for finding the product of two powers with the same base.

i. $(2^2)(2^3) =$ _____ **ii.** $(4^1)(4^5) =$ _____

iii. $(5^3)(5^5) =$ _____ **iv.** $(x^2)(x^6) =$ _____

b. What happens when you divide two powers with the same base? Write the quotient of the two powers as a single power. Then write a *general rule* for finding the quotient of two powers with the same base.

i. $\frac{4^3}{4^2} =$ _____ **ii.** $\frac{2^5}{2^2} =$ _____

iii. $\frac{x^6}{x^3} =$ _____ **iv.** $\frac{3^4}{3^4} =$ _____

c. What happens when you find a power of a power? Write the expression as a single power. Then write a *general rule* for finding a power of a power.

i. $(2^2)^4 =$ _____ **ii.** $(7^3)^2 =$ _____

iii. $(y^3)^3 =$ _____ **iv.** $(x^4)^2 =$ _____

d. What happens when you find a power of a product? Write the expression as the product of two powers. Then write a *general rule* for finding a power of a product.

i. $(2 \cdot 5)^2 =$ _____ **ii.** $(5 \cdot 4)^3 =$ _____

iii. $(6a)^2 =$ _____ **iv.** $(3x)^2 =$ _____

e. What happens when you find a power of a quotient? Write the expression as the quotient of two powers. Then write a *general rule* for finding a power of a quotient.

i. $\left(\frac{2}{3}\right)^2 =$ _____ **ii.** $\left(\frac{4}{3}\right)^3 =$ _____

iii. $\left(\frac{x}{2}\right)^3 =$ _____ **iv.** $\left(\frac{a}{b}\right)^4 =$ _____

Communicate Your Answer

2. How can you write general rules involving properties of exponents?

3.

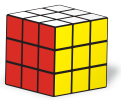

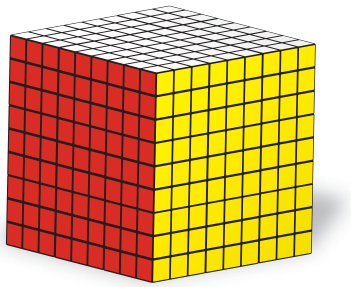

There are 3^3 small cubes in the cube below. Write an expression for the number of small cubes in the large cube at the right.

6.1 Lesson

Core Vocabulary

Previous
power
exponent
base
scientific notation

What You Will Learn

- Use zero and negative exponents.
- Use the properties of exponents.
- Solve real-life problems involving exponents.

Using Zero and Negative Exponents

Core Concept

Zero Exponent

Words For any nonzero number a, $a^0 = 1$. The power 0^0 is undefined.

Numbers $4^0 = 1$ **Algebra** $a^0 = 1$, where $a \neq 0$

Negative Exponents

Words For any integer n and any nonzero number a, a^{-n} is the reciprocal of a^n.

Numbers $4^{-2} = \frac{1}{4^2}$ **Algebra** $a^{-n} = \frac{1}{a^n}$, where $a \neq 0$

EXAMPLE 1 Using Zero and Negative Exponents

Evaluate each expression.

a. 6.7^0 **b.** $(-2)^{-4}$

SOLUTION

a. $6.7^0 = 1$ Definition of zero exponent

b. $(-2)^{-4} = \frac{1}{(-2)^4}$ Definition of negative exponent

$= \frac{1}{16}$ Simplify.

EXAMPLE 2 Simplifying an Expression

Simplify the expression $\frac{4x^0}{y^{-3}}$. Write your answer using only positive exponents.

SOLUTION

$\frac{4x^0}{y^{-3}} = 4x^0y^3$ Definition of negative exponent

$= 4y^3$ Definition of zero exponent

Monitoring Progress

Help in English and Spanish at *BigIdeasMath.com*

Evaluate the expression.

1. $(-9)^0$ **2.** 3^{-3} **3.** $\frac{-5^0}{2^{-2}}$

4. Simplify the expression $\frac{3^{-2}x^{-5}}{y^0}$. Write your answer using only positive exponents.

Using the Properties of Exponents

REMEMBER

The expression x^3 is called a *power*. The *base*, x, is used as a factor 3 times because the *exponent* is 3.

Core Concept

Product of Powers Property

Let a be a real number, and let m and n be integers.

Words To multiply powers with the same base, add their exponents.

Numbers $4^6 \cdot 4^3 = 4^{6+3} = 4^9$ **Algebra** $a^m \cdot a^n = a^{m+n}$

Quotient of Powers Property

Let a be a nonzero real number, and let m and n be integers.

Words To divide powers with the same base, subtract their exponents.

Numbers $\frac{4^6}{4^3} = 4^{6-3} = 4^3$ **Algebra** $\frac{a^m}{a^n} = a^{m-n}$, where $a \neq 0$

Power of a Power Property

Let a be a real number, and let m and n be integers.

Words To find a power of a power, multiply the exponents.

Numbers $(4^6)^3 = 4^{6 \cdot 3} = 4^{18}$ **Algebra** $(a^m)^n = a^{mn}$

EXAMPLE 3 Using Properties of Exponents

Simplify each expression. Write your answer using only positive exponents.

a. $3^2 \cdot 3^6$ **b.** $\frac{(-4)^2}{(-4)^7}$ **c.** $(z^4)^{-3}$

SOLUTION

a. $3^2 \cdot 3^6 = 3^{2+6}$ Product of Powers Property

$= 3^8 = 6561$ Simplify.

b. $\frac{(-4)^2}{(-4)^7} = (-4)^{2-7}$ Quotient of Powers Property

$= (-4)^{-5}$ Simplify.

$= \frac{1}{(-4)^5} = -\frac{1}{1024}$ Definition of negative exponent

c. $(z^4)^{-3} = z^{4 \cdot (-3)}$ Power of a Power Property

$= z^{-12}$ Simplify.

$= \frac{1}{z^{12}}$ Definition of negative exponent

Monitoring Progress

Help in English and Spanish at *BigIdeasMath.com*

Simplify the expression. Write your answer using only positive exponents.

5. $10^4 \cdot 10^{-6}$ **6.** $x^9 \cdot x^{-9}$ **7.** $\frac{-5^8}{-5^4}$

8. $\frac{y^6}{y^7}$ **9.** $(6^{-2})^{-1}$ **10.** $(w^{12})^5$

Core Concept

Power of a Product Property

Let a and b be real numbers, and let m be an integer.

Words To find a power of a product, find the power of each factor and multiply.

Numbers $(3 \cdot 2)^5 = 3^5 \cdot 2^5$ **Algebra** $(ab)^m = a^m b^m$

Power of a Quotient Property

Let a and b be real numbers with $b \neq 0$, and let m be an integer.

Words To find the power of a quotient, find the power of the numerator and the power of the denominator and divide.

Numbers $\left(\frac{3}{2}\right)^5 = \frac{3^5}{2^5}$ **Algebra** $\left(\frac{a}{b}\right)^m = \frac{a^m}{b^m}$, where $b \neq 0$

EXAMPLE 4 Using Properties of Exponents

Simplify each expression. Write your answer using only positive exponents.

a. $(-1.5y)^2$ **b.** $\left(\frac{a}{-10}\right)^3$ **c.** $\left(\frac{3d}{2}\right)^4$ **d.** $\left(\frac{2x}{3}\right)^{-5}$

SOLUTION

a. $(-1.5y)^2 = (-1.5)^2 \cdot y^2$ Power of a Product Property

$= 2.25y^2$ Simplify.

b. $\left(\frac{a}{-10}\right)^3 = \frac{a^3}{(-10)^3}$ Power of a Quotient Property

$= -\frac{a^3}{1000}$ Simplify.

c. $\left(\frac{3d}{2}\right)^4 = \frac{(3d)^4}{2^4}$ Power of a Quotient Property

$= \frac{3^4 d^4}{2^4}$ Power of a Product Property

$= \frac{81d^4}{16}$ Simplify.

d. $\left(\frac{2x}{3}\right)^{-5} = \frac{(2x)^{-5}}{3^{-5}}$ Power of a Quotient Property

$= \frac{3^5}{(2x)^5}$ Definition of negative exponent

$= \frac{3^5}{2^5 x^5}$ Power of a Product Property

$= \frac{243}{32x^5}$ Simplify.

ANOTHER WAY

Because the exponent is negative, you could find the reciprocal of the base first. Then simplify.

$\left(\frac{2x}{3}\right)^{-5} = \left(\frac{3}{2x}\right)^5 = \frac{243}{32x^5}$

Monitoring Progress

Help in English and Spanish at *BigIdeasMath.com*

Simplify the expression. Write your answer using only positive exponents.

11. $(10y)^{-3}$ **12.** $\left(-\frac{4}{n}\right)^5$ **13.** $\left(\frac{1}{2k^2}\right)^5$ **14.** $\left(\frac{6c}{7}\right)^{-2}$

Solving Real-Life Problems

EXAMPLE 5

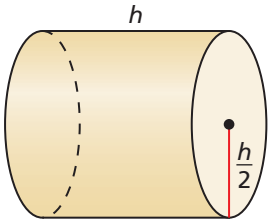

Simplifying a Real-Life Expression

Volume = ?

$2\pi r^3$	$\pi h^3 2^{-2}$	$\pi h 4^{-1}$
$\frac{\pi h^2}{4}$	$\frac{\pi h^3}{4}$	$\frac{\pi h^3}{2}$

Which of the expressions shown represent the volume of the cylinder, where r is the radius and h is the height?

SOLUTION

$V = \pi r^2 h$	Formula for the volume of a cylinder
$= \pi\left(\frac{h}{2}\right)^2(h)$	Substitute $\frac{h}{2}$ for r.
$= \pi\left(\frac{h^2}{2^2}\right)(h)$	Power of a Quotient Property
$= \frac{\pi h^3}{4}$	Simplify.

Any expression equivalent to $\frac{\pi h^3}{4}$ represents the volume of the cylinder.

- You can use the properties of exponents to write $\pi h^3 2^{-2}$ as $\frac{\pi h^3}{4}$.
- Note $h = 2r$. When you substitute $2r$ for h in $\frac{\pi h^3}{4}$, you can write $\frac{\pi(2r)^3}{4}$ as $2\pi r^3$.
- None of the other expressions are equivalent to $\frac{\pi h^3}{4}$.

▶ The expressions $2\pi r^3$, $\pi h^3 2^{-2}$, and $\frac{\pi h^3}{4}$ represent the volume of the cylinder.

REMEMBER

A number is written in scientific notation when it is of the form $a \times 10^b$, where $1 \le a < 10$ and b is an integer.

EXAMPLE 6

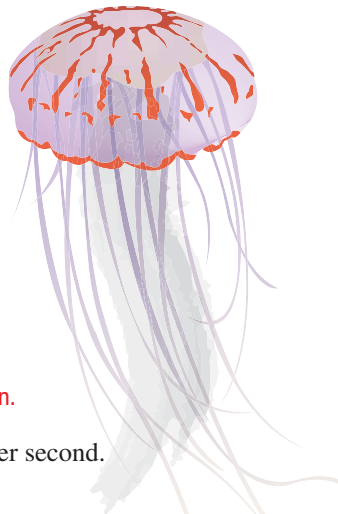

Solving a Real-Life Problem

A jellyfish emits about 1.25×10^8 particles of light, or photons, in 6.25×10^{-4} second. How many photons does the jellyfish emit each second? Write your answer in scientific notation and in standard form.

SOLUTION

Divide to find the unit rate.

$\frac{1.25 \times 10^8}{6.25 \times 10^{-4}}$ (photons / seconds)	Write the rate.
$= \frac{1.25}{6.25} \times \frac{10^8}{10^{-4}}$	Rewrite.
$= 0.2 \times 10^{12}$	Simplify.
$= 2 \times 10^{11}$	Write in scientific notation.

▶ The jellyfish emits 2×10^{11}, or 200,000,000,000 photons per second.

Monitoring Progress

Help in English and Spanish at *BigIdeasMath.com*

15. Write two expressions that represent the area of a base of the cylinder in Example 5.

16. It takes the Sun about 2.3×10^8 years to orbit the center of the Milky Way. It takes Pluto about 2.5×10^2 years to orbit the Sun. How many times does Pluto orbit the Sun while the Sun completes one orbit around the center of the Milky Way? Write your answer in scientific notation.

6.1 Exercises

Dynamic Solutions available at *BigIdeasMath.com*

Vocabulary and Core Concept Check

1. **VOCABULARY** Which definitions or properties would you use to simplify the expression $(4^8 \cdot 4^{-4})^{-2}$? Explain.

2. **WRITING** Explain when and how to use the Power of a Product Property.

3. **WRITING** Explain when and how to use the Quotient of Powers Property.

4. **DIFFERENT WORDS, SAME QUESTION** Which is different? Find "both" answers.

Simplify $3^3 \cdot 3^6$.	Simplify 3^{3+6}.	Simplify $3^{6 \cdot 3}$.	Simplify $3^6 \cdot 3^3$.

Monitoring Progress and Modeling with Mathematics

In Exercises 5–12, evaluate the expression. *(See Example 1.)*

5. $(-7)^0$
6. 4^0
7. 5^{-4}
8. $(-2)^{-5}$
9. $\dfrac{2^{-4}}{4^0}$
10. $\dfrac{5^{-1}}{-9^0}$
11. $\dfrac{-3^{-3}}{6^{-2}}$
12. $\dfrac{(-8)^{-2}}{3^{-4}}$

In Exercises 13–22, simplify the expression. Write your answer using only positive exponents. *(See Example 2.)*

13. x^{-7}
14. y^0
15. $9x^0y^{-3}$
16. $15c^{-8}d^0$
17. $\dfrac{2^{-2}m^{-3}}{n^0}$
18. $\dfrac{10^0r^{-11}s}{3^2}$
19. $\dfrac{4^{-3}a^0}{b^{-7}}$
20. $\dfrac{p^{-8}}{7^{-2}q^{-9}}$
21. $\dfrac{2^2y^{-6}}{8^{-1}z^0x^{-7}}$
22. $\dfrac{13x^{-5}y^0}{5^{-3}z^{-10}}$

In Exercises 23–32, simplify the expression. Write your answer using only positive exponents. *(See Example 3.)*

23. $\dfrac{5^6}{5^2}$
24. $\dfrac{(-6)^8}{(-6)^5}$
25. $(-9)^2 \cdot (-9)^2$
26. $4^{-5} \cdot 4^5$
27. $(p^6)^4$
28. $(s^{-5})^3$
29. $6^{-8} \cdot 6^5$
30. $-7 \cdot (-7)^{-4}$
31. $\dfrac{x^5}{x^4} \cdot x$
32. $\dfrac{z^8 \cdot z^2}{z^5}$

33.

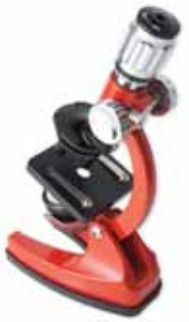

USING PROPERTIES A microscope magnifies an object 10^5 times. The length of an object is 10^{-7} meter. What is its magnified length?

34.

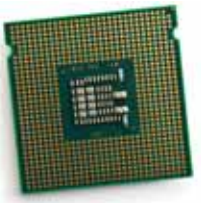

USING PROPERTIES The area of the rectangular computer chip is $112a^3b^2$ square microns. What is the length?

width = $8ab$ microns

ERROR ANALYSIS In Exercises 35 and 36, describe and correct the error in simplifying the expression.

35. ✗
$$2^4 \cdot 2^5 = (2 \cdot 2)^{4+5}$$
$$= 4^9$$

36. ✗
$$\frac{x^5 \cdot x^3}{x^4} = \frac{x^8}{x^4}$$
$$= x^{8/4}$$
$$= x^2$$

In Exercises 37–44, simplify the expression. Write your answer using only positive exponents. *(See Example 4.)*

37. $(-5z)^3$

38. $(4x)^{-4}$

39. $\left(\frac{6}{n}\right)^{-2}$

40. $\left(\frac{-t}{3}\right)^2$

41. $(3s^8)^{-5}$

42. $(-5p^3)^3$

43. $\left(-\frac{w^3}{6}\right)^{-2}$

44. $\left(\frac{1}{2r^6}\right)^{-6}$

45.

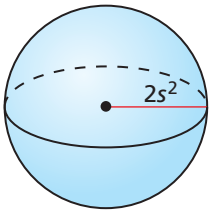

USING PROPERTIES Which of the expressions represent the volume of the sphere? Explain. *(See Example 5.)*

Ⓐ $\left(\frac{3s^2}{2^4\pi s^8}\right)^{-1}$

Ⓑ $(2^5\pi s^6)(3^{-1})$

Ⓒ $\frac{32\pi s^6}{3}$

Ⓓ $(2s)^5 \cdot \frac{\pi s}{3}$

Ⓔ $\left(\frac{3\pi s^6}{32}\right)^{-1}$

Ⓕ $\frac{32}{3}\pi s^5$

46.

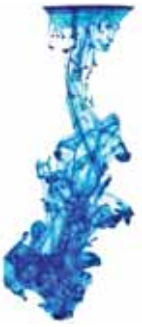

MODELING WITH MATHEMATICS Diffusion is the movement of molecules from one location to another. The time t (in seconds) it takes molecules to diffuse a distance of x centimeters is given by $t = \frac{x^2}{2D}$, where D is the diffusion coefficient. The diffusion coefficient for a drop of ink in water is about 10^{-5} square centimeters per second. How long will it take the ink to diffuse 1 micrometer (10^{-4} centimeter)?

In Exercises 47–50, simplify the expression. Write your answer using only positive exponents.

47. $\left(\frac{2x^{-2}y^3}{3xy^{-4}}\right)^4$

48. $\left(\frac{4s^5t^{-7}}{-2s^{-2}t^4}\right)^3$

49. $\left(\frac{3m^{-5}n^2}{4m^{-2}n^0}\right)^2 \cdot \left(\frac{mn^4}{9n}\right)^2$

50. $\left(\frac{3x^3y^0}{x^{-2}}\right)^4 \cdot \left(\frac{y^2x^{-4}}{5xy^{-8}}\right)^3$

In Exercises 51–54, evaluate the expression. Write your answer in scientific notation and standard form.

51. $(3 \times 10^2)(1.5 \times 10^{-5})$

52. $(6.1 \times 10^{-3})(8 \times 10^9)$

53. $\frac{(6.4 \times 10^7)}{(1.6 \times 10^5)}$

54. $\frac{(3.9 \times 10^{-5})}{(7.8 \times 10^{-8})}$

55. **PROBLEM SOLVING** In 2012, on average, about 9.46×10^{-1} pound of potatoes was produced for every 2.3×10^{-5} acre harvested. How many pounds of potatoes on average were produced for each acre harvested? Write your answer in scientific notation and in standard form. *(See Example 6.)*

56.

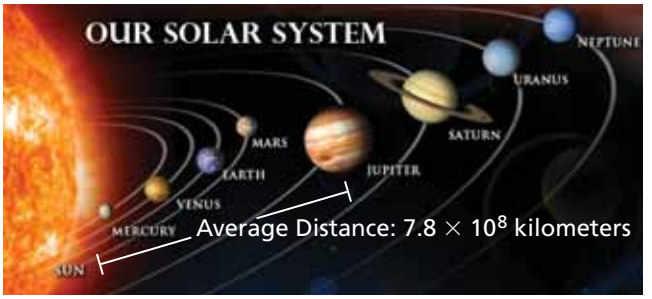

PROBLEM SOLVING The speed of light is approximately 3×10^5 kilometers per second. How long does it take sunlight to reach Jupiter? Write your answer in scientific notation and in standard form.

57.

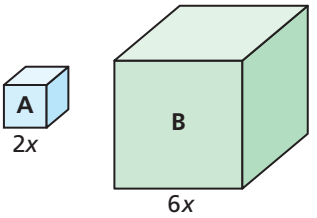

MATHEMATICAL CONNECTIONS Consider Cube A and Cube B.

a. Which property of exponents should you use to simplify an expression for the volume of each cube?

b. How can you use the Power of a Quotient Property to find how many times greater the volume of Cube B is than the volume of Cube A?

58. **PROBLEM SOLVING** A byte is a unit used to measure a computer's memory. The table shows the numbers of bytes in several units of measure.

Unit	kilobyte	megabyte	gigabyte	terabyte
Number of bytes	2^{10}	2^{20}	2^{30}	2^{40}

a. How many kilobytes are in 1 terabyte?

b. How many megabytes are in 16 gigabytes?

c. Another unit used to measure a computer's memory is a bit. There are 8 bits in a byte. How can you convert the number of bytes in each unit of measure given in the table to bits? Can you still use a base of 2? Explain.

REWRITING EXPRESSIONS **In Exercises 59–62, rewrite the expression as a power of a product.**

59. $8a^3b^3$

60. $16r^2s^2$

61. $64w^{18}z^{12}$

62. $81x^4y^8$

63.

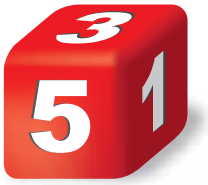

USING STRUCTURE The probability of rolling a 6 on a number cube is $\frac{1}{6}$. The probability of rolling a 6 twice in a row is $\left(\frac{1}{6}\right)^2 = \frac{1}{36}$.

a. Write an expression that represents the probability of rolling a 6 n times in a row.

b. What is the probability of rolling a 6 four times in a row?

c. What is the probability of flipping heads on a coin five times in a row? Explain.

64.

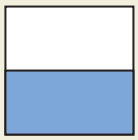

Figure 1

HOW DO YOU SEE IT? The shaded part of Figure n represents the portion of a piece of paper visible after folding the paper in half n times.

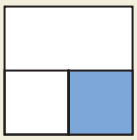
Figure 2

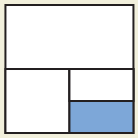
Figure 3

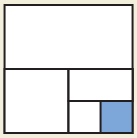
Figure 4

a. What fraction of the original piece of paper is each shaded part?

b. Rewrite each fraction from part (a) in the form 2^x.

65. **REASONING** Find x and y when $\frac{b^x}{b^y} = b^9$ and $\frac{b^x \cdot b^2}{b^{3y}} = b^{13}$. Explain how you found your answer.

66.

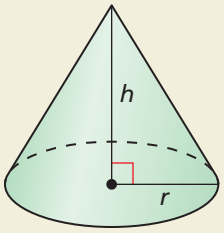

THOUGHT PROVOKING Write expressions for r and h so that the volume of the cone can be represented by the expression $27\pi x^8$. Find r and h.

67. **MAKING AN ARGUMENT** One of the smallest plant seeds comes from an orchid, and one of the largest plant seeds comes from a double coconut palm. A seed from an orchid has a mass of 10^{-6} gram. The mass of a seed from a double coconut palm is 10^{10} times the mass of the seed from the orchid. Your friend says that the seed from the double coconut palm has a mass of about 1 kilogram. Is your friend correct? Explain.

68. **CRITICAL THINKING** Your school is conducting a survey. Students can answer the questions in either part with "agree" or "disagree."

Part 1: 13 questions		
Part 2: 10 questions		
Part 1: Classroom	Agree	Disagree
1. I come prepared for class.	○	○
2. I enjoy my assignments.	○	○

a. What power of 2 represents the number of different ways that a student can answer all the questions in Part 1?

b. What power of 2 represents the number of different ways that a student can answer all the questions on the entire survey?

c. The survey changes, and students can now answer "agree," "disagree," or "no opinion." How does this affect your answers in parts (a) and (b)?

69. **ABSTRACT REASONING** Compare the values of a^n and a^{-n} when $n < 0$, when $n = 0$, and when $n > 0$ for (a) $a > 1$ and (b) $0 < a < 1$. Explain your reasoning.

Maintaining Mathematical Proficiency

Reviewing what you learned in previous grades and lessons

Find the square root(s). *(Skills Review Handbook)*

70. $\sqrt{25}$

71. $-\sqrt{100}$

72. $\pm\sqrt{\frac{1}{64}}$

Classify the real number in as many ways as possible. *(Skills Review Handbook)*

73. 12

74. $\frac{65}{9}$

75. $\frac{\pi}{4}$