Name: _____

The girls drink 6 pints of milk. The boys drink 8 pints of milk. How many pints of milk do they drink in all?

Jessica collects cards with jokes on them. She had 58 cards. She gave 18 cards to Erin and 13 cards to Robert. How many cards does she have left?

Mr. Robinson made 324 cups of macaroni and cheese for the school lunch. There were 12 cups left after lunch. How many cups of macaroni and cheese were eaten?

$$\begin{array}{r} 14 \\ +\ 10 \\ \hline \end{array}$$

$$\begin{array}{r} 57 \\ +\ 1 \\ \hline \end{array}$$

$$\begin{array}{r} 12 \\ -\ 1 \\ \hline \end{array}$$

Green Garden Grocery store has 123 carts. There are 66 carts in the parking lot. All the other carts are in the store. How many carts are in the store?

Ava has 24 noodles on her plate. Does she have about 20 noodles or about 30 noodles?

Ms. Allen made a honey cake on Don't Step on a Bee Day. There are 4 people in her family. Each person gets an equal part. What fraction of the cake will each person get?

$$\begin{array}{r} 58 \\ +\ 1 \\ \hline \end{array}$$

$$\begin{array}{r} 2 \\ +\ 7 \\ \hline \end{array}$$

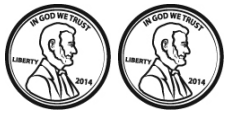

How much is this?

word root **ous** can mean **having the quality of** **carnivorous, herbivorous, luminous**

Name: _____

Nathan was glad it was Hug a GI Day. Many of the people in his family were GIs. He was going to hug every one of them! His father and grandfather were GIs. His four uncles were GIs. His two older brothers were GIs and both of his aunts were GIs, too. How many GIs were in Nathan's family?

Jason loved puzzles. He had fifteen puzzles of his own. He got two new puzzles for his birthday. One puzzle was a picture of a dog. It had sixty pieces. The other puzzle was a picture of a bright red car. It has one hundred forty-one pieces. How many more pieces did the car puzzle have than the dog puzzle?

$$\begin{array}{r} 26 \\ +\ 10 \\ \hline \end{array}$$

98, ____, ____, ____, ____, ____, 104

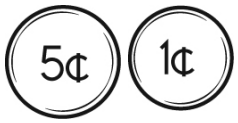

How much is this?

Sara planted 39 rose bushes. Eighteen of them will have pink roses. The rest will have red roses. How many bushes will have red roses?

There are two hundred ninety students at Emerson Elementary School. Thirty-eight of the students wear glasses. Thirteen students wear contact lenses. How many students don't wear glasses or contact lenses?

Max went to the beach. He found 2 quarters, 1 nickel, 5 dimes, and 7 pennies. How much money did he find in all?

$$\begin{array}{r} 6 \\ -\ 3 \\ \hline \end{array}$$

$$\begin{array}{r} 52 \\ -\ 2 \\ \hline \end{array}$$

57, 58, ____, 60, ____, ____

Name: _____

Mary picked 10 pink flowers. Then she picked 13 blue flowers. How many flowers did she pick in all?

Emma asked Jason how many cows he saw. He said there were fewer than 24. There were more than 22. How many cows did Jason see?

There were 14 children in the tap dance class. There were 19 children in the jazz dance class. How many more children were in the jazz dance class?

$$\begin{array}{r} 57 \\ +\ 1 \\ \hline \end{array}$$

$$\begin{array}{r} 24 \\ -\ 1 \\ \hline \end{array}$$

$$\begin{array}{r} 27 \\ +\ 10 \\ \hline \end{array}$$

Peter has some sea monkeys in a tank. He is counting them by 5s. Fill in the blanks: 5, ___, 15, 20, ___, ___, 35

Miss Rodriguez made 54 ice cream cones. Of that number, 32 were chocolate. How many cones were not chocolate?

Max's dog eats five dog biscuits every day. How many biscuits does Max's dog eat in five days?

$$\begin{array}{r} 31 \\ +\ 4 \\ \hline \end{array}$$

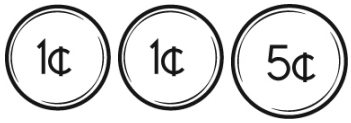

How much is this?

$$\begin{array}{r} 32 \\ +\ 4 \\ \hline \end{array}$$

Ten is an even number.

yes no

If September 5 is on a Friday, then what day of the week will September 10 fall on?

_____

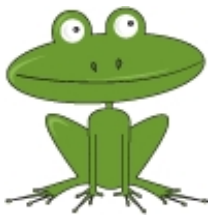

Name: _____

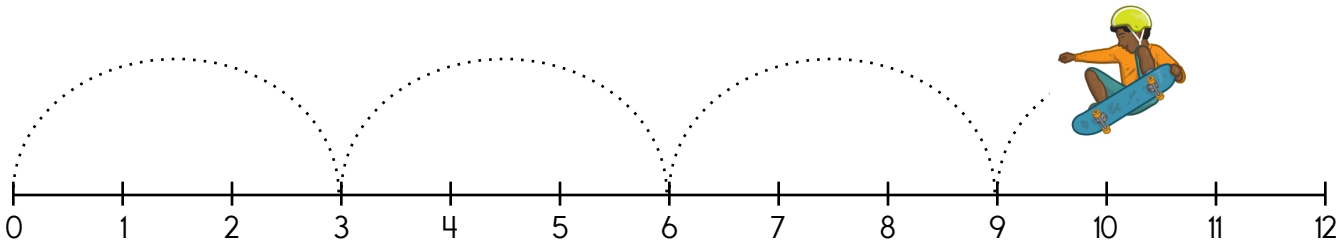

Look at the pattern. The skateboarder will next go to number _____.

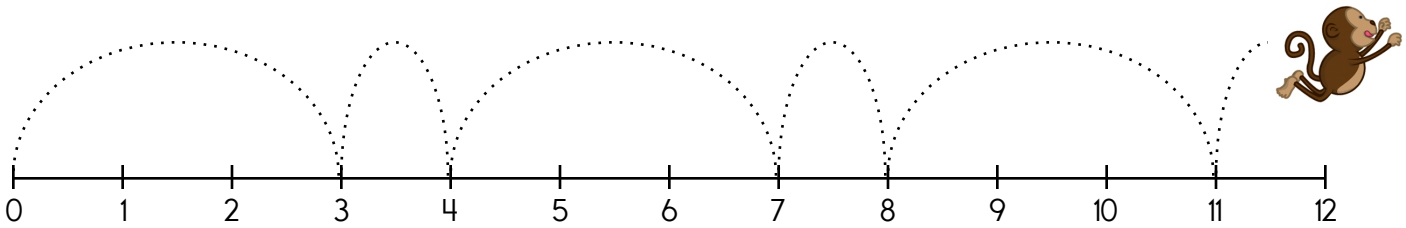

Look at the pattern. The monkey will next go to number _____.

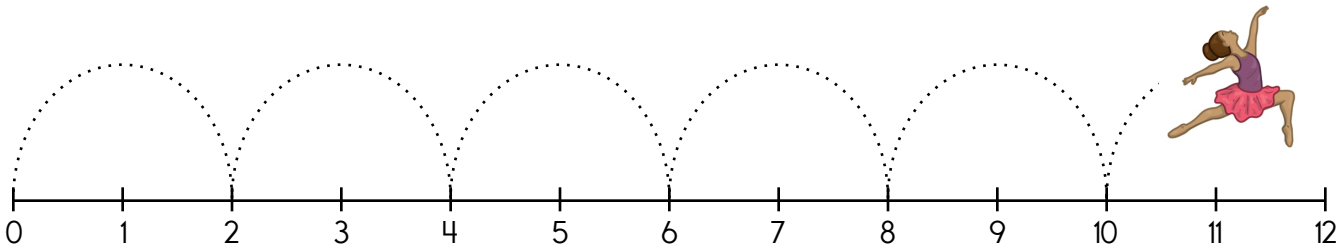

Look at the pattern. The dancer will next go to number _____.

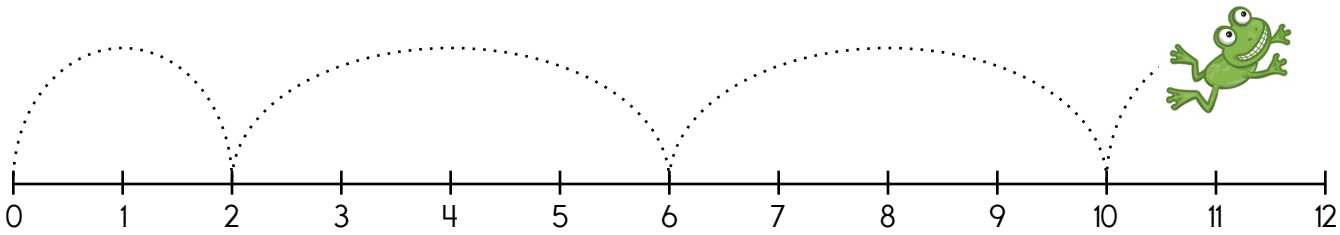

Look at the pattern. The frog will next go to number _____.

900+10+6

Circle the words.

dewthumbkneenestthesecclamlatelyrakehug

latelycooknestbagbestdewgladthiskneerake

Name: _____

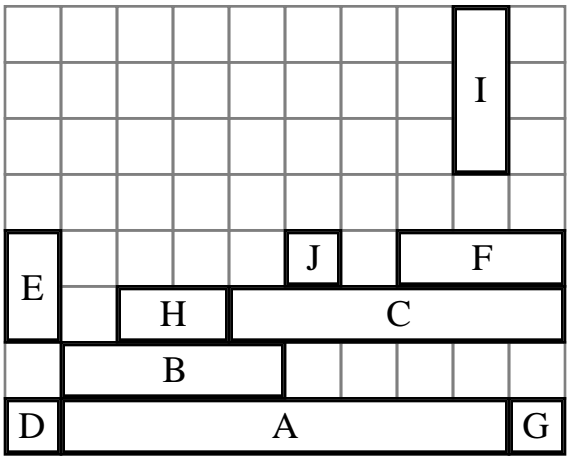

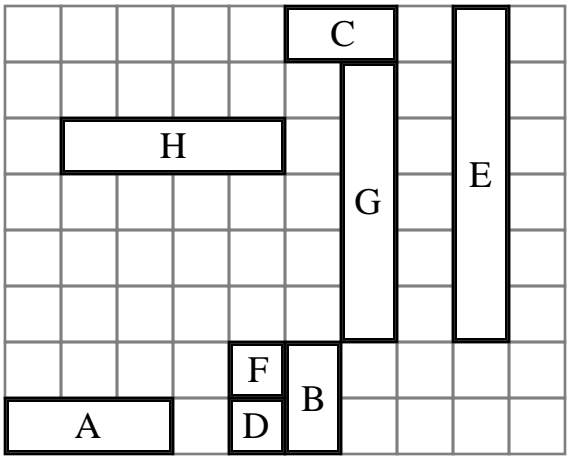

Rectangle B is shorter than rectangle _____

Rectangle A is _____ units long.

Rectangle A is larger than rectangle _____

Rectangle _____ is the longest rectangle.

Rectangle F is _____ units long.

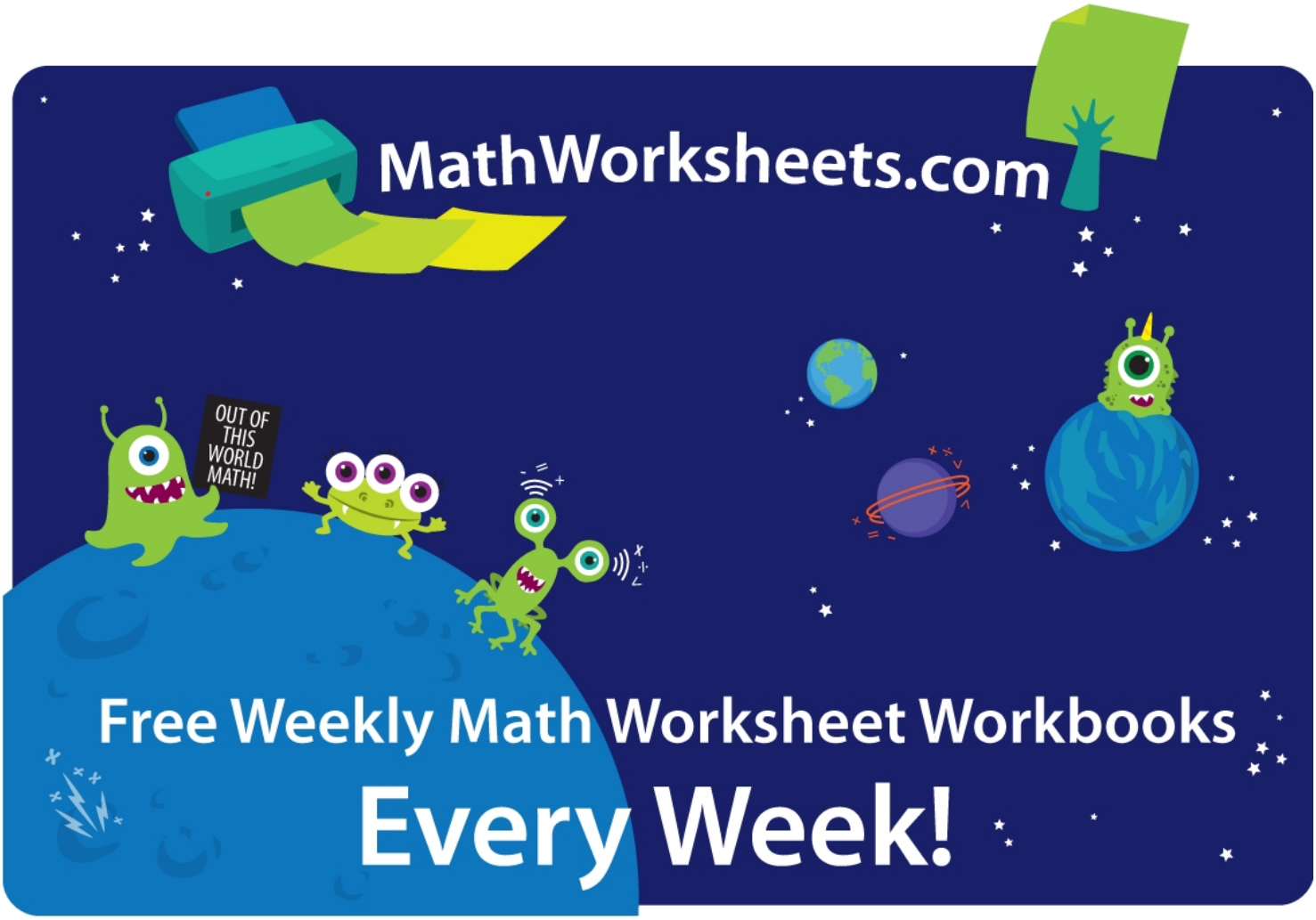

Rectangle B is shorter than rectangle _____

Rectangle C is _____ units long.

Rectangle E is _____ units long.

Rectangle _____ is the longest rectangle.

MathWorksheets.com
OUT OF THIS WORLD MATH!
Free Weekly Math Worksheet Workbooks
Every Week!

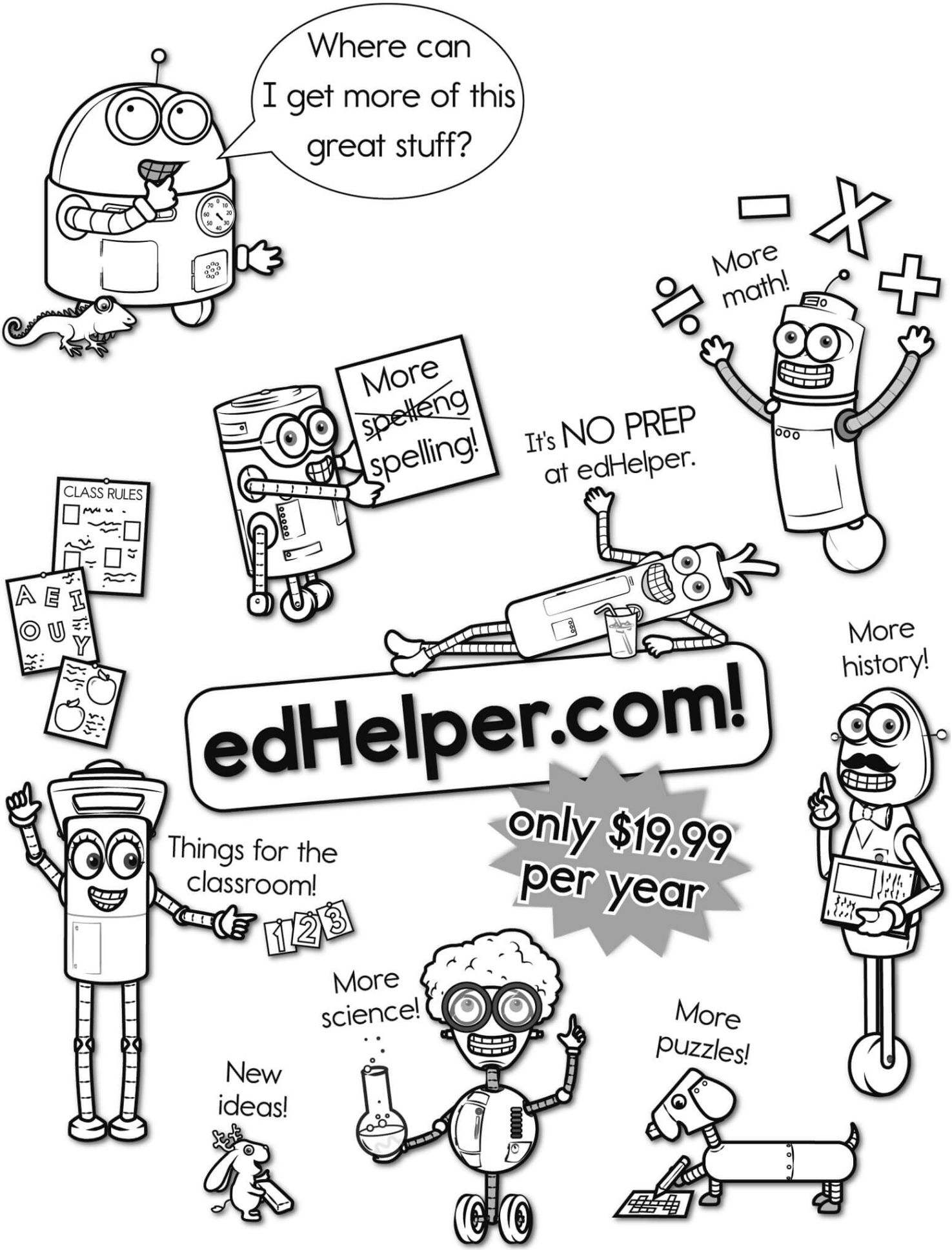
Where can I get more of this great stuff?
More math!
More spelling!
It's NO PREP at edHelper.
CLASS RULES
A E I O U Y
edHelper.com!
only $19.99 per year
More history!
Things for the classroom!
1 2 3
More science!
More puzzles!
New ideas!

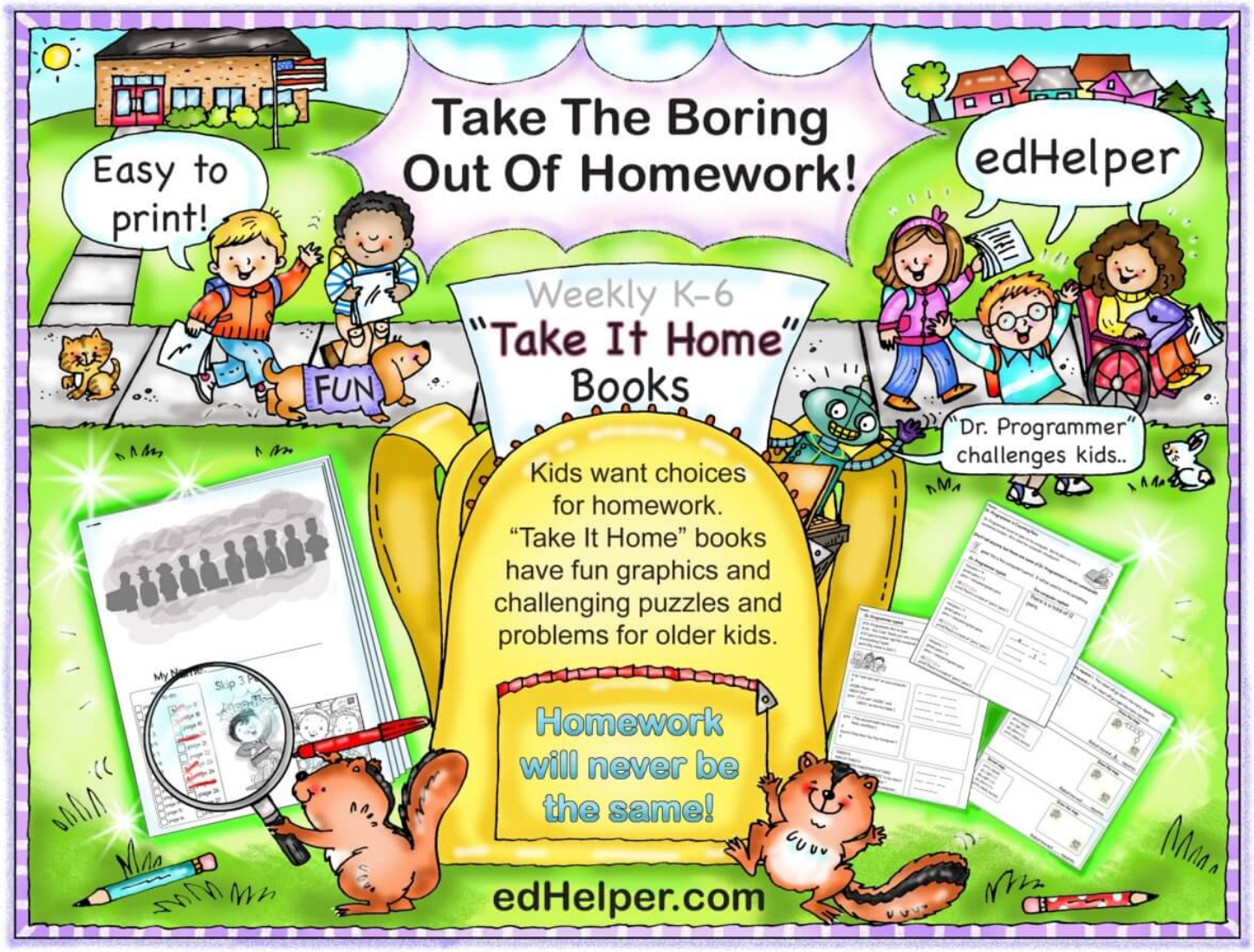
Take The Boring Out Of Homework!
Easy to print!
edHelper
Weekly K-6
"Take It Home" Books
FUN
"Dr. Programmer" challenges kids..
Kids want choices for homework. "Take It Home" books have fun graphics and challenging puzzles and problems for older kids.
Homework will never be the same!
edHelper.com