Unit 1 : Numbers to 10,000

Friendly Notes

Thousands, Hundreds, Tens, and Ones

1.

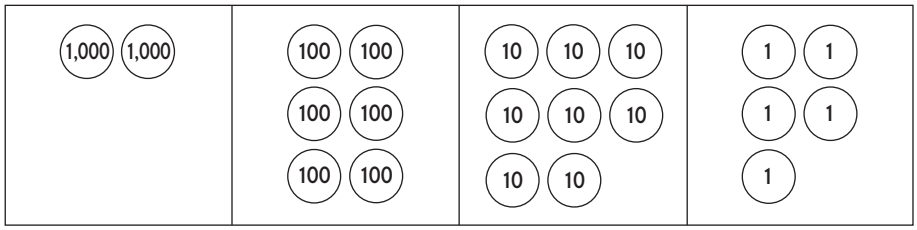

Count the thousands, hundreds, tens, and ones in this chart.

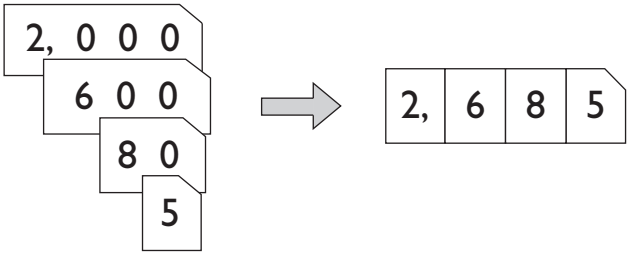

2,000 + 600 + 80 + 5 = 2,685
2,685 is the **standard form** of 2,685.
2,000 + 600 + 80 + 5 is the **expanded form** of 2,685.

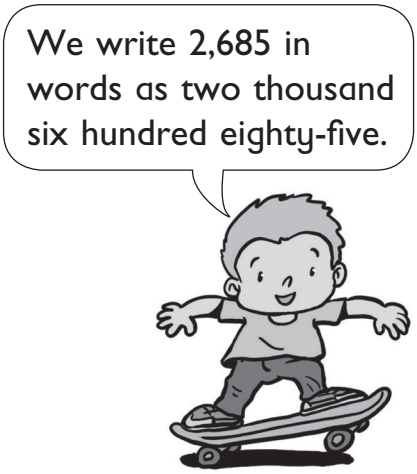

In 2,685:
the digit 2 is in the thousands place.
Its value is 2,000.
the digit 6 is in the hundreds place.
Its value is 600.
the digit 8 is in the tens place.
Its value is 80.
the digit 5 is in the ones place.
Its value is 5.

© 2014 Marshall Cavendish Education Pte Ltd

03_(M)PMCCEdn_EP3_01.indd 1 5/19/14 9:23 PM

2.

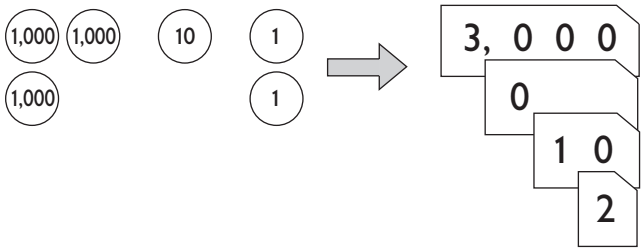

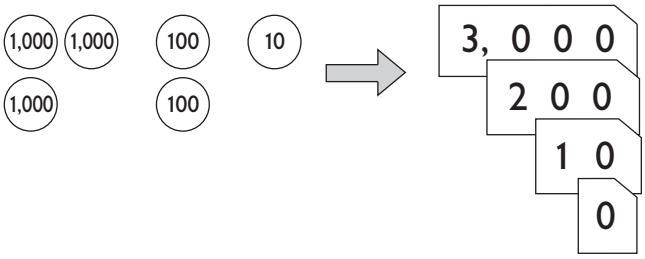

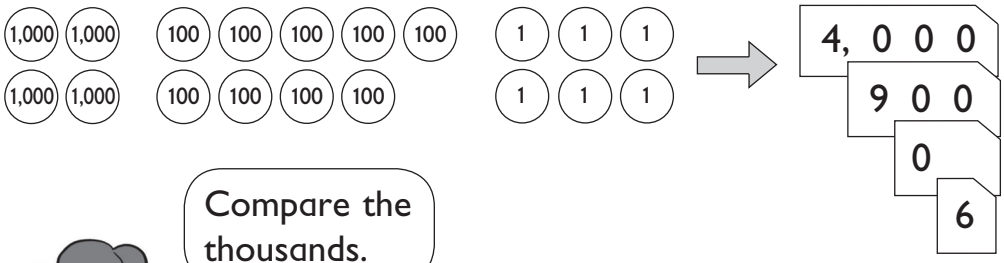

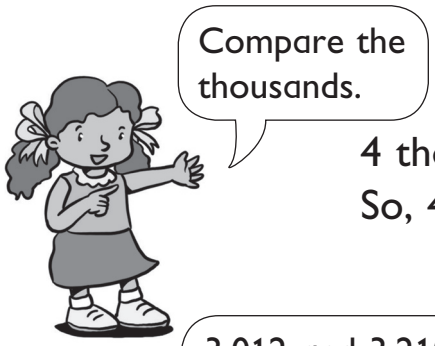

Compare the numbers 3,012, 3,210, and 4,906.
Which is the greatest number?
Which is the smallest number?

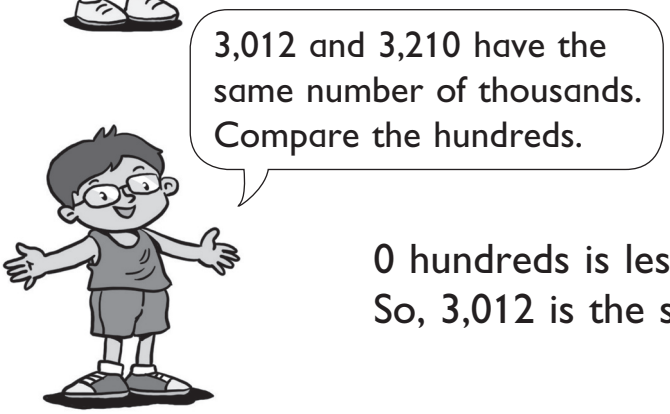

4 thousands is the greatest.
So, 4,906 is the greatest number.

0 hundreds is less than 2 hundreds.
So, 3,012 is the smallest number.

Arranging the numbers in order beginning with the smallest, we have 3,012, 3,210, 4,096.

© 2014 Marshall Cavendish Education Pte Ltd
03_(M)PMCCEdn_EP3_01.indd 2 5/20/14 2:48 PM

Number Patterns

In a number pattern, we first find out how the given numbers are related to one another to find the missing numbers.

1.

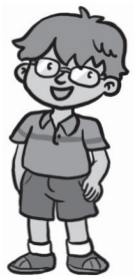

1,20**2**, 1,20**4**, 1,20**6**, _____

We add 2 to get the next number.
So, the missing number is 1,208.

2.

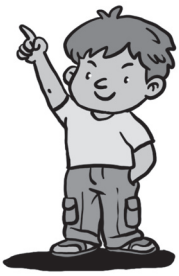

2,**8**94, 2,**7**94, 2,**6**94, _____

We subtract one hundred to get the next number.
So, the missing number is 2,594.

Rounding Numbers

1.

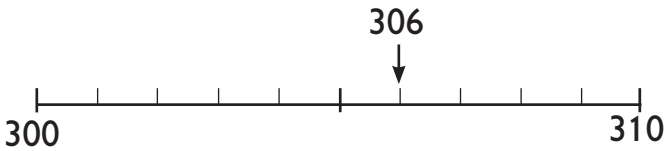

Round 306 to the nearest ten.

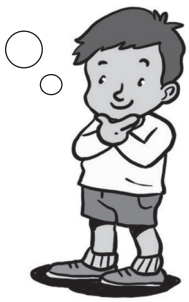

306 is between 300 and 310.
It is nearer to 310 than to 300.
So, the nearest ten is 310.

306 is 310 when rounded to the nearest ten.

© 2014 Marshall Cavendish Education Pte Ltd

03_(M)PMCCEdn_EP3_01.indd 3 5/19/14 9:23 PM

2.

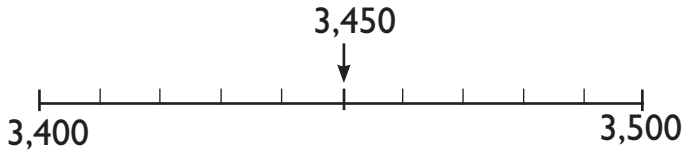

Round 3,450 to the nearest hundred.

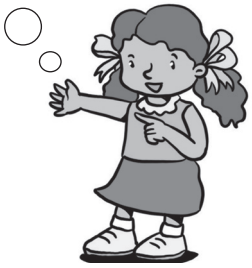

3,450 is halfway between 3,400 and 3,500.
We take 3,500 to be the nearest hundred.

3,450 is 3,500 when rounded to the nearest hundred.

3.

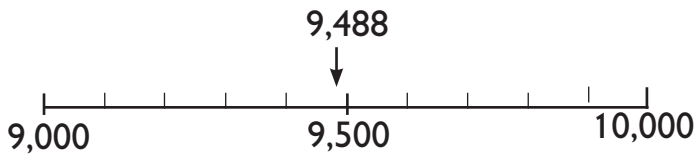

Round 9,488 to the nearest thousand.

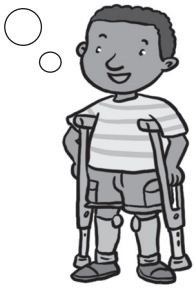

9,488 is less than halfway between 9,000 and 10,000.
It is nearer to 9,000 than to 10,000.
So, the nearest thousand is 9,000.

9,488 is 9,000 when rounded to the nearest thousand.

© 2014 Marshall Cavendish Education Pte Ltd
03_(M)PMCCEdn_EP3_01.indd 4 5/19/14 9:23 PM

Unit 2 : Addition and Subtraction

Friendly Notes

Mental Calculation

We add two numbers to find the **sum**.

1.

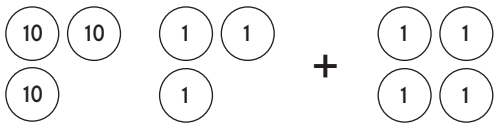

Find the sum of 33 and 4.

33 + 4 = 37

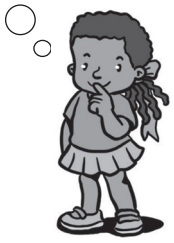

Add the ones first.

33 + 4

30 3

3 + 4 = 7

30 + 7 = 37

2.

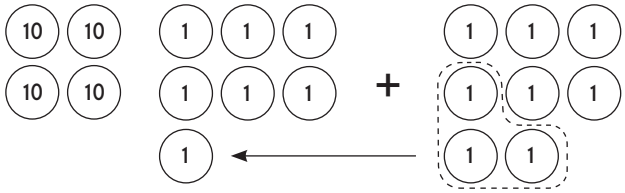

Find the sum of 47 and 8.

47 + 8 = 55

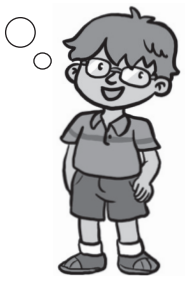

Make a 10 first.

47 + 8

3 5

47 + 3 = 50

50 + 5 = 55

© 2014 Marshall Cavendish Education Pte Ltd

04_(M)PMCCEdn_EP3_02.indd 15 5/17/14 1:03 AM

3. Find the sum of 36 and 26.

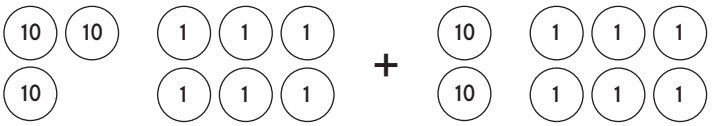

36 $\xrightarrow{+\ 20}$ 56 $\xrightarrow{+\ 6}$ 62

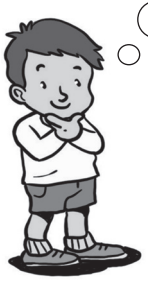

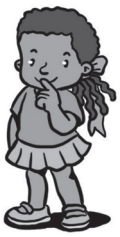

36 + 26

20 6

Add 20 to 36 first.

56 + 6

4 2

56 + 4 = 60
60 + 2 = 62

36 + 26 = 62

4.

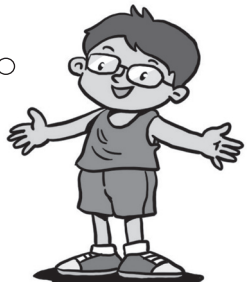

Add 47 and 15.

47 + 15

3 12

47 + 3 = 50
50 + 12 = 62

47 + 15 = 62

5.

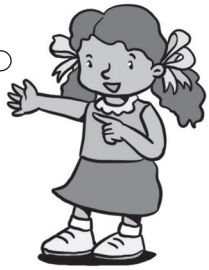

Add 35 and 59.

59 is one less than 60.

35 $\xrightarrow{+\ 60}$ 95 $\xrightarrow{-\ 1}$ 94

35 + 59 = 94

© 2014 Marshall Cavendish Education Pte Ltd

04_(M)PMCCEdn_EP3_02.indd 16 5/17/14 1:03 AM

We subtract the smaller number from the greater number to find the **difference**.

6.

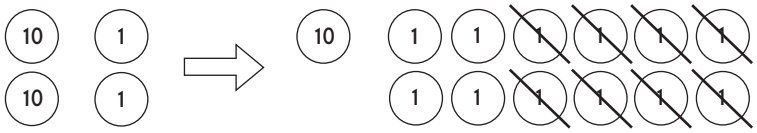

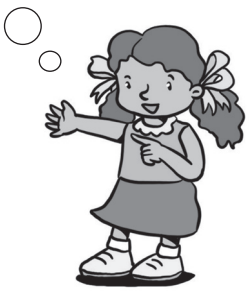

Find the difference between 22 and 8.

22 – 8

12 10

10 – 8 = 2
12 + 2 = 14

22 – 8 = 14

7.

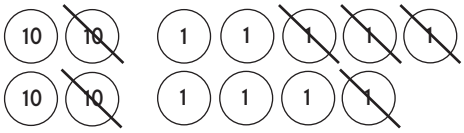

Find the difference between 49 and 24.

49 – 24

20 4

Subtract 20 from 49 first.

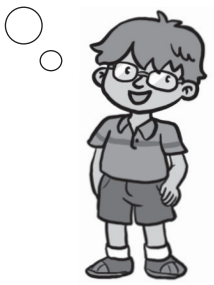

49 $\xrightarrow{-\ 20}$ 29 $\xrightarrow{-\ 4}$ 25

49 – 24 = 25

8.

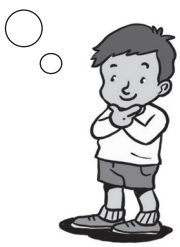

Subtract 19 from 75.

19 is one less than 20.

75 $\xrightarrow{-\ 20}$ 55 $\xrightarrow{+\ 1}$ 56

75 – 19 = 56

© 2014 Marshall Cavendish Education Pte Ltd

04_(M)PMCCEdn_EP3_02.indd 17 5/17/14 1:03 AM

Sum and Difference

To add two 3-digit numbers, we add the ones first, followed by the tens, and then the hundreds.

1. Find the sum of 362 and 259.

Add the ones.

$$\begin{array}{r} {}^{1} \\ 3\,6\,2 \\ +\;\;2\,5\,9 \\ \hline 1 \end{array}$$

Add the tens.

$$\begin{array}{r} {}^{1}\,{}^{1} \\ 3\,6\,2 \\ +\;\;2\,5\,9 \\ \hline 2\,1 \end{array}$$

Add the hundreds.

$$\begin{array}{r} {}^{1}\,{}^{1} \\ 3\,6\,2 \\ +\;\;2\,5\,9 \\ \hline 6\,2\,1 \end{array}$$

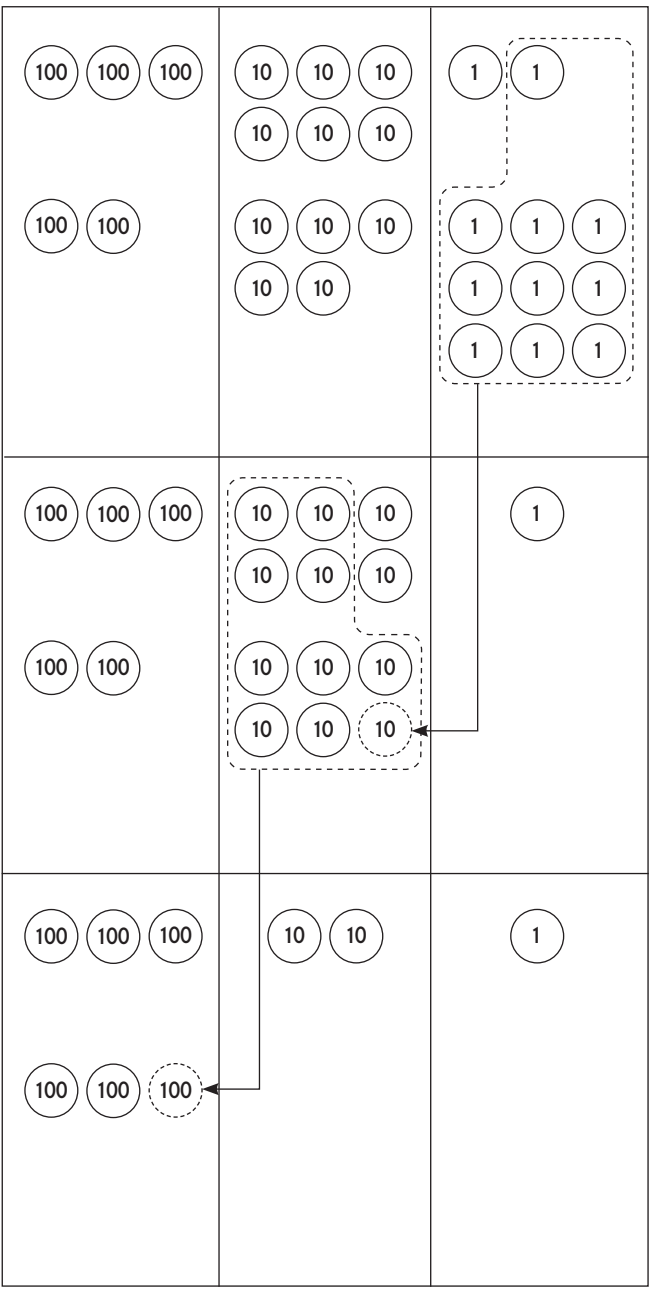

10 ones make 1 ten.

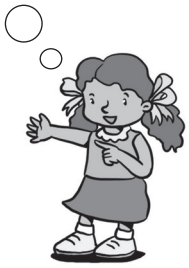

10 tens make 1 hundred.

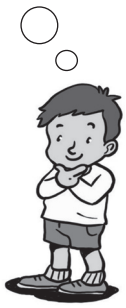

© 2014 Marshall Cavendish Education Pte Ltd

04_(M)PMCCEdn_EP3_02.indd 18 5/17/14 1:03 AM

To find the difference between two 3-digit numbers, we subtract the ones first, followed by the tens, and then the hundreds.

2. Find the difference between 362 and 259.

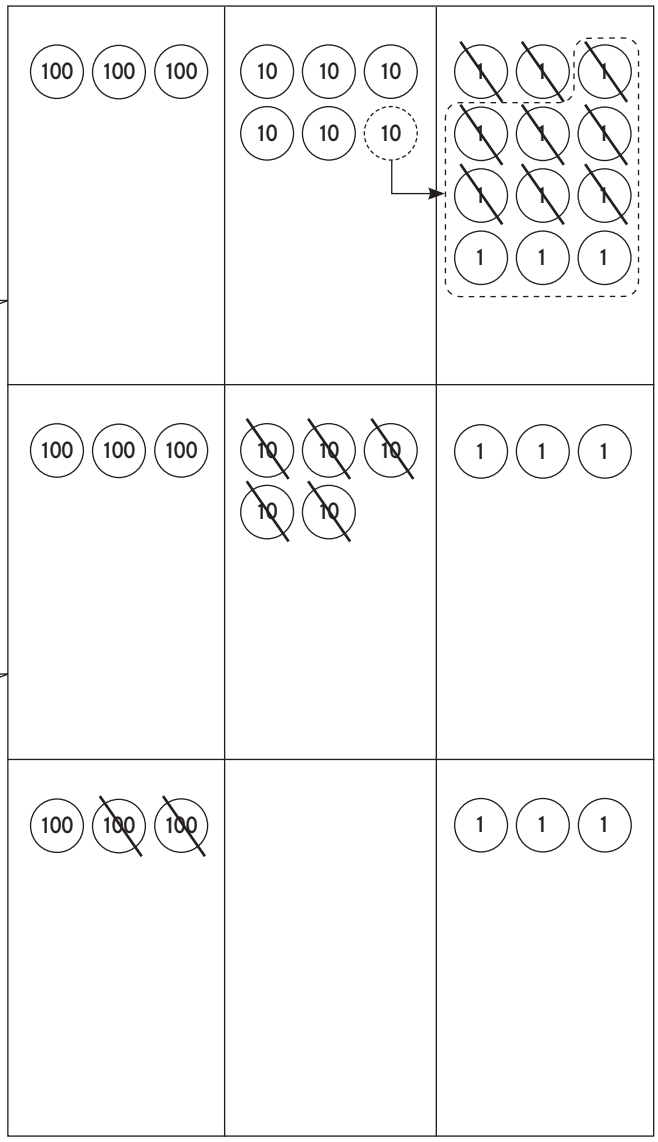

Subtract the ones.

$$\begin{array}{r} 3\,\overset{5}{\cancel{6}}\,\overset{12}{\cancel{2}} \\ -\ 2\,5\,9 \\ \hline \mathbf{3} \end{array}$$

Subtract the tens.

$$\begin{array}{r} 3\,\overset{5}{\cancel{6}}\,\overset{12}{\cancel{2}} \\ -\ 2\,5\,9 \\ \hline \mathbf{0}\,3 \end{array}$$

Subtract the hundreds.

$$\begin{array}{r} 3\,\overset{5}{\cancel{6}}\,\overset{12}{\cancel{2}} \\ -\ 2\,5\,9 \\ \hline \mathbf{1}\,0\,3 \end{array}$$

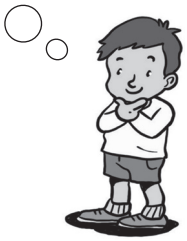

We can check our answers with addition.

$$\begin{array}{r} \overset{1}{}\,5\,9 \\ +\ 1\,0\,3 \\ \hline 3\,6\,2 \\ \hline \end{array}$$

© 2014 Marshall Cavendish Education Pte Ltd

04_(M)PMCCEdn_EP3_02.indd 19 5/17/14 1:03 AM

Adding Ones, Tens, Hundreds, and Thousands

To find the sum of two 4-digit numbers:
Step 1: Add the ones.
Step 2: Add the tens.
Step 3: Add the hundreds.
Step 4: Add the thousands.

Change 10 ones for 1 ten,
10 tens for 1 hundred, or
10 hundreds for 1 thousand,
when we have more than 10 ones, 10 tens, or 10 hundreds to add.

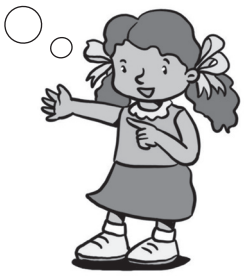

Find the sum of 3,098 and 2,386.

Estimate the value by rounding each number to the nearest thousand and the adding.
3,098 is about 3,000.
2,386 is about 2,000.
3,000 + 2,000 = 5,000
The answer should be around 5,000.

Add the ones.

$$\begin{array}{r} {\scriptstyle 1} \\ 3,098 \\ +\ 2,386 \\ \hline \mathbf{4} \end{array}$$

Change 10 ones for 1 ten.

Add the tens.

$$\begin{array}{r} {\scriptstyle 1\ 1} \\ 3,098 \\ +\ 2,386 \\ \hline \mathbf{8}\,4 \end{array}$$

Change 10 tens for 1 hundred.

Add the hundreds.

$$\begin{array}{r} {\scriptstyle 1\ 1} \\ 3,098 \\ +\ 2,386 \\ \hline \mathbf{4}\,8\,4 \end{array}$$

Add the thousands.

$$\begin{array}{r} {\scriptstyle 1\ 1} \\ 3,098 \\ +\ 2,386 \\ \hline \mathbf{5},4\,8\,4 \end{array}$$

5,484 is close to the estimated answer of 5,000.
So, the answer is reasonable.

© 2014 Marshall Cavendish Education Pte Ltd
04_(M)PMCCEdn_EP3_02.indd 20 5/17/14 1:03 AM

Subtracting Ones, Tens, Hundreds, and Thousands

To find the difference between two 4-digit numbers:
Step 1: Subtract the ones.
Step 2: Subtract the tens.
Step 3: Subtract the hundreds.
Step 4: Subtract the thousands.

Change 1 ten for 10 ones,
1 hundred for 10 tens, or
1 thousand for 10 hundreds,
when we do not have enough ones, tens, or hundreds to take away from.

Find the difference between 4,098 and 1,795.

Subtract the ones.

$$\begin{array}{r} 4,098 \\ -\ 1,795 \\ \hline \mathbf{3} \end{array}$$

Subtract the tens.

$$\begin{array}{r} 4,098 \\ -\ 1,795 \\ \hline \mathbf{0}\,3 \end{array}$$

Subtract the hundreds.

$$\begin{array}{r} \overset{3}{\cancel{4}},\overset{10}{\cancel{0}}98 \\ -\ 1,795 \\ \hline \mathbf{3}\,0\,3 \end{array}$$

Change 1 thousand for 10 hundreds.

Subtract the thousands.

$$\begin{array}{r} \overset{3}{\cancel{4}},\overset{10}{\cancel{0}}98 \\ -\ 1,795 \\ \hline \mathbf{2,}\,3\,0\,3 \end{array}$$

© 2014 Marshall Cavendish Education Pte Ltd

04_(M)PMCCEdn_EP3_02.indd 21 5/17/14 1:03 AM

Two-step Word Problems

Models can help us solve addition and subtraction word problems more easily.

There are 472 animals at Zoo B.
There are 97 fewer animals at Zoo A than Zoo B.
How many animals are there altogether?

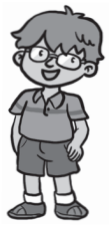

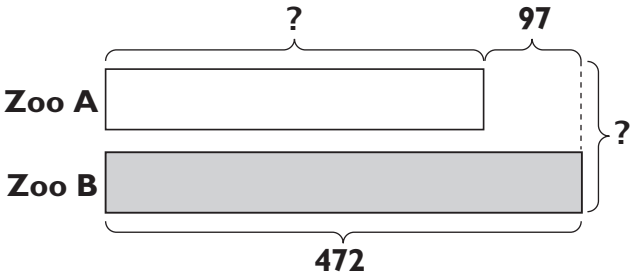

We draw a model to solve the word problem.

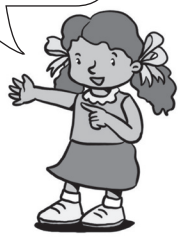

Step 1:
Find the number of animals in Zoo A.

472 – 97 = 375

There are 375 animals in Zoo A.

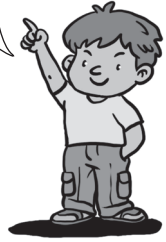

Step 2:
Find the total number of animals.

375 + 472 = 847

There are 847 animals altogether.

© 2014 Marshall Cavendish Education Pte Ltd
04_(M)PMCCEdn_EP3_02.indd 22 5/17/14 1:03 AM

Unit 3 : Multiplication and Division

Friendly Notes

Word Problems

Models can also help us solve multiplication and division word problems.

1.

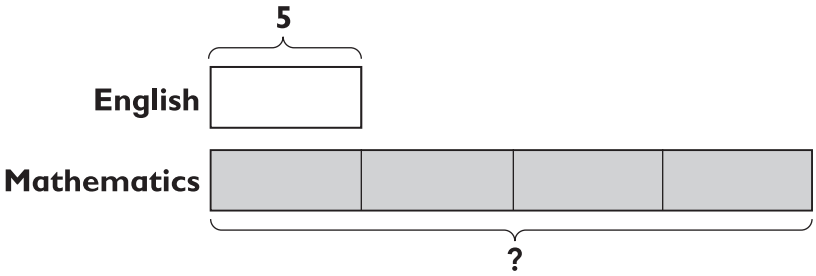

There are 5 English books.
   There are 4 times as many mathematics books as English books.
   How many mathematics books are there?

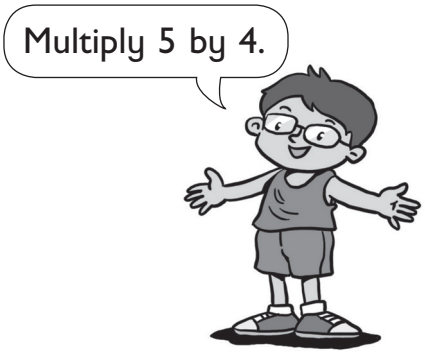

$5 \times 4 = 20$

There are 20 Mathematics books.

© 2014 Marshall Cavendish Education Pte Ltd

05_(M)PMCCEdn_EP3_03.indd 43 5/19/14 9:25 PM

2.

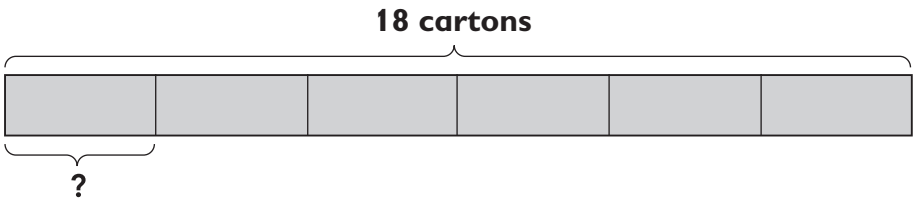

Mrs. Simpson bought 18 cartons of milk.
She gave the milk equally to 6 children.
How many cartons of milk did each child get?

$18 \div 6 = 3$

Each child got 3 cartons of milk.

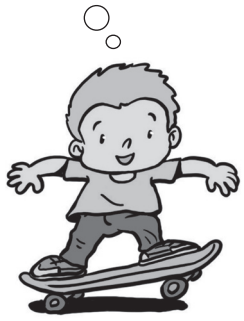

6 units = 18 cartons
1 unit = 18 ÷ 6

3.

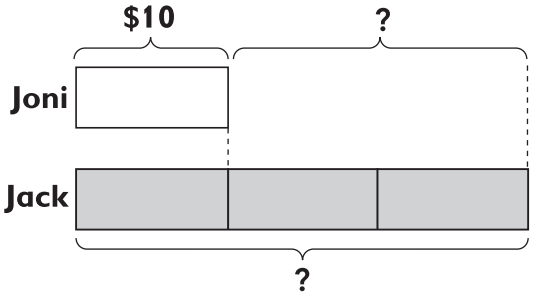

Joni has $10.

Jack has 3 times as much as Joni.

How much less money does Joni have than Jack?

$10 \times 3 = 30$

Jack has $30.

$30 - 10 = 20$

Joni has $20 less than Jack.

© 2014 Marshall Cavendish Education Pte Ltd
05_(M)PMCCEdn_EP3_03.indd 44 5/19/14 9:25 PM

Multiplying Ones, Tens, and Hundreds

To find the **product** of two numbers, we multiply them.

1. (a) Multiply 6 by 3.

$6 \times 3 = 18$

6 ones × 3 = 18 ones

(b) Multiply 60 by 3.

$60 \times 3 = 180$

6 tens × 3 = 18 tens

(c) Multiply 600 by 3.

$600 \times 3 = 1{,}800$

6 hundreds × 3 = 18 hundreds

To multiply a 2-digit number by a 1-digit number:
Step 1: Multiply the ones by the 1-digit number.
Step 2: Multiply the tens by the 1-digit number.

2. Find the product of 35 and 4.

Multiply the ones by 4.

$$\begin{array}{r} {}^{2}3\,5 \\ \times \quad 4 \\ \hline \mathbf{0} \end{array}$$

Multiply the tens by 4.

$$\begin{array}{r} {}^{2}3\,5 \\ \times \quad 4 \\ \hline \mathbf{1\,4}\,0 \end{array}$$

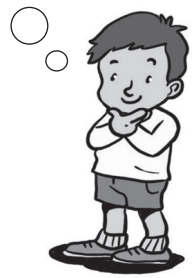

3 0 × 4
5

30 × 4 = 120
5 × 4 = 20
35 × 4 = 120 + 20

$35 \times 4 = 140$

The **product** of 35 and 4 is 140.

© 2014 Marshall Cavendish Education Pte Ltd

05_(M)PMCCEdn_EP3_03.indd 45 5/19/14 9:25 PM

To multiply a 3-digit number by a 1-digit number:
Step 1: Multiply the ones by the 1-digit number.
Step 2: Multiply the tens by the 1-digit number.
Step 3: Multiply the hundreds by the 1-digit number.

3. Multiply 248 by 2.

Multiply the ones by 2.

$$\begin{array}{r} 248 \\ \times \quad 2 \\ \hline \mathbf{6} \end{array}$$

Multiply the tens by 2.

$$\begin{array}{r} 248 \\ \times \quad 2 \\ \hline \mathbf{9}\,6 \end{array}$$

Multiply the hundreds by 2.

$$\begin{array}{r} 248 \\ \times \quad 2 \\ \hline \mathbf{4}\,9\,6 \end{array}$$

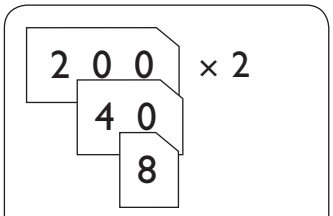

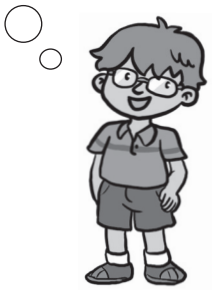

200 × 2 = 400
40 × 2 = 80
8 × 2 = 16
248 × 2
= 400 + 80 + 16

248 × 2 = 496

© 2014 Marshall Cavendish Education Pte Ltd
05_(M)PMCCEdn_EP3_03.indd 46 5/19/14 9:25 PM

We can check if our answer is reasonable by estimating the product of the numbers.

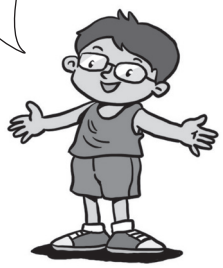

4. Estimate the product of 513 and 3.

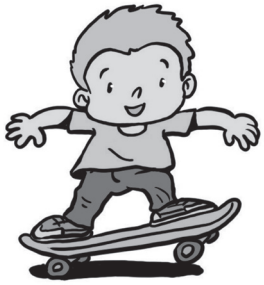

513 is 500 rounded to the nearest hundred.

$500 \times 3 = 1{,}500$

The product of 513 and 3 is about 1,500.

Quotient and Remainder

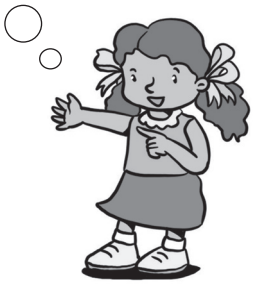

When a number cannot be divided by another number exactly, there is a **remainder**.

$18 \div 7 = 2$ remainder 4

When 18 is divided by 7, the quotient is 2 and the remainder is 4.

$2 \times 7 = 14$
$14 + 4 = 18$

© 2014 Marshall Cavendish Education Pte Ltd

05_(M)PMCCEdn_EP3_03.indd 47 5/19/14 9:25 PM

Unit 4 : Multiplying and Dividing by 6, 7, 8, and 9

Friendly Notes

Multiplying and Dividing by 6

Remembering the multiplication table of 6 shown below helps us to multiply and divide by 6 easily.

$1 \times 6 = \mathbf{6}$ $6 \div 6 = 1$	
$2 \times 6 = \mathbf{12}$ $12 \div 6 = 2$	
$3 \times 6 = \mathbf{18}$ $18 \div 6 = 3$	
$4 \times 6 = \mathbf{24}$ $24 \div 6 = 4$	
$5 \times 6 = \mathbf{30}$ $30 \div 6 = 5$	
$6 \times 6 = \mathbf{36}$ $36 \div 6 = 6$	
$7 \times 6 = \mathbf{42}$ $42 \div 6 = 7$	
$8 \times 6 = \mathbf{48}$ $48 \div 6 = 8$	
$9 \times 6 = \mathbf{54}$ $54 \div 6 = 9$	
$10 \times 6 = \mathbf{60}$ $60 \div 6 = 10$	

© 2014 Marshall Cavendish Education Pte Ltd

06_(M)PMCCEdn_EP3_04.indd 65 5/17/14 1:22 AM

1. Multiply 532 by 6.

	Multiply the ones by 6.	**Multiply the tens by 6.**	**Multiply the hundreds by 6.**
$\begin{array}{r} 5\ 3\ 2 \\ \times\quad 6 \\ \hline \end{array}$	$\begin{array}{r} 5\ \overset{1}{3}\ 2 \\ \times\quad 6 \\ \hline \mathbf{2} \end{array}$	$\begin{array}{r} \overset{1}{5}\ \overset{1}{3}\ 2 \\ \times\quad 6 \\ \hline \mathbf{9}\ 2 \end{array}$	$\begin{array}{r} \overset{1}{5}\ \overset{1}{3}\ 2 \\ \times\quad 6 \\ \hline \mathbf{3,1}\ 9\ 2 \end{array}$

When 532 is multiplied by 6, the product is 3,192.

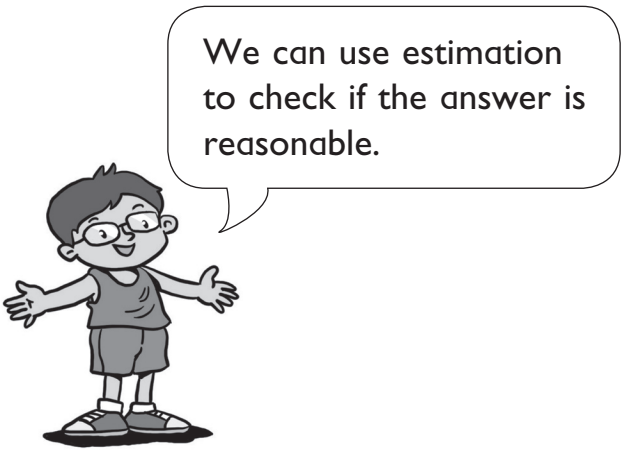

532 is 500 rounded to the nearest hundred.

500 × 6 = 3,000

3,192 is close to 3,000.

So, the answer is reasonable.

© 2014 Marshall Cavendish Education Pte Ltd

06_(M)PMCCEdn_EP3_04.indd 66 5/17/14 1:22 AM

Multiplying and Dividing by 7

Remembering the multiplication table of 7 shown below helps us to multiply and divide by 7 easily.

$1 \times 7 = \mathbf{7}$ $7 \div 7 = 1$	
$2 \times 7 = \mathbf{14}$ $14 \div 7 = 2$	
$3 \times 7 = \mathbf{21}$ $21 \div 7 = 3$	
$4 \times 7 = \mathbf{28}$ $28 \div 7 = 4$	
$5 \times 7 = \mathbf{35}$ $35 \div 7 = 5$	
$6 \times 7 = \mathbf{42}$ $42 \div 7 = 6$	
$7 \times 7 = \mathbf{49}$ $49 \div 7 = 7$	
$8 \times 7 = \mathbf{56}$ $56 \div 7 = 8$	
$9 \times 7 = \mathbf{63}$ $63 \div 7 = 9$	
$10 \times 7 = \mathbf{70}$ $70 \div 7 = 10$	

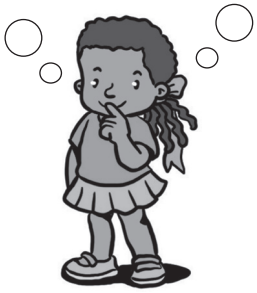

$10 \times 7 = 70$
$9 \times 7 = 70 - 7$

$10 \times 7 = 70$
$2 \times 7 = 14$
$8 \times 7 = 70 - 14$

© 2014 Marshall Cavendish Education Pte Ltd

06_(M)PMCCEdn_EP3_04.indd 68 5/17/14 1:22 AM

Multiplying and Dividing by 8

Remembering the multiplication table of 8 shown below helps us to multiply and divide by 8 easily.

$1 \times 8 = \mathbf{8}$ $8 \div 8 = 1$	
$2 \times 8 = \mathbf{16}$ $16 \div 8 = 2$	
$3 \times 8 = \mathbf{24}$ $24 \div 8 = 3$	
$4 \times 8 = \mathbf{32}$ $32 \div 8 = 4$	
$5 \times 8 = \mathbf{40}$ $40 \div 8 = 5$	
$6 \times 8 = \mathbf{48}$ $48 \div 8 = 6$	
$7 \times 8 = \mathbf{56}$ $56 \div 8 = 7$	
$8 \times 8 = \mathbf{64}$ $64 \div 8 = 8$	
$9 \times 8 = \mathbf{72}$ $72 \div 8 = 9$	
$10 \times 8 = \mathbf{80}$ $80 \div 8 = 10$	

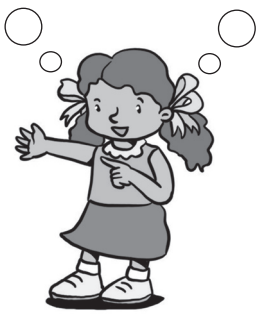

$10 \times 8 = 80$
$9 \times 8 = 80 - 8$

$5 \times 8 = 40$
$6 \times 8 = 40 + 8$

© 2014 Marshall Cavendish Education Pte Ltd

06_(M)PMCCEdn_EP3_04.indd 70 5/17/14 1:22 AM

Multiplying and Dividing by 9

Remembering the multiplication table of 9 shown below helps us to multiply and divide by 9 easily.

$1 \times 9 = \mathbf{9}$ $9 \div 9 = 1$	
$2 \times 9 = \mathbf{18}$ $18 \div 9 = 2$	
$3 \times 9 = \mathbf{27}$ $27 \div 9 = 3$	
$4 \times 9 = \mathbf{36}$ $36 \div 9 = 4$	
$5 \times 9 = \mathbf{45}$ $45 \div 9 = 5$	
$6 \times 9 = \mathbf{54}$ $54 \div 9 = 6$	
$7 \times 9 = \mathbf{63}$ $63 \div 9 = 7$	
$8 \times 9 = \mathbf{72}$ $72 \div 9 = 8$	
$9 \times 9 = \mathbf{81}$ $81 \div 9 = 9$	
$10 \times 9 = \mathbf{90}$ $90 \div 9 = 10$	

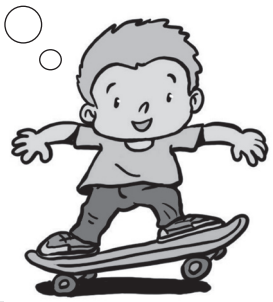

If the sum of the digits in a number is 9, the number can be divided by 9 exactly.
$243 \div 9 = 27$
$2 + 4 + 3 = 9$

© 2014 Marshall Cavendish Education Pte Ltd

06_(M)PMCCEdn_EP3_04.indd 72 5/17/14 1:22 AM

Unit 5 : Length

Friendly Notes

Meters and Centimeters

The meter (m) and centimeter (cm) are units of length.

1 m = 100 cm

1.

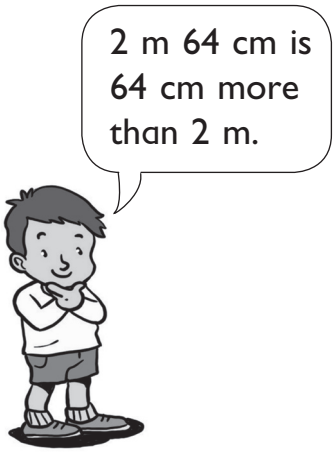

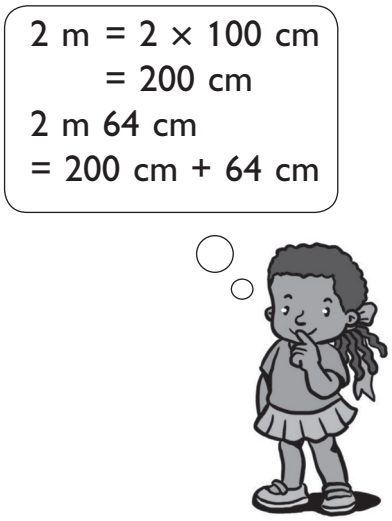

Write 2 m 64 cm in cm.

2 m 64 cm = 264 cm

2.

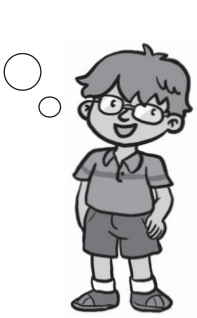

Write 839 cm in m and cm.

839 cm = 8 m 39 cm

© 2014 Marshall Cavendish Education Pte Ltd

07_(M)PMCCEdn_EP3_05.indd 93 5/19/14 3:46 PM

3.

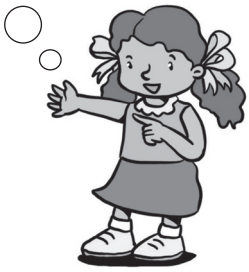

Find the sum of 2 m 35 cm and 60 cm.

2 m 35 cm + 60 cm

95 cm

2 m 35 cm + 60 cm = 2 m 95 cm

4.

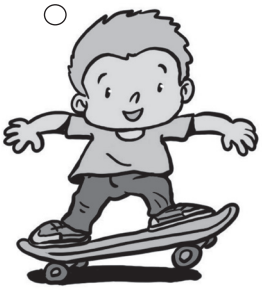

Find the difference between 3 m 18 cm and 1 m 30 cm.

3 m 18 cm = 318 cm
1 m 30 cm = 130 cm

318 cm – 130 cm = 188 cm
= 1 m 88 cm

$$\begin{array}{r} 318 \\ -\ 130 \\ \hline 188 \end{array}$$

© 2014 Marshall Cavendish Education Pte Ltd

07_(M)PMCCEdn_EP3_05.indd 94 5/19/14 3:46 PM

Kilometers

The kilometer (km) is another unit of length.

We use the kilometer to measure long distances such as the length of a road or the distance we travel from one place to another.

1 km = 1,000 m

1.

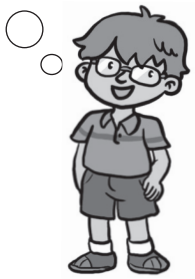

Write 4 km 208 m in m.

4 km = 4,000 m
4 km 208 m
= 4,000 m + 208 m

4 km 208 m = 4,208 m

2.

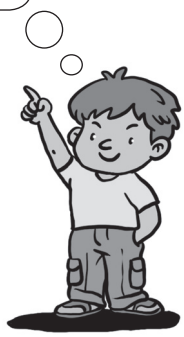

Write 7,090 m in km and m.

7,090 m = 7,000 m + 90 m
7 km = 7,000 m

7,090 m = 7 km 90 m

© 2014 Marshall Cavendish Education Pte Ltd

07_(M)PMCCEdn_EP3_05.indd 95 5/19/14 3:46 PM

3.

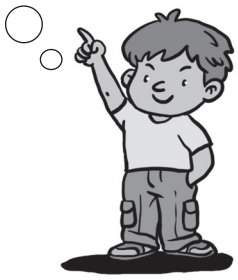

Find the sum of 1 km 206 m and 1 km 590 m.

1 km 206 m $\xrightarrow{+\ 1\ \text{km}}$ 2 km 206 m $\xrightarrow{+\ 590\ \text{m}}$ 2 km 796 m

1 km 206 m + 1 km 590 m = 2 km 796 m

4.

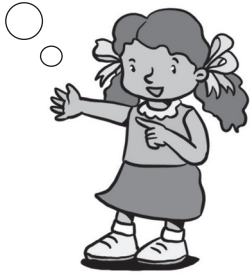

Find the difference between 2 km and 1 km 207 m.

2 km – 1 km = 1 km
= 1,000 m
1,000 m – 207 m = 793 m

2 km – 1 km 207 m = 793 m

© 2014 Marshall Cavendish Education Pte Ltd

07_(M)PMCCEdn_EP3_05.indd 96 5/19/14 3:46 PM

Yards, Feet, and Inches

The yard (yd), foot (ft), and inch (in.) are other units of length.

1 yd is shorter than a meter.

1 yd = 3 ft
1 ft = 12 in.

1.

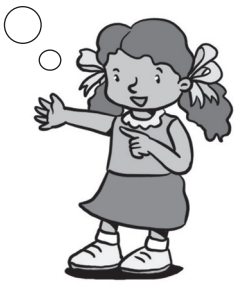

Write 12 yd in feet.

1 yd = 3 ft

12 yd = 12 × 3 ft
= 36 ft

12 yd = 36 ft

2.

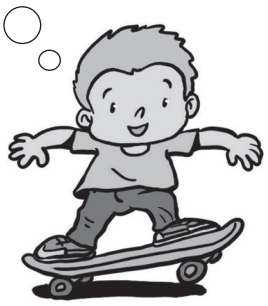

Write 15 yd 4 ft in feet.

1 yd = 3 ft

15 yd = 15 × 3 ft
= 45 ft
15 yd 4 ft = 45 ft + 4 ft

15 yd 4 ft = 49 ft

3.

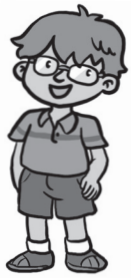

Write 134 ft in yards.

134 ft

132 ft 2 ft

44 yd

134 ft = 44 yd 2 ft

© 2014 Marshall Cavendish Education Pte Ltd

07_(M)PMCCEdn_EP3_05.indd 97 5/19/14 3:46 PM

4.

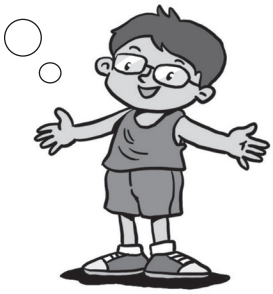

Write 2 ft 8 in. in inches.

1 ft = 12 in.

2 ft = 2 × 12 in.
2 ft 8 in. = 24 + 8 in.
= 32 in.

2 ft 8 in. = 32 in.

5.

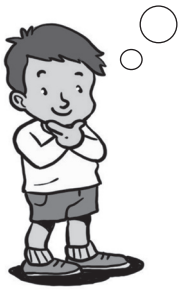

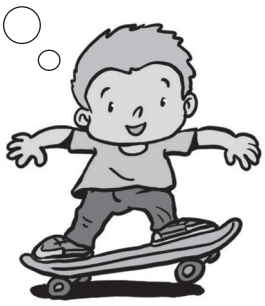

Find the value of 2 yd 4 ft + 3 yd 5 ft in yards.

2 yd 4 ft $\xrightarrow{+\ 3\ \text{yd}}$ 5 yd 4 ft $\xrightarrow{+\ 5\ \text{ft}}$ 5 yd 9 ft

2 yd 4 ft + 3 yd 5 ft = 5 yd 9 ft
= 8 yd

1 yd = 3 ft
3 yd = 9 ft

6.

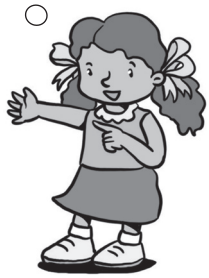

Find the value of 2 ft – 9 in. in inches.

2 ft = 2 × 12 in.
= 24 in.

2 ft – 9 in. = 24 in. – 9 in.
= 15 in.

© 2014 Marshall Cavendish Education Pte Ltd

07_(M)PMCCEdn_EP3_05.indd 98 5/19/14 3:46 PM

7.

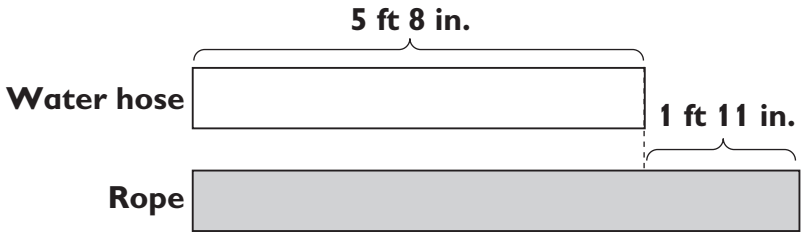

A water hose is 5 ft 8 in. long.
A rope is 1 ft 11 in. longer than the water hose.
(a)

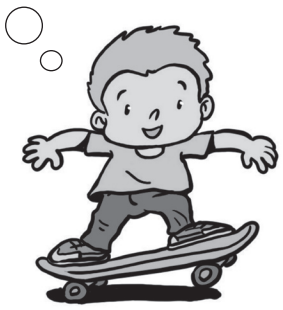

Find the length of the rope.
(b)

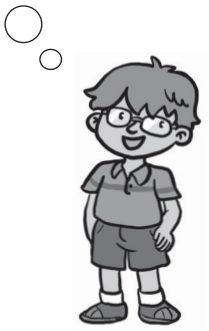

Find the total length of the water hose and the rope.

(a) 5 ft 8 in. $\xrightarrow{+\ 1\ \text{ft}}$ 6 ft 8 in. $\xrightarrow{+\ 11\ \text{in.}}$ 7 ft 7 in.

5 ft 8 in. + 1 ft 11 in. = 7 ft 7 in.

The length of the rope is 7 ft 7 in.

(b) 5 ft 8 in. $\xrightarrow{+\ 7\ \text{ft}}$ 12 ft 8 in. $\xrightarrow{+\ 7\ \text{in.}}$ 13 ft 3 in.

5 ft 8 in. + 7 ft 7 in. = 13 ft 3 in.

The total length of the water hose and the rope is 13 ft 3 in.

© 2014 Marshall Cavendish Education Pte Ltd

07_(M)PMCCEdn_EP3_05.indd 99 5/19/14 3:46 PM

Miles

The mile (mi) is another unit of length.
One mile is longer than 1 km.
We measure long distances in miles.

1 mile = 5,280 ft

1.

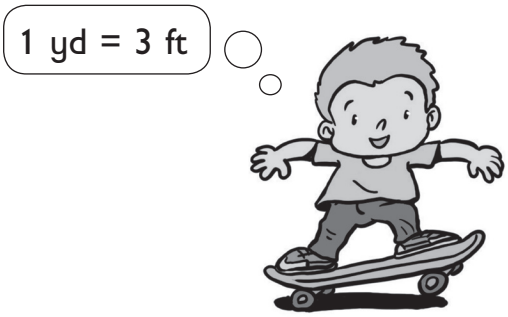

Write 1 mile in yd.

1 mile = 5,280 ft
= 1,760 yd

2. Find the distance between Joshua's house and the school.

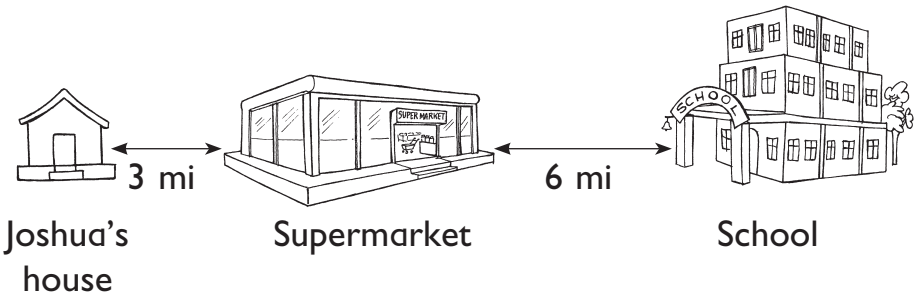

The distance between Joshua's house and the school is 9 mi.

© 2014 Marshall Cavendish Education Pte Ltd
07_(M)PMCCEdn_EP3_05.indd 100 5/19/14 3:46 PM

Unit 6 : Mass and Weight

Friendly Notes

Comparing Mass

We use these words to compare the mass of two or more objects.

as light as	**lighter than**	**the lightest**
as heavy as	**heavier than**	**the heaviest**

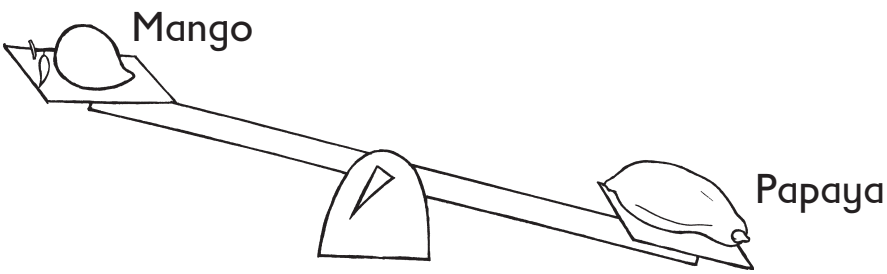

The mango is **lighter than** the papaya.

The papaya is **heavier than** the mango.

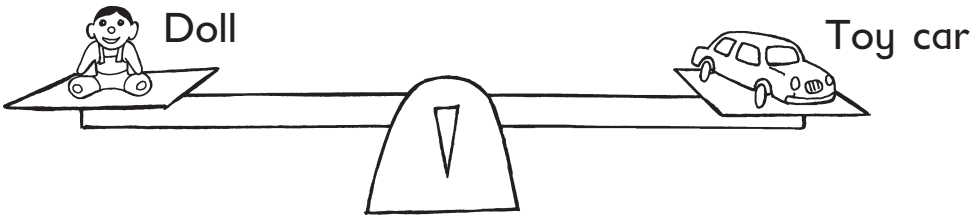

The doll is **as heavy as** the toy car.

The toy car is **as light as** the doll.

© 2014 Marshall Cavendish Education Pte Ltd

08_(M)PMCCEdn_EP3_06.indd 109 5/19/14 3:49 PM

We can use objects to measure mass.

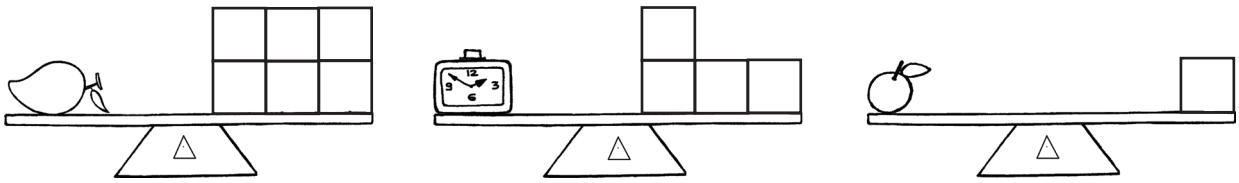

We can use blocks to measure the mass of the mango, alarm clock, and plum. Use ☐ as 1 unit.

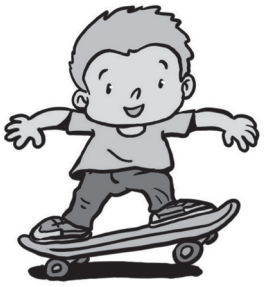

The mango is as heavy as 6 ☐.
The alarm clock is as heavy as 4 ☐.
The plum is as heavy as 1 ☐.

Each ☐ stands for 1 unit.

We can say that:

The mass of the mango is **6** units.
The mass of the alarm clock is **4** units.
The mass of the plum is **1** unit.

The plum is **lighter than** the mango and the alarm clock.
The plum is the **lightest**.

The mango is **heavier than** the alarm clock and the plum.
The mango is the **heaviest**.

© 2014 Marshall Cavendish Education Pte Ltd
08_(M)PMCCEdn_EP3_06.indd 110 5/19/14 3:49 PM

Measuring Mass in Kilograms and Grams

The kilogram and gram are units for measuring mass.
We write **kg** for kilogram and **g** for gram.
1 kilogram is heavier than 1 gram.

1 kg = 1,000 g

1. Measure the mass of these objects in kilograms.

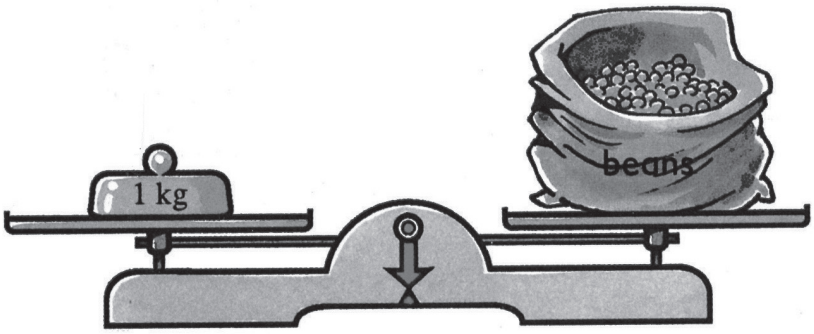

The bag of beans has mass of 1 kg.

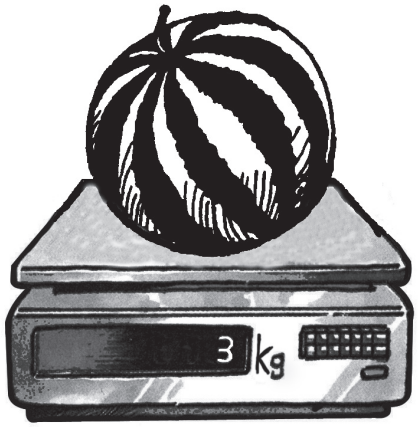

The watermelon has mass of 3 kg.

© 2014 Marshall Cavendish Education Pte Ltd

08_(M)PMCCEdn_EP3_06.indd 111 5/19/14 3:49 PM

2.

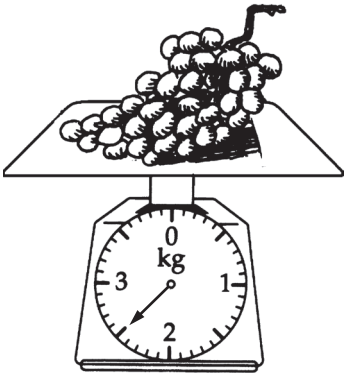

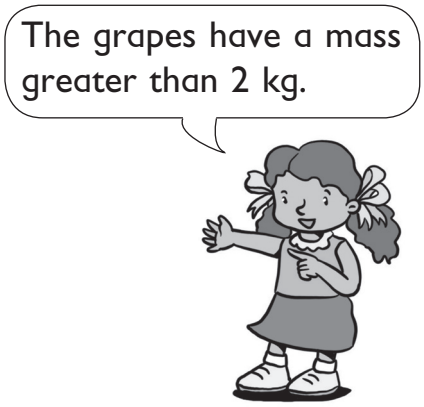

Are the grapes heavier or lighter than 2 kg?

The grapes are heavier than 2 kg.

3.

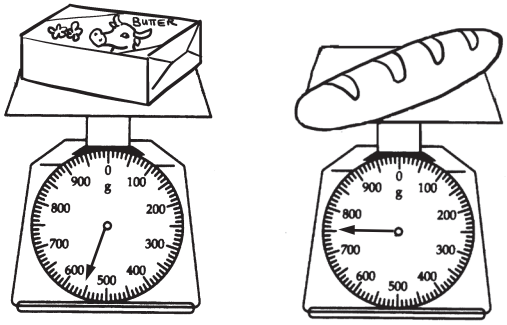

(a) Measure the mass of these objects in grams.
   (b)

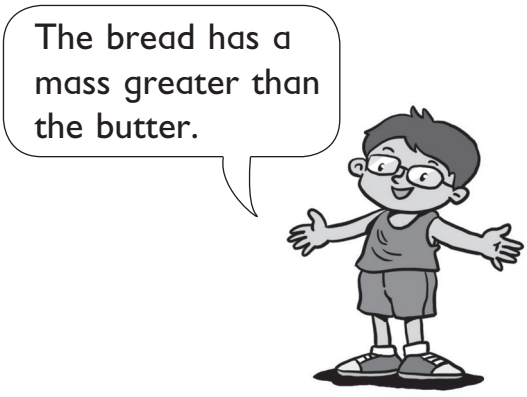

Which is lighter, the bread or the butter?

(a) The butter has a mass of 560 g.
The bread has a mass of 750 g.

(b) The butter is lighter.

© 2014 Marshall Cavendish Education Pte Ltd
08_(M)PMCCEdn_EP3_06.indd 112 5/19/14 3:49 PM

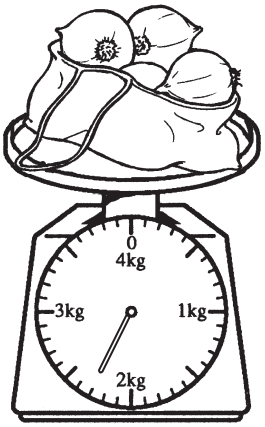

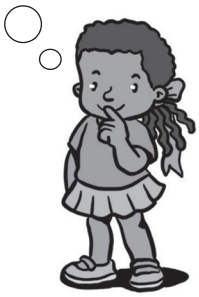

The bag of onions has a mass of 2 kg 300 g.

The bag of onions weighs 2,300 g.

2 kg = 2,000 g
2 kg 300 g = 2,000 g + 300 g

© 2014 Marshall Cavendish Education Pte Ltd

08_(M)PMCCEdn_EP3_06.indd 113 5/19/14 3:49 PM

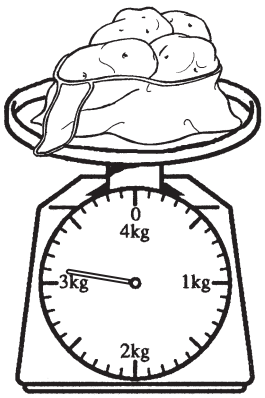

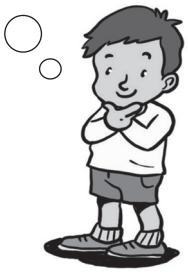

The bag of potatoes has a mass of 3 kg 100 g.

3 kg = 3,000 g
3 kg 100 g = 3,000 g + 100 g

The bag of potatoes weighs 3,100 g.

3,100 – 2,300 = 800

The bag of potatoes is 800 g heavier than the bag of onions.

© 2014 Marshall Cavendish Education Pte Ltd
08_(M)PMCCEdn_EP3_06.indd 114 5/19/14 3:49 PM

Measuring Weight in Pounds and Ounces

The pound and ounce are units for measuring weight.
We write **lb** for pound and **oz** for ounce.
1 pound is heavier than 1 ounce.
1 ounce is heavier than 1 gram.
1 pound is lighter than 1 kilogram.

1. Measure the weight of the boxes in pounds.
   Which box is heavier?

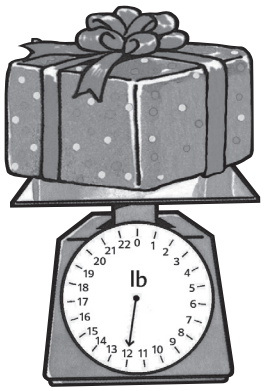

Box A

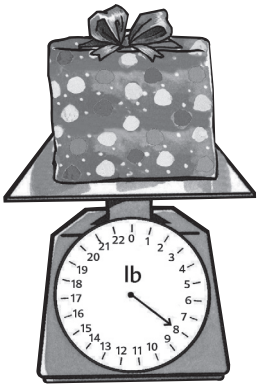

Box B

Box A weighs 12 lb.
Box B weighs 8 lb.

Box A weighs 4 lb more than Box B.
Box A is heavier.

© 2014 Marshall Cavendish Education Pte Ltd

08_(M)PMCCEdn_EP3_06.indd 115 5/19/14 3:49 PM

2.

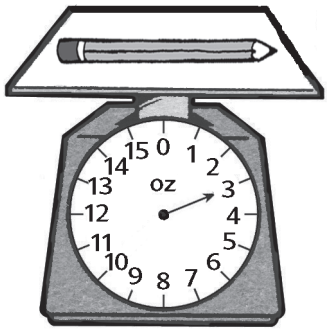

Measure the weight of the pencil in ounces.

The pencil weighs 3 oz.

3. Mr. Brown weighs 140 lb.
Mrs. Brown weighs 30 lb less than Mr. Brown.
(a) What is Mrs. Brown's weight?
(b) What is their total weight?

(a) 140 lb – 30 lb = 110 lb
Mrs. Brown's weight is 110 lb.

(b) 140 lb + 110 lb = 250 lb
Their total weight is 250 lb.

© 2014 Marshall Cavendish Education Pte Ltd
08_(M)PMCCEdn_EP3_06.indd 116 5/19/14 3:49 PM

Pounds and Ounces

The pound (lb) and ounce (oz) are units of weight.

1 lb = 16 oz

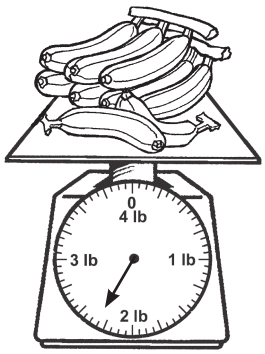

The weight of the bananas is 2 lb 5 oz.

1 lb = 16 oz

2 lb = 16 × 2
= 32 oz
2 lb 5 oz = 32 oz + 5 oz

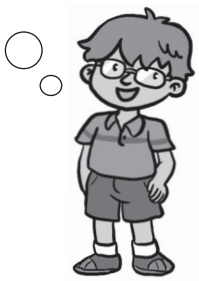

The bananas weigh 37 oz.

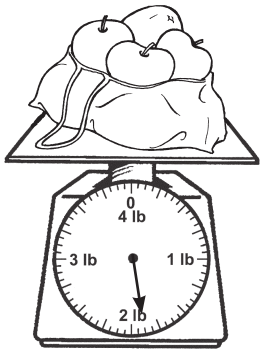

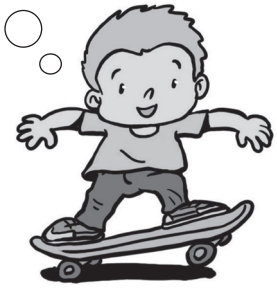

The weight of the bag of apples is 1 lb 14 oz.

1 lb = 16 oz

1 lb 14 oz = 16 oz + 14 oz

The bag of apples weighs 30 oz.

37 – 30 = 7

The bananas weigh 7 oz more than the bag of apples.

© 2014 Marshall Cavendish Education Pte Ltd

08_(M)PMCCEdn_EP3_06.indd 117 5/19/14 3:49 PM

Word Problems

We can use models to solve word problems on mass and weight.

1. The mass of a bottle of chilli sauce is 1 kg 200 g.
   The mass of a bottle of tomato sauce is 1 kg 450 g.
   The mass of a each empty bottle is 450 g.
   (a) How many grams of chilli sauce are there in the bottle?
   (b) How much heavier is the bottle of tomato sauce than the chilli sauce?

(a) 1 kg 200 g = 1,000 g + 200 g
= 1,200 g

1,200 g – 450 g = 750 g

There are 750 g of chilli sauce in the bottle.

(b)

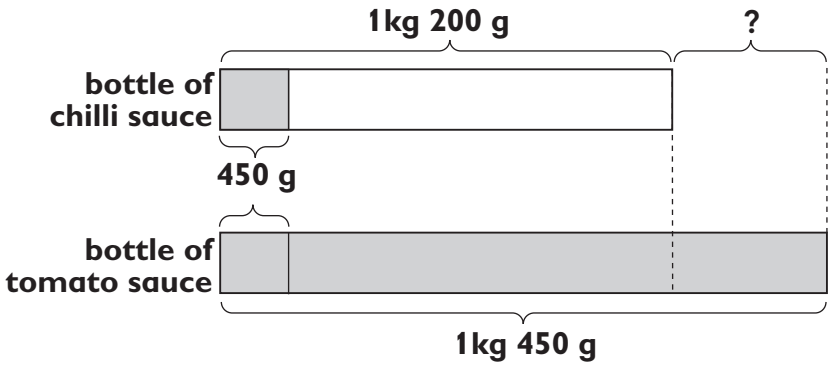

1 kg 450 g – 1 kg 200 g = 250 g

The bottle of tomato sauce is 250 g heavier than the bottle of chilli sauce.

© 2014 Marshall Cavendish Education Pte Ltd
08_(M)PMCCEdn_EP3_06.indd 118 5/19/14 3:49 PM

2. A chicken pie weighs 11 oz.
A pizza is 8 times as heavy as the chicken pie.
(a) What is the weight of the pizza in pounds and ounces?
(b) What is the total weight of the chicken pie and pizza in ounces?

(a)

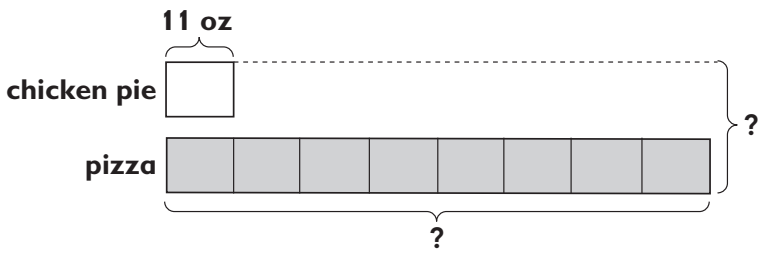

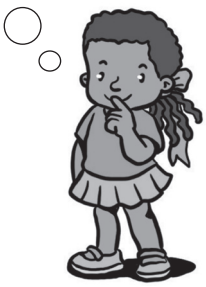

11 × 8 oz = 88 oz
= 5 lb 8 oz

1 lb = 16 oz
88 – 16 = 72
72 – 16 = 56
56 – 16 = 40
40 – 16 = 24
24 – 16 = 8
I can subtract 16 five times from 88 and have 8 left over.
So, 88 oz = 5 lb 8 oz

The weight of the pizza is 5 lb 8 oz.

(b) 11 oz + 88 oz = 99 oz

The total weight of the chicken pie and the pizza is 99 oz.

© 2014 Marshall Cavendish Education Pte Ltd

08_(M)PMCCEdn_EP3_06.indd 119 5/19/14 3:49 PM

3. Lilian is 12 kg 268 g heavier than Jean.
Jean's mass is 35 kg 380 g.
Lilian is 5 kg 230 g lighter than Susan.
Find Susan's mass in kilograms and grams.

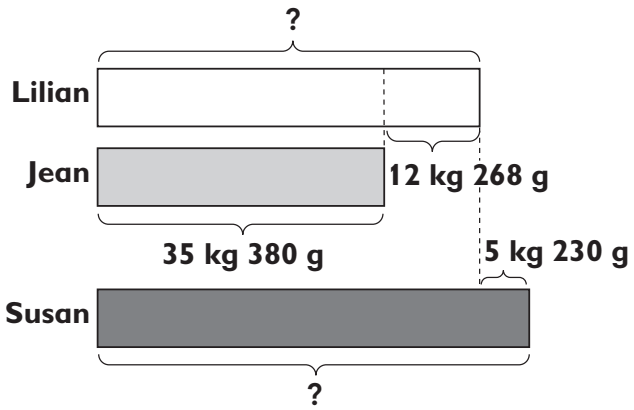

35 kg 380 g $\xrightarrow{+\ 12\ \text{kg}}$ 47 kg 380 g $\xrightarrow{+\ 268\ \text{g}}$ 47 kg 648 g

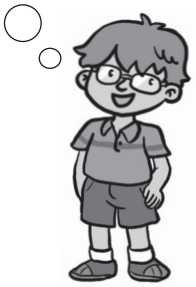

35 kg 380 g + 12 kg 268 g = 47 kg 648 g

Lilian's mass is 47 kg 648 g.

47 kg 648 g + 5 kg 230 g = 52 kg 878 g.

Susan's mass is 52 kg 878 g.

© 2014 Marshall Cavendish Education Pte Ltd
08_(M)PMCCEdn_EP3_06.indd 120 5/19/14 3:49 PM

Unit 8 : Money

Friendly Notes

Dollars and Cents

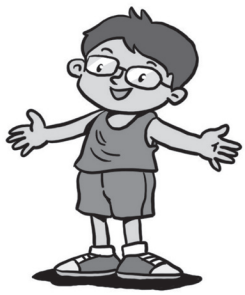

The dollar ($) and cent (¢) are units of money.
100 cents is needed to make one dollar.

$1 = 100¢

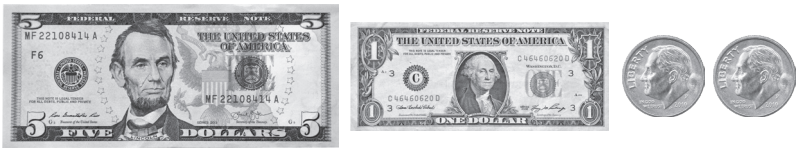

We write 6 dollars 20 cents as $6.20.
The dot (.) separates the cents from the dollars.

1.

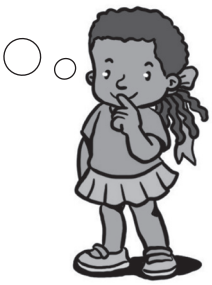

Write $12.08 in cents.
   $12.08 = 1,208¢

$12.08 = $12 + 8¢
$12 = 12 × 100¢
= 1,200¢

2.

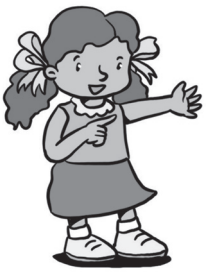

Write 367¢ in dollars and cents.
   367¢ = $3.67

367¢ = 300¢ + 67¢
$1 = 100¢
$3 = 300¢

© 2014 Marshall Cavendish Education Pte Ltd

10_(M)PMCCEdn_EP3_08.indd 159 5/17/14 2:03 AM

Addition

We add different amounts of money in the same way we add whole numbers.
Then we put in the dot at the right place, to separate the dollars and the cents.

1.

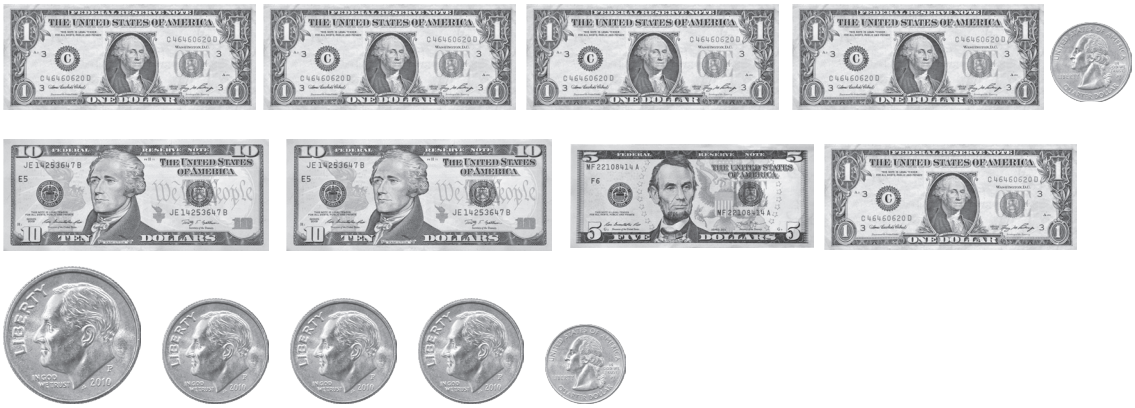

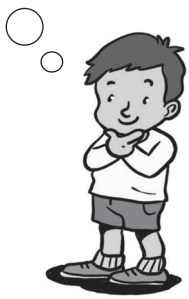

Find the value of \$4.05 and \$26.85.

$\$26.85 \xrightarrow{+\ \$4} \$30.85 \xrightarrow{+\ 5¢} \$30.90$

\$4.05 + \$26.85 = \$30.90

We can also add like this:

$$\begin{array}{r} \$\ 26.85 \\ +\ \$\ \ \ 4.05 \\ \hline \$\ 30.90 \\ \hline \end{array}$$

$$\begin{array}{r} {\scriptstyle 1\ \ \ 1\ \ \ \ \ } \\ 2,685 \\ +\ \ \ \ 405 \\ \hline 3,090 \\ \hline \end{array}$$

© 2014 Marshall Cavendish Education Pte Ltd

10_(M)PMCCEdn_EP3_08.indd 160 5/17/14 2:03 AM

2.

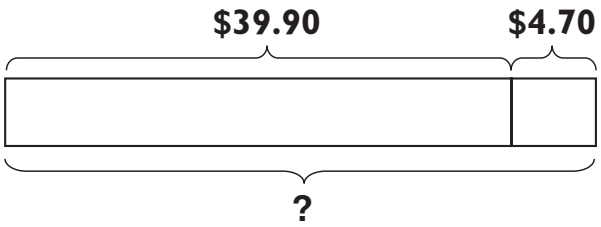

Jorge bought a storybook for \$39.90.
He had \$4.70 left.
How much money did he have at first?

\$39.90 + \$4.70 = \$44.60

Jorge had \$44.60 at first.

Subtraction

We subtract different amounts of money in the same way we subtract whole numbers.
Then we put in the dot to separate the dollars and the cents.

1.

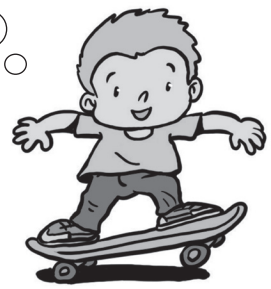

Subtract \$15.75 from \$23.60.

\$23.60 $\xrightarrow{-\ \$15}$ \$8.60 $\xrightarrow{-\ 75¢}$ \$7.85

\$23.60 – \$15.75 = \$7.85

We can also subtract like this:

$$\begin{array}{r} \$\ 23.60 \\ +\ \$\ 15.75 \\ \hline \$\ \ \ 7.85 \\ \hline \end{array}$$

$$\begin{array}{r} {\scriptstyle 1\ \ 12\ 15\ \ 1} \\ 2,\cancel{3}\,\cancel{6}\,0 \\ -\ 1,5\,7\,5 \\ \hline 7\,8\,5 \\ \hline \end{array}$$

© 2014 Marshall Cavendish Education Pte Ltd

10_(M)PMCCEdn_EP3_08.indd 161 5/17/14 2:03 AM

2.

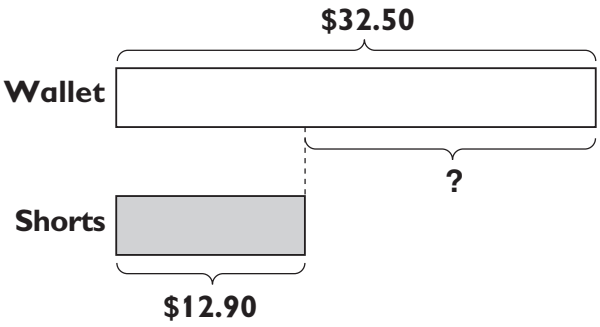

A wallet costs \$32.50.
A pair of shorts costs \$12.90.
How much more does the wallet cost than the pair of shorts?

\$32.50 – \$12.90 = \$19.60

The wallet costs \$19.60 more than the pair of shorts.

© 2014 Marshall Cavendish Education Pte Ltd
10_(M)PMCCEdn_EP3_08.indd 162 5/17/14 2:03 AM

Unit 9 : Fractions

Friendly Notes

Fraction of a Whole

1 whole = 2 halves $= \frac{2}{2}$

1 whole = 3 thirds $= \frac{3}{3}$

1 whole = 4 fourths $= \frac{4}{4}$

1 whole = 5 fifths $= \frac{5}{5}$

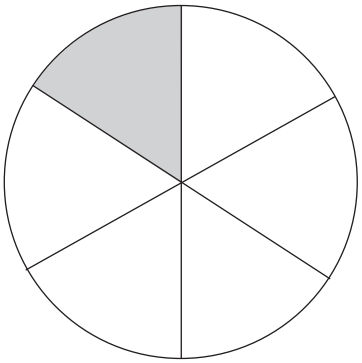

1 out of 6 equal parts is shaded.

$\frac{1}{6}$ of the circle is shaded.

$\frac{1}{6}$ = one-sixth

$\frac{1}{6}$ ← numerator
← denominator

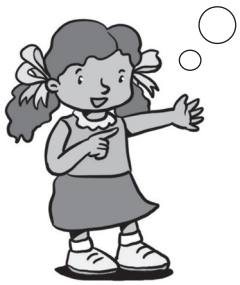

1 whole = 6 sixths

$= \frac{1}{6} + \frac{1}{6} + \frac{1}{6} + \frac{1}{6} + \frac{1}{6} + \frac{1}{6}$

$\frac{1}{6}$ and $\frac{5}{6}$ make one whole.

© 2014 Marshall Cavendish Education Pte Ltd

11_(M)PMCCEdn_EP3_09.indd 175 5/19/14 5:26 PM

For fractions with a common denominator, the fraction with the greatest numerator is the greatest.

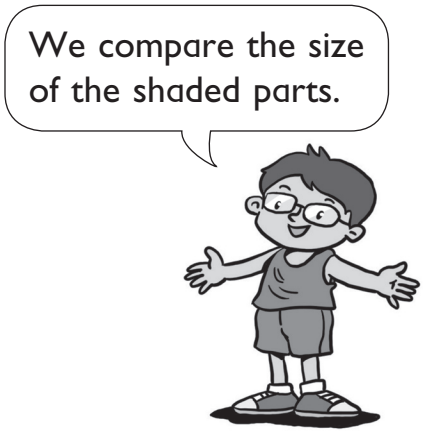

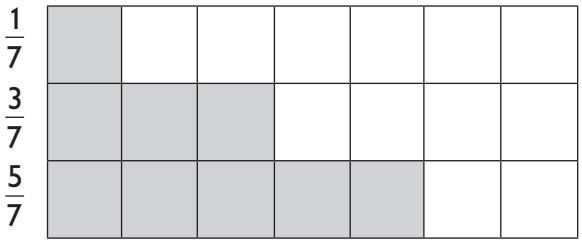

Arrange the fractions in order.
Begin with the smallest.

$\frac{5}{7}$ is the greatest.

$\frac{1}{7}$ is the smallest.

Arranging the fractions in order beginning with the smallest, we have $\frac{1}{7}$, $\frac{3}{7}$, $\frac{5}{7}$.

© 2014 Marshall Cavendish Education Pte Ltd

11_(M)PMCCEdn_EP3_09.indd 176 5/19/14 5:26 PM

For fractions with a common numerator, the fraction with the greatest denominator is the smallest.

Arrange the fractions in order.
Begin with the smallest.

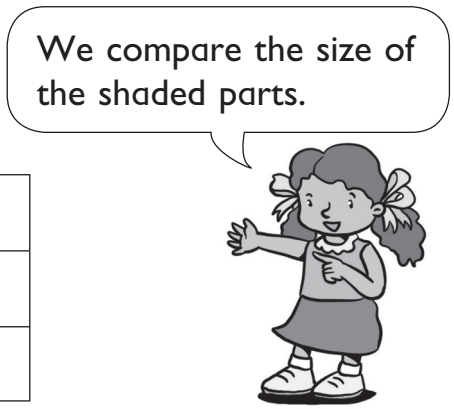

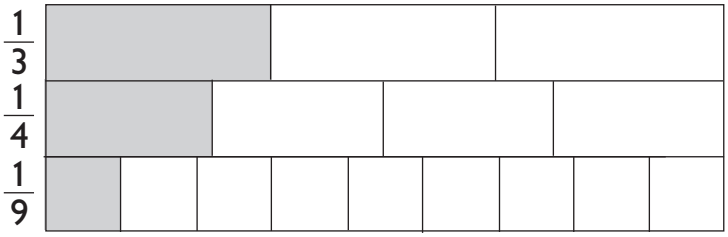

$\frac{1}{3}$ is the greatest.

$\frac{1}{9}$ is the smallest.

Arranging the fractions in order beginning with the smallest, we have $\frac{1}{9}$, $\frac{1}{4}$, $\frac{1}{3}$.

We can represent fractions on number lines

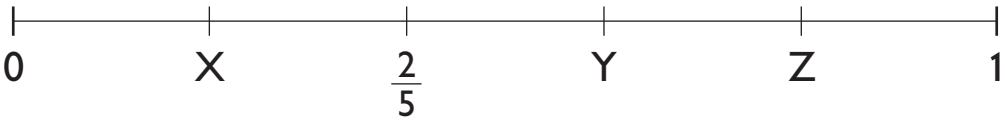

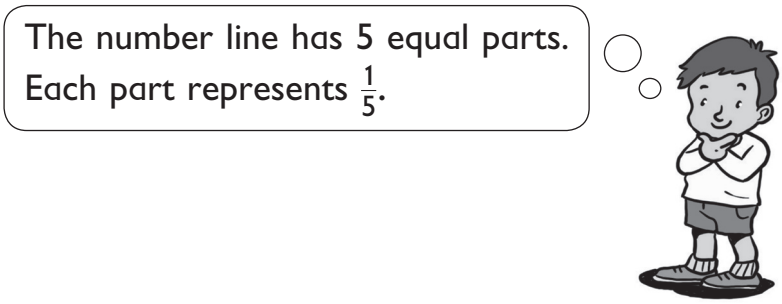

What fraction does each letter represent?

$X = \frac{1}{5}$, $Y = \frac{3}{5}$, $Z = \frac{4}{5}$

© 2014 Marshall Cavendish Education Pte Ltd

11_(M)PMCCEdn_EP3_09.indd 177 5/19/14 5:26 PM

Equivalent Fractions

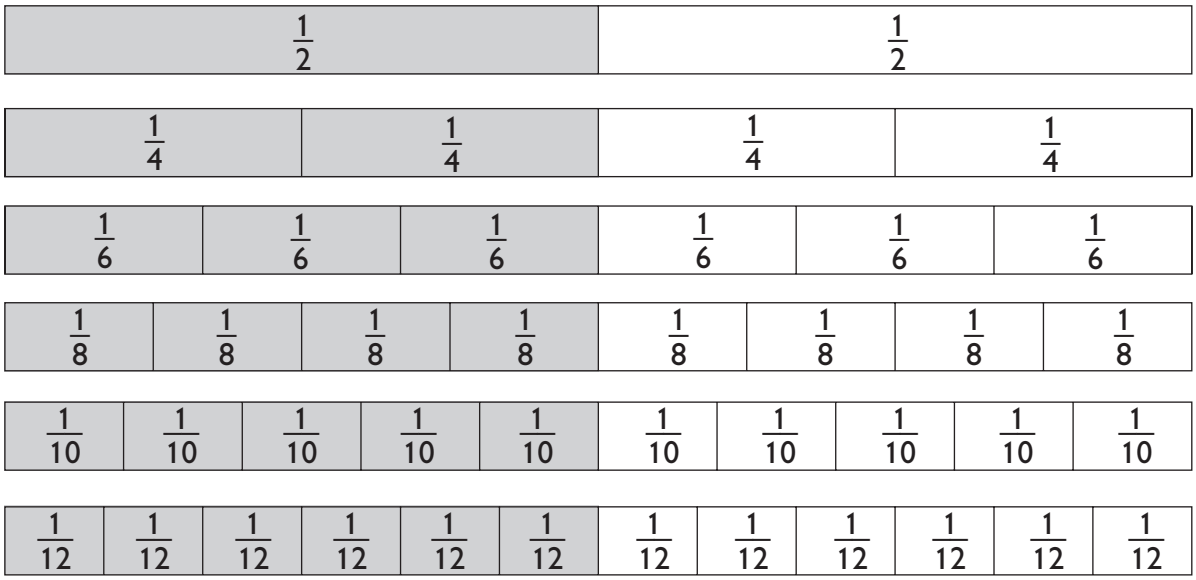

From the bars above, we can see that the following fractions are equal.

$$\frac{1}{2} = \frac{2}{4} = \frac{3}{6} = \frac{4}{8} = \frac{5}{10} = \frac{6}{12}$$

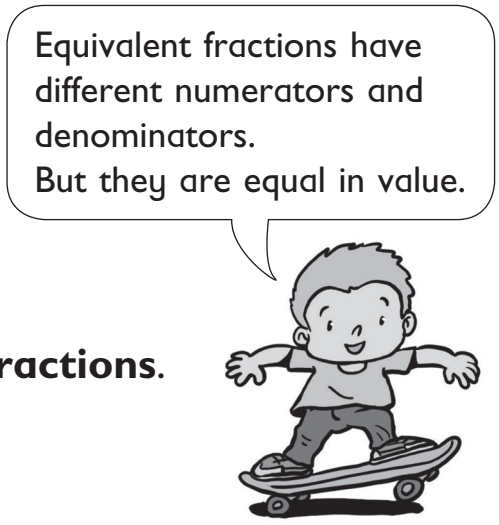

$\frac{1}{2}$, $\frac{2}{4}$, $\frac{3}{6}$, $\frac{4}{8}$, $\frac{5}{10}$, and $\frac{6}{12}$ are **equivalent fractions**.

© 2014 Marshall Cavendish Education Pte Ltd
11_(M)PMCCEdn_EP3_09.indd 178 5/19/14 5:26 PM

To find an equivalent fraction, we can either multiply or divide the numerator and denominator by the same number.

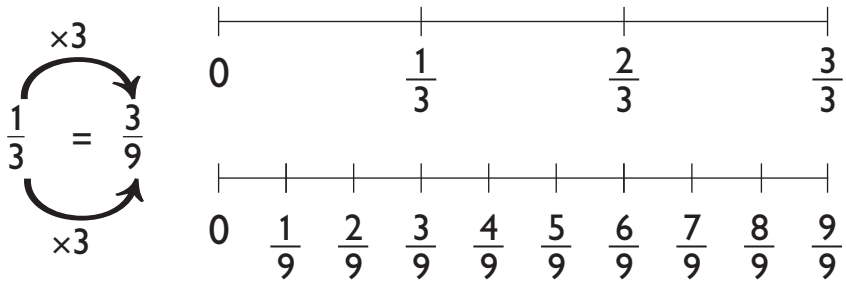

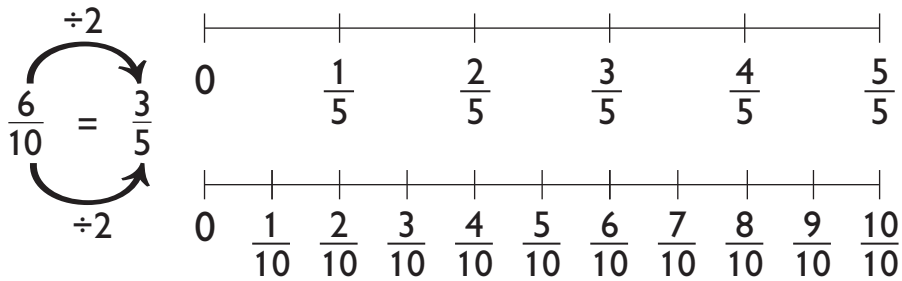

Find an equivalent fraction of $\frac{1}{3}$ and $\frac{6}{10}$.

We can express a fraction in its simplest form.

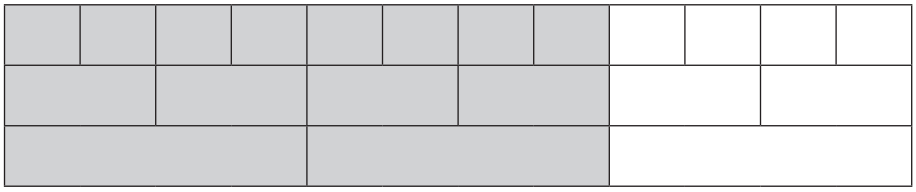

Express $\frac{8}{12}$ in its simplest form.

$\frac{8}{12} = \frac{4}{6} = \frac{2}{3}$

$\frac{2}{3}$ is the simplest form of $\frac{8}{12}$.

© 2014 Marshall Cavendish Education Pte Ltd

11_(M)PMCCEdn_EP3_09.indd 179 5/19/14 5:26 PM

We can compare related fractions by expressing them in same denominator.

Which is greater, $\frac{2}{3}$ or $\frac{5}{6}$?

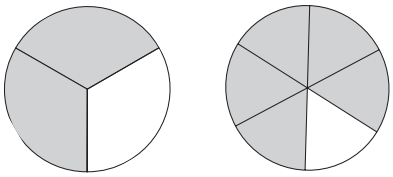

$\frac{2}{3} = \frac{4}{6}$

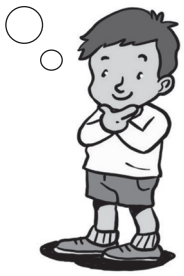

$\frac{5}{6}$ is greater than $\frac{2}{3}$.

Which is smaller, $\frac{3}{5}$ or $\frac{5}{10}$?

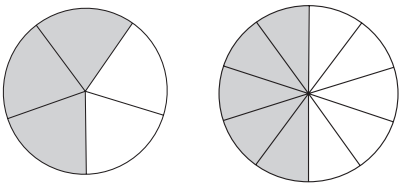

$\frac{3}{5} = \frac{6}{10}$

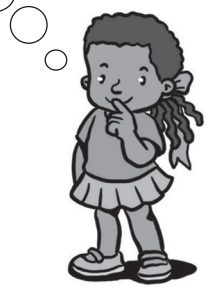

$\frac{5}{10}$ is smaller than $\frac{3}{5}$.

© 2014 Marshall Cavendish Education Pte Ltd

11_(M)PMCCEdn_EP3_09.indd 180 5/19/14 5:26 PM

Fractions and Mesurement

We can represent different mesurement using fractions.

1.

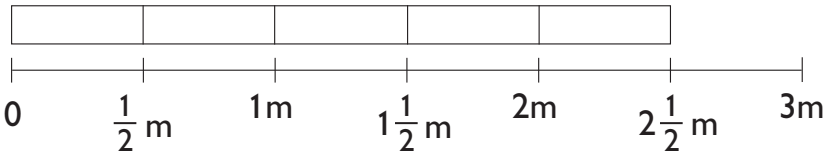

A rod is $\frac{1}{2}$ m long.
   How long are 5 such rods placed end to end?

   They are $2\frac{1}{2}$ m long.

2.

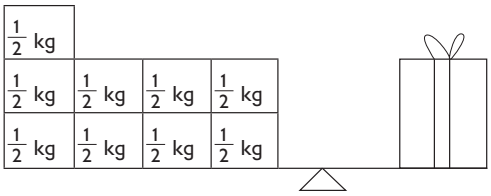

Each block has a mass of $\frac{1}{2}$ kg.
   What is the mass of the package?

   The mass of the package is $4\frac{1}{2}$ kg.

3.

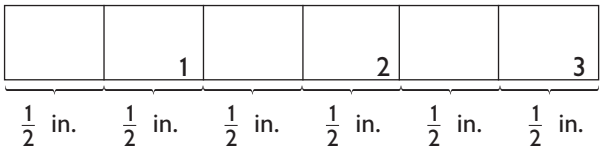

How many halves are there in 3 in.?

$$\frac{1}{2} + \frac{1}{2} + \frac{1}{2} + \frac{1}{2} + \frac{1}{2} + \frac{1}{2} = 3$$

   There are 6 halves in 3 in.

© 2014 Marshall Cavendish Education Pte Ltd

11_(M)PMCCEdn_EP3_09.indd 181 5/19/14 5:26 PM

Fraction of a Set

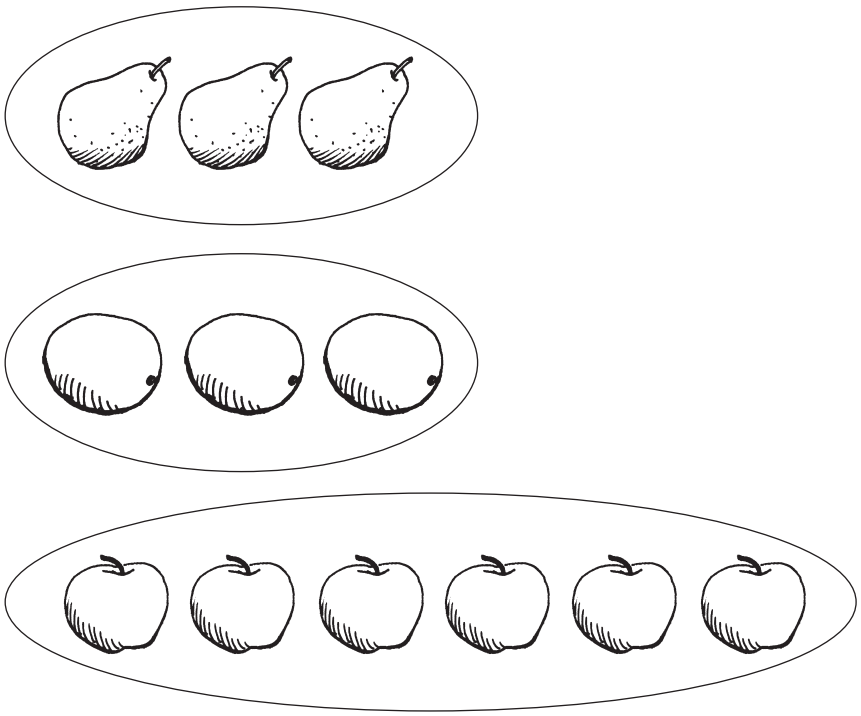

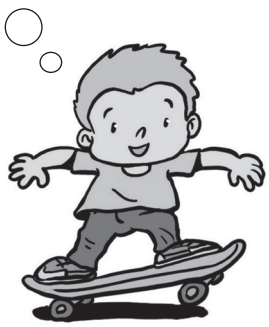

3 out of 12 fruits are pears.

$\frac{3}{12}$ of the fruits are pears.

$\frac{3}{12} = \frac{1}{4}$

3 out of 12 fruits are mangoes.

$\frac{3}{12}$ of the fruits are mangoes.

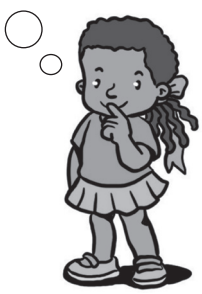

6 out of 12 fruits are apples.

$\frac{6}{12}$ of the fruits are apples.

$\frac{6}{12} = \frac{1}{2}$

© 2014 Marshall Cavendish Education Pte Ltd

11_(M)PMCCEdn_EP3_09.indd 182 5/19/14 5:26 PM

1. There are 10 balloons.
   3 of these balloons are red.
   4 of these balloons are green.
   The remaining balloons are white.
   What fraction of the balloons are white?

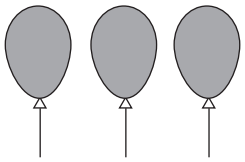

Red balloons

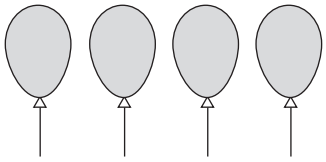

Green balloons

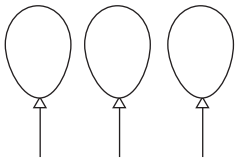

White balloons

$10 - 3 - 4 = 3$

$\frac{3}{10}$ of the balloons are white.

© 2014 Marshall Cavendish Education Pte Ltd

11_(M)PMCCEdn_EP3_09.indd 183 5/20/14 2:53 PM

2.

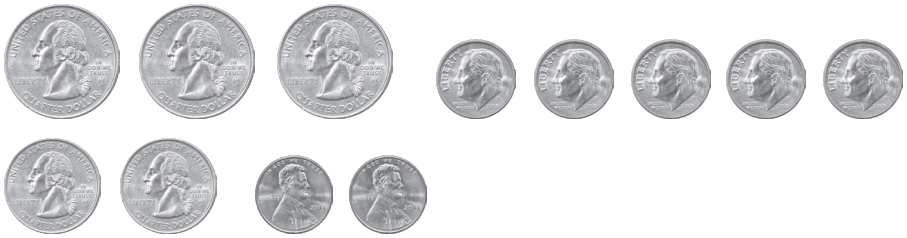

Leila has 3 quarters, 5 dimes, 2 nickels, and 2 pennies.

(a) What fraction of her coins are quarters?
(b) What fraction of her coins are nickels?
(c) What fraction of her coins are dimes?

There are 12 coins altogether.

(a) $\frac{3}{12} = \frac{1}{4}$

$\frac{1}{4}$ of her coins are quarters.

(b) $\frac{2}{12} = \frac{1}{6}$

$\frac{1}{6}$ of her coins are nickels.

(c) 5 out of 12 coins are dimes.

$\frac{5}{12}$ of her coins are dimes.

© 2014 Marshall Cavendish Education Pte Ltd

11_(M)PMCCEdn_EP3_09.indd 184 5/19/14 5:26 PM

Unit 10 : Time

Friendly Notes

Hours and Minutes

The hour (h) and minute (min) are units of time.

1 h = 60 min

A.M. means after 12:00 midnight and before 12:00 noon.

P.M. means after 12:00 noon and before 12:00 midnight.

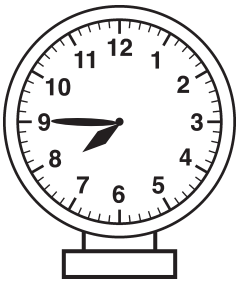

7:45

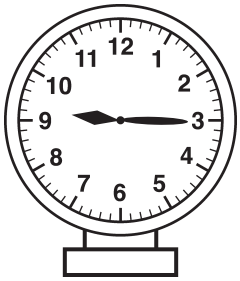

9:15

We read 7:45 as seven forty-five.
7:45 is 15 minutes before 8 o'clock.
It is fifteen minutes to eight.

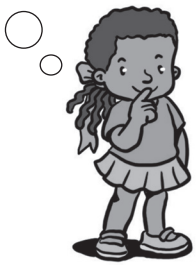

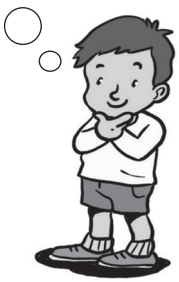

We read 9:15 as nine fifteen.
9:15 is 15 minutes past 9 o'clock.
It is fifteen minutes past nine.

© 2014 Marshall Cavendish Education Pte Ltd

12_(M)PMCCEdn_EP3_10.indd 199 5/19/14 9:32 PM

1.

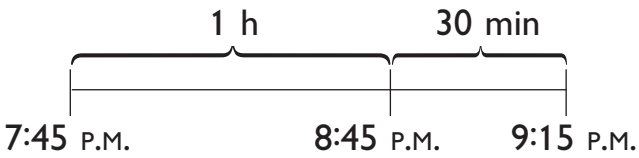

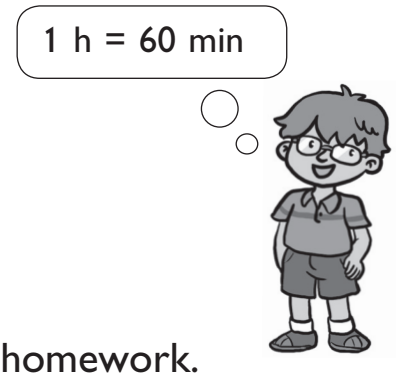

Kenny started doing his homework at 7:45 P.M.
He finished doing it at 9:15 P.M.
How many minutes did he take to complete his homework?

He took 1 h 30 min to complete his homework.

1 h 30 min = 60 min + 30 min
= 90 min

He took 90 min to complete his homework.

2.

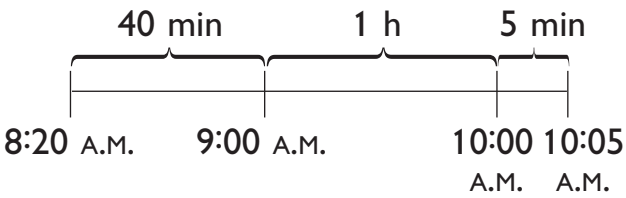

Philip started swimming at 8:20 A.M.
He swam for 1 h 45 min.
What time did he stop swimming?

He stopped swimming at 10:05 A.M.

© 2014 Marshall Cavendish Education Pte Ltd
12_(M)PMCCEdn_EP3_10.indd 200 5/19/14 9:32 PM

Other Units of Time

The second (s) is another unit of time.
1 min = 60 s

The year, month, week, and day are other units of time.
1 year = 12 months
1 week = 7 days

1.

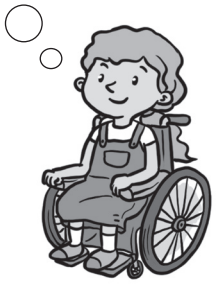

(a) Write 8 min 30 s in seconds.

8 min 30 s
480 s 30 s

8 min 30 s = 510 s

(b)

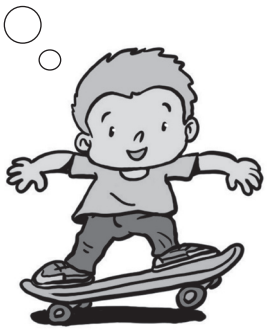

Write 125 s in minutes and seconds.

125 s
120 s 5 s
120 s = 2 min

125 s = 2 min 5 s

© 2014 Marshall Cavendish Education Pte Ltd

12_(M)PMCCEdn_EP3_10.indd 201 5/19/14 9:32 PM

2.

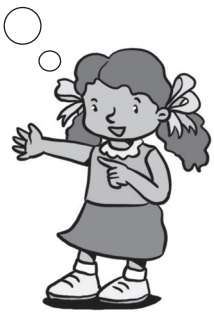

(a) Write 2 years 5 months in months.

2 years 5 months

24 months 5 months

2 years 5 months = 29 months

(b)

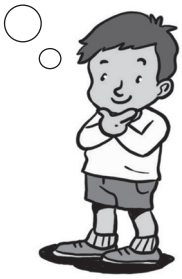

Write 20 months in years and months.

20 months

12 months 8 months

1 yr = 12 months

20 months = 1 year 8 months

3.

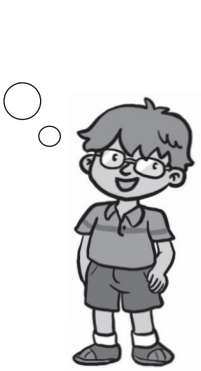

(a) Write 4 weeks 5 days in days.

4 weeks 5 days

28 days 5 days

1 week = 7 days

4 weeks 5 days = 33 days

(b)

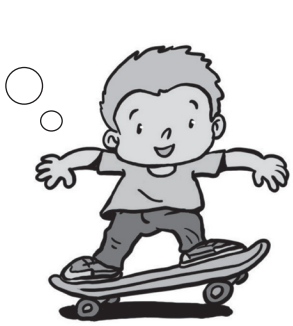

Write 41 days in weeks and days.

41 days

35 days 6 days

41 days = 5 weeks 6 days

© 2014 Marshall Cavendish Education Pte Ltd

12_(M)PMCCEdn_EP3_10.indd 202 5/19/14 9:32 PM

Unit 11 : Data Analysis

Friendly Notes

Presenting Data

We can present data in the form of a table, bar graph, or line plot.

Mrs. Li took a survey of the favorite fruits of the students in her class.

She presented the results of her survey in a table as shown below.

Favorite fruit	Number of students
Banana	5
Pear	8
Apple	10
Orange	14
Grapefruit	3

From the table,

(a) the greatest number of students like oranges.

(b) the least number of students like grapefruits.

(c) 5 + 8 + 10 + 14 + 3 = 40
There are 40 students in the class.

© 2014 Marshall Cavendish Education Pte Ltd

13_(M)PMCCEdn_EP3_11.indd 213 5/19/14 9:35 PM

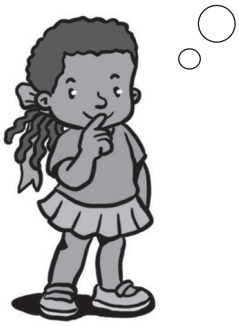

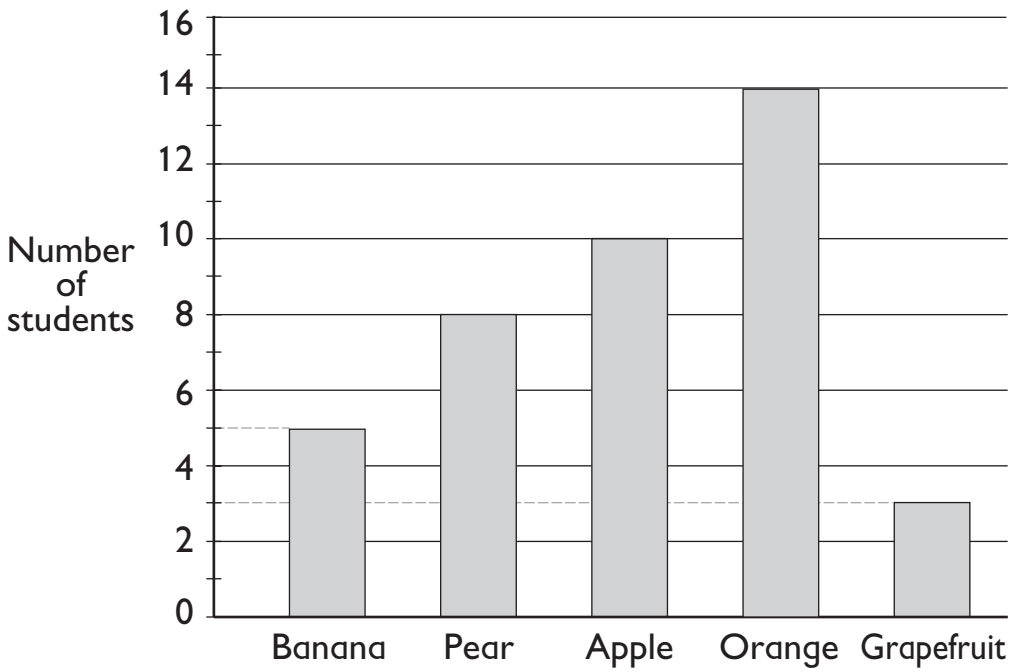

The results of the survey can also be presented in a bar graph as shown below.

Favorite fruit	Number of students
Banana	5
Pear	8
Apple	10
Orange	14
Grapefruit	3

© 2014 Marshall Cavendish Education Pte Ltd
13_(M)PMCCEdn_EP3_11.indd 214 5/19/14 9:35 PM

A survey was carried out to find the number of pets in each family. The data collected is shown below.

0	2	2	1	1	0	3
5	4	2	2	1	3	3
0	0	0	1	1	1	1
2	1	1	4	2	0	0
2	2	1	3	1	0	0
0	2	1	1	3	2	2

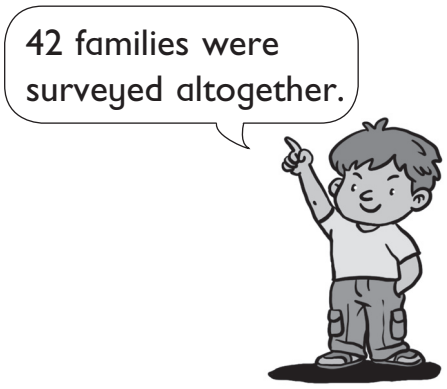

The results of a survey can be recorded in a tally chart in order to make the counting data easier.

Number of pets in the family	**Number of families**	
0	𝍸 𝍸	10
1	𝍸 𝍸 ///	13
2	𝍸 𝍸 /	11
3	𝍸	5
4	//	2
5	/	1

© 2014 Marshall Cavendish Education Pte Ltd

13_(M)PMCCEdn_EP3_11.indd 215 5/19/14 9:35 PM

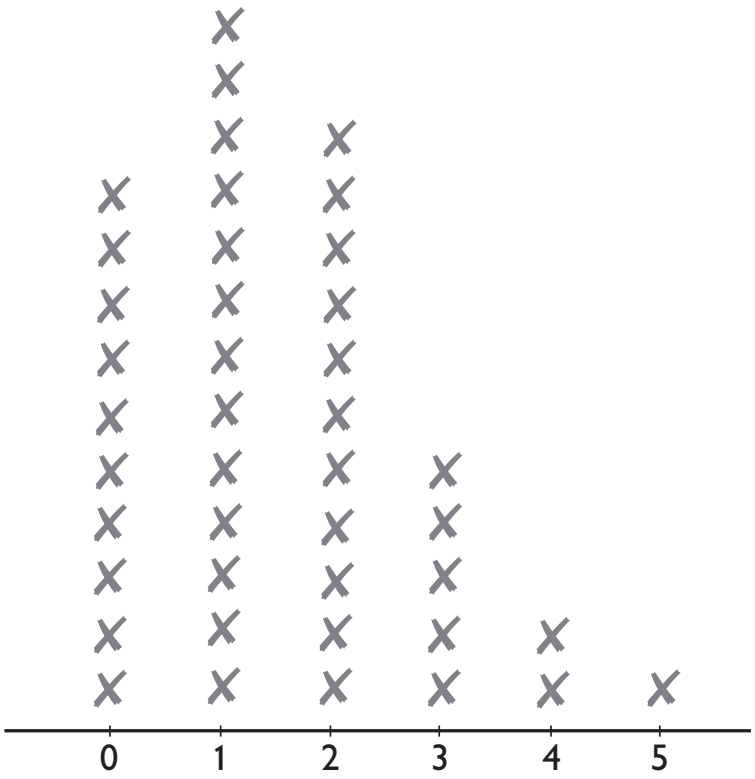

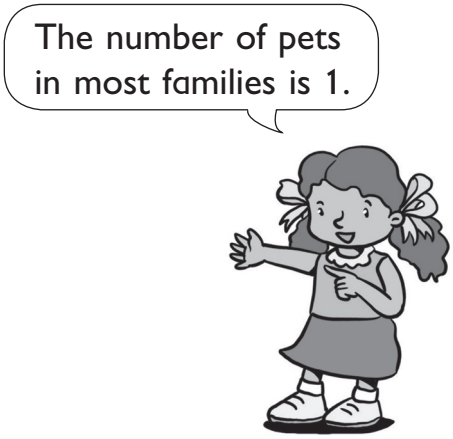

The results of the survey can also be presented in a line plot as shown below.

© 2014 Marshall Cavendish Education Pte Ltd

13_(M)PMCCEdn_EP3_11.indd 216 5/19/14 9:35 PM

Unit 12 : Geometry

Friendly Notes

Right Angles

We can make a right angle by folding a piece of paper twice as shown below:

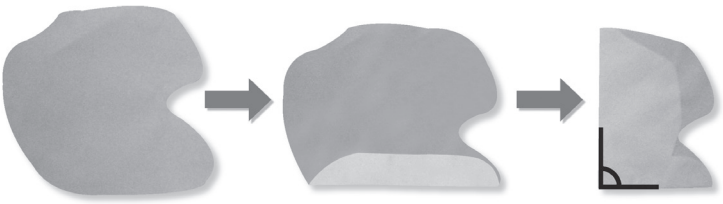

Some angles are smaller than a right angle.

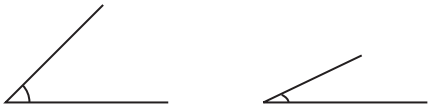

Some angles are greater than a right angle.

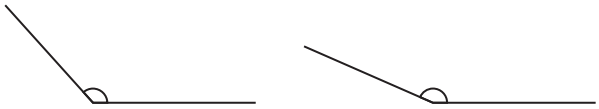

Shapes

A **quadrilateral** is a figure with 4 sides.
A rectangle and a square have 4 right angles each.

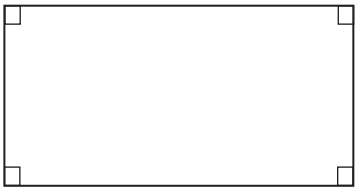

Rectangle

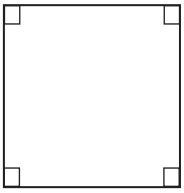

Square

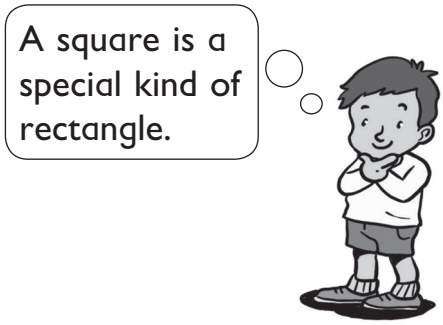

© 2014 Marshall Cavendish Education Pte Ltd

14_(M)PMCCEdn_EP3_12.indd 221 5/19/14 8:17 PM

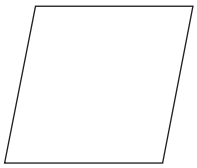

A **rhombus** is a quadrilateral with 4 equal sides.

rhombus

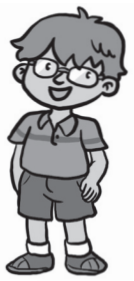

A square is a special kind of rhombus.

Angles

Polygon	Number of sides	Number of inside angles
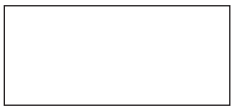 Quadrilateral	4	4
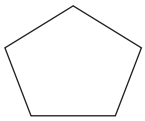 Pentagon	5	5
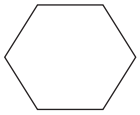 Hexagon	6	6
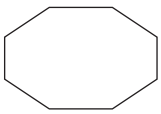 Octagon	8	8

© 2014 Marshall Cavendish Education Pte Ltd

14_(M)PMCCEdn_EP3_12.indd 222 5/19/14 8:17 PM