CHRISTMAS MAP

Published in 2009 by

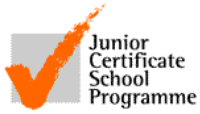

Junior Certificate School Programme Support Service
Curriculum Development Unit
Captains Road
Crumlin
Dublin 12

Phone:01-453 5487
Fax: 01-453 7659

Email: jcsp@iol.ie
Website www.jcsp.ie
jcspliteracy.ie

Copyright © Junior Certificate School Programme Support Service

The Junior Certificate School Programme and the JCSP Literacy and Numeracy Strategy is funded by the Teachers Education Section Department of Education and Science and the European Social Fund.

The Junior Certificate School Programme is a national Programme sponsored by the Department of Education and Science and the National Council for Curriculum and Assessment.

Written by: Mary Clare Higgins
Edited by: Jerry McCarthy and Denise O'Flanagan

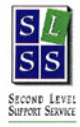

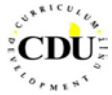

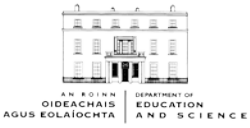

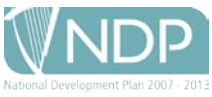

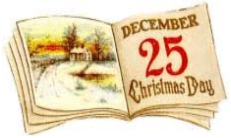

Fill in the dates for this year from a calendar

DECEMBER 20_ _

Sunday	Monday	Tuesday	Wednesday	Thursday	Friday	Saturday

Use your filled in calendar to help you answer the following questions

1. On which day of the week is Christmas day this year? _____
2. On which day of the week is Christmas Eve this year?_____
3. On which day of the week is St. Stephen's Day this year?_____
4. On which day of the week is New Year's Eve this year?_____

   _____

5. What is the day and date exactly two weeks before Christmas Day?

   _____

6. What is the day and date two weeks and five days before Christmas Day?_____
7. What is the day and date eight days before Christmas day?

   _____

8. What is the day and date one week and three days before Christmas Day?_____
9. On what day of the week does Dec 8th fall?_____
10. What is the date of the Sunday after Christmas Day?_____
11. What is the day and date five days after Christmas Day?

    _____

12. What is the day and date one week after Christmas Day?

    _____

THE TWELVE DAYS OF CHRISTMAS

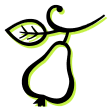

On the first day of Christmas
my true love sent to me:
A Partridge in a Pear Tree

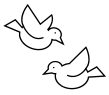

On the second day of Christmas
my true love sent to me:
Two Turtle Doves
and a Partridge in a Pear Tree

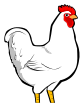

On the third day of Christmas
my true love sent to me:
Three French Hens
Two Turtle Doves
and a Partridge in a Pear Tree

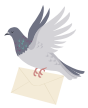

On the fourth day of Christmas
my true love sent to me:
Four Calling Birds
Three French Hens
Two Turtle Doves
and a Partridge in a Pear Tree

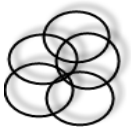

On the fifth day of Christmas
my true love sent to me:
Five Golden Rings
Four Calling Birds
Three French Hens
Two Turtle Doves
and a Partridge in a Pear Tree

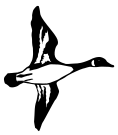

On the sixth day of Christmas
my true love sent to me:
Six Geese a Laying
Five Golden Rings
Four Calling Birds
Three French Hens
Two Turtle Doves
and a Partridge in a Pear Tree

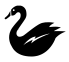

On the seventh day of Christmas
my true love sent to me:
Seven Swans a Swimming
Six Geese a Laying
Five Golden Rings
Four Calling Birds
Three French Hens
Two Turtle Doves
and a Partridge in a Pear Tree

On the eighth day of Christmas
my true love sent to me:
Eight Maids a Milking
Seven Swans a Swimming
Six Geese a Laying
Five Golden Rings
Four Calling Birds
Three French Hens
Two Turtle Doves
and a Partridge in a Pear Tree

On the ninth day of Christmas
my true love sent to me:
Nine Ladies Dancing
Eight Maids a Milking
Seven Swans a Swimming
Six Geese a Laying
Five Golden Rings
Four Calling Birds
Three French Hens
Two Turtle Doves
and a Partridge in a Pear Tree

On the tenth day of Christmas
my true love sent to me:
Ten Lords a Leaping
Nine Ladies Dancing
Eight Maids a Milking
Seven Swans a Swimming
Six Geese a Laying
Five Golden Rings
Four Calling Birds
Three French Hens
Two Turtle Doves
and a Partridge in a Pear Tree

On the eleventh day of Christmas
my true love sent to me:
Eleven Pipers Piping
Ten Lords a Leaping
Nine Ladies Dancing
Eight Maids a Milking
Seven Swans a Swimming
Six Geese a Laying
Five Golden Rings
Four Calling Birds
Three French Hens
Two Turtle Doves
and a Partridge in a Pear Tree

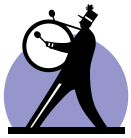

On the twelfth day of Christmas
my true love sent to me:
12 Drummers Drumming
Eleven Pipers Piping
Ten Lords a Leaping
Nine Ladies Dancing
Eight Maids a Milking
Seven Swans a Swimming
Six Geese a Laying
Five Golden Rings
Four Calling Birds
Three French Hens
Two Turtle Doves
and a Partridge in a Pear Tree

THE TWELVE DAYS OF CHRISTMAS

Read the words of the song and answer the questions below

How many presents were given each day?

DAY		TOTAL
1		
2		
3		
4		
5		
6		
7		
8		
9		
10		
11		
12		

Look at the **total** column. Do you notice anything about the pattern of numbers?

_____

How many of each type of present was given altogether?

PRESENT		TOTAL
Partridge		
Turtle doves		
French hens		
Calling birds		
Gold rings		
Geese		
Swans		
Maids		
Ladies		
Lords		
Pipers		
Drummers		

Which was the present that the true love gave the most of? _____

Which was the present that the true love gave the least of? _____

Length and Area

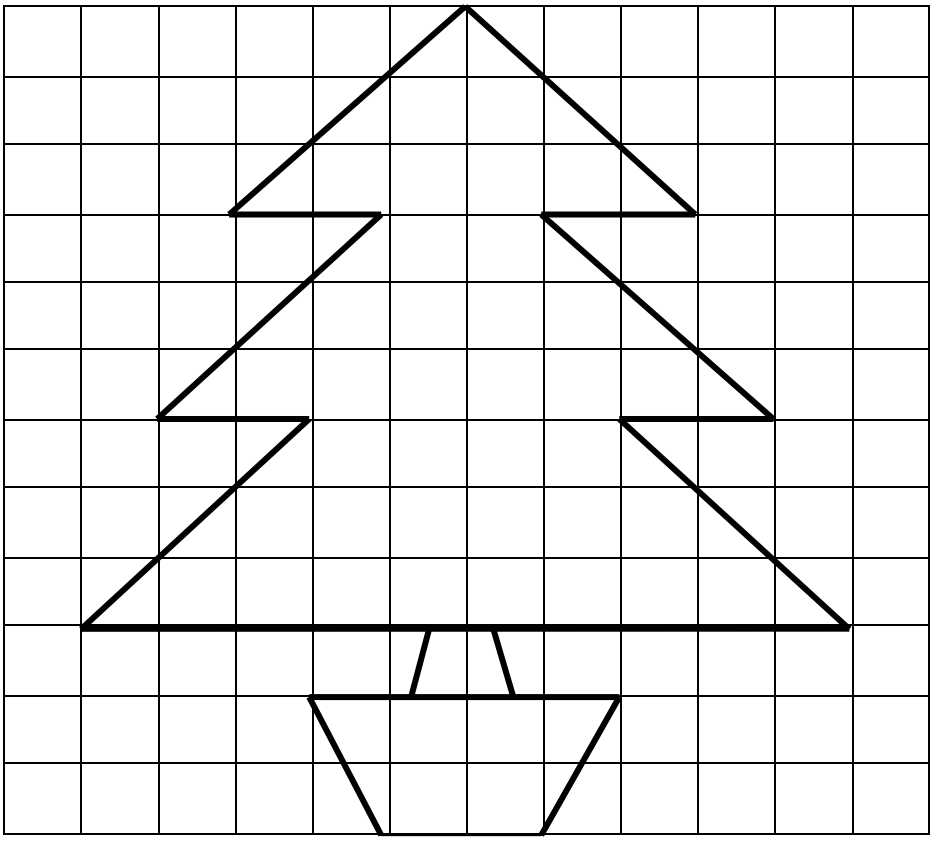

1. **Estimate the area of the pot _____**

2. **Find the area of the pot _____**

3. **Estimate the area of the Christmas tree including its trunk_____**

4. **Find the area of the Christmas tree including its trunk_____**

5. **Measure the perimeter of the pot to the nearest mm_____**

6. **Measure the perimeter of the tree (without the trunk) to the nearest mm_____**

Christmas Co-ordinates

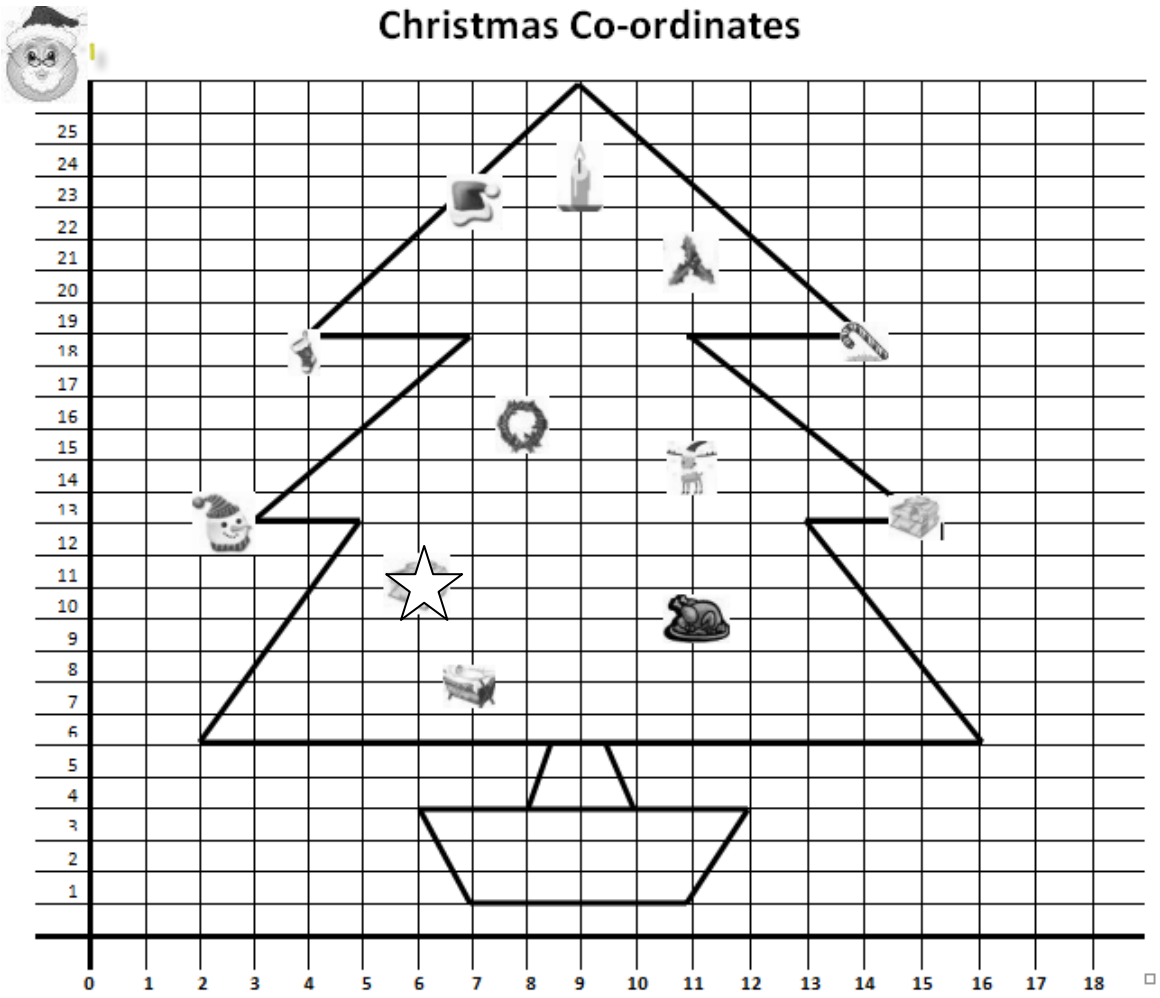

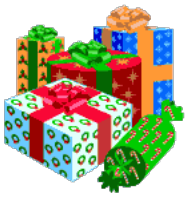

Write the co-ordinates of the following:

Crib (_, _)

Turkey (_, _)

Holly (_,_)

Wreath (_, _)

Reindeer Head (_, _)

Gift (_, _)

Walking stick (_, _)

Star (_, _)

Walking Stick (_, _)

Santa Hat (_, _)

Tip of Candle Flame (_, _)

Snowman Nose (_, _)

MAM's CHRISTMAS SHOPPING LIST!

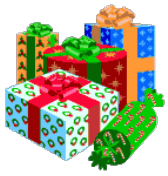

Can you help your mam to do the Christmas shopping?
Look through your Argos catalogues and find presents for all the family!
Make sure that you don't go over the budget of €600!!!

Dad wants an electric shaver and new watch.

Dad
Page number: Item:
Cost:

Page number: Item:
Cost:

Grandad wants a golf bag and some golf balls.

Grandad
Page number: Item:
Cost:

Page number: Item:
Cost:

Grandma would like jewellery.

Grannny
Page number: Item:
Cost:

Page number: Item:
Cost:

Jane, 8, wants a Barbie and a bike.

Jane

Page number: Item:
Cost:

Page number: Item:
Cost:

Jack, 13, wants a football and a mobile phone.

Jack

Page number: Item:
Cost:

Page number: Item:
Cost:

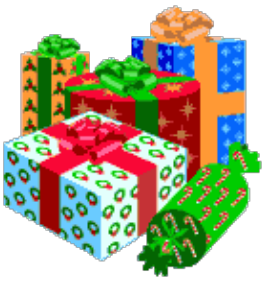

Mam has spent:

€

Any change? Make a list of what Christmas bits and pieces you would buy with the spare change:

Co-ordinates: Draw the reindeer using the co-ordinates below

Nose:
(8,11) (7,12) (7,13) (8,14) (10,14) (11,13) (11,12) (10,11) (8,11)

Eyes:
1. (5,16) (5,18) (7,18) (7,16) (5,16)
2. (11,16) (11,18) (13,18) (13,16) (11,16)

Antlers:
1. (6,20) (6,22) (5,22) (5,23) (4,23) (4,24) (3,24) (3,25) (2,25) (2,26) (0,26) (0,25) (1,25) (1,24) (2,24) (2,23) (3,23) (3,22) (4,22) (4,21) (5,21) (5,20) (6,20)

2. (13,20) (13,21) (14,21) (14,22) (15,22) (15,23) (16,23) (16,24) (17,24) (17,25) (18,25) (18,26) (16,26) (16,25) (15,25) (15,24) (14,24) (14,23) (13,23) (13,22) (12,22) (12,20) (13,20)

Chin (line):
(5,9) (5,8) (6,8) (6,7) (7,7) (7,6) (11,6) (11,7) (12,7) (12,8) (13,8) (13,9)

Mouth: (line)
(7,9) (8,8) (10,8) (11,9)

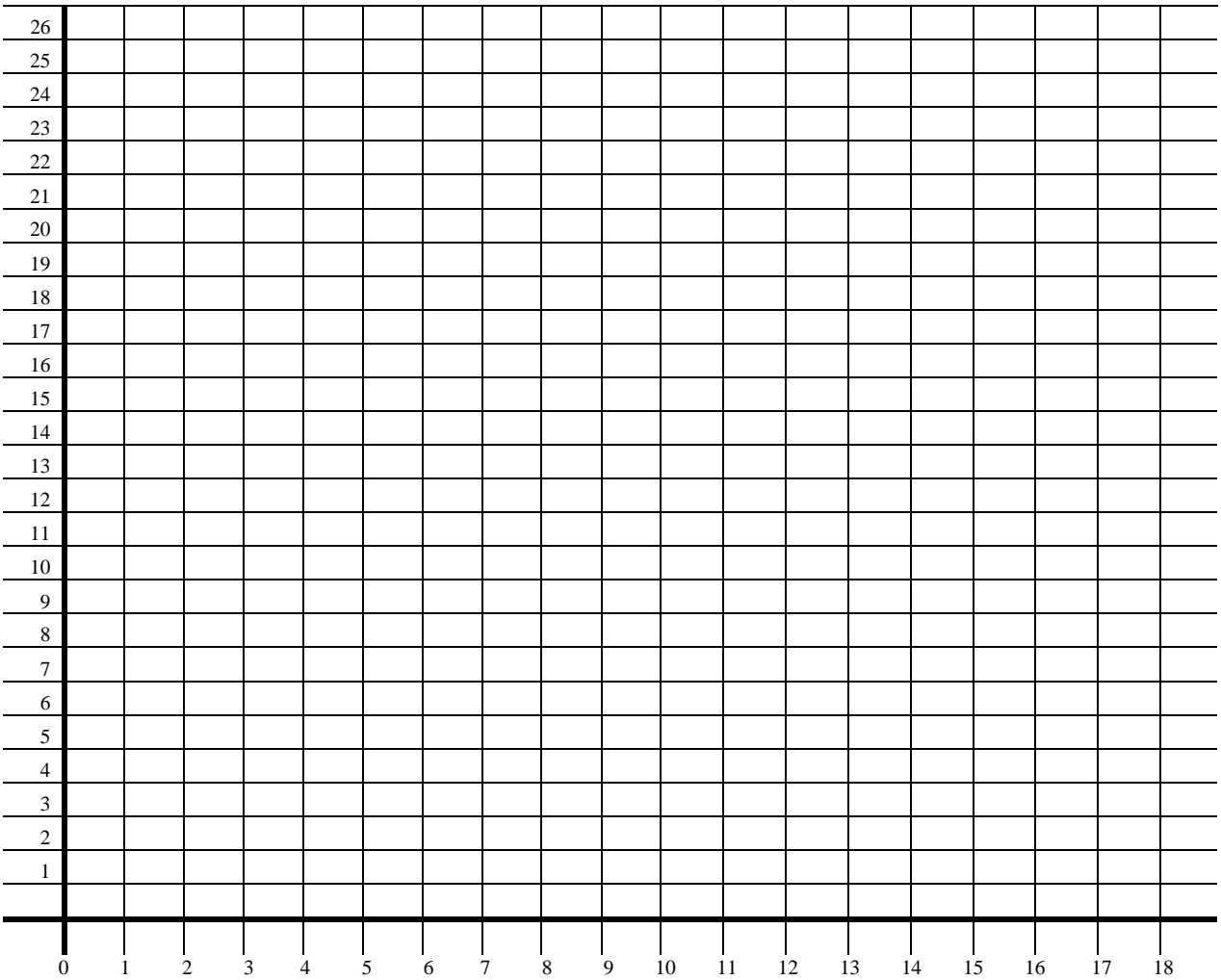

Solve the Christmas tree problem- can you find two solutions?

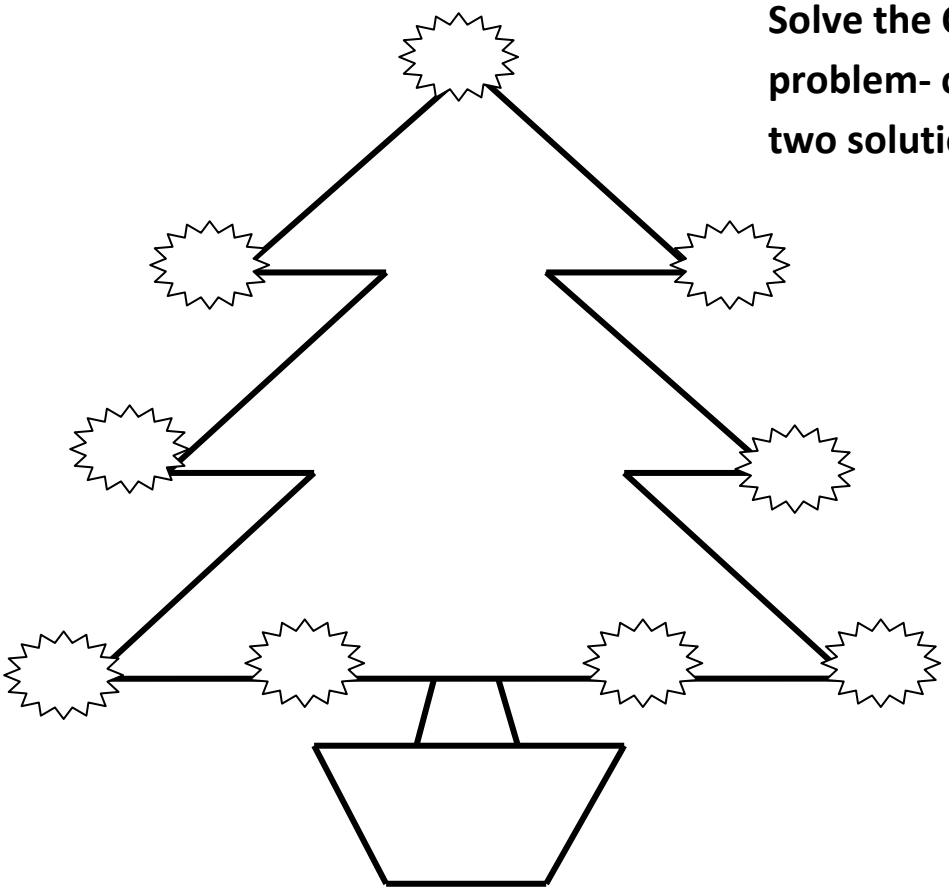

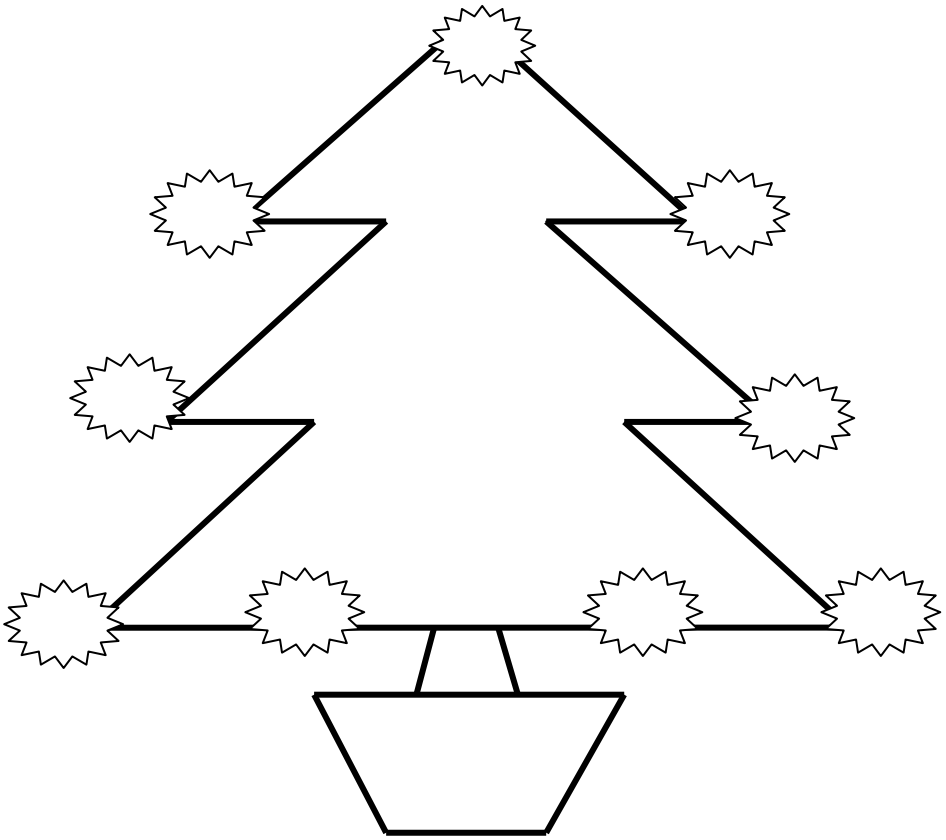

Place the digits 1-9 in each of the shapes so that each of the three sides add up to the same total. You may use each digit only once.

Christmas Trees

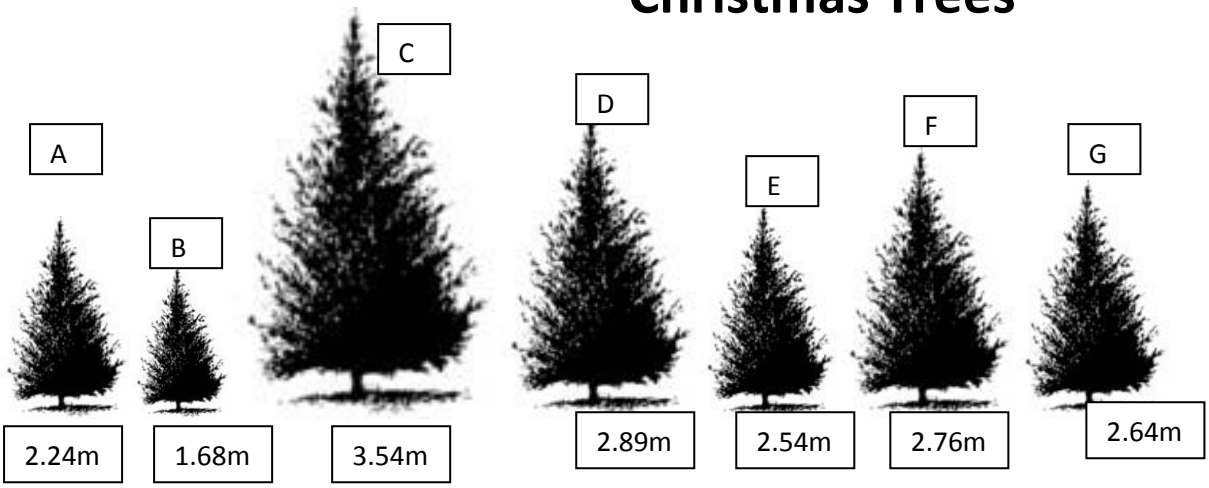

1. What is the difference in height in the following pairs of trees?

A and B		B and D		C and G	
A and C		B and E		D and E	
A and D		B and F		D and F	
A and E		B and G		D and G	
A and F		C and D		E and F	
A and G		C and E		E and G	
B and C		C and F		F and G	

2. Calculate the total height of trees A,B, and C

3. Calculate the total height of the 3 tallest trees

4. Calculate the total height of the 3 smallest trees

5. Calculate the average(mean) height of the seven trees

The trees grow 3cms every month. Calculate the height of each tree after one more year

Tree	**A**	**B**	**C**	**D**	**E**	**F**	**G**
Now							
Growth in 1 year							
In 1 years time							

CHOCOLATE CHRISTMAS DECORATIONS

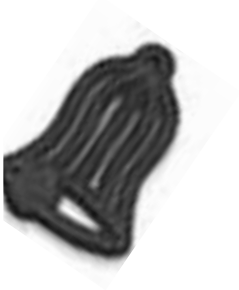
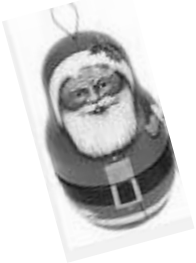
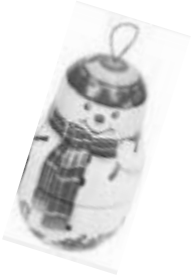

All the decorations can be bought individually or in packs of twelve of any one type

1. What would be the price of a pack of twelve bells?
2. What would be the price of a pack of twelve Santas?
3. What would be the price of a pack of twelve snowmen?

Twelve packs are packed into one box.

4 What would be the price of a box of bells?

5 What would be the price of a box of Santas?

6 What would be the price of a box of snowmen?

One hundred boxes are packed in container.

7 What would be the price of a container of bells?

8 What would be the price of a container of Santas?

9 What would be the price of a container of Snowmen?

Supervalue orders 1 containers of bells, 5 containers of Santas and 2 containers of snowmen.

10. What is the value of all of these chocolate decorations?

Because Supervalue is buying so many decorations they are given a 25% discount.

11. How much is the discount?

12. How much do Supervalue have to pay?

Toy Factory Workshop (1)

In the months leading up to Christmas, a toy factory was busy preparing for the Christmas orders.

The table below shows the number of toys made each month from June to November.

Use the information in the table to answer the questions below.

Toys	**June**	**July**	**August**	**September**	**October**	**November**
Boardgames	16	26	31	20	22	17
Bicycles	20	20	22	18	20	20
Footballs	28	18	20	25	21	14
Skateboards	25	23	27	21	22	20
Teddy Bears	10	17	15	19	12	11
TOTALS						

Complete the following:

1. A total of _____ boardgames were made.

2. A total of _____ bicycles were made.

3. A total of _____ footballs were made.

4. A total of _____ skateboards were made.

5. A total of _____ teddy bears were made.

6. In June a total of _____ toys were made.

7. In June a total of _____ toys were made.

8.In June a total of _____ toys were made.

9. In June a total of _____ toys were made.

10. In June a total of _____ toys were made.

11.In June a total of _____ toys were made.

12. During the six months leading up to Christmas a total of _____toys were made.

Toy Factory Workshop (2)

Look at the table in worksheet 1 again

Calculate the average (mean) number of each toy made each month by adding the numbers made each month and dividing the total by the number of months. The first one is done for you.

Toys	**Total made**	**Calculation needed**	**Mean**
Boardgames	16 + 26 + 31 + 20 + 22 + 17 = 132	132 ÷ 6	22
Bicycles			
Footballs			
Skateboards			
Teddy Bears			

The factory has an order for 150 of each type of toy for Christmas. How many more of each type of toy must be made?

Boardgames

Bicycles

Footballs

Skateboards

Teddy bears

Workspace

COOKING THE TURKEY AND HAM

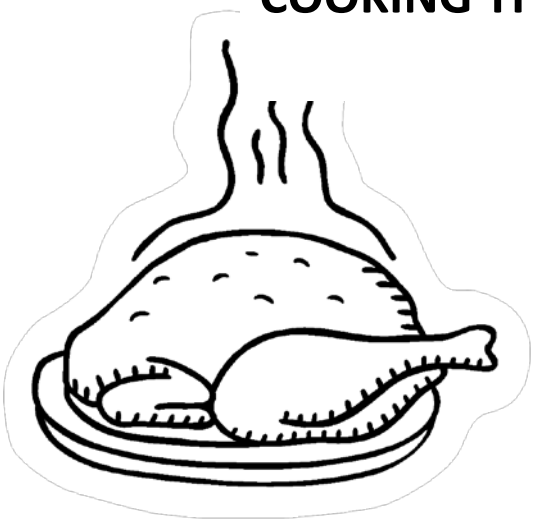

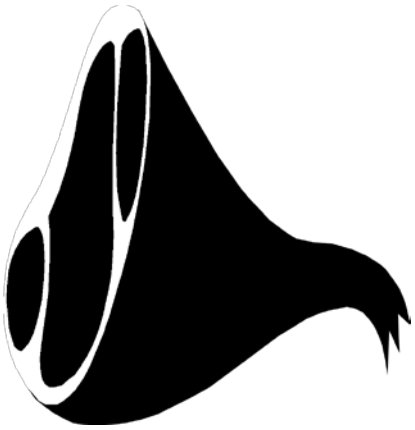

The turkey in the picture weighed **5Kilos** before it was cooked.

The ham weighs **4Kilos** before it was cooked.

To cook the turkey properly it should be in the oven at 180 degrees for approximately **40mins per Kilo**.

To cook the ham properly it should be cooked approximately **60mins per Kilo**

1. For how many minutes should this turkey be in the oven?_____
2. How many hours and minutes is this?_____
3. If the family dinner is at 1p.m. what time should the turkey be put in the oven?_____
4. If the family dinner is at 1p.m. what time should the ham be put on to cook?_____
5. If the family dinner is at 2.30p.m. what time should the turkey be put in the oven ?_____
6. If the family dinner is at 2.30p.m. what time should the ham be put on to cook? _____
7. If the family dinner is at 5.00p.m. what time should the turkey be put in the oven ?_____
8. If the family dinner is at 5.00p.m. what time should the ham be put on to cook?_____

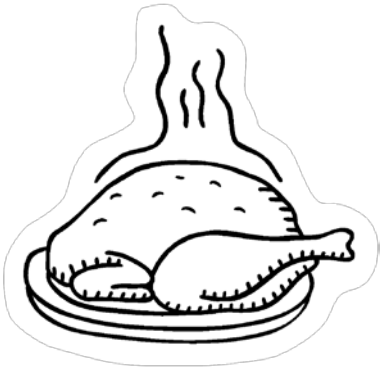

The table below shows cooking times for different sized turkeys

Some of the table has been filled in for you.

Complete the rest of the table

Weight of turkey	**Cooking time(minutes)**	**Cooking time(hours and minutes)**	**Time in the oven**	**Time out of the oven**
3.0Kg			11.00am	
3.5Kg			11.30am	
4.0Kg			10.00am	
4.5Kg			10.30am	
5.0Kg			10.00am	
5.5Kg				1.30pm
6.0Kg				2.00pm
6.5Kg				2.30pm
7.0Kg			11.15am	
7.5Kg			9.45am	
8.0Kg				2.00pm
8.5Kg			11.00am	
9.0Kg				2.30pm
9.5Kg			10.00am	
10.0Kg				3.00pm

Christmas Day – 25th DECEMBER

25 25 25

1. **What is the square root of 25?**

2. **What is 25 squared?**

3. **Two square numbers add up to 25. What are they?**

4. **25 has three factors. What are they?**

5. **Count in 25's**

1x25 = 25				

6. **997 –the digits add up to 25. List 4 other three digit numbers that add up to 25**

7. **Using only prime numbers, how many ways can you make 25?**

25 25 25

Doubles

Double each number below in the coded message and write down what letter it represents from the charts. Each letter has three possible code numbers.

A	**22, 100, 154**
B	**48, 166, 180**
C	**46, 56, 92**
D	**2, 160, 176**
E	**26, 62, 178**
F	**114, 98, 188**
G	**28, 68, 148**
H	**30, 64, 96**

I	**150, 58, 182**
J	**6, 86, 186**
K	**44, 88, 192**
L	**32, 66, 170**
M	**70, 90, 156**
N	**8, 84, 136**
O	**72, 102, 192**
P	**36, 82, 160**
Q	**14, 74, 124**

R	**42, 76, 112**
S	**16, 40, 194**
T	**152, 80, 110**
U	**18, 94, 108**
V	**20, 54, 60**
W	**24, 106, 140**
X	**34, 104, 138**
Y	**12, 38, 200**
Z	**10, 78, 50**

18	13	11	46	89	93	96	19	50	42	88
36										
P										

48	77	41	80	29	68	31	20	97

76	51	100	36	54

Lá Nollag Christmas Day

RTÉ One

MORNING

6.40 **Morning Movie: A Connecticut Yankee in King Arthur's Court** (1949) With Bing Crosby. Adventure set in King Arthur's court. (S) ***** *49164336* **8.25 EastEnders** (R, S) *94028748* **8.55 Fair City** (R, S) *79309545* **9.20 Wexford Carols** (R, S) *26479361*

10.15 **Christmas Day Service** With Rev. Tom Gordon. (S) *40970859*

11.00 **Urbi et Orbi** The annual Christmas blessing by Pope Benedict XVI. (S) *62732106*

11.40 **Mass for Christmas Day** From Sacred Heart Parish, Yellow Walls, Malahide, Dublin. (S) *26510699* **12.45 The Archbishops' Christmas Message** (S) *82908941* **12.55 Killinaskully: The Last Round** (R, S) *12241212* **1.25 Band of Brothers: Scéal Na Mulkerrins** (S) *11376831*

2.00 **Christmas Day Matinee: The Incredibles** (P) (2004) A superhero family are forced into action. Starring Holly Hunter. (S) ***** *28184922*

3.50 **Christmas Day Matinee: Harry Potter and the Order of the Phoenix** (2007) The Ministry of Magic takes over Hogwarts. Starring Daniel Radcliffe. (S) ***** *41216800*

AFTERNOON

6.01 **RTÉ News: Six One** (S) (Followed by Weather) *16234670*

6.05 **Fair City** Christmas day at the Dowling household become rather confusing. (S) *83707651*

7.00 **John Huston: An American in Galway** A portrait of the American director who became an Irish citizen in 1964 and spent 20 years in Galway. (S) *81910019*

7.55 **EastEnders** With the Mitchells nursing their bitterness all over the Square, Archie finally has the Vic to himself. (S) *15793816*

8.55 **RTÉ News** (S) (Followed by Weather) *38418748*

9.05 **Pat Shortt's Mattie** Comedy series following Mattie, a country detective who has a knack for misadventure. (S) *19658380*

9.30 **Christmas Night Movie: The Devil Wears Prada** (P) (2006) About a naive journalist who tackles a demanding job when she becomes PA to the editor of a prestigious New York fashion magazine. Starring Anne Hathaway and Meryl Streep. (S) (Followed by *iWitness*) ***** *31062545*

EVENING

11.15 **Late Late Movie: Collateral** (2004, Thriller) Tale about a cab driver who is offered $600 to drive a well-dressed man around the city making five stops. Starring Tom Cruise. (S) ***** *57123729*

LATE

1.10 **Late Late Movie: The Manchurian Candidate** (1962, Thriller) About two American soldiers who are captured during the Korean War and brainwashed by their jailers. Starring Laurence Harvey and Frank Sinatra. (S) ***** *84747404*

3.15 **Late Late Movie: Brewster's Millions** (1985, Comedy) A bedraggled baseball player cannot believe his luck when he is told he has inherited millions of dollars from an eccentric relative. Starring Richard Pryor and John Candy. (S) ***** *17908201*

4.50 **EuroNews** *74915862*

RTÉ Two

6.10 **3rd and Bird** *34397564* **6.30 A Child's Christmas** *94541212* **7.00 The Little Reindeer** *89276293*

7.25 **FILM: Den Movie Barbie in a Christmas Carol** (2008, Animation) Children's movie. ***** *81349477*

8.40 **Fluffy Gardens Christmas** *79317564* **9.05 T.O.A.S.T. Christmas Special** *60918274* **9.50 Test the Teachers** (S) *64185090*

10.20 **FILM: TMNT** (P) (2007, Action) Computer animated revival of the cult film series about four martial-arts-trained turtles. The righteous reptiles reunite to repel an industrialist who plans to take over New York. (S) ***** *38006903*

11.40 **Lost and Found** *87658106* **12.05 Merry Madagascar** (S) *37946922* **12.30 On the Block** (S) *12231835* **12.55 The Simpsons** (S) *82578038* **1.20 The Riordans: Tea, Taboos and Tractors** *56410545*

2.15 **FILM: The Searchers** (1956) Epic western about the search for an abducted girl. Starring John Wayne. (S) (Followed by Cinnlínte Nuachta) ***** *76073274*

4.10 **FILM: Butch Cassidy and the Sundance Kid** (1969) Oscar-winning western about a couple of train robbers who are forced to go on the run when the Union Pacific Railroad tires of being targeted and sets a posse on their trail. Starring Paul Newman. (S) (Followed by Cinnlínte Nuachta) ***** *90960800*

6.25 **The Simpsons** Bart, Lisa and their classmates fight for survival when they become stranded on a remote island. (S) *54964670*

6.45 **The Big Big Movie: Toy Story** (1995, Animation) Computer-animation in which a child's toys come alive whenever he leaves the room. Leader of the pack Woody finds his authority usurped by the arrival of an impressive astronaut figure who goes by the name of Buzz Lightyear. With the voice of Tom Hanks. (S) ***** *90965583*

8.05 **Vincent O'Brien: The Master** A profile of the late Irish horse trainer Vincent O'Brien, regarded by many as an important influential sportsman. (S) *67442274*

9.00 **FILM: Once** (P) (2006, Drama) Low-key musical romance about a shy Dublin busker who falls for a Czech immigrant. Starring Glen Hansard and Markéta Irglóva. (S) ***** *15609922*

10.25 **FILM: The Commitments** (1991, Comedy) Spirited musical tale of an entrepreneurial young Dubliner who assembles a raw band to perform '60s soul. Starring Robert Arkins. (S) ***** *46331699*

12.20 **FILM: My Left Foot** (1989, Drama) Moving and humorous adaptation of Christy Brown's best-selling autobiography. Starring Daniel Day-Lewis. (S) ***** *29532572*

2.00 **FILM: Jean de Florette** (1986, Drama) Starring Yves Montand, Gerard Depardieu and Daniel Auteuil. With English subtitles. ***** *75544299*

3.55 **EuroNews** *65293775*

TG4

6.00 **France 24** *81422212* **7.00 Cúla 4 na nÓg** *83353583* **7.01 Dora agus na Finscéalta** (OS) *41461125* **7.45 Mr Men** *90161545*

8.00 **FILM: The Little Polar Bear** (OS) (2002, Animation) Children's animation in which a polar bear cub and a seal pup team up to stop their frozen home from being destroyed by a ship. ***** *24871545*

9.20 **Ben 10** *59476767* **9.40 Eliot Kid** *64182903* **10.10 Michael Jackson – Na Videos** *33542212*

11.05 **FILM: The Lizzie McGuire Movie** (2003, Adventure) With Hilary Duff and Adam Lamberg. Family comedy that sees Lizzie flying to Italy and impersonating a teen pop idol. ***** *57310922*

12.40 **Pop 4** *32491748* **1.35 Ponc** *44974019*

2.05 **FILM: Jack Frost** (1998, Comedy) A musician who neglects his family and is killed in a car accident is reincarnated as a snowman. Starring Michael Keaton and Kelly Preston. ***** *75713729*

3.45 **An Aimsir Láithreach** *20018496* **3.50 Siar Um Nollaig** *79556545* **4.20 Nuacht TG4** (Followed by An Aimsir Láaithreach) *88983583* **4.30 Ceol Daniel** (OS) *51632800*

5.25 **Steip: Súil Siar an Oireachtas 2009** (OS) Highlights from this year's Oireachtas. *94323816*

6.20 **GAA 2009 – Na Cúil** (OS) A rundown of the best 15 hurling and football goals. *14925106*

6.50 **Anam an Amhráin** (OS) Singer Iarla Ó Lionaird travels Ireland to reinterpret music. (Followed by An Aimsir Láithreach) *67263361*

7.20 **FILM: Into the West** (1992, Fantasy) The tale of a white horse that takes two young brothers on a fantastic adventure. Starring Gabriel Byrne, Ellen Barkin. ***** *72710274*

9.00 **Geantraí** (OS) Matt Molloy's in Westport celebrates its 20th birthday. *19651477*

9.25 **EuroMillions Draw** *72609816*

9.26 **Geantraí** (Continued) *61086583*

9.55 **Diabhal ag an Damhsa** (OS) Exploring the night of June 6th 1958 when the devil was said to have appeared. *83469835*

10.25 **Ballroom of Romance** William Trevor's observation of love and life in 1950s Ireland. *51027670*

11.40 **Top 50 GAA Iomáint** *15441477*

12.35 **FILM: Fear and Loathing in Las Vegas** (1998, Drama) Starring Johnny Depp, Benicio Del Toro. ***** *71408065*

2.30 **France 24** *60438201*

TV3

6.20 **Christmas Movie: Hansel an Gretel** (1988, Children's) With Cloris Leachmanand Hugh Poll Family musical based on the fa tale by the Brothers Grimm. ***** *47443941*

8.00 **Christmas Movie: Anna an the King** (1999, Romance) W Yun-Fat Chow and Jodie Fost Period drama based on a true story. ***** *52578941*

10.45 **Emmerdale** *18815583* **11.15 Coronation Street** *1881249*

11.45 **Christmas Movie: Muppets from Space** (1999, Comedy) With F Murray Abraham and Je Tambor. Gonzo must decide whether to jet off into space to his new-found alien family or s with his furry friends on Earth. ***** *91817212*

1.25 **Christmas Movie: Beethove** (1992, Comedy) About a famil adopt a large, loveable St Bern dog who wreaks havoc. Starrin Charles Grodin. ***** *8338*

3.05 **Christmas Movie: Richie Ri** (1994, Comedy) Richie Rich i wealthiest boy in the world, wi everything except companions Starring Macaulay Culkin and Larroquette. ***** *419347*

4.55 **Some Mothers Do 'Ave 'Em** *86556274*

6.00 **Emmerdale** Cain and Char remain at odds. Mark is torn about leaving Natasha. *7781*

7.00 **Coronation Street** Will Mo and Kevin stick to their plan reveal all? Tina is suspicious Nick's intentions. *10869564*

8.00 **Deal or No Deal: Christm Special** Game show hoste illusionist Keith Barry. *10878*

9.00 **Christmas Movie: Ocean's Thirteen** (P) (2007, Action) Sequel. The remaining mem of the gang regroup to jeop the plans of a businessman double-crossed one of Dan old friends. Starring George Clooney and Al Pacino. *** *14436534*

11.25 **Christmas Movie: Quick Change** (1990, Comedy) comedy about a man whos ingenious plans go awry. S Bill Murray, Geena Davis a Randy Quaid. ***** *541*

1.05 **FILM: The Clearing** (200 Drama) Measrued Thriller. Starring Robert Redford, H Mirren. ***** *11060794*

3.40 **FILM: Suspect Zero** (2003 Thriller) About a serial killer targeting anyone. Starring A Eckhart. ***** *33434688*

5.20 **Restaurant Makeover** *54*

Catch up with your favourite RTÉ TV programmes online NOW.

RTÉ player

see what you're missing

rte.ie/play

(S) Subtitles Aertel 888 (OS) Open subtitles (R) Repeat (P)

TV viewing on Christmas Day

Look at the page from the RTE Guide and answer the following questions:

1. Which of the four TV stations starts the earliest? _____

2. What length of time do the following films run for:

   (i) The Devil Wears Prada (RTÉ One) ____hrs and ____ mins

   (ii) Once (RTÉ Two) ____hrs and ____ mins

   (iii) The Commitments (RTÉ Two) ____hrs and ____mins

   (iv) Some Mothers Do 'Ave 'Em ____hrs and ____ mins

   (v) Into The West (TG4) ____hrs and ____mins

   (vi) Ocean's Thirteen (TV3) ____hrs and ____ mins

3. Your mother wants to watch fair City and you want to see Butch Cassidy and the Sundance Kid followed by The Simpsons. You have to record these on a 3hour DVD When both of these are recorded, how many recording minutes are left on the DVD?

   ____hrs and ____mins

4. Which station has the latest start time for its final programme on Christmas Day?

   _____

5. Choose **six** films from the Christmas Day list and do a survey of your classmates favourite films . Use a table like this:

Film	**Number of students**

6. Draw a bar chart to represent this information: